Solution Manual for Engineering Fundamentals An Introduction to Engineering 5th edition by Saeed Moaveni ISBN 1305084764 9781305084766

Full link download
Solution Manual: https://testbankpack.com/p/solution-manual-for-engineering-fundamentals-an-introduction-to-engineering-5th-edition-by-saeed-moaveni-isbn-1305084764-9781305084766/
Test Bank: https://testbankpack.com/p/test-bank-for-engineering-fundamentals-an-introduction-to-engineering-5th-edition-by-saeed-moaveni-isbn-1305084764-9781305084766/

Chapter 4: Engineering Communication

4.14 Plot the following data. Use two different y-axes. Use a scale of zero to 100°F for temperature, and zero to 12 mph for wind speed. Present your work using the ideas discussed in this chapter and engineering papers.

Time (p.m.)	Temperature (°F)	Wind Speed (mph)
1	75	4
2	80	5
3	82	8
4	82	5
5	78	5
6	75	4
7	70	3
8	68	3

SOLUTION

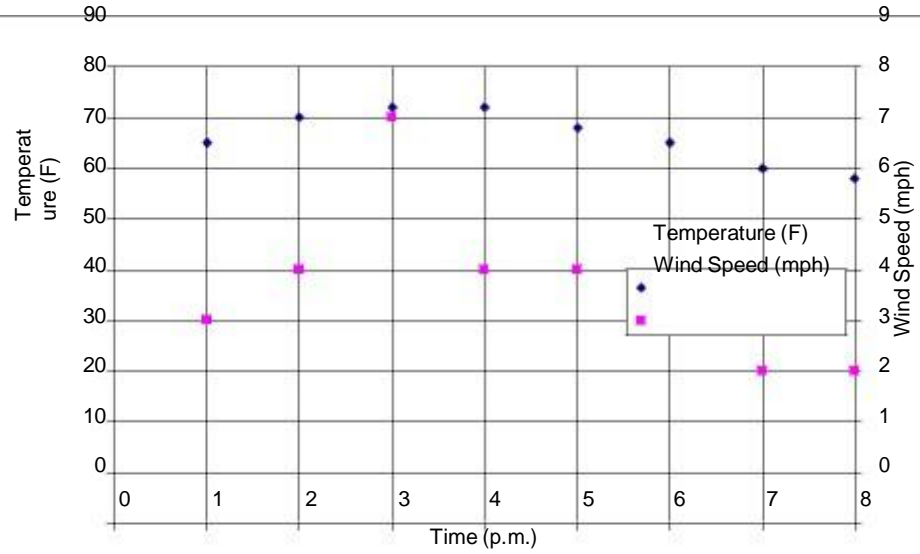

Figure 4-14 Plot of temperature and wind speed as a function of time

©2016 Cengage Learning. All Rights Reserved. May not be scanned, copied or duplicated, or posted to a publicly accessible website, in whole or in part.

4. 15 Create a table that shows the relationship between the units of temperature in degree Celsius and Fahrenheit in the range of -50° to 50°C. Use Increments of 10°C. Present your work using the ideas discussed in this chapter and engineering paper.

SOLUTION

Table 4.15 The relationship between the units of temperature in degrees Celsius and Fahrenheit

Temperature (°C)	Temperature (°F)
-50	-58
-45	-49
-40	-40
-35	-31
-30	-22
-25	-13
-20	-4
-15	5
-10	14
-5	23
0	32
5	41
10	50
15	59
20	68
25	77
30	86
35	95
40	104
45	113
50	122

4.16 Create a table that shows the relationship between the units of mass in kilogram and pound mass in the range of 50 kg to 120 kg. Use increments of 10 kg. Present your work using the ideas discussed in this chapter and engineering paper.

©2016 Cengage Learning. All Rights Reserved. May not be scanned, copied or duplicated, or posted to a publicly accessible website, in whole or in part.

SOLUTION

Table 4.16 The relationship between the units of mass in kilograms and pound mass

mass (kg)	mass (lb_m)
50	110.2
60	132.3
70	154.3
80	176.4
90	198.4
100	220.5
110	242.5
120	264.6

4.17 Plot the following data: a model known as *stopping sight distance* is used by civil engineers to design roadways. This simple model estimates the distance a driver needs in order to stop his car traveling at a certain speed after detecting an hazard. Present your work using the ideas discussed in this chapter and engineering papers.

SOLUTION

Speed (mph)	Speed (ft/s)	Stopping Sight Distance (ft)
0	0.0	0
5	7.3	21
10	14.7	47
15	22.0	78
20	29.3	114
25	36.7	155
30	44.0	201
35	51.3	252
40	58.7	309
45	66.0	370
50	73.3	436
55	80.7	508
60	88.0	584
65	95.3	666
70	102.7	753
75	110.0	844
80	117.3	941

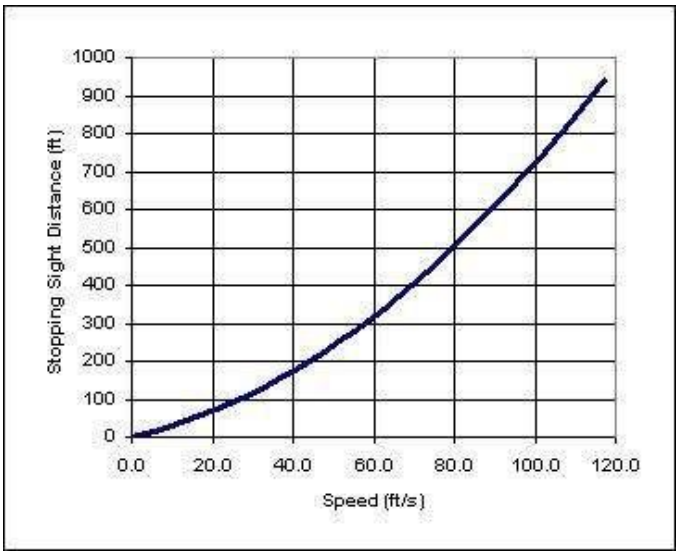

Figure 4.17 The stopping sight distance for a car traveling up to speed of 80 mph.

©2016 Cengage Learning. All Rights Reserved. May not be scanned, copied or duplicated, or posted to a publicly accessible website, in whole or in part.

4.18 Plot the following data: the velocity distribution for a flow of a fluid inside a pipe with a radius of 0.1 m is given below. Present your work using the ideas discussed in this chapter and engineering papers.

SOLUTION

r	u(r)
-0.1	0
-0.09	0.095
-0.08	0.18
-0.07	0.255
-0.06	0.32
-0.05	0.375
-0.04	0.42
-0.03	0.455
-0.02	0.48
-0.01	0.495
0	0.5
0.01	0.495
0.02	0.48
0.03	0.455
0.04	0.42
0.05	0.375
0.06	0.32
0.07	0.255
0.08	0.18
0.09	0.095
0.10	

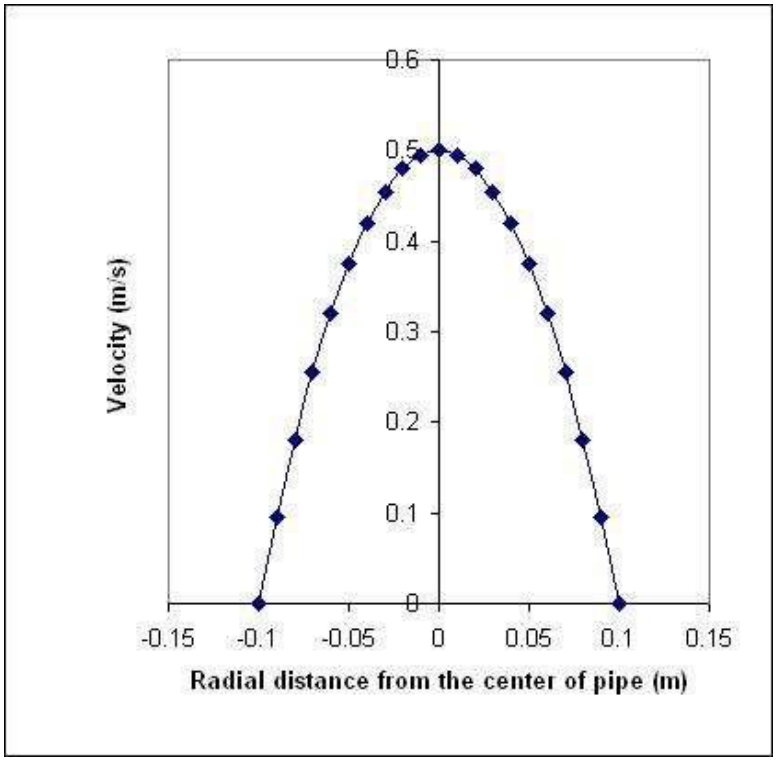

Figure 4.18 A fluid velocity distribution inside a pipe.

4.19 Plot the following data: Inn an annealing process – a process wherein materials such as glass and metal are heated to high temperatures and then cooled slowly to toughen them —thin steel plates are heated to temperatures of 900ºC and then cooled in an environment with temperature of 35ºC. Present your work using the ideas discussed in this chapter and engineering paper.

©2016 Cengage Learning. All Rights Reserved. May not be scanned, copied or duplicated, or posted to a publicly accessible website, in whole or in part.

SOLUTION

Time (hr)	Temperature (ºC)
0	900
0.2	722
0.4	580
0.6	468
0.8	379
1	308
1.2	252
1.4	207
1.6	172
1.8	143
2	121
2.2	103
2.4	89
2.6	78
2.8	69
3	62
3.2	57
3.4	52
3.6	49
3.8	46
4	44
4.2	42
4.4	40
4.6	39
4.8	38
5	38

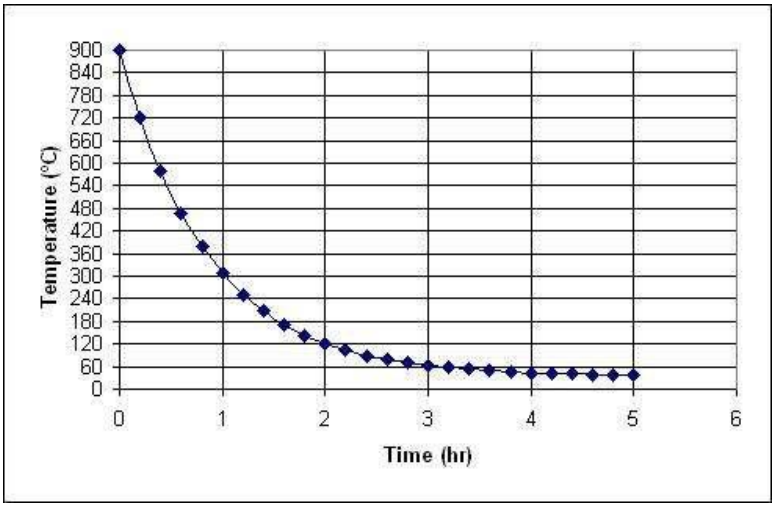

Figure 4.19 The cooling of a piece of metal

4.20 Plot the following data: the relationship between spring force and its deflection is given below. Present your work using the ideas discussed in this chapter and engineering paper.

©2016 Cengage Learning. All Rights Reserved. May not be scanned, copied or duplicated, or posted to a publicly accessible website, in whole or in part.

SOLUTION

X (mm)	*F* (N)
0	0
5	10
10	20
15	30
20	40

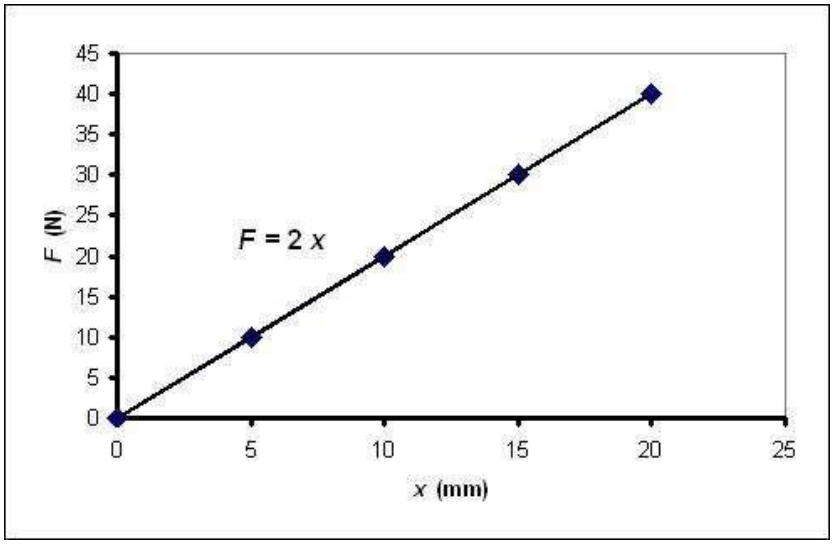

Figure 4.20 The relationship between a spring force and its deflection

©2016 Cengage Learning. All Rights Reserved. May not be scanned, copied or duplicated, or posted to a publicly accessible website, in whole or in part.