© Pearson Education Limited 2017. All rights reserved. This material is protected under all copyright laws as they currently exist.
No portion of this material may be reproduced, in any form or by any means, without permission in writing from the publisher.

Solution Manual for Engineering Mechanics Statics in SI Units 14th Edition by Hibbeler ISBN 1292089237 9781292089232

Full download link at:
https://testbankpack.com/p/solution-manual-for-engineering-mechanics-statics-in-si-units-14th-edition-by-hibbeler-isbn-1292089237-9781292089232/

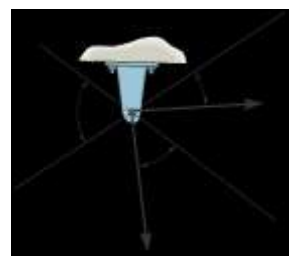

2–1.

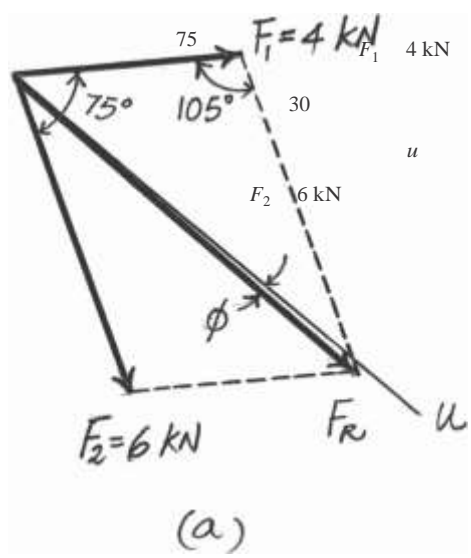

Determine the magnitude of the resultant force $\mathbf{F}_R = \mathbf{F}_1 + \mathbf{F}_2$ and its direction, measured clockwise from the positive u axis.

Solution

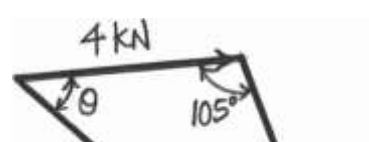

Parallelogram Law. The parallelogram law of addition is shown in Fig. a,
Trigonometry. Applying Law of cosines by referring to Fig. b,

$$F_R = \sqrt{4^2 + 6^2 - 2(4)(6)\cos 105} = 8.026 \text{ kN} = 8.03 \text{ kN} \qquad \textbf{Ans.}$$

Using this result to apply Law of sines, Fig. b,

$$\frac{\sin u}{6} = \frac{\sin 105}{8.026}; \qquad u = 46.22$$

Thus, the direction $\mathbf{f}$ of $\mathbf{F}_R$ measured clockwise from the positive u axis is

$$\mathbf{f} = 46.22 - 45 = 1.22 \qquad \textbf{Ans.}$$

© Pearson Education Limited 2017. All rights reserved. This material is protected under all copyright laws as they currently exist.
No portion of this material may be reproduced, in any form or by any means, without permission in writing from the publisher.

Ans:
$\mathbf{f} = 1.22$

© Pearson Education Limited 2017. All rights reserved. This material is protected under all copyright laws as they currently exist.
No portion of this material may be reproduced, in any form or by any means, without permission in writing from the publisher.

2–2.

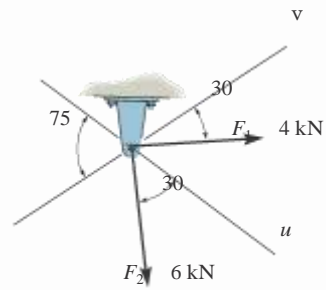

Resolve the force $\mathbf{F}_1$ into components acting along the u and v axes and determine the magnitudes of the components.

Solution

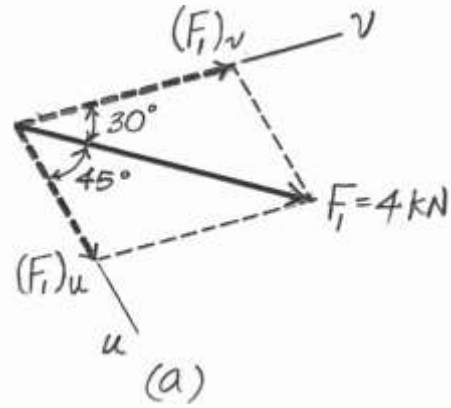

Parallelogram Law. The parallelogram law of addition is shown in Fig. *a*,

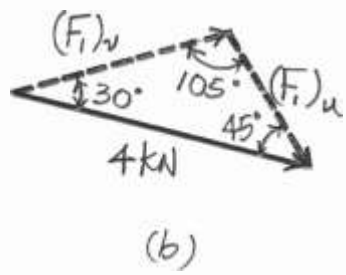

Trigonometry. Applying the sines law by referring to Fig. *b*.

$$\frac{(F_1)_v}{\sin 45} = \frac{4}{\sin 105}; \qquad (F_1)_v = 2.928 \text{ kN} = 2.93 \text{ kN} \qquad \textbf{Ans.}$$

$$\frac{(F_1)_u}{\sin 30} = \frac{4}{\sin 105}; \qquad (F_1)_u = 2.071 \text{ kN} = 2.07 \text{ kN} \qquad \textbf{Ans.}$$

Ans:
$(F_1)_v = 2.93$ kN
$(F_1)_u = 2.07$ kN

© Pearson Education Limited 2017. All rights reserved. This material is protected under all copyright laws as they currently exist.
No portion of this material may be reproduced, in any form or by any means, without permission in writing from the publisher.

2–3.

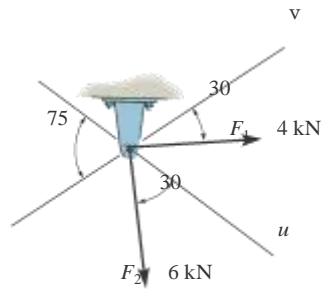

Resolve the force $\mathbf{F}_2$ into components acting along the u and v axes and determine the magnitudes of the components.

Solution

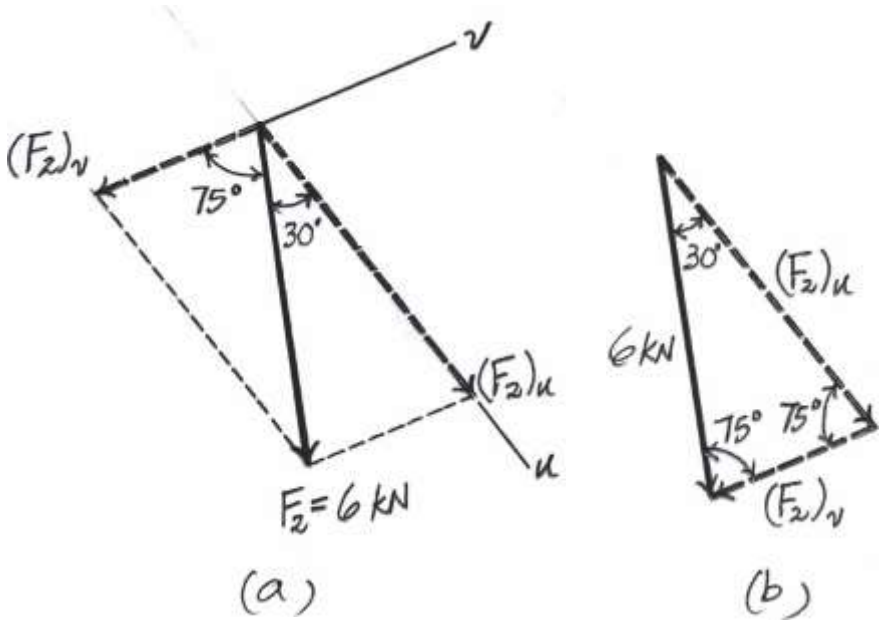

Parallelogram Law. The parallelogram law of addition is shown in Fig. *a*,
Trigonometry. Applying the sines law of referring to Fig. *b*,

$$\frac{(F_2)_u}{\sin 75} = \frac{6}{\sin 75}; \qquad (F_2)_u = 6.00 \text{ kN} \qquad \textbf{Ans.}$$

$$\frac{(F_2)_v}{\sin 30} = \frac{6}{\sin 75}; \qquad (F_2)_v = 3.106 \text{ kN} = 3.11 \text{ kN} \qquad \textbf{Ans.}$$

Ans:
$(F_2)_u = 6.00$ kN
$(F_2)_v = 3.11$ kN

© Pearson Education Limited 2017. All rights reserved. This material is protected under all copyright laws as they currently exist.
No portion of this material may be reproduced, in any form or by any means, without permission in writing from the publisher.

***2–4.**

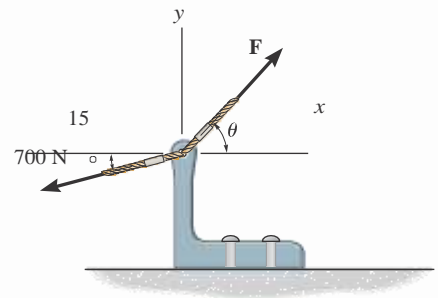

If $\theta = 60°$ and $F = 450$ N, determine the magnitude of the resultant force and its direction, measured counterclockwise from the positive x axis.

SOLUTION

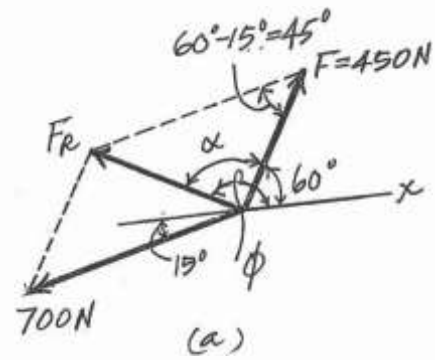

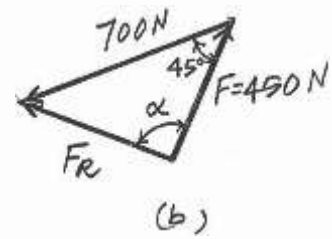

The parallelogram law of addition and the triangular rule are shown in Figs. *a* and *b*, respectively.

Applying the law of consines to Fig. *b*,

$$F_R = \sqrt{700^2 + 450^2 - 2(700)(450)\cos 45°}$$

$$= 497.01 \text{ N} = 497 \text{ N} \qquad \textbf{Ans.}$$

This yields

$$\frac{\sin \alpha}{700} = \frac{\sin 45°}{497.01} \qquad \alpha = 95.19°$$

Thus, the direction of angle ϕ of $\mathbf{F}_R$ measured counterclockwise from the positive x axis, is

$$\phi = \alpha + 60° = 95.19° + 60° = 155° \qquad \textbf{Ans.}$$

Ans:
$F_R = 497$ N

© Pearson Education Limited 2017. All rights reserved. This material is protected under all copyright laws as they currently exist.
No portion of this material may be reproduced, in any form or by any means, without permission in writing from the publisher.

$\mathbf{f} = 155$

© Pearson Education Limited 2017. All rights reserved. This material is protected under all copyright laws as they currently exist.
No portion of this material may be reproduced, in any form or by any means, without permission in writing from the publisher.

2–5.

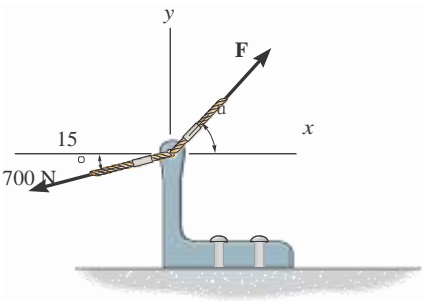

If the magnitude of the resultant force is to be 500 N, directed along the positive y axis, determine the magnitude of force **F** and its direction u.

SOLUTION

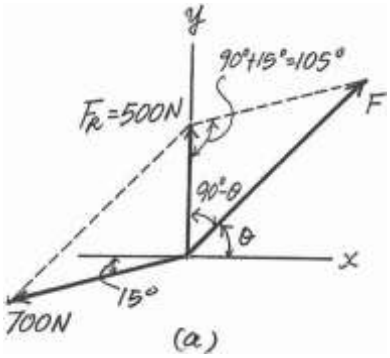

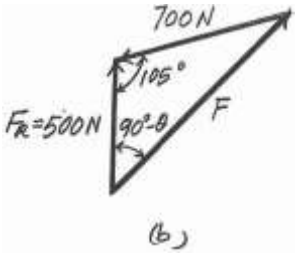

The parallelogram law of addition and the triangular rule are shown in Figs. *a* and *b*, respectively.

Applying the law of cosines to Fig. *b*,

$$F = \sqrt{500^2 + 700^2 - 2(500)(700)\cos 105°}$$

$$= 959.78 \text{ N} = 960 \text{ N}$$ **Ans.**

Applying the law of sines to Fig. *b*, and using this result, yields

$$\frac{\sin(90° + u)}{700} = \frac{\sin 105°}{959.78}$$

$$u = 45.2°$$ **Ans.**

Ans:

© Pearson Education Limited 2017. All rights reserved. This material is protected under all copyright laws as they currently exist.
No portion of this material may be reproduced, in any form or by any means, without permission in writing from the publisher.

$F = 960$ N
u = 45.2

© Pearson Education Limited 2017. All rights reserved. This material is protected under all copyright laws as they currently exist.
No portion of this material may be reproduced, in any form or by any means, without permission in writing from the publisher.

2–

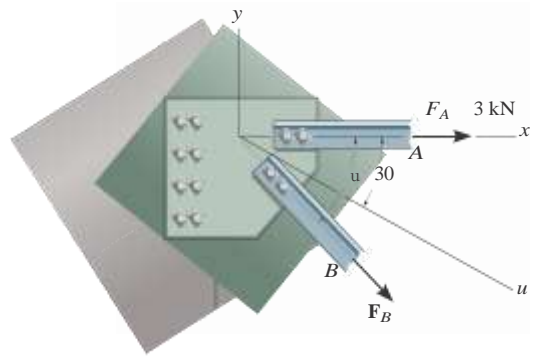

6. If $F_B = 2$ kN and the resultant force acts along the positive u axis, determine the magnitude of the resultant force and the angle u.

Solution

The parallelogram law of addition and the triangular rule are shown in Figs. *a* and *b*, respectively.

Applying the law of sines to Fig. *b*, yields

$$\frac{\sin \mathbf{f}}{3} = \frac{\sin 30}{3} \qquad \mathbf{f} = 48.59$$

Thus,

$$u = 30 + \mathbf{f} = 30 + 48.59 = 78.59 = 78.6 \qquad \textbf{Ans.}$$

With the result u = 78.59 , applying the law of sines to Fig. *b* again, yields

$$\frac{F_R}{\sin(180 - 78.59)} = \frac{2}{\sin 30} \qquad F_R = 3.92 \text{ kN} \qquad \textbf{Ans.}$$

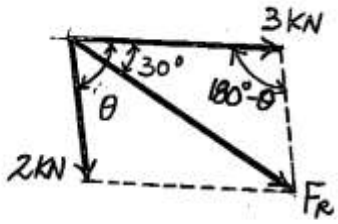

(a)

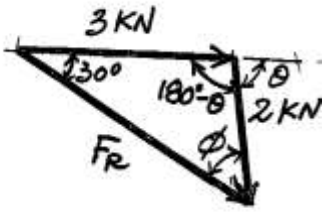

(b)

Ans:
78.6°
$F_R = 3.92$ kN

© Pearson Education Limited 2017. All rights reserved. This material is protected under all copyright laws as they currently exist.
No portion of this material may be reproduced, in any form or by any means, without permission in writing from the publisher.

2–

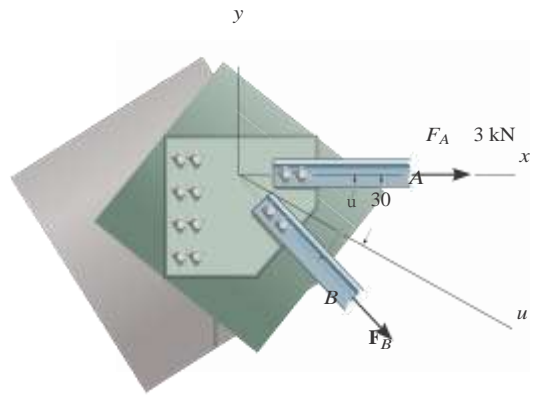

7. If the resultant force is required to act along the positive u axis and have a magnitude of 5 kN, determine the required magnitude of $\mathbf{F}_B$ and its direction u.

Solution

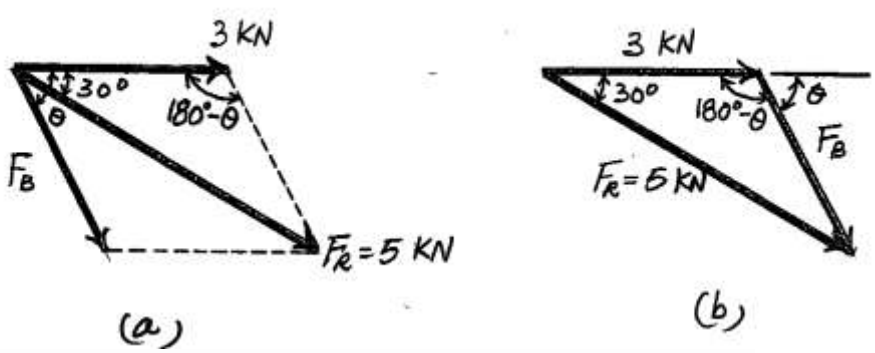

The parallelogram law of addition and the triangular rule are shown in Figs. *a* and *b*, respectively.

Applying the law of cosines to Fig. *b*,

$$F_B = \sqrt{3^2 + 5^2 - 2(3)(5)\cos 30}$$
$$= 2.832\,\text{kN} = 2.83\,\text{kN} \qquad \textbf{Ans.}$$

Using this result and realizing that $\sin(180 - u) = \sin u$, the application of the sine law to Fig. *b*, yields

$$\frac{\sin u}{5} = \frac{\sin 30}{2.832} \qquad u = 62.0 \qquad \textbf{Ans.}$$

Ans:
2.83 kN
u = 62.0

© Pearson Education Limited 2017. All rights reserved. This material is protected under all copyright laws as they currently exist.
No portion of this material may be reproduced, in any form or by any means, without permission in writing from the publisher.

***2–**

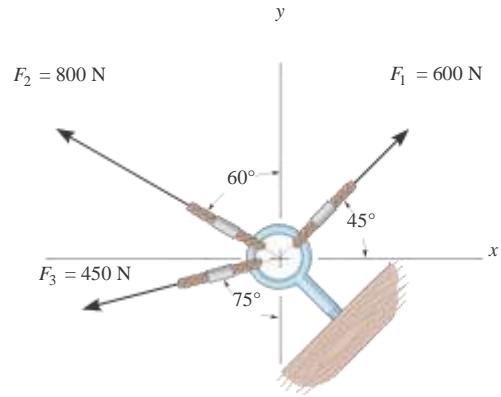

8. Determine the magnitude of the resultant force $\mathbf{F}_R = \mathbf{F}_1 + \mathbf{F}_2$ and its direction, measured clockwise from the positive x axis.

Solution

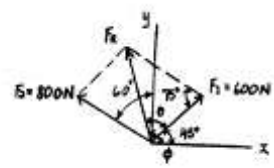

$$F_R = \sqrt{(600)^2 + (800)^2 - 2(600)(800)\cos 75} = 866.91 = 867 \text{ N}$$ **Ans.**

$$\frac{866.91}{\sin 75} = \frac{800}{\sin u}$$

$$u = 63.05$$

$$f = 63.05 + 45 = 108$$ **Ans.**

Ans:
u = 108

© Pearson Education Limited 2017. All rights reserved. This material is protected under all copyright laws as they currently exist.
No portion of this material may be reproduced, in any form or by any means, without permission in writing from the publisher.

2–9.

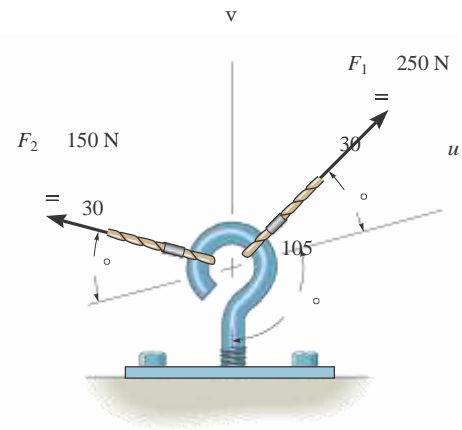

Resolve $\mathbf{F}_1$ into components along the u and v axes and determine the magnitudes of these components.

SOLUTION

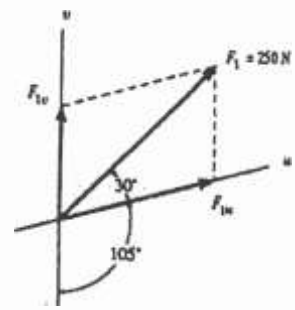

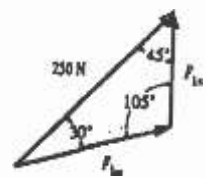

Sine law:

$$\frac{F_{1v}}{\sin 30°} = \frac{250}{\sin 105°} \qquad F_{1v} = 129 \text{ N} \qquad \textbf{Ans.}$$

$$\frac{F_{1u}}{\sin 45°} = \frac{250}{\sin 105°} \qquad F_{1u} = 183 \text{ N} \qquad \textbf{Ans.}$$

Ans:
F_{1v} = 129 N
F_{1u} = 183 N

© Pearson Education Limited 2017. All rights reserved. This material is protected under all copyright laws as they currently exist.
No portion of this material may be reproduced, in any form or by any means, without permission in writing from the publisher.

2–10.

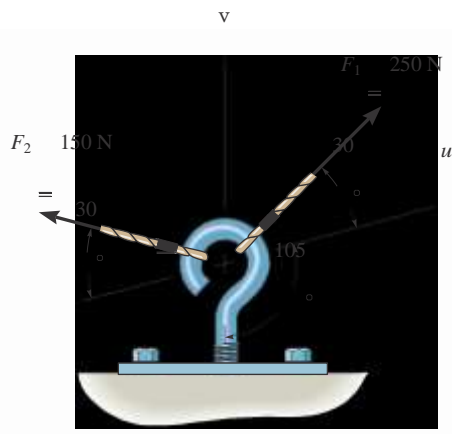

Resolve $\mathbf{F}_2$ into components along the u and v axes and determine the magnitudes of these components.

SOLUTION

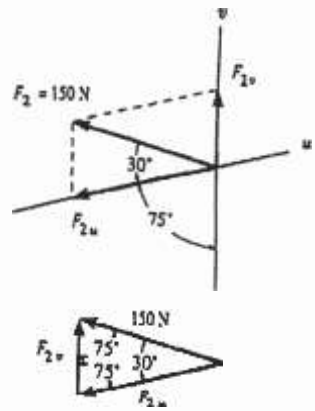

Sine law:

$$\frac{F_{2v}}{\sin 30^\circ} = \frac{150}{\sin 75^\circ} \qquad F_{2v} = 77.6\text{ N} \qquad \textbf{Ans.}$$

$$\frac{F_{2u}}{\sin 75^\circ} = \frac{150}{\sin 75^\circ} \qquad F_{2u} = 150\text{ N} \qquad \textbf{Ans.}$$

Ans:
$F_{2v} = 77.6$ N
$F_{2u} = 150$ N

© Pearson Education Limited 2017. All rights reserved. This material is protected under all copyright laws as they currently exist.
No portion of this material may be reproduced, in any form or by any means, without permission in writing from the publisher.

2–

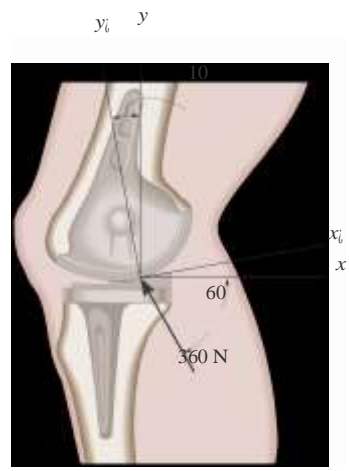

11. The device is used for surgical replacement of the knee joint. If the force acting along the leg is 360 N, determine its components along the x and $y_{\prime\prime}$ axes.

Solution

$$\frac{-F_x}{\sin 20} = \frac{360}{\sin 100}; \quad F_x = -125 \text{ N}$$ **Ans.**

$$\frac{F_y}{\sin 60} = \frac{360}{\sin 100}; \quad F_y = 317 \text{ N}$$ **Ans.**

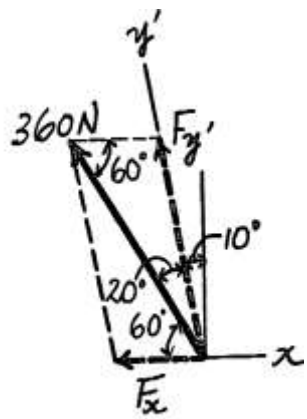

(a)

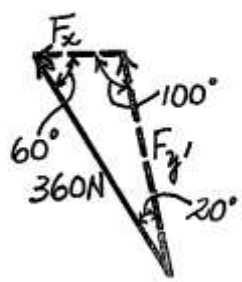

(b)

Ans:
$F_x = -125$ N
$F_y = 317$ N

© Pearson Education Limited 2017. All rights reserved. This material is protected under all copyright laws as they currently exist.
No portion of this material may be reproduced, in any form or by any means, without permission in writing from the publisher.

***2–**

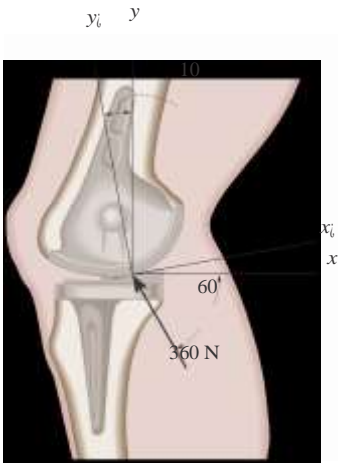

12. The device is used for surgical replacement of the knee joint. If the force acting along the leg is 360 N, determine its components along the x' and y axes.

Solution

$$\frac{-F_x}{\sin 30} = \frac{360}{\sin 80}; \quad F_x = -183 \text{ N}$$ **Ans.**

$$\frac{F_y}{\sin 70} = \frac{360}{\sin 80}; \quad F_y = 344 \text{ N}$$ **Ans.**

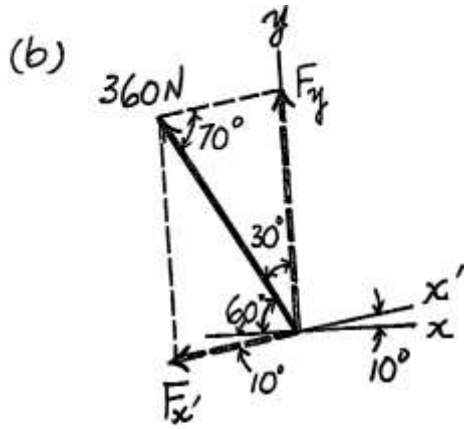

(a)

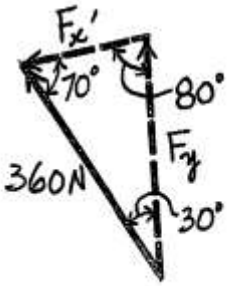

(b)

Ans:
$F_x = -183$ N
$F_y = 344$ N

© Pearson Education Limited 2017. All rights reserved. This material is protected under all copyright laws as they currently exist.
No portion of this material may be reproduced, in any form or by any means, without permission in writing from the publisher.

2-13.

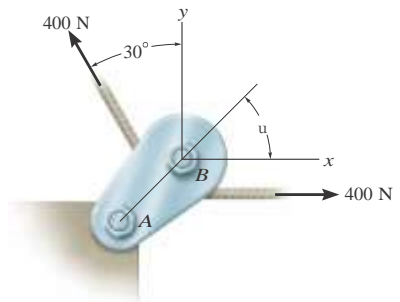

If the tension in the cable is 400 N, determine the magnitude and direction of the resultant force acting on the pulley. This angle defines the same angle of line *AB* on the tailboard block.

Solution

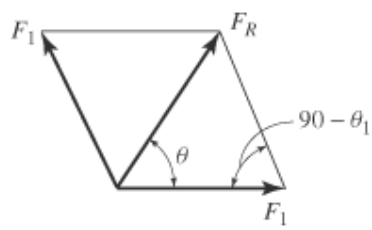

$F_R \quad \sqrt{F_1^2 \quad F_1^2 \quad 2F_1 F_1 \cos 90 \quad 1}$

$1 \quad 30$

$F_R \quad 400$ N

$\dfrac{\sin 90}{F_R} \quad \dfrac{\sin \quad 1}{F_1}$

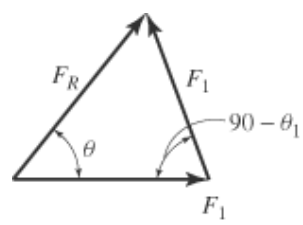

$90 \quad \text{asin} \dfrac{F_R}{F_1} \sin \quad 1$

60 **Ans.**

Ans:
u = 60

© Pearson Education Limited 2017. All rights reserved. This material is protected under all copyright laws as they currently exist.
No portion of this material may be reproduced, in any form or by any means, without permission in writing from the publisher.

2–

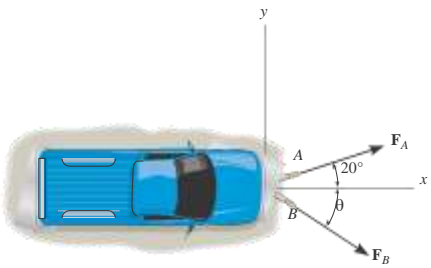

14. The truck is to be towed using two ropes. Determine the magnitude of forces $\mathbf{F}_A$ and $\mathbf{F}_B$ acting on each rope in order to develop a resultant force of 950 N directed along the positive x axis. Set $\theta = 50°$.

Solution

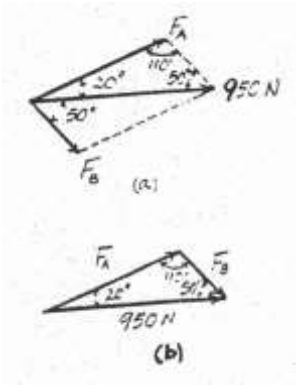

Parallelogram Law: The parallelogram law of addition is shown in Fig. (a).

Trigonometry: Using law of sines [Fig. (b)], we have

$$\frac{F_A}{\sin 50} = \frac{950}{\sin 110}$$

$$F_A = 774 \text{ N} \qquad \textbf{Ans.}$$

$$\frac{F_B}{\sin 20} = \frac{950}{\sin 110}$$

$$F_B = 346 \text{ N} \qquad \textbf{Ans.}$$

Ans:
$F_A = 774$ N
$F_B = 346$ N

© Pearson Education Limited 2017. All rights reserved. This material is protected under all copyright laws as they currently exist.
No portion of this material may be reproduced, in any form or by any means, without permission in writing from the publisher.

2–15.

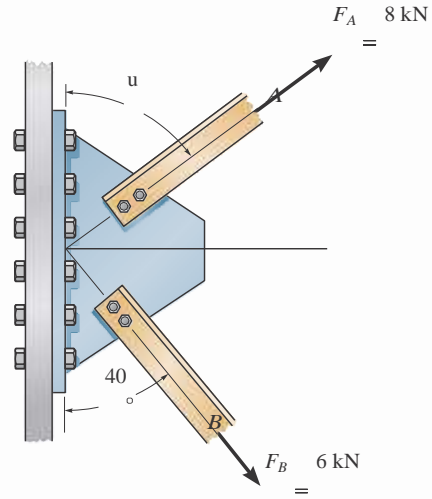

The plate is subjected to the two forces at A and B as shown. If u = 60°, determine the magnitude of the resultant of these two forces and its direction measured clockwise from the horizontal.

SOLUTION

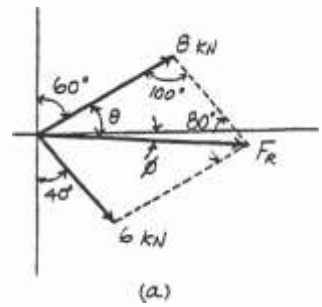

Parallelogram Law: The parallelogram law of addition is shown in Fig. *a*.

Trigonometry: Using law of cosines (Fig. *b*), we have

$$F_R = \sqrt{8^2 + 6^2 - 2(8)(6)\cos 100°}$$

$$= 10.80 \text{ kN} = 10.8 \text{ kN} \qquad \textbf{Ans.}$$

(a)

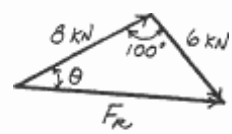

The angle u can be determined using law of sines (Fig. *b*).

$$\frac{\sin u}{6} = \frac{\sin 100°}{10.80}$$

$$\sin u = 0.5470$$

$$u = 33.16°$$

Thus, the direction $\mathbf{f}$ of $\mathbf{F}_R$ measured from the x axis is

$$\mathbf{f} = 33.16° - 30° = 3.16° \qquad \textbf{Ans.}$$

(b)

Ans:
F_R = 10.8 kN
$\mathbf{f}$ = 3.16

© Pearson Education Limited 2017. All rights reserved. This material is protected under all copyright laws as they currently exist.
No portion of this material may be reproduced, in any form or by any means, without permission in writing from the publisher.

***2–16.**

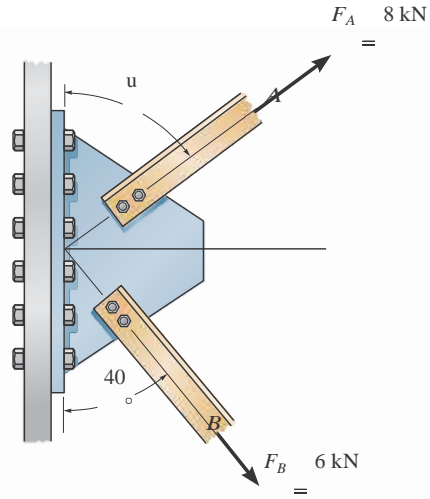

Determine the angle of u for connecting member A to the plate so that the resultant force of $\mathbf{F}_A$ and $\mathbf{F}_B$ is directed horizontally to the right. Also, what is the magnitude of the resultant force?

SOLUTION

Parallelogram Law: The parallelogram law of addition is shown in Fig. *a*.

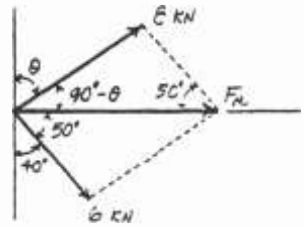

Trigonometry: Using law of sines (Fig .*b*), we have

$$\frac{\sin(90° - u)}{6} = \frac{\sin 50°}{8}$$

$$\sin(90° - u) = 0.5745$$

$$u = 54.93° = 54.9° \qquad \textbf{Ans.}$$

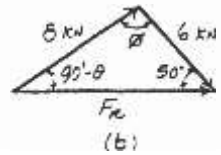

From the triangle, $\mathbf{f} = 180° - (90° - 54.93°) - 50° = 94.93°$. Thus, using law of cosines, the magnitude of $\mathbf{F}_R$ is

$$F_R = \sqrt{8^2 + 6^2 - 2(8)(6)\cos 94.93°}$$

$$= 10.4 \text{ kN} \qquad \textbf{Ans.}$$

Ans:
u = 54.9
F_R = 10.4 kN

© Pearson Education Limited 2017. All rights reserved. This material is protected under all copyright laws as they currently exist.
No portion of this material may be reproduced, in any form or by any means, without permission in writing from the publisher.

2–17.

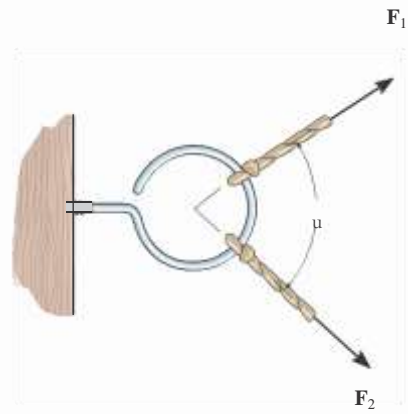

Two forces act on the screw eye. If $F_1 = 400$ N and $F_2 = 600$ N, determine the angle $u(0° \ldots u \ldots 180°)$ between them, so that the resultant force has a magnitude of $F_R = 800$ N.

SOLUTION

The parallelogram law of addition and triangular rule are shown in Figs. *a* and *b*, respectively. Applying law of cosines to Fig. *b*,

$$800 = \sqrt{400^2 + 600^2 - 2(400)(600)\cos(180° - u°)}$$

$$800^2 = 400^2 + 600^2 - 480000\cos(180° - u)$$

$$\cos(180° - u) = -0.25$$

$$180° - u = 104.48$$

$$u = 75.52° = 75.5°$$ **Ans.**

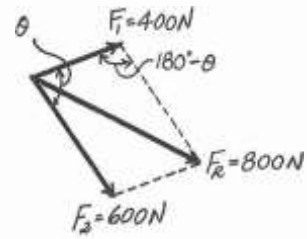

(a)

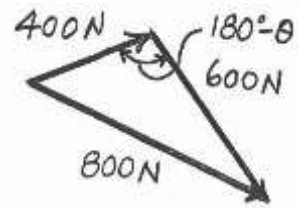

(b)

Ans:
u = 75.5

© Pearson Education Limited 2017. All rights reserved. This material is protected under all copyright laws as they currently exist.
No portion of this material may be reproduced, in any form or by any means, without permission in writing from the publisher.

2–18.

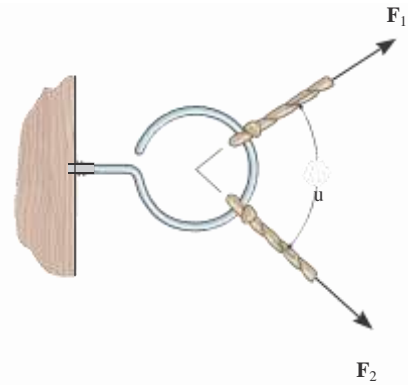

Two forces $\mathbf{F}_1$ and $\mathbf{F}_2$ act on the screw eye. If their lines of action are at an angle u apart and the magnitude of each force is $F_1 = F_2 = F$, determine the magnitude of the resultant force $\mathbf{F}_R$ and the angle between $\mathbf{F}_R$ and $\mathbf{F}_1$.

SOLUTION

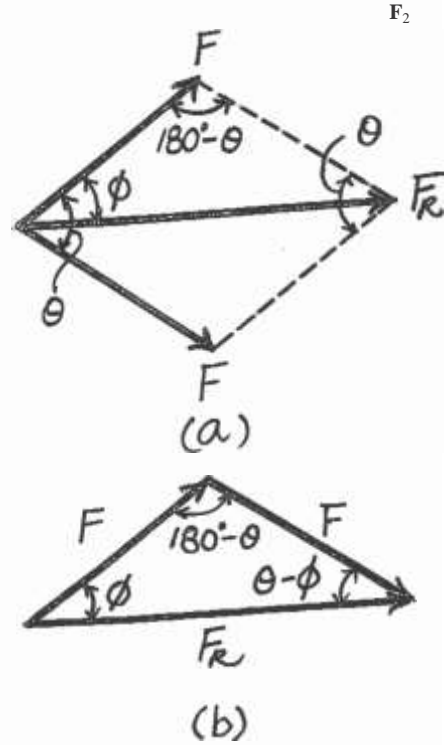

$$\frac{F}{\sin \phi} = \frac{F}{\sin (u - \phi)}$$

$$\sin (u - \phi) = \sin \phi$$

$$u - \phi = \phi$$

$$\phi = \frac{u}{2}$$

Ans.

$$F_R = \sqrt{(F)^2 + (F)^2 - 2(F)(F) \cos (180° - u)}$$

Since $\cos (180° - u) = -\cos u$

$$F_R = F\sqrt{2 - 2(-1 + \cos u)}$$

Since $\cos \left(\frac{u}{2}\right) = \sqrt{\frac{1 + \cos u}{2}}$

Then

$$F_R = 2F \cos\left(\frac{u}{2}\right)$$

Ans.

Ans:

$\phi = \frac{u}{2}$

$F_R = 2F \cos\left(\frac{u}{2}\right)$

© Pearson Education Limited 2017. All rights reserved. This material is protected under all copyright laws as they currently exist.
No portion of this material may be reproduced, in any form or by any means, without permission in writing from the publisher.

2–19.

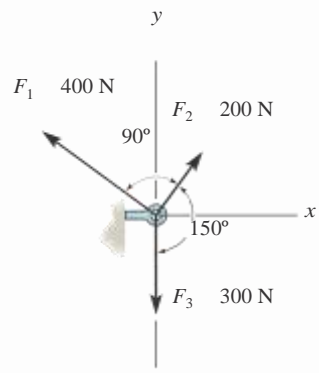

Determine the magnitude and direction of the resultant force, $\mathbf{F}_R$ measured counterclockwise from the positive x axis. Solve the problem by first finding the resultant $\mathbf{F} = \mathbf{F}_1 + \mathbf{F}_2$ and then forming $\mathbf{F}_R = \mathbf{F} + \mathbf{F}_3$.

Solution

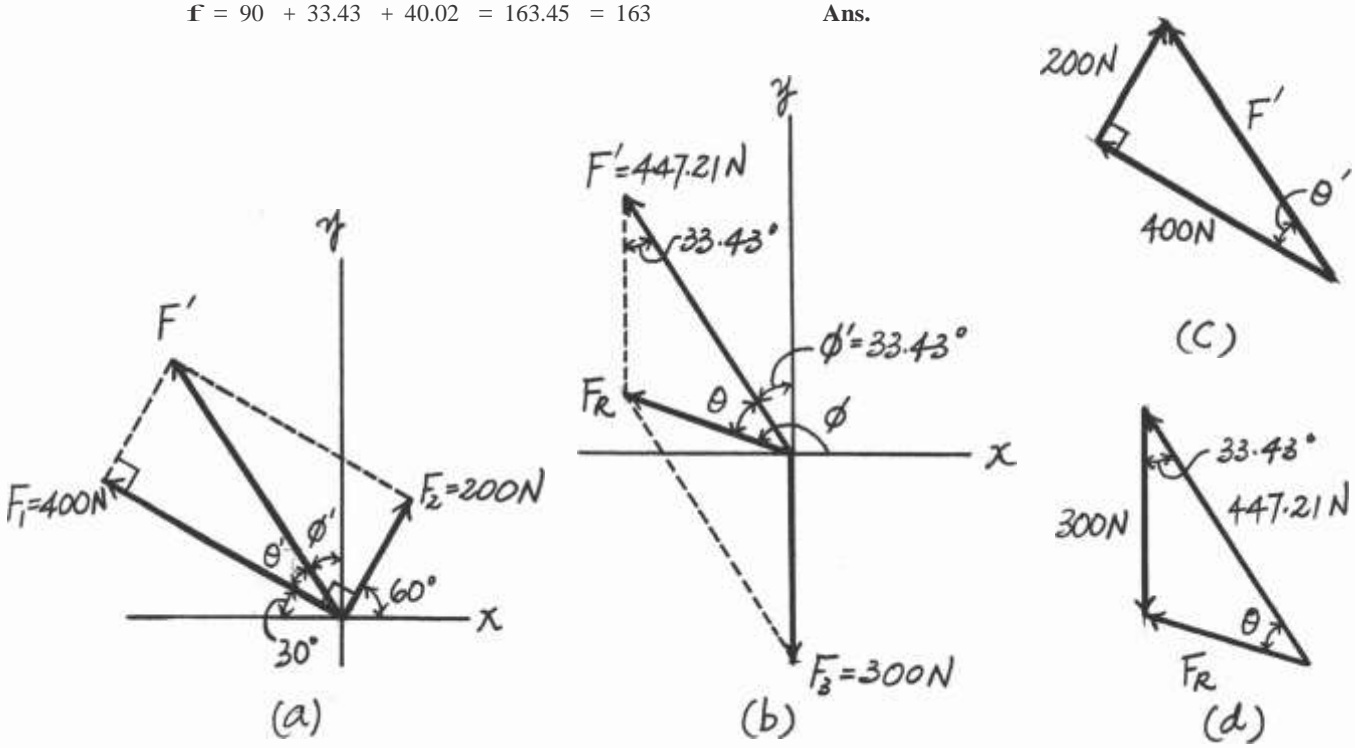

Parallelogram Law. The parallelogram law of addition for $\mathbf{F}_1$ and $\mathbf{F}_2$ and then their resultant $\mathbf{F}$ and $\mathbf{F}_3$ are shown in Figs. *a* and *b*, respectively.
Trigonometry. Referring to Fig. *c*,

$$F = \sqrt{200^2 + 400^2} = 447.21 \text{ N} \qquad u = \tan^{-1}\left(\frac{200}{400}\right) = 26.57$$

Thus $\mathbf{f} = 90 - 30 - 26.57 = 33.43$

Using these results to apply the law of cosines by referring to Fig. *d*,

$$F_R = \sqrt{300^2 + 447.21^2 - 2(300)(447.21)\cos 33.43} = 257.05 \text{ N} = 257 \text{ kN} \quad \textbf{Ans.}$$

Then, apply the law of sines,

$$\frac{\sin u}{300} = \frac{\sin 33.43}{257.05}; \qquad u = 40.02$$

Thus, the direction $\mathbf{f}$ of $\mathbf{F}_R$ measured counterclockwise from the positive x axis is

$$\mathbf{f} = 90 + 33.43 + 40.02 = 163.45 = 163 \qquad \textbf{Ans.}$$

Ans:
$F_R = 257$ N
$\mathbf{f} = 163$

© Pearson Education Limited 2017. All rights reserved. This material is protected under all copyright laws as they currently exist.
No portion of this material may be reproduced, in any form or by any means, without permission in writing from the publisher.

***2–**

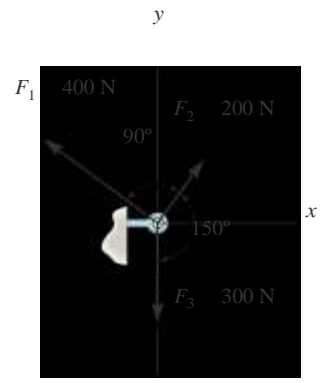

20. Determine the magnitude and direction of the resultant force, $\mathbf{F}_R$ measured counterclockwise from the positive x axis. Solve the problem by first finding the resultant $\mathbf{F}\square = \mathbf{F}_2 + \mathbf{F}_3$ and then forming $\mathbf{F}_R = \mathbf{F}\square + \mathbf{F}_1$.

Solution

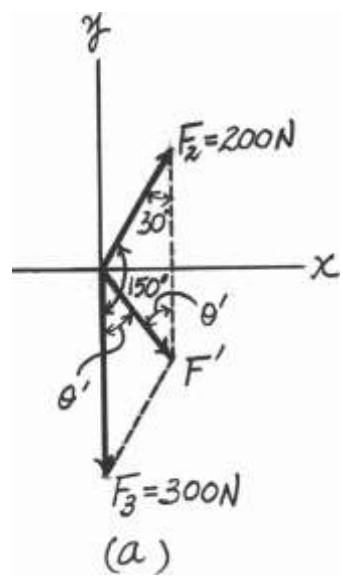

Parallelogram Law. The parallelogram law of addition for $\mathbf{F}_2$ and $\mathbf{F}_3$ and then their resultant $\mathbf{F}$ and $\mathbf{F}_1$ are shown in Figs. *a* and *b*, respectively.

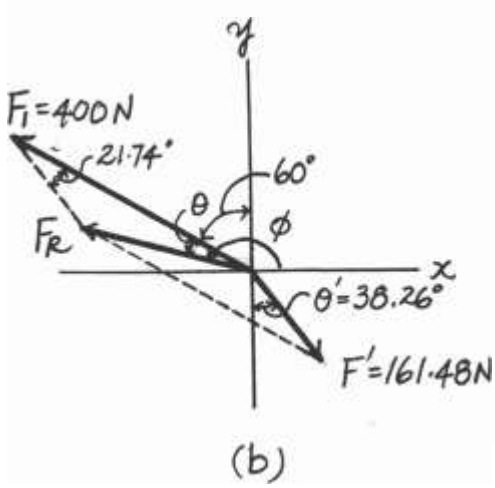

Trigonometry. Applying the law of cosines by referring to Fig. *c*,

$$F = \sqrt{200^2 + 300^2 - 2(200)(300)\cos 30} = 161.48 \text{ N} \qquad \textbf{Ans.}$$

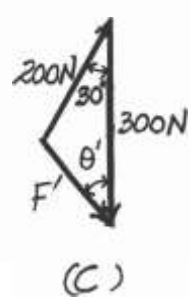

Using this result to apply the sines law, Fig. *c*,

$$\frac{\sin u}{200} = \frac{\sin 30}{161.48}; \qquad u = 38.26$$

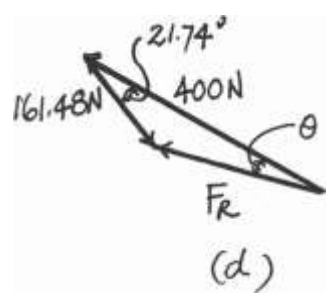

Using the results of $\mathbf{F}$ and u to apply the law of cosines by referring to Fig. *d*,

$$F_R = \sqrt{161.48^2 + 400^2 - 2(161.48)(400)\cos 21.74} = 257.05 \text{ N} = 257 \text{ N} \qquad \textbf{Ans.}$$

Then, apply the sines law,

$$\frac{\sin u}{161.48} = \frac{\sin 21.74}{257.05}; \qquad u = 13.45$$

Thus, the direction $\mathbf{f}$ of $\mathbf{F}_R$ measured counterclockwise from the positive x axis is

$$\mathbf{f} = 90 + 60 + 13.45 = 163.45 = 163 \qquad \textbf{Ans.}$$

Ans:
$\mathbf{f} = 163$
$F_R = 257$ N

© Pearson Education Limited 2017. All rights reserved. This material is protected under all copyright laws as they currently exist.
No portion of this material may be reproduced, in any form or by any means, without permission in writing from the publisher.

2–

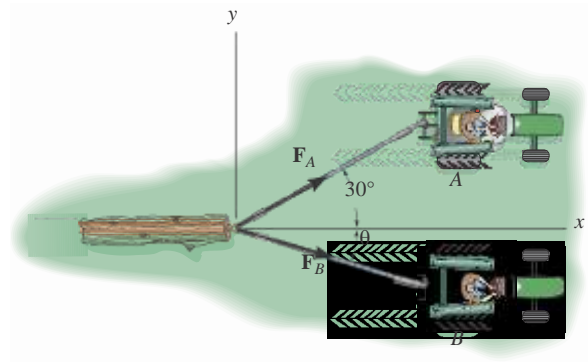

21. The log is being towed by two tractors A and B. Determine the magnitude of the two towing forces $\mathbf{F}_A$ and $\mathbf{F}_B$ if it is required that the resultant force have a magnitude $F_R = 10$ kN and be directed along the x axis. Set $u = 15°$.

Solution

Parallelogram Law: The parallelogram law of addition is shown in Fig. (a).

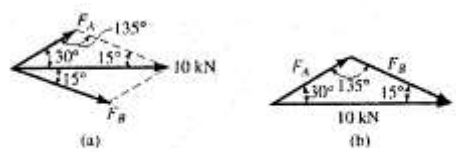

Trigonometry: Using law of sines [Fig. (b)], we have

$$\frac{F_A}{\sin 15} = \frac{10}{\sin 135}$$

$$F_A = 3.66 \text{ kN}$$ **Ans.**

$$\frac{F_B}{\sin 30} = \frac{10}{\sin 135}$$

$$F_B = 7.07 \text{ kN}$$ **Ans.**

Ans:
$F_A = 3.66$ kN
$F_B = 7.07$ kN

© Pearson Education Limited 2017. All rights reserved. This material is protected under all copyright laws as they currently exist.
No portion of this material may be reproduced, in any form or by any means, without permission in writing from the publisher.

2–

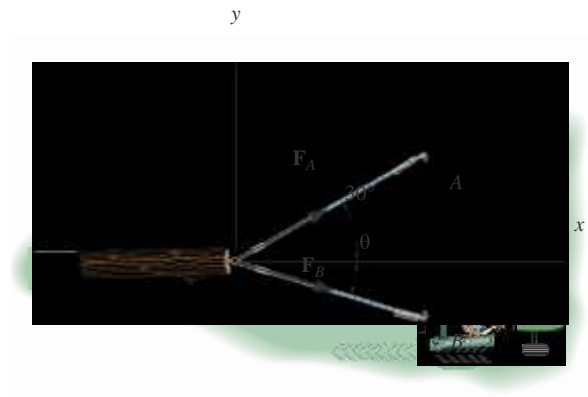

22. If the resultant $\mathbf{F}_R$ of the two forces acting on the log is to be directed along the positive x axis and have a magnitude of 10 kN, determine the angle u of the cable, attached to B such that the force $\mathbf{F}_B$ in this cable is minimum. What is the magnitude of the force in each cable for this situation?

Solution

Parallelogram Law: In order to produce a *minimum* force, $\mathbf{F}_B$, $\mathbf{F}_B$ has to act perpendicular to $\mathbf{F}_A$. The parallelogram law of addition is shown in Fig. (a).

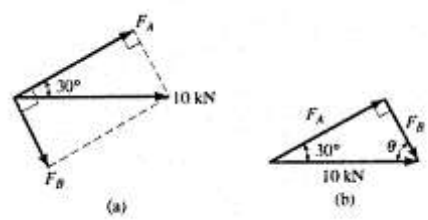

Trigonometry: Fig.(b).

$F_B = 10 \sin 30 = 5.00$ kN **Ans.**

$F_A = 10 \cos 30 = 8.66$ kN **Ans.**

The angle u is

u = 90 – 30 = 60.0 **Ans.**

Ans:
$F_B = 5.00$ kN
$F_A = 8.66$ kN
u = 60.0

© Pearson Education Limited 2017. All rights reserved. This material is protected under all copyright laws as they currently exist.
No portion of this material may be reproduced, in any form or by any means, without permission in writing from the publisher.

2–23.

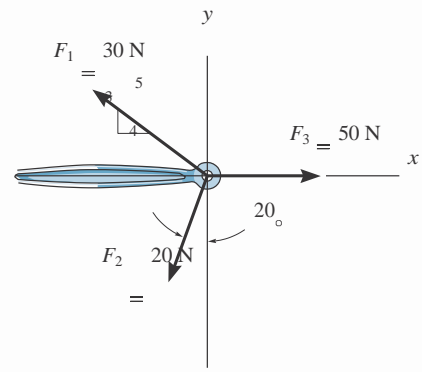

Determine the magnitude and direction of the resultant $\mathbf{F}_R = \mathbf{F}_1 + \mathbf{F}_2 + \mathbf{F}_3$ of the three forces by first finding the resultant $\mathbf{F}' = \mathbf{F}_1 + \mathbf{F}_2$ and then forming $\mathbf{F}_R = \mathbf{F}' + \mathbf{F}_3$.

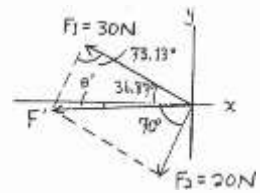

$$F' = \sqrt{(20)^2 + (30)^2 - 2(20)(30)\cos 73.13^\circ} = 30.85 \text{ N}$$

$$\frac{30.85}{\sin 73.13^\circ} = \frac{30}{\sin(70^\circ - u')}; \qquad u' = 1.47^\circ$$

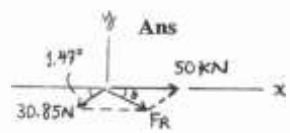

$$F_R = \sqrt{(30.85)^2 + (50)^2 - 2(30.85)(50)\cos 1.47^\circ} = 19.18 = 19.2 \text{ N} \qquad \textbf{Ans.}$$

$$\frac{19.18}{\sin 1.47^\circ} = \frac{30.85}{\sin u}; \qquad u = 2.37^\circ \searrow \qquad \textbf{Ans.}$$

Ans:
$F_R = 19.2$ N
$u = 2.37$ ↘

© Pearson Education Limited 2017. All rights reserved. This material is protected under all copyright laws as they currently exist.
No portion of this material may be reproduced, in any form or by any means, without permission in writing from the publisher.

***2–24.**

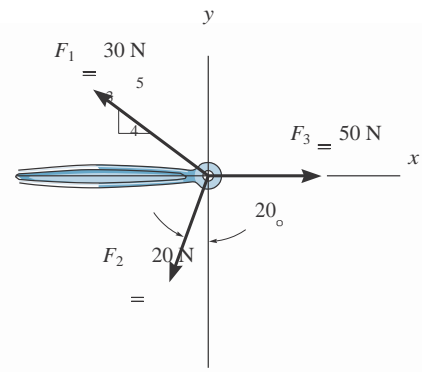

Determine the magnitude and direction of the resultant $\mathbf{F}_R = \mathbf{F}_1 + \mathbf{F}_2 + \mathbf{F}_3$ of the three forces by first finding the resultant $\mathbf{F}' = \mathbf{F}_2 + \mathbf{F}_3$ and then forming $\mathbf{F}_R = \mathbf{F}' + \mathbf{F}_1$.

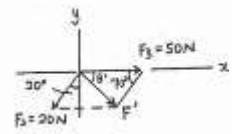

$$F' = \sqrt{(20)^2 + (50)^2 - 2(20)(50)\cos 70^\circ} = 47.07 \text{ N}$$

$$\frac{20}{\sin u'} = \frac{47.07}{\sin 70^\circ}; \qquad u' = 23.53^\circ$$

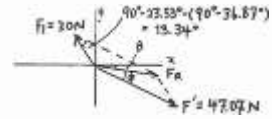

$$F_R = \sqrt{(47.07)^2 + (30)^2 - 2(47.07)(30)\cos 13.34^\circ} = 19.18 = 19.2 \text{ N} \qquad \textbf{Ans.}$$

$$\frac{19.18}{\sin 13.34^\circ} = \frac{30}{\sin f}; \qquad f = 21.15^\circ$$

$$u = 23.53^\circ - 21.15^\circ = 2.37^\circ \searrow \qquad \textbf{Ans.}$$

Ans:
$F_R = 19.2$ N
$u = 2.37^\circ \searrow$

© Pearson Education Limited 2017. All rights reserved. This material is protected under all copyright laws as they currently exist.
No portion of this material may be reproduced, in any form or by any means, without permission in writing from the publisher.

2–25.

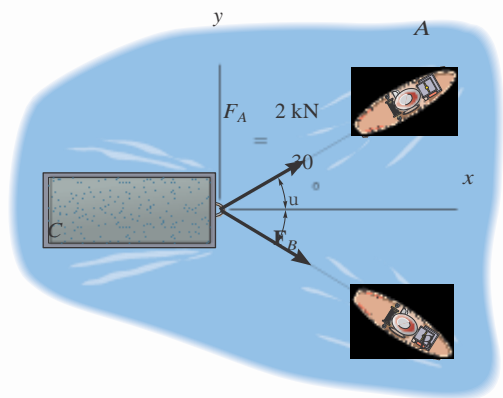

If the resultant force of the two tugboats is 3 kN, directed along the positive x axis, determine the required magnitude of force $\mathbf{F}_B$ and its direction u.

SOLUTION

The parallelogram law of addition and the triangular rule are shown in Figs. *a* and *b*, respectively.

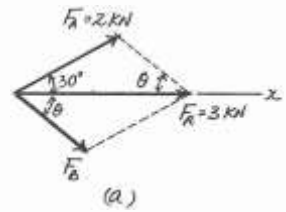

Applying the law of cosines to Fig. *b*,

$$F_B = \sqrt{2^2 + 3^2 - 2(2)(3)\cos 30°}$$

$$= 1.615\text{kN} = 1.61 \text{ kN} \qquad \textbf{Ans.}$$

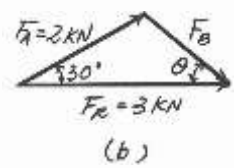

Using this result and applying the law of sines to Fig. *b*, yields

$$\frac{\sin u}{2} = \frac{\sin 30°}{1.615} \qquad u = 38.3° \qquad \textbf{Ans.}$$

Ans:
F_B = 1.61 kN
u = 38.3

© Pearson Education Limited 2017. All rights reserved. This material is protected under all copyright laws as they currently exist.
No portion of this material may be reproduced, in any form or by any means, without permission in writing from the publisher.

2–26.

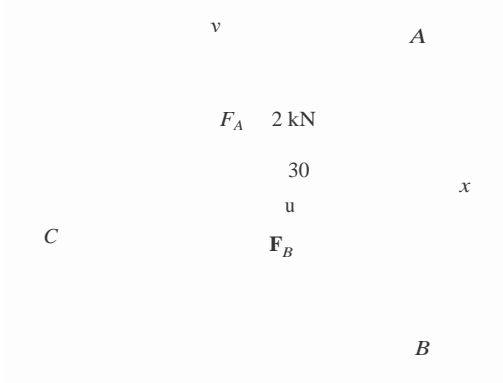

If $F_B = 3$ kN and $u = 45°$, determine the magnitude of the resultant force of the two tugboats and its direction measured clockwise from the positive x axis.

SOLUTION

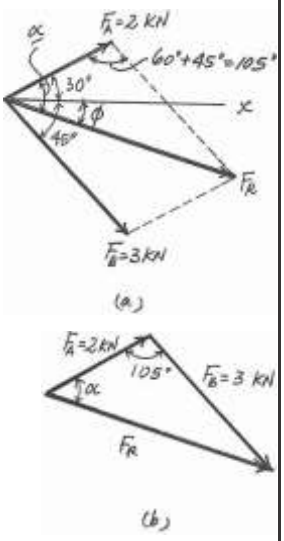

The parallelogram law of addition and the triangular rule are shown in Figs. *a* and *b*, respectively.

Applying the law of cosines to Fig. *b*,

$$F_R = \sqrt{2^2 + 3^2 - 2(2)(3)\cos 105°}$$

$$= 4.013 \text{ kN} = 4.01 \text{ kN} \qquad \textbf{Ans.}$$

Using this result and applying the law of sines to Fig. *b*, yields

$$\frac{\sin a}{3} = \frac{\sin 105°}{4.013} \qquad a = 46.22°$$

Thus, the direction angle f of $\mathbf{F}_R$, measured clockwise from the positive x axis, is

$$f = a - 30° = 46.22° - 30° = 16.2° \qquad \textbf{Ans.}$$

Ans:
$F_R = 4.01$ kN
$f = 16.2$

© Pearson Education Limited 2017. All rights reserved. This material is protected under all copyright laws as they currently exist.
No portion of this material may be reproduced, in any form or by any means, without permission in writing from the publisher.

2–27.

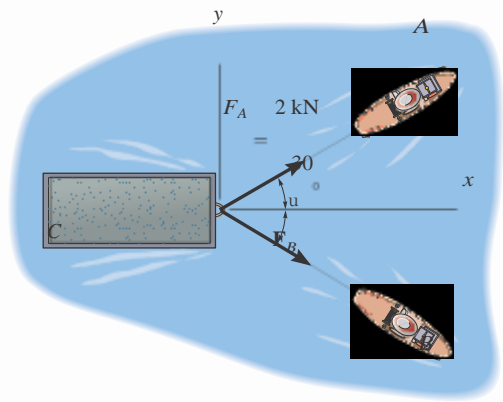

If the resultant force of the two tugboats is required to be directed towards the positive x axis, and F_B is to be a minimum, determine the magnitude of $\mathbf{F}_R$ and $\mathbf{F}_B$ and the angle u.

SOLUTION

For $\mathbf{F}_B$ to be minimum, it has to be directed perpendicular to $\mathbf{F}_R$. Thus,

$$u = 90° \qquad \textbf{Ans.}$$

The parallelogram law of addition and triangular rule are shown in Figs. *a* and *b*, respectively.

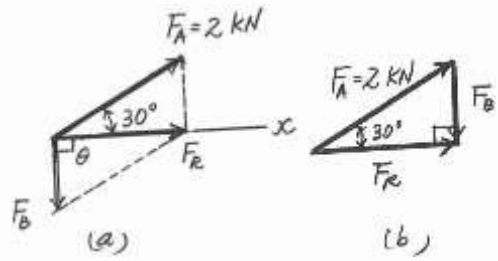

By applying simple trigonometry to Fig. *b*,

$$F_B = 2 \sin 30° = 1 \text{ kN} \qquad \textbf{Ans.}$$

$$F_R = 2 \cos 30° = 1.73 \text{ kN} \qquad \textbf{Ans.}$$

Ans:
u = 90
F_B = 1 kN
F_R = 1.73 kN

© Pearson Education Limited 2017. All rights reserved. This material is protected under all copyright laws as they currently exist.
No portion of this material may be reproduced, in any form or by any means, without permission in writing from the publisher.

***2–28.**

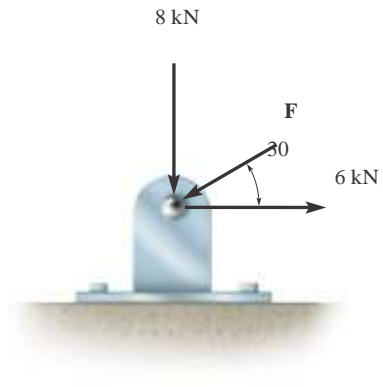

Determine the magnitude of force **F** so that the resultant $\mathbf{F}_R$ of the three forces is as small as possible. What is the minimum magnitude of $\mathbf{F}_R$?.

Solution

Parallelogram Law. The parallelogram laws of addition for 6 kN and 8 kN and then their resultant F and F are shown in Figs. *a* and *b*, respectively. In order for F_R to be minimum, it must act perpendicular to **F**.

Trigonometry. Referring to Fig. *b*,

$$F = \sqrt{6^2 + 8^2} = 10.0 \text{ kN} \qquad u = \tan^{-1}\left(\frac{8}{6}\right) = 53.13 .$$

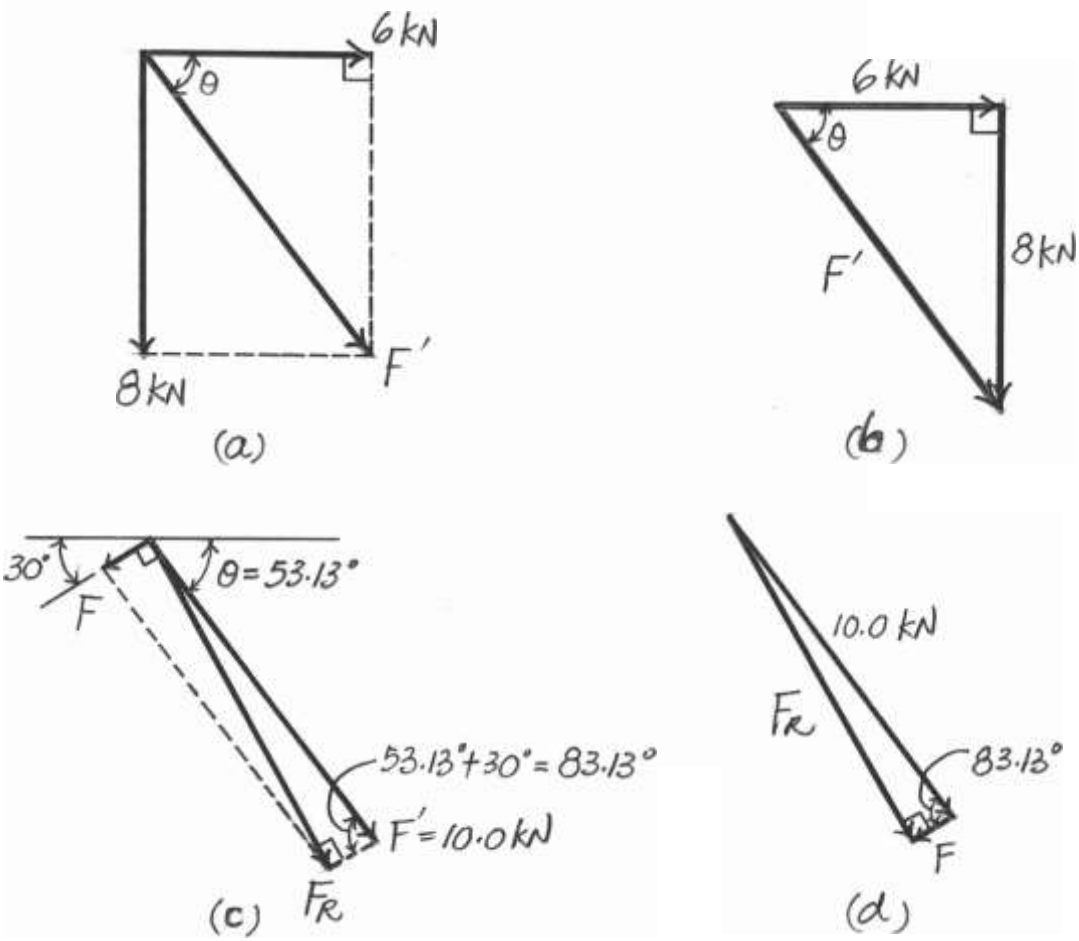

Referring to Figs. *c* and *d*,

$$F_R = 10.0 \sin 83.13 = 9.928 \text{ kN} = 9.93 \text{ kN} \qquad \textbf{Ans.}$$

$$F = 10.0 \cos 83.13 = 1.196 \text{ kN} = 1.20 \text{ kN} \qquad \textbf{Ans.}$$

Ans:
$F_R = 9.93$ kN
$F = 1.20$ kN

© Pearson Education Limited 2017. All rights reserved. This material is protected under all copyright laws as they currently exist.
No portion of this material may be reproduced, in any form or by any means, without permission in writing from the publisher.

2–29.

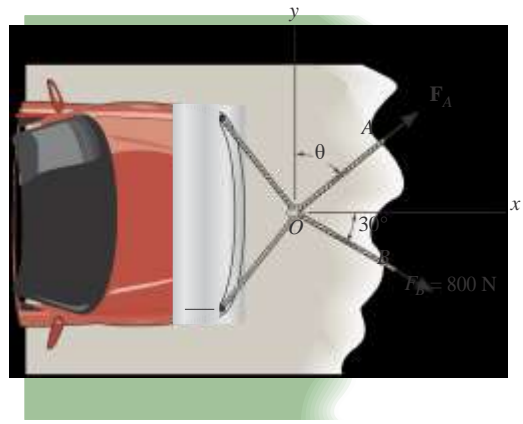

Determine the magnitude and direction u of $\mathbf{F}_A$ so that the resultant force is directed along the positive x axis and has a magnitude of 1250 N.

SOLUTION

$\xrightarrow{+} F_{R_x} = \Sigma F_x;$ $\quad F_{R_x} = F_A \sin u + 800 \cos 30° = 1250$

$+c\ F_{R_y} = \Sigma F_y;$ $\quad F_{R_y} = F_A \cos u - 800 \sin 30° = 0$

$u = 54.3°$ **Ans.**

$F_A = 686$ N **Ans.**

Ans:
u = 54.3
F_A = 686 N

© Pearson Education Limited 2017. All rights reserved. This material is protected under all copyright laws as they currently exist.
No portion of this material may be reproduced, in any form or by any means, without permission in writing from the publisher.

2–30.

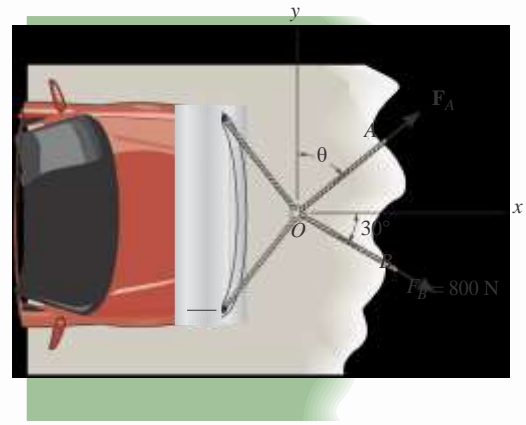

Determine the magnitude and direction, measured counterclockwise from the positive x axis, of the resultant force acting on the ring at O, if $F_A = 750$ N and $\theta = 45°$.

SOLUTION

Scalar Notation: Suming the force components algebraically, we have

$$\xrightarrow{+} F_{R_x} = \Sigma F_x; \qquad F_{R_x} = 750 \sin 45° + 800 \cos 30°$$

$$= 1223.15 \text{ N} \rightarrow$$

$$+\uparrow F_{R_y} = \Sigma F_y; \qquad F_{R_y} = 750 \cos 45° - 800 \sin 30°$$

$$= 130.33 \text{ N} \uparrow$$

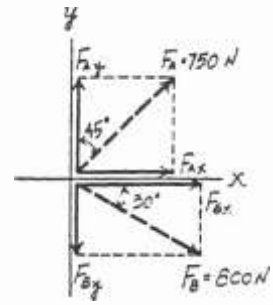

The magnitude of the resultant force $\mathbf{F}_R$ is

$$F_R = \sqrt{F_{R_x}^2 + F_{R_y}^2}$$

$$= \sqrt{1223.15^2 + 130.33^2} = 1230 \text{ N} = 1.23 \text{ kN} \qquad \textbf{Ans.}$$

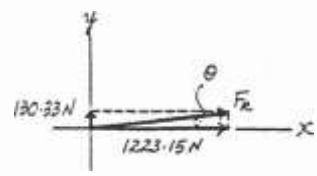

The directional angle θ measured counterclockwise from positive x axis is

$$\theta = \tan^{-1}\frac{F_{R_y}}{F_{R_x}} = \tan^{-1}\left(\frac{130.33}{1223.15}\right) = 6.08° \qquad \textbf{Ans.}$$

Ans:
$F_R = 1.23$ kN
$\theta = 6.08$

© Pearson Education Limited 2017. All rights reserved. This material is protected under all copyright laws as they currently exist.
No portion of this material may be reproduced, in any form or by any means, without permission in writing from the publisher.

2–31.

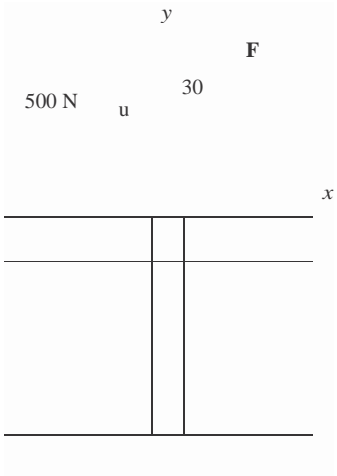

Two forces act on the screw eye. If F = 600 N, determine the magnitude of the resultant force and the angle u if the resultant force is directed vertically upward.

SOLUTION

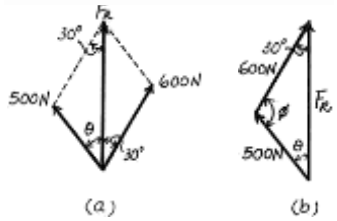

The parallelogram law of addition and triangular rule are shown in Figs. *a* and *b* respectively. Applying law of sines to Fig. *b*,

$$\frac{\sin u}{600} = \frac{\sin 30°}{500}; \quad \sin u = 0.6 \quad u = 36.87° = 36.9° \qquad \textbf{Ans.}$$

Using the result of u,

$$f = 180° - 30° - 36.87° = 113.13°$$

Again, applying law of sines using the result of f,

$$\frac{F_R}{\sin 113.13°} = \frac{500}{\sin 30°}; \quad F_R = 919.61 \text{ N} = 920 \text{ N} \qquad \textbf{Ans.}$$

Ans:
u = 36.9
u = 920 N

© Pearson Education Limited 2017. All rights reserved. This material is protected under all copyright laws as they currently exist.
No portion of this material may be reproduced, in any form or by any means, without permission in writing from the publisher.

***2–32.**

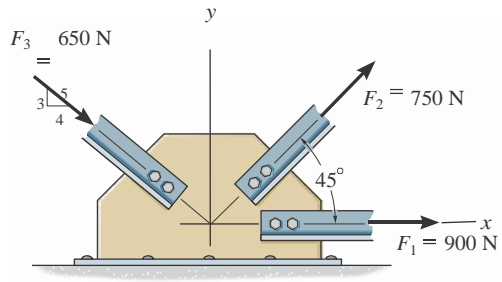

Resolve each force acting on the *gusset plate* into its x and y components, and express each force as a Cartesian vector.

SOLUTION

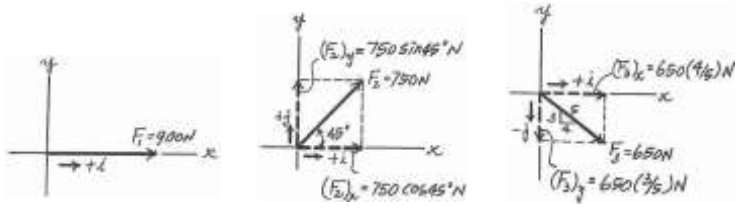

$\mathbf{F}_1 = \{900(+\mathbf{i})\} = \{900\mathbf{i}\}$ N **Ans.**

$\mathbf{F}_2 = \{750 \cos 45°(+\mathbf{i}) + 750 \sin 45°(+\mathbf{j})\}$ N

$= \{530\mathbf{i} + 530\mathbf{j}\}$ N **Ans.**

$\mathbf{F}_3 = \left\{650\left(\frac{4}{5}\right)(+\mathbf{i}) + 650\left(\frac{3}{5}\right)(-\mathbf{j})\right\}$ N

$= \{520\,\mathbf{i} - 390\mathbf{j})\}$ N **Ans.**

Ans:
$\mathbf{F}_1 = 5900\mathbf{i}6$ N
$\mathbf{F}_2 = 5530\mathbf{i} + 530\mathbf{j}6$ N
$\mathbf{F}_3 = 5520\mathbf{i} - 390\mathbf{j}6$ N

© Pearson Education Limited 2017. All rights reserved. This material is protected under all copyright laws as they currently exist.
No portion of this material may be reproduced, in any form or by any means, without permission in writing from the publisher.

2–33.

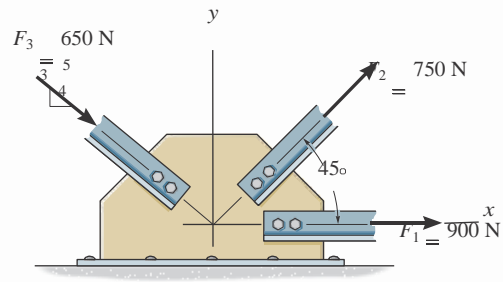

Determine the magnitude of the resultant force acting on the plate and its direction, measured counterclockwise from the positive x axis.

SOLUTION

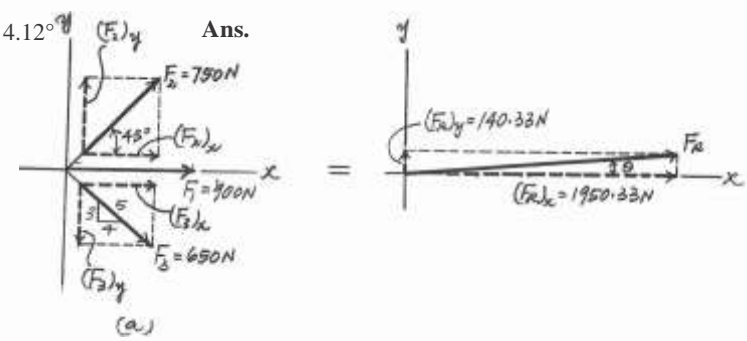

Rectangular Components: By referring to Fig. *a*, the x and y components of $\mathbf{F}_1$, $\mathbf{F}_2$, and $\mathbf{F}_3$ can be written as

$$(F_1)_x = 900 \text{ N} \qquad (F_1)_y = 0$$

$$(F_2)_x = 750 \cos 45° = 530.33 \text{ N} \qquad (F_2)_y = 750 \sin 45° = 530.33 \text{ N}$$

$$(F_3)_x = 650\left(\frac{4}{5}\right) = 520 \text{ N} \qquad (F_3)_y = 650\left(\frac{3}{5}\right) = 390 \text{ N}$$

Resultant Force: Summing the force components algebraically along the x and y axes, we have

$$\overset{+}{\rightarrow} \Sigma(F_R)_x = \Sigma F_x; \qquad (F_R)_x = 900 + 530.33 + 520 = 1950.33 \text{ N} \rightarrow$$

$$+\uparrow \Sigma(F_R)_y = \Sigma F_y; \qquad (F_R)_y = 530.33 - 390 = 140.33 \text{ N} \uparrow$$

The magnitude ~~of the resultant~~ force ~~$\mathbf{F}_R$ is~~

$$F_R = \sqrt{(F_R)_x^2 + (F_R)_y^2} = \sqrt{1950.33^2 + 140.33^2} = 1955 \text{ N} = 1.96 \text{ kN} \quad \textbf{Ans.}$$

The direction angle θ of $\mathbf{F}_R$, measured clockwise from the positive x axis, is

$$\theta = \tan^{-1}\left(\frac{(F_R)_y}{(F_R)_x}\right) = \tan^{-1}\left(\frac{140.33}{1950.33}\right) = 4.12° \quad \textbf{Ans.}$$

Ans:

© Pearson Education Limited 2017. All rights reserved. This material is protected under all copyright laws as they currently exist.
No portion of this material may be reproduced, in any form or by any means, without permission in writing from the publisher.

$F_R = 1.96\ \text{kN}$
$u = 4.12$

© Pearson Education Limited 2017. All rights reserved. This material is protected under all copyright laws as they currently exist.
No portion of this material may be reproduced, in any form or by any means, without permission in writing from the publisher.

2–34.

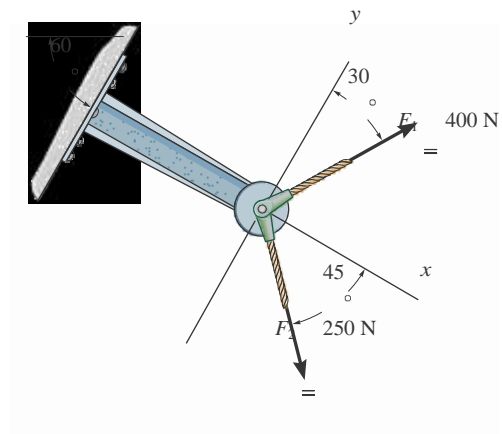

Resolve $\mathbf{F}_1$ and $\mathbf{F}_2$ into their x and y components.

SOLUTION

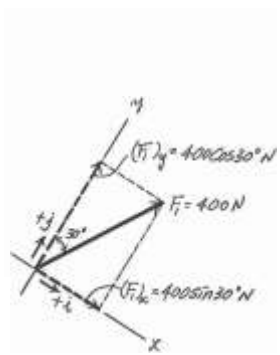

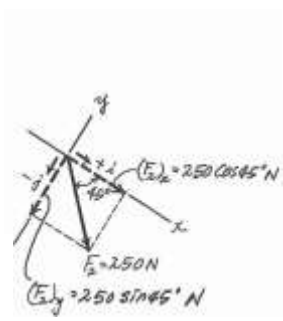

$$\mathbf{F}_1 = \{400 \sin 30°(+\mathbf{i}) + 400 \cos 30°(+\mathbf{j})\}\text{ N}$$

$$= \{200\mathbf{i} + 346\mathbf{j}\}\text{ N}$$ **Ans.**

$$\mathbf{F}_2 = \{250 \cos 45°(+\mathbf{i}) + 250 \sin 45°(-\mathbf{j})\}\text{ N}$$

$$= \{177\mathbf{i} - 177\mathbf{j}\}\text{ N}$$ **Ans.**

Ans:
$\mathbf{F}_1 = 5200\mathbf{i} + 346\mathbf{j}6$ N
$\mathbf{F}_2 = 5177\mathbf{i} - 177\mathbf{j}6$ N

© Pearson Education Limited 2017. All rights reserved. This material is protected under all copyright laws as they currently exist.
No portion of this material may be reproduced, in any form or by any means, without permission in writing from the publisher.

2–35.

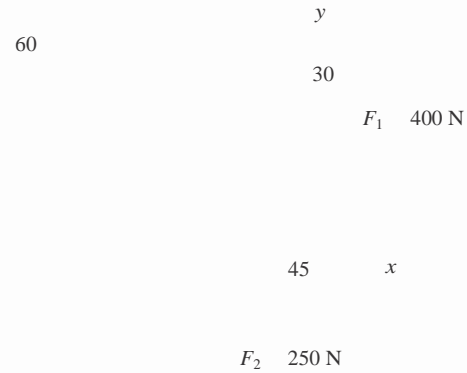

Determine the magnitude of the resultant force and its direction measured counterclockwise from the positive x axis.

SOLUTION

Rectangular Components: By referring to Fig. *a*, the x and y components of $\mathbf{F}_1$ and $\mathbf{F}_2$ can be written as

$$(F_1)_x = 400 \sin 30° = 200 \text{ N} \qquad (F_1)_y = 400 \cos 30° = 346.41 \text{ N}$$

$$(F_2)_x = 250 \cos 45° = 176.78 \text{ N} \qquad (F_2)_y = 250 \sin 45° = 176.78 \text{ N}$$

Resultant Force: Summing the force components algebraically along the x and y axes, we have

$$\overset{+}{=} \Sigma(F_R)_x = \Sigma F_x; \qquad (F_R)_x = 200 + 176.78 = 376.78 \text{ N} \qquad \textbf{Ans.}$$

$$+\uparrow \Sigma(F_R)_y = \Sigma F_y; \qquad (F_R)_y = 346.41 - 176.78 = 169.63 \text{ N} \uparrow$$

The magnitude of the resultant force $\mathbf{F}_R$ is

$$F_R = \sqrt{(F_R)_x^2 + (F_R)_y^2} = \sqrt{376.78^2 + 169.63^2} = 413 \text{ N} \qquad \textbf{Ans.}$$

The direction angle θ of $\mathbf{F}_R$, Fig. *b*, measured counterclockwise from the positive axis, is

$$\theta = \tan^{-1}\left(\frac{(F_R)_y}{(F_R)_x}\right) = \tan^{-1}\left(\frac{169.63}{376.78}\right) = 24.2° \qquad \textbf{Ans.}$$

Ans:
$F_R = 413$ N
$\theta = 24.2$

© Pearson Education Limited 2017. All rights reserved. This material is protected under all copyright laws as they currently exist.
No portion of this material may be reproduced, in any form or by any means, without permission in writing from the publisher.

***2–36.**

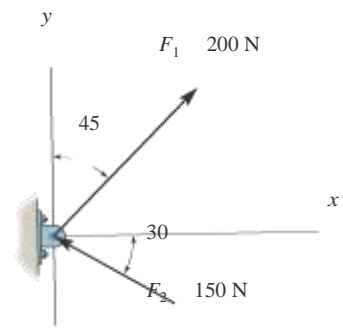

Determine the magnitude of the resultant force and its direction, measured counterclockwise from the positive x axis.

SOLUTION

$+\mathsf{R}\ F_{Rx} = \Sigma F_x; \qquad F_{Rx} = -150\cos 30° + 200\sin 45° = 11.518\ \text{N}$

$\mathsf{Q}+F_{Ry} = \Sigma F_y; \qquad F_{Ry} = 150\sin 30° + 200\cos 45° = 216.421\ \text{N}$

$F_R = \sqrt{(11.518)^2 + (216.421)^2} = 217\ \text{N}$ **Ans.**

$u = \tan^{-1}\left(\frac{216.421}{11.518}\right) = 87.0°$ **Ans.**

Ans:
$F_R = 217$ N
$u = 87.0$

© Pearson Education Limited 2017. All rights reserved. This material is protected under all copyright laws as they currently exist.
No portion of this material may be reproduced, in any form or by any means, without permission in writing from the publisher.

2–37.

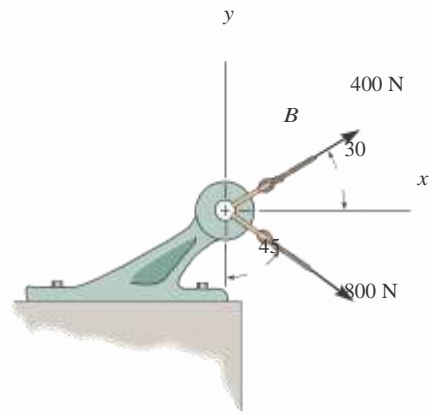

Determine the magnitude of the resultant force and its direction, measured clockwise from the positive x axis.

Solution

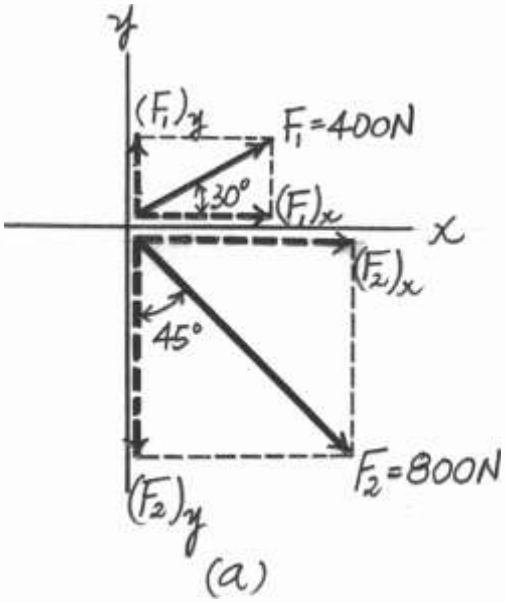

Scalar Notation. Summing the force components along x and y axes by referring to Fig. a,

$$\overset{+}{\rightarrow} (F_R)_x = F_x; \quad (F_R)_x = 400\cos 30 + 800\sin 45 = 912.10\text{ N} \rightarrow$$

$$+\uparrow (F_R)_y = F_y; \quad (F_R)_y = 400\sin 30 - 800\cos 45 = -365.69\text{ N} = 365.69\text{ N}\downarrow$$

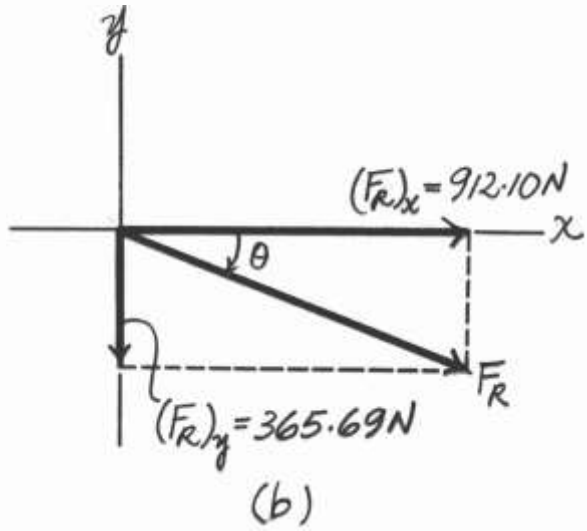

Referring to Fig. b, the magnitude of the resultant force is

$$F_R = \sqrt{(F_R)_x^2 + (F_R)_y^2} = \sqrt{912.10^2 + 365.69^2} = 982.67\text{ N} = 983\text{ N} \qquad \textbf{Ans.}$$

And its directional angle θ measured clockwise from the positive x axis is

$$\theta = \tan^{-1}\left(\frac{(F_R)_y}{(F_R)_x}\right) = \tan^{-1}\left(\frac{365.69}{912.10}\right) = 21.84 = 21.8 \qquad \textbf{Ans.}$$

Ans:
$F_R = 983$ N
$\theta = 21.8$

© Pearson Education Limited 2017. All rights reserved. This material is protected under all copyright laws as they currently exist.
No portion of this material may be reproduced, in any form or by any means, without permission in writing from the publisher.

2-38.

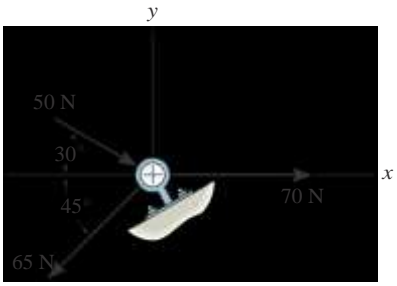

Determine the magnitude of the resultant force and its direction, measured clockwise from the positive x axis.

Solution

Given:

F_1 70 N

F_2 50 N

F_3 65 N

30

45

$F_{Rx} = F_x; \quad F_{RX} \quad F_1 \quad F_2 \cos \quad F_3 \cos$

$F_{Ry} = F_y; \quad F_{RY} \quad F_2 \sin \quad F_3 \sin$

$F_R \quad \sqrt{F_{RX}^2 \quad F_{RY}^2}$

$\text{atan}\frac{|F_{RY}|}{|F_{RX}|}$

F_R 97.8 N **Ans.**

46.5 **Ans.**

Ans:
F_R = 97.8 N
u = 46.5

© Pearson Education Limited 2017. All rights reserved. This material is protected under all copyright laws as they currently exist.
No portion of this material may be reproduced, in any form or by any means, without permission in writing from the publisher.

2–39.

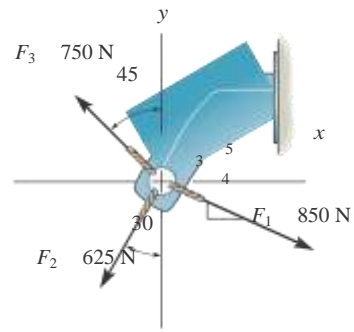

Express $\mathbf{F}_1$, $\mathbf{F}_2$, and $\mathbf{F}_3$ as Cartesian vectors.

SOLUTION

$$\mathbf{F}_1 = \frac{4}{5}(850)\,\mathbf{i} - \frac{3}{5}(850)\,\mathbf{j}$$

$$= \{680\,\mathbf{i} - 510\,\mathbf{j}\}\text{ N}$$ **Ans.**

$$\mathbf{F}_2 = -625\sin 30°\,\mathbf{i} - 625\cos 30°\,\mathbf{j}$$

$$= \{-312\,\mathbf{i} - 541\,\mathbf{j}\}\text{ N}$$ **Ans.**

$$\mathbf{F}_3 = -750\sin 45°\,\mathbf{i} + 750\cos 45°\,\mathbf{j}$$

$$= \{-530\,\mathbf{i} + 530\,\mathbf{j}\}\text{ N}$$ **Ans.**

Ans:
$\mathbf{F}_1 = \{680\mathbf{i} - 510\mathbf{j}\}$ N
$\mathbf{F}_2 = \{-312\mathbf{i} - 541\mathbf{j}\}$ N
$\mathbf{F}_3 = \{-530\mathbf{i} + 530\mathbf{j}\}$ N

© Pearson Education Limited 2017. All rights reserved. This material is protected under all copyright laws as they currently exist.
No portion of this material may be reproduced, in any form or by any means, without permission in writing from the publisher.

***2–40.**

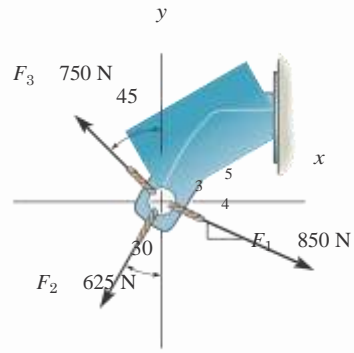

Determine the magnitude of the resultant force and its direction measured counterclockwise from the positive x axis.

SOLUTION

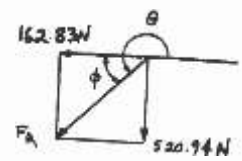

$\pm F_{Rx} = \Sigma F_x$; $F_{Rx} = \frac{4}{5}(850) - 625 \sin 30° - 750 \sin 45° = -162.83$ N

$+\uparrow F_{Ry} = \Sigma F_y$; $F_{Ry} = -\frac{3}{5}(850) - 625 \cos 30° + 750 \cos 45° = -520.94$ N

$F_R = \sqrt{(-162.83)^2 + (-520.94)^2} = 546$ N **Ans.**

$\phi = \tan^{-1}\left(\frac{520.94}{162.83}\right) = 72.64°$

$u = 180° + 72.64° = 253°$ **Ans.**

Ans:
$F_R = 546$ N
$u = 253$

© Pearson Education Limited 2017. All rights reserved. This material is protected under all copyright laws as they currently exist.
No portion of this material may be reproduced, in any form or by any means, without permission in writing from the publisher.

2–41.

Determine the magnitude and direction u of the resultant force $\mathbf{F}_R$. Express the result in terms of the magnitudes of the components $\mathbf{F}_1$ and $\mathbf{F}_2$ and the angle $\mathbf{f}$.

SOLUTION

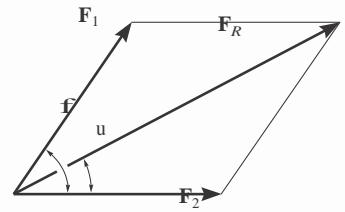

$$F_R^2 = F_1^2 + F_2^2 - 2F_1F_2 \cos(180° - \mathbf{f})$$

Since $\cos(180° - \mathbf{f}) = -\cos \mathbf{f}$,

$$F_R = \sqrt{F_1^2 + F_2^2 + 2F_1F_2 \cos \mathbf{f}}$$ **Ans.**

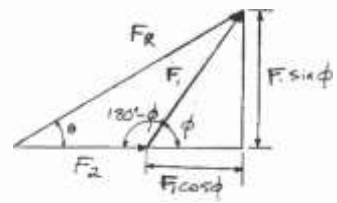

From the figure,

$$\tan u = \frac{F_1 \sin \mathbf{f}}{F_2 + F_1 \cos \mathbf{f}}$$

$$u = \tan^{-1}\left(\frac{F_1 \sin \mathbf{f}}{F_2 + F_1 \cos \mathbf{f}}\right)$$ **Ans.**

Ans:
$F_R = \sqrt{F_1^2 + F_2^2 + 2F_1F_2 \cos \mathbf{f}}$
$u = \tan^{-1}\left(\frac{F_1 \sin \mathbf{f}}{F_2 + F_1 \cos \mathbf{f}}\right)$

© Pearson Education Limited 2017. All rights reserved. This material is protected under all copyright laws as they currently exist.
No portion of this material may be reproduced, in any form or by any means, without permission in writing from the publisher.

2–42.

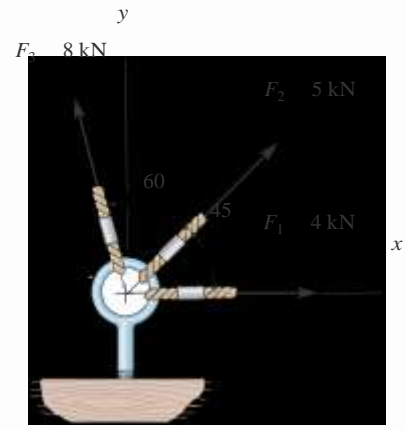

Determine the magnitude of the resultant force and its direction, measured counterclockwise from the positive x axis.

Solution

Scalar Notation. Summing the force components along x and y axes algebraically by referring to Fig. a,

$$\xrightarrow{+} (F_R)_x = F_x; \qquad (F_R)_x = 4 + 5\cos 45 - 8\sin 15 = 5.465 \text{ kN} \rightarrow$$

$$+\uparrow (F_R)_y = F_y; \qquad (F_R)_y = 5\sin 45 + 8\cos 15 = 11.263 \text{ kN} \uparrow$$

By referring to Fig. b, the magnitude of the resultant force $\mathbf{F}_R$ is

$$F_R = \sqrt{(F_R)_x^2 + (F_R)_y^2} = \sqrt{5.465^2 + 11.263^2} = 12.52 \text{ kN} = 12.5 \text{ kN} \qquad \textbf{Ans.}$$

And the directional angle θ of $\mathbf{F}_R$ measured counterclockwise from the positive x axis is

$$\theta = \tan^{-1}\left(\frac{(F_R)_y}{(F_R)_x}\right) = \tan^{-1}\left(\frac{11.263}{5.465}\right) = 64.12 = 64.1 \qquad \textbf{Ans.}$$

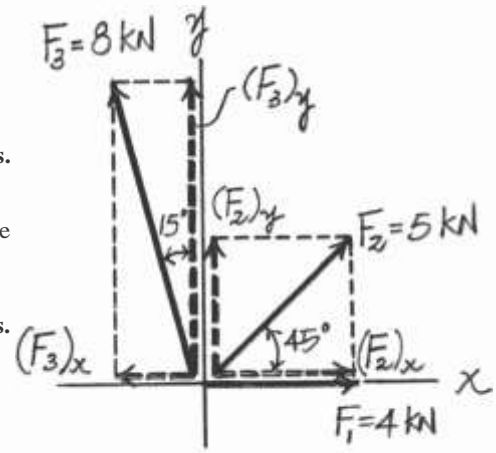

(a)

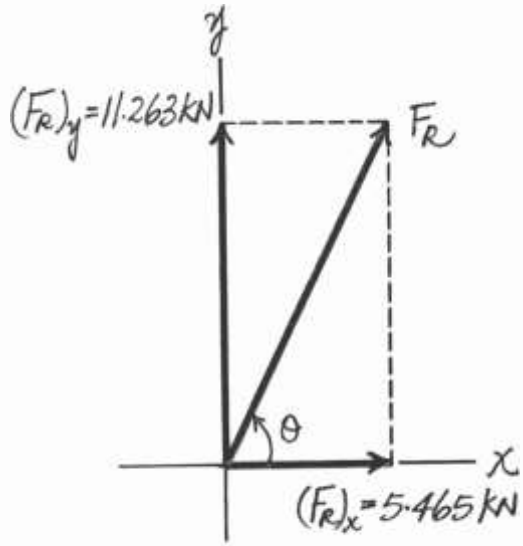

(b)

Ans:
$F_R = 12.5$ kN
$\theta = 64.1$

© Pearson Education Limited 2017. All rights reserved. This material is protected under all copyright laws as they currently exist.
No portion of this material may be reproduced, in any form or by any means, without permission in writing from the publisher.

2–43.

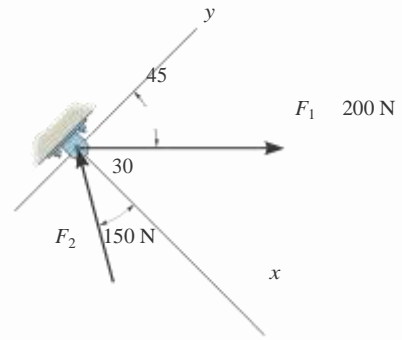

Determine the x and y components of $\mathbf{F}_1$ and $\mathbf{F}_2$.

SOLUTION

$F_{1x} = 200 \sin 45° = 141 \text{ N}$ **Ans.**

$F_{1y} = 200 \cos 45° = 141 \text{ N}$ **Ans.**

$F_{2x} = -150 \cos 30° = -130 \text{ N}$ **Ans.**

$F_{2y} = 150 \sin 30° = 75 \text{ N}$ **Ans.**

Ans:
$F_{1x} = 141 \text{ N}$
$F_{1y} = 141 \text{ N}$
$F_{2x} = -130 \text{ N}$
$F_{2y} = 75 \text{ N}$

© Pearson Education Limited 2017. All rights reserved. This material is protected under all copyright laws as they currently exist.
No portion of this material may be reproduced, in any form or by any means, without permission in writing from the publisher.

***2–44.**

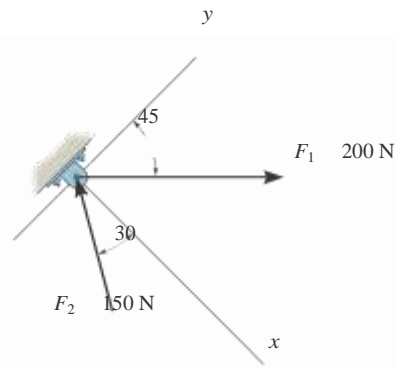

Determine the magnitude of the resultant force and its direction, measured counterclockwise from the positive x axis.

SOLUTION

$+\mathrm{R}\ F_{Rx} = \Sigma F_x; \qquad F_{Rx} = -150\cos 30° + 200\sin 45° = 11.518\ \mathrm{N}$

$\mathrm{Q}+F_{Ry} = \Sigma F_y; \qquad F_{Ry} = 150\sin 30° + 200\cos 45° = 216.421\ \mathrm{N}$

$F_R = \sqrt{(11.518)^2 + (216.421)^2} = 217\ \mathrm{N}$ **Ans.**

$u = \tan^{-1}\left(\frac{216.421}{11.518}\right) = 87.0°$ **Ans.**

Ans:
$F_R = 217\ \mathrm{N}$
$u = 87.0°$

© Pearson Education Limited 2017. All rights reserved. This material is protected under all copyright laws as they currently exist.
No portion of this material may be reproduced, in any form or by any means, without permission in writing from the publisher.

2–45.

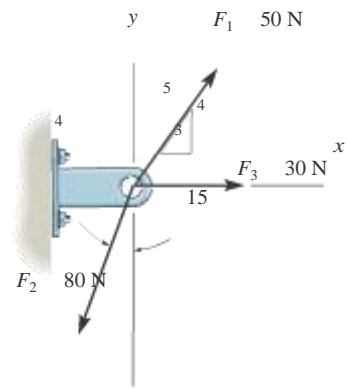

Express each of the three forces acting on the support in Cartesian vector form and determine the magnitude of the resultant force and its direction, measured clockwise from positive x axis.

Solution

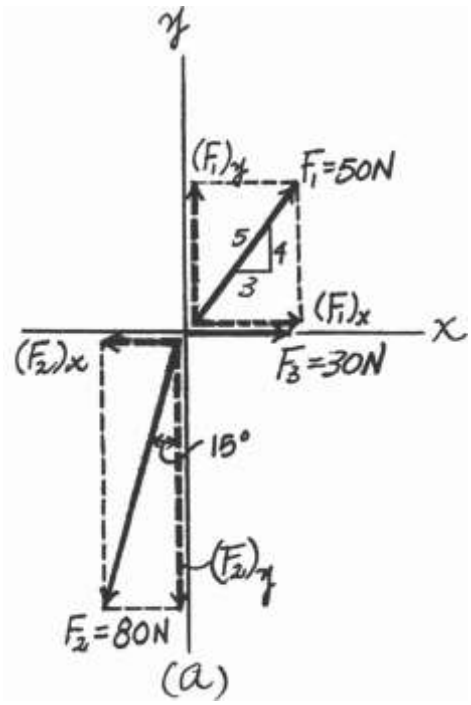

Cartesian Notation. Referring to Fig. a,

$$\mathbf{F}_1 = (F_1)_x\,\mathbf{i} + (F_1)_y\,\mathbf{j} = 50\left(\frac{3}{5}\right)\mathbf{i} + 50\left(\frac{4}{5}\right)\mathbf{j} = \{30\,\mathbf{i} + 40\,\mathbf{j}\}\text{ N} \qquad \textbf{Ans.}$$

$$\mathbf{F}_2 = -(F_2)_x\,\mathbf{i} - (F_2)_y\,\mathbf{j} = -80\sin 15^\circ\,\mathbf{i} - 80\cos 15^\circ\,\mathbf{j}$$
$$= \{-20.71\,\mathbf{i} - 77.27\,\mathbf{j}\}\text{ N}$$
$$= \{-20.7\,\mathbf{i} - 77.3\,\mathbf{j}\}\text{ N} \qquad \textbf{Ans.}$$

$$F_3 = (F_3)_x\,\mathbf{i} = \{30\,\mathbf{i}\} \qquad \textbf{Ans.}$$

Thus, the resultant force is

$$\mathbf{F}_R = \mathbf{F}; \qquad \mathbf{F}_R = \mathbf{F}_1 + \mathbf{F}_2 + \mathbf{F}_3$$
$$= (30\mathbf{i} + 40\,\mathbf{j}) + (-20.71\mathbf{i} - 77.27\mathbf{j}) + 30\mathbf{i}$$
$$= \{39.29\,\mathbf{i} - 37.27\,\mathbf{j}\}\text{ N}$$

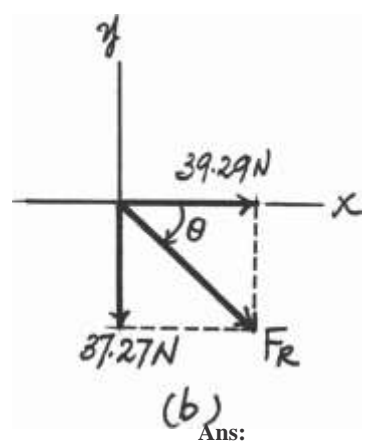

Referring to Fig. b, the magnitude of $\mathbf{F}_R$ is

$$F_R = \sqrt{39.29^2 + 37.27^2} = 54.16\text{ N} = 54.2\text{ N} \qquad \textbf{Ans.}$$

And its directional angle θ measured clockwise from the positive x axis is

$$\theta = \tan^{-1}\left(\frac{37.27}{39.29}\right) = 43.49^\circ = 43.5^\circ \qquad \textbf{Ans.}$$

Ans:
$\mathbf{F}_1 = \{30\mathbf{i} + 40\mathbf{j}\}$ N
$\mathbf{F}_2 = \{-20.7\,\mathbf{i} - 77.3\,\mathbf{j}\}$ N
$\mathbf{F}_3 = \{30\,\mathbf{i}\}$
$F_R = 54.2$ N
$\theta = 43.5^\circ$

© Pearson Education Limited 2017. All rights reserved. This material is protected under all copyright laws as they currently exist.
No portion of this material may be reproduced, in any form or by any means, without permission in writing from the publisher.

2–46.

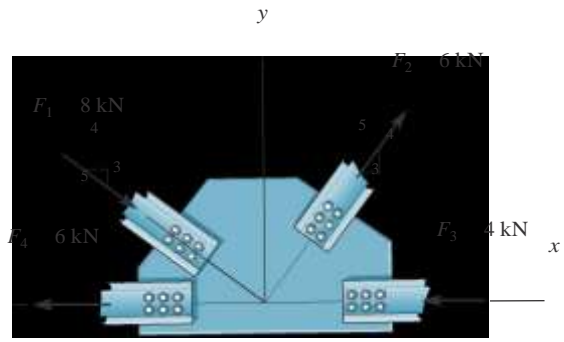

Determine the x and y components of each force acting on the *gusset plate* of a bridge truss. Show that the resultant force is zero.

Solution

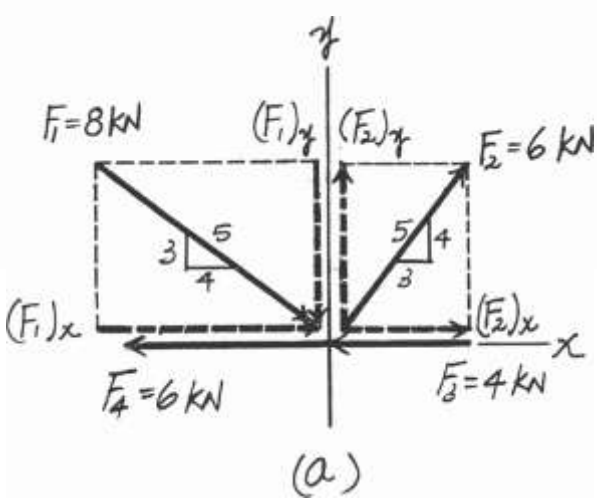

Scalar Notation. Referring to Fig. *a*, the x and y components of each forces are

$$(F_1)_x = 8\left(\frac{4}{5}\right) = 6.40\text{ kN} \rightarrow \qquad \textbf{Ans.}$$

$$(F_1)_y = 8\left(\frac{3}{5}\right) = 4.80\text{ kN T} \qquad \textbf{Ans.}$$

$$(F_2)_x = 6\left(\frac{3}{5}\right) = 3.60\text{ kN} \rightarrow \qquad \textbf{Ans.}$$

$$(F_2)_y = 6\left(\frac{4}{5}\right) = 4.80\text{ kN c} \qquad \textbf{Ans.}$$

$$(F_3)_x = 4\text{ kN} \leftarrow \qquad \textbf{Ans.}$$

$$(F_3)_y = 0 \qquad \textbf{Ans.}$$

$$(F_4)_x = 6\text{ kN} \leftarrow \qquad \textbf{Ans.}$$

$$(F_4)_y = 0 \qquad \textbf{Ans.}$$

Summing these force components along x and y axes algebraically,

$$\overset{+}{\rightarrow} (F_R)_x = F_x; \qquad (F_R)_x = 6.40 + 3.60 - 4 - 6 = 0$$

$$+\text{c}\,(F_R)_y = F_y; \qquad (F_R)_y = 4.80 - 4.80 = 0$$

Thus,

$$F_R = \sqrt{(F_R)_x^2 + (F_R)_y^2} = \sqrt{0^2 + 0^2} = 0 \qquad \textbf{(Q.E.D)}$$

Ans:
$(F_1)_x = 6.40\text{ kN} \rightarrow$
$(F_1)_y = 4.80\text{ kN T}$
$(F_2)_x = 3.60\text{ kN} \rightarrow$
$(F_2)_y = 4.80\text{ kN c}$
$(F_3)_x = 4\text{ kN} \leftarrow$
$(F_3)_y = 0$
$(F_4)_x = 6\text{ kN} \leftarrow$
$(F_4)_y = 0$

© Pearson Education Limited 2017. All rights reserved. This material is protected under all copyright laws as they currently exist.
No portion of this material may be reproduced, in any form or by any means, without permission in writing from the publisher.

2–47.

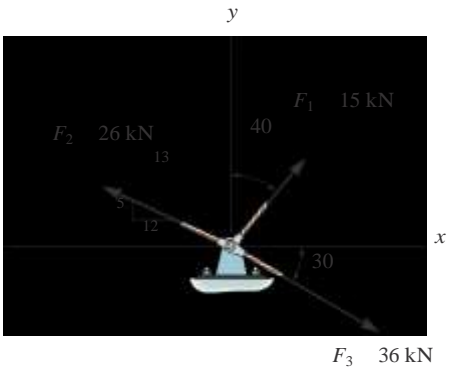

Express $\mathbf{F}_1$, $\mathbf{F}_2$, and $\mathbf{F}_3$ as Cartesian vectors.

Solution

$\mathbf{F}_1 = \{15 \sin 40\ \mathbf{i} + 15 \cos 40\ \mathbf{j}\}$ kN

$= \{9.6\mathbf{i} + 11.49\mathbf{j}\}$ kN **Ans.**

$\mathbf{F}_2 = -26(12>13)\mathbf{i} + 26(5>13)\mathbf{j}$

$= \{-24\mathbf{i} + 10\mathbf{j}\}$ kN **Ans.**

$\mathbf{F}_3 = 36 \cos 30\ \mathbf{i} - 36 \sin 30\ \mathbf{j}$

$= \{31.2\mathbf{i} + 18\mathbf{j}\}$ kN **Ans.**

Ans:

$\mathbf{F}_1 = \{9.64\mathbf{i} + 11.5\mathbf{j}\}$ kN
$\mathbf{F}_2 = \{-24\mathbf{i} + 10\mathbf{j}\}$ kN
$\mathbf{F}_3 = \{31.2\mathbf{i} - 18\mathbf{j}\}$ kN

© Pearson Education Limited 2017. All rights reserved. This material is protected under all copyright laws as they currently exist.
No portion of this material may be reproduced, in any form or by any means, without permission in writing from the publisher.

***2–48.**

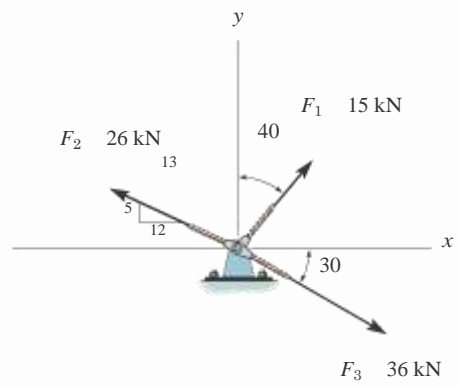

Determine the magnitude of the resultant force and its direction measured counterclockwise from the positive x axis.

SOLUTION

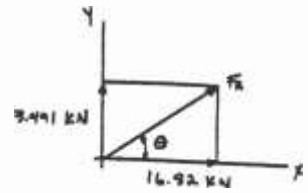

$\overset{+}{=} F_{Rx} = \Sigma F_x ; \qquad F_{Rx} = 15 \sin 40° - \frac{12}{13}(26) + 36 \cos 30° = 16.82 \text{ kN}$

$+\circlearrowleft F_{Ry} = \Sigma F_y ; \qquad F_{Ry} = 15 \cos 40° + \frac{5}{13}(26) - 36 \sin 30° = 3.491 \text{ kN}$

$F_R = \sqrt{(16.82)^2 + (3.491)^2} = 17.2 \text{ kN}$ **Ans.**

$u = \tan^{-1}\left(\frac{3.491}{16.82}\right) = 11.7°$ **Ans.**

Also,

$\mathbf{F}_1 = \{15 \sin 40° \mathbf{i} + 15 \cos 40° \mathbf{j}\} \text{ kN} = \{9.64\mathbf{i} + 11.5\mathbf{j}\} \text{ kN}$

$\mathbf{F}_2 = \left\{-\frac{12}{13}(26)\mathbf{i} + \frac{5}{13}(26)\mathbf{j}\right\} \text{ kN} = \{-24\mathbf{i} + 10\mathbf{j}\} \text{ kN}$

$\mathbf{F}_3 = \{36 \cos 30°\mathbf{i} - 36 \sin 30°\mathbf{j}\} \text{ kN} = \{31.2\mathbf{i} - 18\mathbf{j}\} \text{ kN}$

$\mathbf{F}_R = \mathbf{F}_1 + \mathbf{F}_2 + \mathbf{F}_3$

$= \{9.64\mathbf{i} + 11.5\mathbf{j}\} + \{-24\mathbf{i} + 10\mathbf{j}\} + \{31.2\mathbf{i} - 18\mathbf{j}\}$

$= \{16.8\mathbf{i} + 3.49\mathbf{j}\} \text{ kN}$

Ans:
$F_R = 17.2$ kN, $u = 11.7$

© Pearson Education Limited 2017. All rights reserved. This material is protected under all copyright laws as they currently exist.
No portion of this material may be reproduced, in any form or by any means, without permission in writing from the publisher.

2–49.

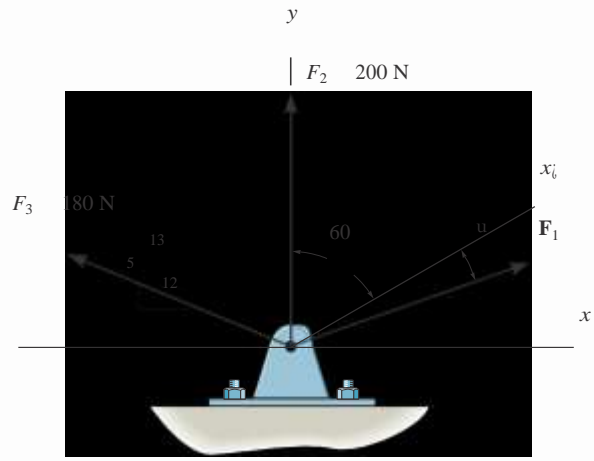

If $F_1 = 300$ N and u = 10°, determine the magnitude and direction, measured counterclockwise from the positive x¿ axis, of the resultant force acting on the bracket.

SOLUTION

± $F_{Rx} = \Sigma F_x$; $F_{Rx} = 300 \sin 70° - \frac{12}{13}(180) = 115.8$ N

+ c $F_{Ry} = \Sigma F_y$; $F_{Ry} = 300 \cos 70° + 200 + \frac{5}{13}(180) = 371.8$ N

$F_R = 2(115.8)^2 + (371.8)^2 = 389$ N **Ans.**

f = $\tan^{-1}\left(\frac{371.8}{115.8}\right) = 72.71°$ au **Ans.**

f¿ = 72.71° − 30° = 42.7°

Ans:
$F_R = 389$ N
f = 42.7

© Pearson Education Limited 2017. All rights reserved. This material is protected under all copyright laws as they currently exist.
No portion of this material may be reproduced, in any form or by any means, without permission in writing from the publisher.

2–50.

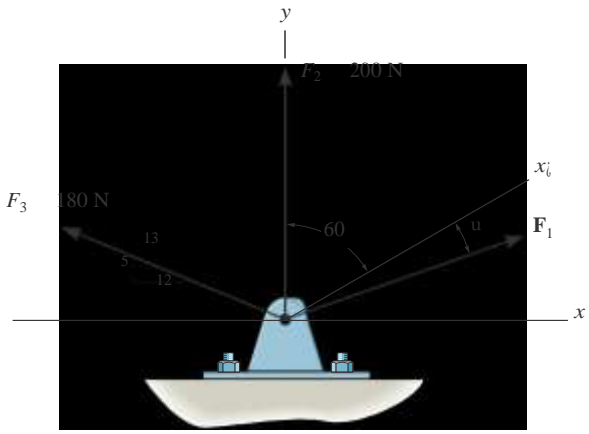

Three forces act on the bracket. Determine the magnitude and direction u of $\mathbf{F}_1$ so that the resultant force is directed along the positive x_ι axis and has a magnitude of 800 N.

SOLUTION

$\overset{+}{=}\ F_{Rx} = \Sigma F_x;\qquad 800 \sin 60° = F_1 \sin(60° + u) - \frac{12}{13}(180)$

$+\uparrow F_{Ry} = \Sigma F_y;\qquad 800 \cos 60° = F_1 \cos(60° + u) + 200 + \frac{5}{13}(180)$

$60° + u = 81.34°$

$u = 21.3°$ **Ans.**

$F_1 = 869\ \text{N}$ **Ans.**

Ans:
$u = 21.3$
$F_1 = 869\ \text{N}$

© Pearson Education Limited 2017. All rights reserved. This material is protected under all copyright laws as they currently exist.
No portion of this material may be reproduced, in any form or by any means, without permission in writing from the publisher.

2–51.

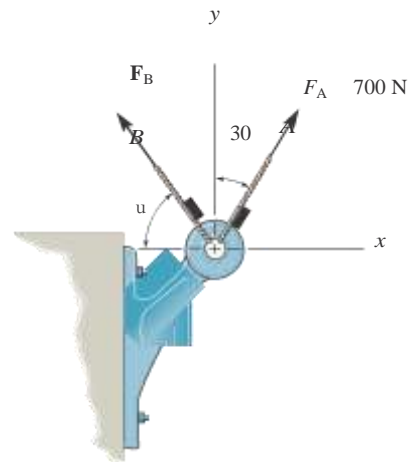

Determine the magnitude and orientation u of $\mathbf{F}_B$ so that the resultant force is directed along the positive y axis and has a magnitude of 1500 N.

SOLUTION

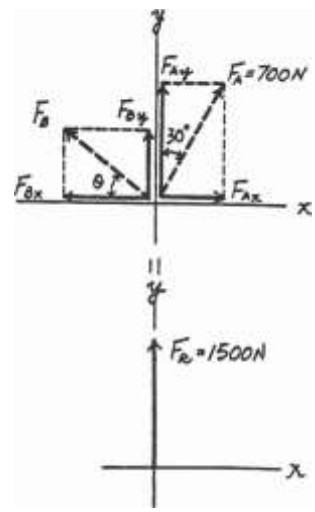

Scalar Notation: Suming the force components algebraically, we have

$\overset{+}{\rightarrow} F_{R_x} = \Sigma F_x;$ $\quad 0 = 700 \sin 30° - F_B \cos u$

$$F_B \cos u = 350 \qquad \textbf{(1)}$$

$+c\ F_{R_y} = \Sigma F_y;$ $\quad 1500 = 700 \cos 30° + F_B \sin u$

$$F_B \sin u = 893.8 \qquad \textbf{(2)}$$

Solving Eq. (1) and (2) yields

$$u = 68.6° \qquad F_B = 960 \text{ N} \qquad \textbf{Ans.}$$

Ans:
u = 68.6
F_B = 960 N

© Pearson Education Limited 2017. All rights reserved. This material is protected under all copyright laws as they currently exist.
No portion of this material may be reproduced, in any form or by any means, without permission in writing from the publisher.

***2–52.**

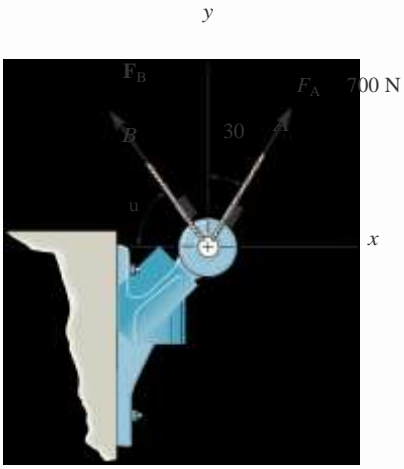

Determine the magnitude and orientation, measured counterclockwise from the positive y axis, of the resultant force acting on the bracket, if $F_B = 600$ N and u = 20°.

SOLUTION

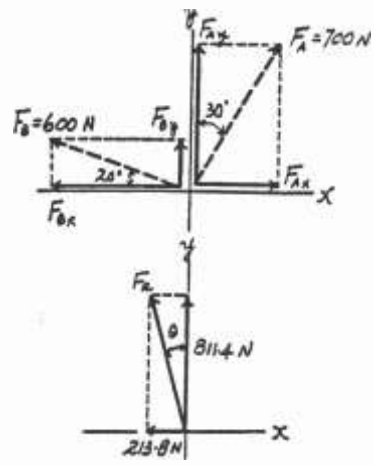

Scalar Notation: Suming the force components algebraically, we have

$\overset{+}{\rightarrow} F_{R_x} = \Sigma F_x; \quad F_{R_x} = 700 \sin 30° - 600 \cos 20°$

$= -213.8 \text{ N} = 213.8 \text{ N} \leftarrow$

$+\text{c}\ F_{R_y} = \Sigma F_y; \quad F_{R_y} = 700 \cos 30° + 600 \sin 20°$

$= 811.4 \text{ N} \uparrow$

The magnitude of the resultant force $\mathbf{F}_R$ is

$$F_R = \sqrt{F_{R_x}^2 + F_{R_y}^2} = \sqrt{213.8^2 + 811.4^2} = 839 \text{ N}$$ **Ans.**

The directional angle u measured counterclockwise from positive y axis is

$$u = \tan^{-1}\frac{F_{R_x}}{F_{R_y}} = \tan^{-1}\left(\frac{213.8}{811.4}\right) = 14.8°$$ **Ans.**

Ans:
$F_R = 839$ N
u = 14.8

© Pearson Education Limited 2017. All rights reserved. This material is protected under all copyright laws as they currently exist.
No portion of this material may be reproduced, in any form or by any means, without permission in writing from the publisher.

2–53.

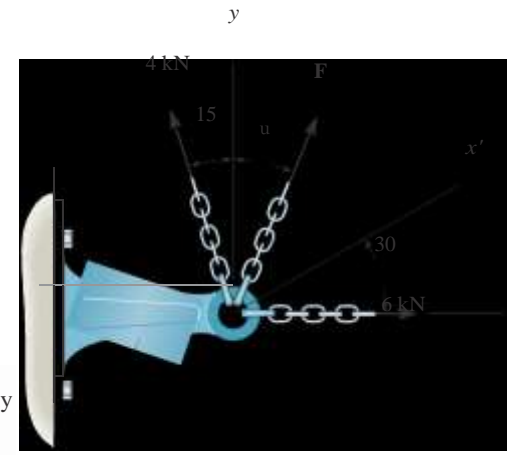

Three forces act on the bracket. Determine the magnitude and direction u of **F** so that the resultant force is directed along the positive x axis and has a magnitude of 8 kN.

Solution

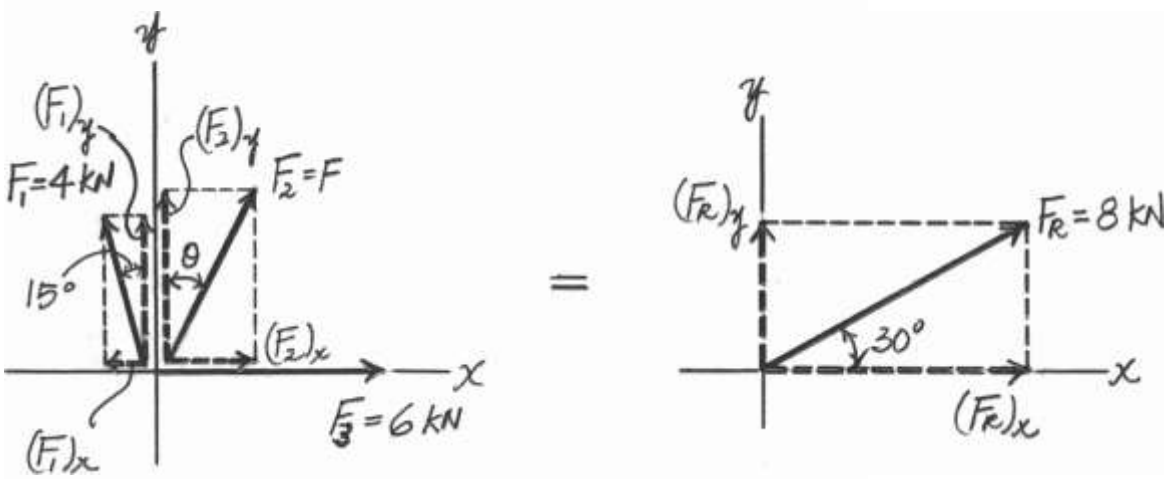

Scalar Notation. Equating the force components along the x and y axes algebraically by referring to Fig. a,

$$\xrightarrow{+} (F_R)_x = F_x; \qquad 8\cos 30 = F\sin u + 6 - 4\sin 15$$

$$F\sin u = 1.9635 \qquad (1)$$

$$+\uparrow (F_R)_y = F_y; \qquad 8\sin 30 = F\cos u + 4\cos 15$$

$$F\cos u = 0.1363 \qquad (2)$$

Divide Eq (1) by (2)

$$\tan u = 14.406 \qquad u = 86.03 = 86.0 \qquad \textbf{Ans.}$$

Substitute this result into Eq (1)

$$F\sin 86.03 = 1.9635$$

$$F = 1.968\text{ kN} = 1.97\text{ kN} \qquad \textbf{Ans.}$$

Ans:
u = 86.0
F = 1.97 kN

© Pearson Education Limited 2017. All rights reserved. This material is protected under all copyright laws as they currently exist.
No portion of this material may be reproduced, in any form or by any means, without permission in writing from the publisher.

2–54.

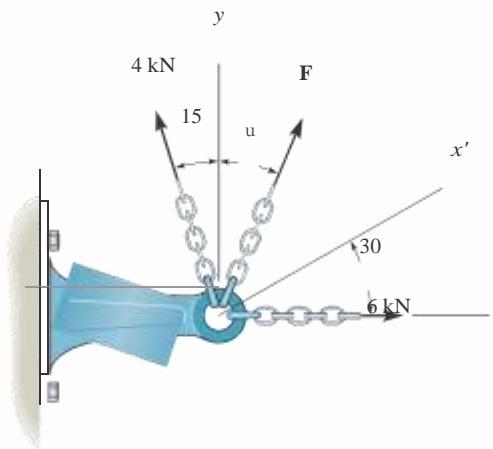

If $F = 5$ kN and u = 30°, determine the magnitude of the resultant force and its direction, measured counterclockwise from the positive x axis.

Solution

Scalar Notation. Summing the force components along x and y axes algebraically by referring to Fig. a,

$$\overset{+}{\rightarrow}(F_R)_x = F_x;\quad (F_R)_x = 5\sin 30 + 6 - 4\sin 15 = 7.465\text{ kN} \rightarrow$$

$$+\uparrow(F_R)_y = F_y;\quad (F_R)_y = 4\cos 15 + 5\cos 30 = 8.194\text{ kN} \uparrow$$

By referring to Fig. b, the magnitude of the resultant force is

$$F_R = \sqrt{(F_R)_x^2 + (F_R)_y^2} = \sqrt{7.465^2 + 8.194^2} = 11.08\text{ kN} = 11.1\text{ kN} \quad \textbf{Ans.}$$

And its directional angle u measured counterclockwise from the positive x axis is

$$u = \tan^{-1}\left(\frac{(F_R)_y}{(F_R)_x}\right) = \tan^{-1}\left(\frac{8.194}{7.465}\right) = 47.67 = 47.7 \quad \textbf{Ans.}$$

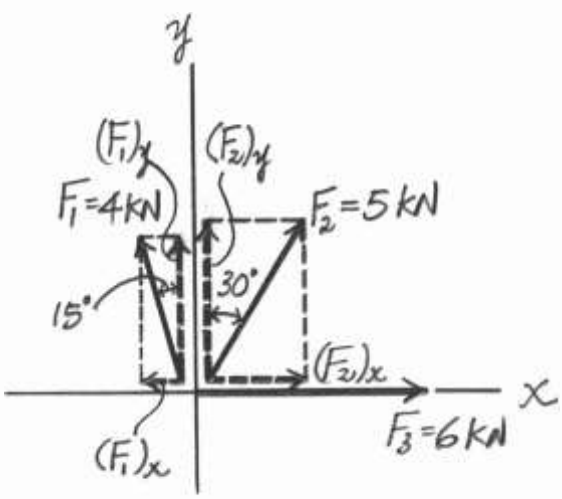

(a)

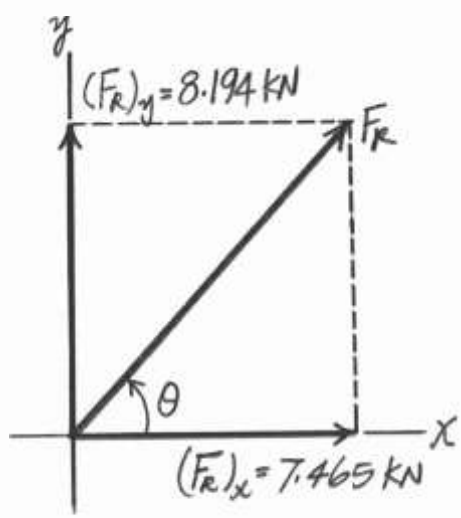

(b)

Ans:
$F_R = 11.1$ kN
u = 47.7

© Pearson Education Limited 2017. All rights reserved. This material is protected under all copyright laws as they currently exist.
No portion of this material may be reproduced, in any form or by any means, without permission in writing from the publisher.

2–55.

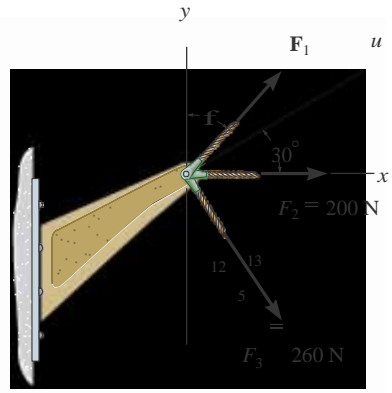

If the magnitude of the resultant force acting on the bracket is to be 450 N directed along the positive u axis, determine the magnitude of $\mathbf{F}_1$ and its direction $\mathbf{f}$.

SOLUTION

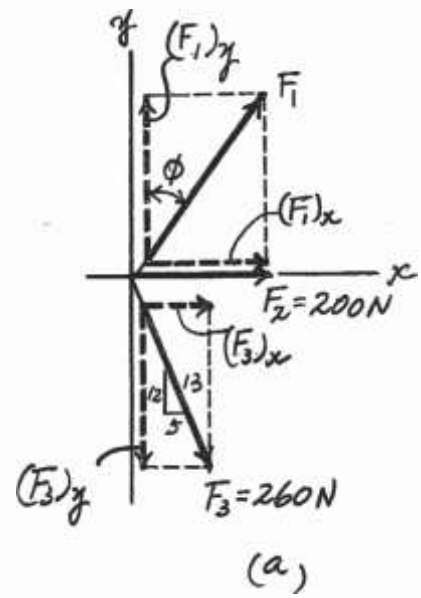

Rectangular Components: By referring to Fig. a, the x and y components of $\mathbf{F}_1$, $\mathbf{F}_2$, $\mathbf{F}_3$, and $\mathbf{F}_R$ can be written as

$(F_1)_x = F_1 \sin \mathbf{f}$ $\qquad$ $(F_1)_y = F_1 \cos \mathbf{f}$

$(F_2)_x = 200 \text{ N}$ $\qquad$ $(F_2)_y = 0$

$(F_3)_x = 260 \left(\frac{5}{13}\right) = 100 \text{ N}$ $\qquad$ $(F_3)_y = 260 \left(\frac{12}{13}\right) = 240 \text{ N}$

$(F_R)_x = 450 \cos 30° = 389.71 \text{ N}$ $\qquad$ $(F_R)_y = 450 \sin 30° = 225 \text{ N}$

Resultant Force: Summing the force components algebraically along the x and y axes,

$\overset{+}{\rightarrow} \Sigma (F_R)_x = \Sigma F_x; \quad 389.71 = F_1 \sin \mathbf{f} + 200 + 100$

$$F_1 \sin \mathbf{f} = 89.71 \qquad \textbf{(1)}$$

$+\uparrow \Sigma (F_R)_y = \Sigma F_y; \quad 225 = F_1 \cos \mathbf{f} - 240$

$$F_1 \cos \mathbf{f} = 465 \qquad \textbf{(2)}$$

Solving Eqs. (1) and (2), yields

$\mathbf{f} = 10.9°$ $\qquad$ $F_1 = 474 \text{ N}$ $\qquad$ **Ans.**

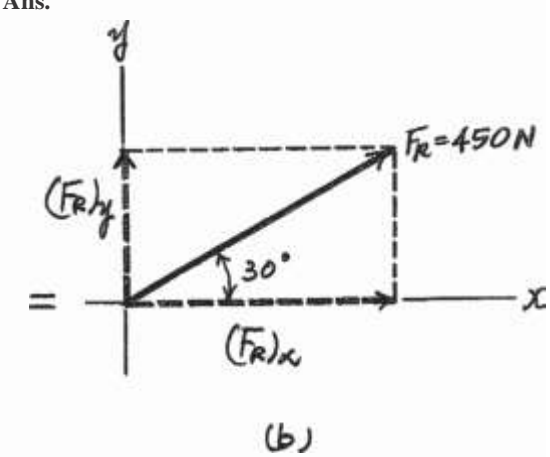

Ans:
$\mathbf{f} = 10.9$

© Pearson Education Limited 2017. All rights reserved. This material is protected under all copyright laws as they currently exist.
No portion of this material may be reproduced, in any form or by any means, without permission in writing from the publisher.

$F_1 = 474$ N

© Pearson Education Limited 2017. All rights reserved. This material is protected under all copyright laws as they currently exist.
No portion of this material may be reproduced, in any form or by any means, without permission in writing from the publisher.

***2–56.**

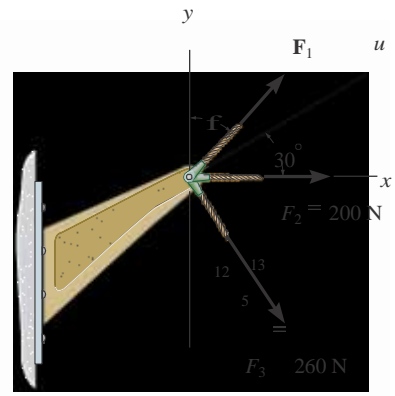

If the resultant force acting on the bracket is required to be a minimum, determine the magnitudes of $\mathbf{F}_1$ and the resultant force. Set $\phi = 30°$.

SOLUTION

Rectangular Components: By referring to Fig. *a*, the *x* and *y* components of $\mathbf{F}_1$, $\mathbf{F}_2$, and $\mathbf{F}_3$ can be written as

$$(F_1)_x = F_1 \sin 30° = 0.5F_1 \qquad (F_1)_y = F_1 \cos 30° = 0.8660F_1$$

$$(F_2)_x = 200 \text{ N} \qquad (F_2)_y = 0$$

$$(F_3)_x = 260\left(\frac{5}{13}\right) = 100 \text{ N} \qquad (F_3)_y = 260\left(\frac{12}{13}\right) = 240 \text{ N}$$

Resultant Force: Summing the force components algebraically along the *x* and *y* axes,

$$\overset{+}{\rightarrow} \Sigma(F_R)_x = \Sigma F_x; \quad (F_R)_x = 0.5F_1 + 200 + 100 = 0.5F_1 + 300$$

$$+\uparrow \Sigma(F_R)_y = \Sigma F_y; \quad (F_R)_y = 0.8660F_1 - 240$$

The magnitude of the resultant force $\mathbf{F}_R$ is

$$F_R = \sqrt{(F_R)_x^2 + (F_R)_y^2}$$

$$= \sqrt{(0.5F_1 + 300)^2 + (0.8660F_1 - 240)^2}$$

$$= \sqrt{F_1^2 - 115.69F_1 + 147\,600} \qquad \textbf{(1)}$$

Thus,

$$F_R^2 = F_1^2 - 115.69F_1 + 147\,600 \qquad \textbf{(2)}$$

The first derivative of Eq. (2) is

$$2F_R \frac{dF_R}{dF_1} = 2F_1 - 115.69 \qquad \textbf{(3)}$$

For $\mathbf{F}_R$ to be minimum, $\frac{dF_R}{dF_1} = 0$. Thus, from Eq. (3)

$$2F_R \frac{dF_R}{dF_1} = 2F_1 - 115.69 = 0$$

$$F_1 = 57.846 \text{ N} = 57.8 \text{ N} \qquad \textbf{Ans.}$$

from Eq. (1),

$$F_R = \sqrt{(57.846)^2 - 115.69(57.846) + 147\,600} = 380 \text{ N} \qquad \textbf{Ans.}$$

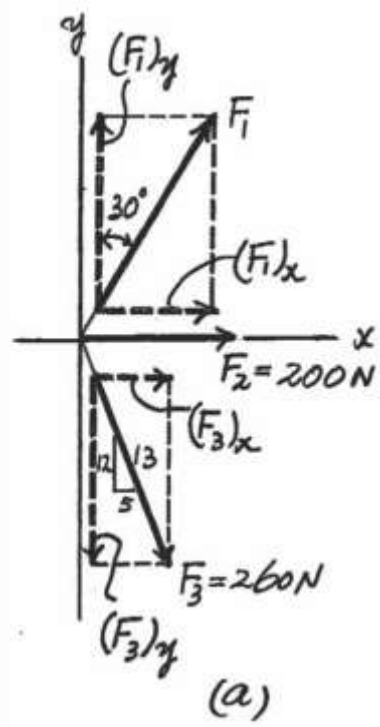

(a)

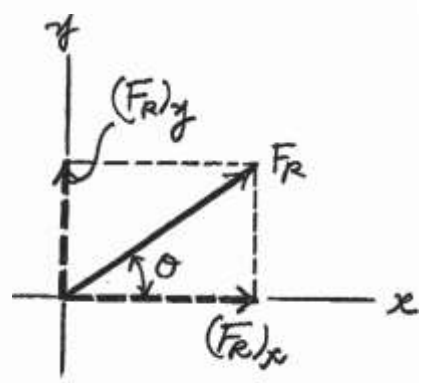

(b)

© Pearson Education Limited 2017. All rights reserved. This material is protected under all copyright laws as they currently exist.
No portion of this material may be reproduced, in any form or by any means, without permission in writing from the publisher.

Ans:
F_1 = 57.8 N
F_R = 380 N

© Pearson Education Limited 2017. All rights reserved. This material is protected under all copyright laws as they currently exist.
No portion of this material may be reproduced, in any form or by any means, without permission in writing from the publisher.

2–57.

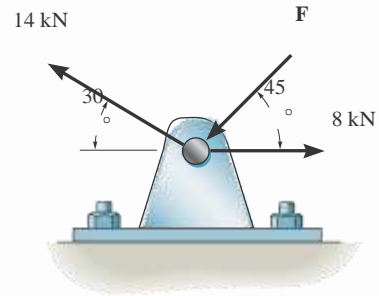

Determine the magnitude of force **F** so that the resultant force of the three forces is as small as possible. What is the magnitude of the resultant force?

SOLUTION

$\overset{+}{=} F_{Rx} = \Sigma F_x$; $\quad F_{Rz} = 8 - F\cos 45° - 14\cos 30°$

$= -4.1244 - F\cos 45°$

$+\uparrow F_{Ry} = \Sigma F_y$; $\quad F_{Ry} = -F\sin 45° + 14\sin 30°$

$= 7 - F\sin 45°$

$F_R^2 = (-4.1244 - F\cos 45°)^2 + (7 - F\sin 45°)^2$ **(1)**

$2F_R \dfrac{dF_R}{dF} = 2(-4.1244 - F\cos 45°)(-\cos 45°) + 2(7 - F\sin 45°)(-\sin 45°) = 0$

$F = 2.03$ kN **Ans.**

From Eq. (1); $\quad F_R = 7.87$ kN **Ans.**

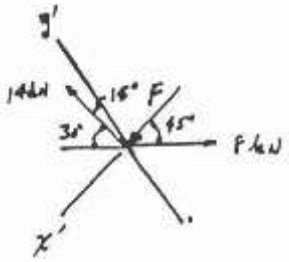

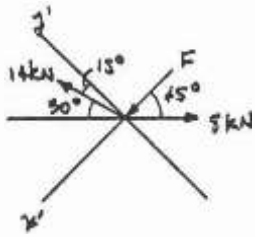

Also, from the figure require

$(F_R)_{x'} = 0 = \Sigma F_{x'}$; $\quad F + 14\sin 15° - 8\cos 45° = 0$

$F = 2.03$ kN **Ans.**

$(F_R)_{y'} = \Sigma F_{y'}$; $\quad F_R = 14\cos 15° - 8\sin 45°$

$F_R = 7.87$ kN **Ans.**

Ans:
$F = 2.03$ kN
$F_R = 7.87$ kN

© Pearson Education Limited 2017. All rights reserved. This material is protected under all copyright laws as they currently exist.
No portion of this material may be reproduced, in any form or by any means, without permission in writing from the publisher.

2–58.

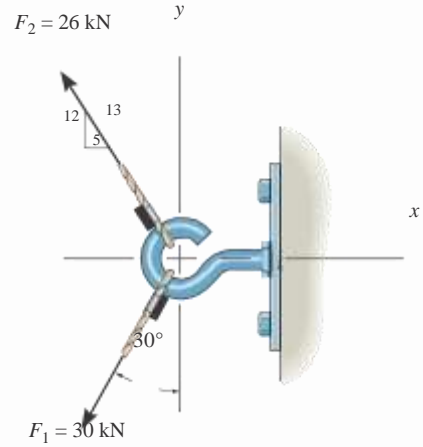

Express $\mathbf{F}_1$ and $\mathbf{F}_2$ as Cartesian vectors.

SOLUTION

$$\mathbf{F}_1 = -30 \sin 30° \, \mathbf{i} - 30 \cos 30° \, \mathbf{j}$$

$$= 5 - 15.0 \, \mathbf{i} - 26.0 \, \mathbf{j} 6 \text{ kN}$$ **Ans.**

$$\mathbf{F}_2 = -\frac{5}{13} 1262 \, \mathbf{i} + \frac{12}{13} 1262 \, \mathbf{j}$$

$$= \{-10.0 \, \mathbf{i} + 24.0 \, \mathbf{j}\} \text{ kN}$$ **Ans.**

Ans:
$\mathbf{F}_1 = \{-15.0\mathbf{i} - 26.0\mathbf{j}\}$ kN
$\mathbf{F}_2 = \{-10.0\mathbf{i} + 24.0\mathbf{j}\}$ kN

© Pearson Education Limited 2017. All rights reserved. This material is protected under all copyright laws as they currently exist.
No portion of this material may be reproduced, in any form or by any means, without permission in writing from the publisher.

2–59.

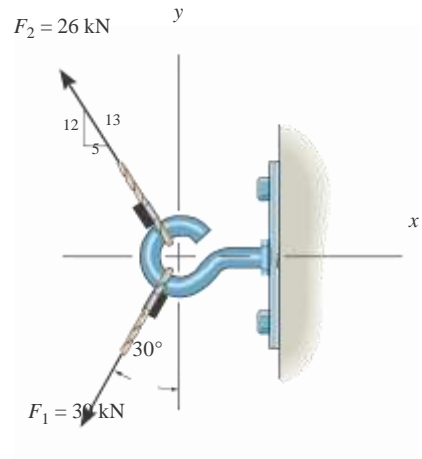

Determine the magnitude of the resultant force and its direction measured counterclockwise from the positive x axis.

SOLUTION

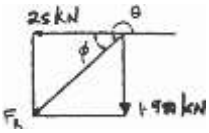

$\overset{+}{\rightarrow} F_{Rx} = \Sigma F_x;$ $\quad F_{Rx} = -30 \sin 30° - \frac{5}{13}(26) = -25 \text{ kN}$

$+\uparrow F_{Ry} = \Sigma F_y;$ $\quad F_{Ry} = -30 \cos 30° + \frac{12}{13}(26) = -1.981 \text{ kN}$

$F_R = \sqrt{(-25)^2 + (-1.981)^2} = 25.1 \text{ kN}$ **Ans.**

$\theta = \tan^{-1}\left(\frac{1.981}{25}\right) = 4.53°$

$u = 180° + 4.53° = 185°$ **Ans.**

Ans:
$F_R = 25.1$ kN
$u = 185$

© Pearson Education Limited 2017. All rights reserved. This material is protected under all copyright laws as they currently exist.
No portion of this material may be reproduced, in any form or by any means, without permission in writing from the publisher.

***2–**

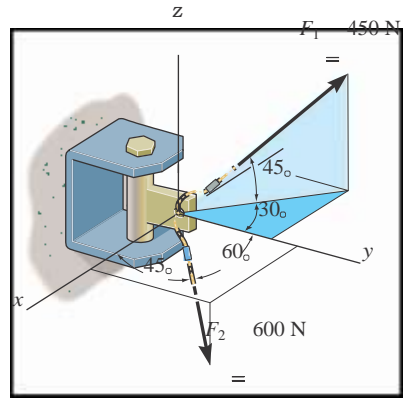

60. Determine the coordinate angle g for $\mathbf{F}_2$ and then express each force acting on the bracket as a Cartesian vector.

Solution

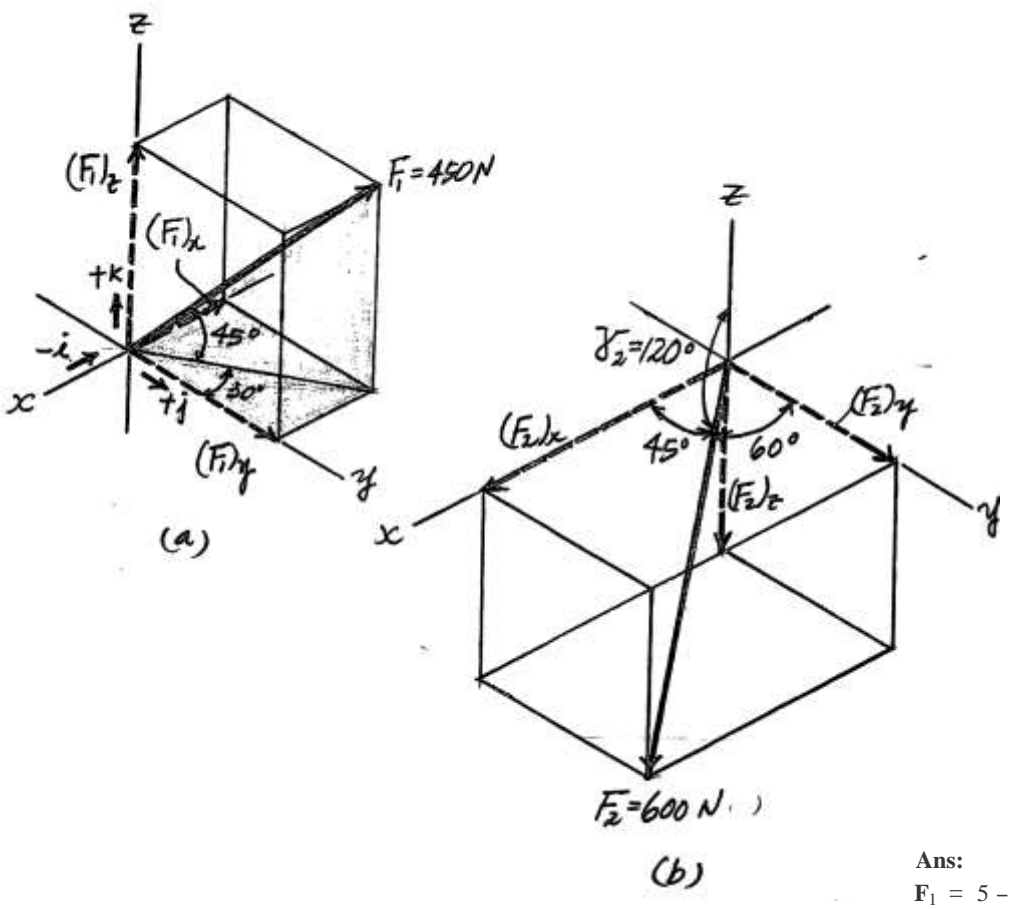

Rectangular Components: Since $\cos^2 a_2 + \cos^2 b_2 + \cos^2 g_2 = 1$, then $\cos g_{2z} = \{ \ 21 - \cos^2 45 - \cos^2 60 = \{ 0.5$. However, it is required $g_2 \ 7 \ 90$, thus, $g_2 = \cos^{-1} 1 - 0.52 = 120$. By resolving $\mathbf{F}_1$ and $\mathbf{F}_2$ into their x, y, and z components, as shown in Figs. a and b, respectively $\mathbf{F}_1$ and $\mathbf{F}_2$ can be expressed in Cartesian vector form as

$$\mathbf{F}_1 = 450 \cos 45 \ \sin 30 \ (-\mathbf{i}) + 450 \cos 45 \ \cos 30 \ (+\mathbf{j}) + 450 \sin 45 \ (+\mathbf{k})$$

$$= 5-159\mathbf{i} + 276\mathbf{j} + 318\mathbf{k}6 \text{ N}$$ **Ans.**

$$\mathbf{F}_2 = 600 \cos 45 \ \mathbf{i} + 600 \cos 60 \ \mathbf{j} + 600 \cos 120 \ \mathbf{k}$$

$$= 5424\mathbf{i} + 300\mathbf{j} - 3\mathbf{OOk} \ 6 \text{ N}$$

Ans.

Ans:

$\mathbf{F}_1 = 5-159\mathbf{i} + 276\mathbf{j} + 318\mathbf{k}6$ N

$\mathbf{F}_2 = 5424\mathbf{i} + 300\mathbf{j} - 3\mathbf{OOk} \ 6$ N

© Pearson Education Limited 2017. All rights reserved. This material is protected under all copyright laws as they currently exist.
No portion of this material may be reproduced, in any form or by any means, without permission in writing from the publisher.

2–

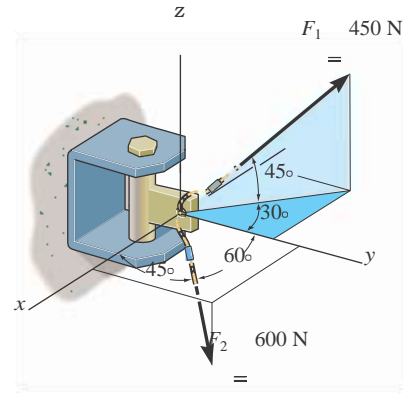

61. Determine the magnitude and coordinate direction angles of the resultant force acting on the bracket.

Solution

Rectangular Components: Since $\cos^2 a_2 + \cos^2 b_2 + \cos^2 g_2 = 1$, then $\cos g_{2z} = \{\sqrt{1 - \cos^2 45 - \cos^2 60} = \{0.5$. However, it is required $a_2 > 90$, thus, $g_2 = \cos^{-1}(-0.5) = 120$. By resolving $\mathbf{F}_1$ and $\mathbf{F}_2$ into their x, y, and z components, as shown in Figs. *a* and *b*, respectively $\mathbf{F}_1$ and $\mathbf{F}_2$ can be expressed in Cartesian vector form, as

$$\mathbf{F}_1 = 450\cos 45 \sin 30\,(-\mathbf{i}) + 450\cos 45 \cos 30\,(+\mathbf{j}) + 450\sin 45\,(+\mathbf{k})$$

$$= \{-159.10\mathbf{i} + 275.57\mathbf{j} + 318.20\mathbf{k}\}\,\text{N} \qquad \textbf{Ans.}$$

$$\mathbf{F}_2 = 600\cos 45\,\mathbf{i} + 600\cos 60\,\mathbf{j} + 600\cos 120\,\mathbf{k}$$

$$= \{424\mathbf{i} + 300\mathbf{j} - 300\mathbf{k}\}\,\text{N}$$

Ans.

Resultant Force: By adding $\mathbf{F}_1$ and $\mathbf{F}_2$ vectorally, we obtain $\mathbf{F}_R$.

$$\mathbf{F}_R = \mathbf{F}_1 + \mathbf{F}_2$$

$$= (-159.10\mathbf{i} + 275.57\mathbf{j} + 318.20\mathbf{k}) + (424.26\mathbf{i} + 300\mathbf{j} - 300\mathbf{k})$$

$$= \{265.16\mathbf{i} + 575.57\mathbf{j} + 18.20\mathbf{k}\}\,\text{N}$$

The magnitude of $\mathbf{F}_R$ is

$$F_R = \sqrt{(F_R)_x^2 + (F_R)_y^2 + (F_R)_z^2}$$

$$= \sqrt{265.16^2 + 575.57^2 + 18.20^2} = 633.97\,\text{N} = 634\,\text{N} \qquad \textbf{Ans.}$$

The coordinate direction angles of $\mathbf{F}_R$ are

$$a = \cos^{-1}\left(\frac{(F_R)_x}{F_R}\right) = \cos^{-1}\left(\frac{265.16}{633.97}\right) = 65.3 \qquad \textbf{Ans.}$$

$$b = \cos^{-1}\left(\frac{(F_R)_y}{F_R}\right) = \cos^{-1}\left(\frac{575.57}{633.97}\right) = 24.8 \qquad \textbf{Ans.}$$

$$g = \cos^{-1}\left(\frac{(F_R)_z}{F_R}\right) = \cos^{-1}\left(\frac{18.20}{633.97}\right) = 88.4 \qquad \textbf{Ans.}$$

Ans:
$\mathbf{F}_1 = \{-159.10\mathbf{i} + 275.57\mathbf{j} + 318.20\mathbf{k}\}$ N
$\mathbf{F}_2 = \{424\mathbf{i} + 300\mathbf{j} - 300\mathbf{k}\}$ N
$F_R = 634$ N
$a = 65.3$
$b = 24.8$
$g = 88.4$

© Pearson Education Limited 2017. All rights reserved. This material is protected under all copyright laws as they currently exist.
No portion of this material may be reproduced, in any form or by any means, without permission in writing from the publisher.

2–62.

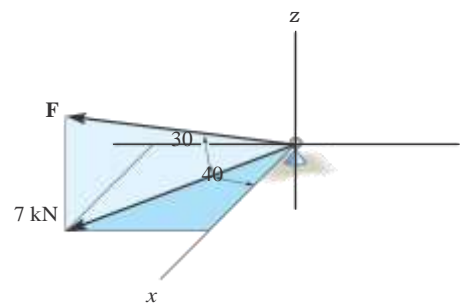

Determine the magnitude and coordinate direction angles of the force **F** acting on the support. The component of **F** in the $x9y$ plane is 7 kN.

Solution

Coordinate Direction Angles. The unit vector of **F** is

$$\mathbf{u}_F = \cos 30 \ \cos 40\ \mathbf{i} - \cos 30 \ \sin 40\ \mathbf{j} + \sin 30 \ \mathbf{k}$$

$$= \{0.6634\mathbf{i} - 0.5567\mathbf{j} + 0.5\ \mathbf{k}\}$$

Thus,

$\cos a = 0.6634; \quad a = 48.44 = 48.4$ **Ans.**

$\cos b = -0.5567; \quad b = 123.83 = 124$ **Ans.**

$\cos g = 0.5; \quad g = 60$ **Ans.**

The magnitude of **F** can be determined from

$F \cos 30 = 7; \quad F = 8.083 \text{ kN} = 8.08 \text{ kN}$ **Ans.**

Ans:
a = 48.4
b = 124 g
= 60
F = 8.08 kN

© Pearson Education Limited 2017. All rights reserved. This material is protected under all copyright laws as they currently exist.
No portion of this material may be reproduced, in any form or by any means, without permission in writing from the publisher.

2–63.

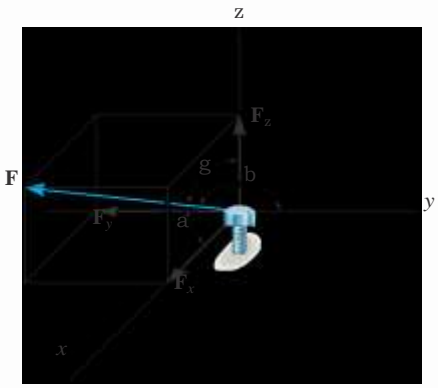

The bolt is subjected to the force **F**, which has components acting along the *x, y, z* axes as shown. If the magnitude of **F** is 80 N, and $a = 60°$ and $g = 45°$, determine the magnitudes of its components.

SOLUTION

$$\cos b = \sqrt{1 - \cos^2 a - \cos^2 g}$$

$$= \sqrt{1 - \cos^2 60° - \cos^2 45°}$$

$$b = 120°$$

$$F_x = |80 \cos 60°| = 40 \text{ N}$$ **Ans.**

$$F_y = |80 \cos 120°| = 40 \text{ N}$$ **Ans.**

$$F_z = |80 \cos 45°| = 56.6 \text{ N}$$ **Ans.**

Ans:
$F_x = 40$ N
$F_y = 40$ N
$F_z = 56.6$ N

© Pearson Education Limited 2017. All rights reserved. This material is protected under all copyright laws as they currently exist.
No portion of this material may be reproduced, in any form or by any means, without permission in writing from the publisher.

***2–64.**

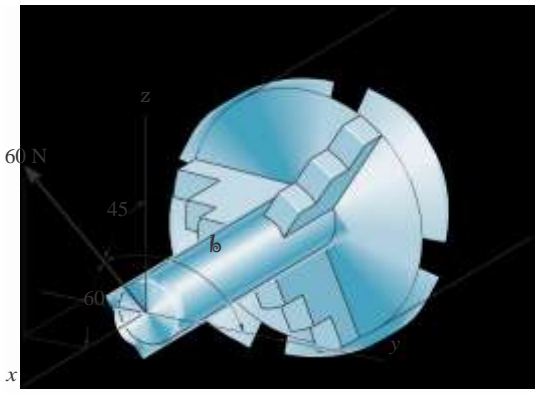

The stock mounted on the lathe is subjected to a force of 60 N. Determine the coordinate direction angle b and express the force as a Cartesian vector.

SOLUTION

$$1 = \cancel{2\cos^2 a + \cos^2 b + \cos^2 g}$$

$$1 = \cos^2 60° + \cos^2 b + \cos^2 45°$$

$$\cos b = \; ; \; 0.5$$

$$b = 60°, 120°$$

Use

$$b = 120° \qquad \textbf{Ans.}$$

$$F = 60\text{ N}(\cos 60°\mathbf{i} + \cos 120°\mathbf{j} + \cos 45°\mathbf{k})$$
$$= \{30\mathbf{i} - 30\mathbf{j} + 42.4\mathbf{k}\}\text{ N} \qquad \textbf{Ans.}$$

Ans:
$b = 120°$
$F = \{30\mathbf{i} - 30\mathbf{j} + 42.4\mathbf{k}\}$ N

© Pearson Education Limited 2017. All rights reserved. This material is protected under all copyright laws as they currently exist.
No portion of this material may be reproduced, in any form or by any means, without permission in writing from the publisher.

2–

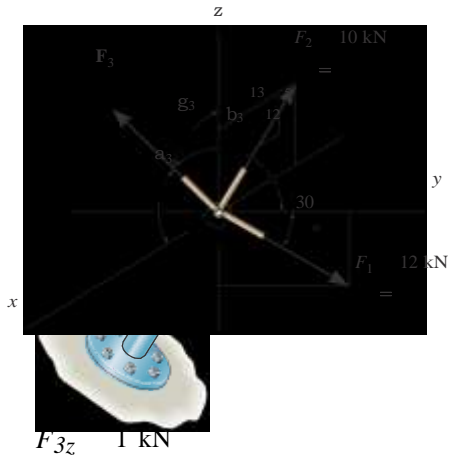

65. Specify the magnitude F_3 and directions a_3, b_3, and g_3 of $\mathbf{F}_3$ so that the resultant force of the three forces is $\mathbf{F}_R = \{9\mathbf{j}\}$ kN.

SOLUTION

Initial Guesses: F_{3x} 1 F_{3y} 1 kN F_{3z} 1 kN
kN

Given $\mathbf{F_R}$ F_{3x} 0 d
F_{3y} F_1 cos $\dfrac{F_2}{\sqrt{c^2 \quad d^2}}$ 0
F_{3z} sin c

F_1 12 kN c 5

F_2 10 kN d 12

$\mathbf{F_R}$ 30
0
9 kN
0

F_{3x} F_{3x} 9.2
F_{3y} Find F_{3x} F_{3y} F_{3z} $\mathbf{F_3}$ F_{3y} $\mathbf{F_3}$ 1.4 kN $|\ \ |$ $\mathbf{F_3}$ 9.6 kN **Ans.**
F_{3z} F_{3z} 2.2

$_3$ $|\ \ |$ $_3$ 15.5
$_3$ acos $\dfrac{\mathbf{F_3}}{\mathbf{F_3}}$ $_3$ 98.4 deg
$_3$ $_3$ 77.0
Ans.

Ans:

© Pearson Education Limited 2017. All rights reserved. This material is protected under all copyright laws as they currently exist.
No portion of this material may be reproduced, in any form or by any means, without permission in writing from the publisher.

$F_3 = 9.6$ kN
$a_3 = 15.5$
$b_3 = 98.4$
$g_3 = 77.0$

© Pearson Education Limited 2017. All rights reserved. This material is protected under all copyright laws as they currently exist.
No portion of this material may be reproduced, in any form or by any means, without permission in writing from the publisher.

2–66.

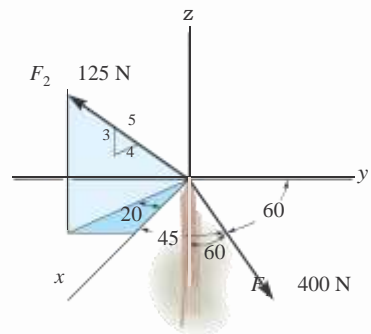

Determine the magnitude and coordinate direction angles of the resultant force, and sketch this vector on the coordinate system.

Solution

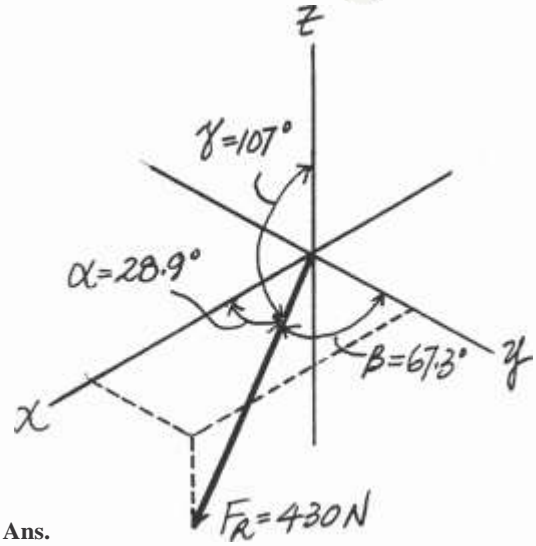

Cartesian Vector Notation. For $\mathbf{F}_1$ and $\mathbf{F}_2$,

$$\mathbf{F}_1 = 400\,(\cos 45\,\mathbf{i} + \cos 60\,\mathbf{j} - \cos 60\,\mathbf{k}) = \{282.84\mathbf{i} + 200\mathbf{j} - 200\mathbf{k}\}\text{ N}$$

$$\mathbf{F}_2 = 125\left[\frac{4}{5}(\cos 20\,)\mathbf{i} - \frac{4}{5}(\sin 20\,)\mathbf{j} + \frac{3}{5}\mathbf{k}\right] = \{93.97\mathbf{i} - 34.20\mathbf{j} + 75.0\mathbf{k}\}$$

Resultant Force.

$$\mathbf{F}_R = \mathbf{F}_1 + \mathbf{F}_2$$
$$= \{282.84\mathbf{i} + 200\mathbf{j} - 200\mathbf{k}\} + \{93.97\mathbf{i} - 34.20\mathbf{j} + 75.0\mathbf{k}\}$$
$$= \{376.81\mathbf{i} + 165.80\mathbf{j} - 125.00\mathbf{k}\}\text{ N}$$

The magnitude of the resultant force is

$$F_R = \sqrt{(F_R)_x^2 + (F_R)_y^2 + (F_R)_z^2} = \sqrt{376.81^2 + 165.80^2 + (-125.00)^2}$$
$$= 430.23\text{ N} = 430\text{ N} \qquad \textbf{Ans.}$$

The coordinate direction angles are

$$\cos a = \frac{(F_R)_x}{F_R} = \frac{376.81}{430.23}; \qquad a = 28.86 = 28.9 \qquad \textbf{Ans.}$$

$$\cos b = \frac{(F_R)_y}{F_R} = \frac{165.80}{430.23}; \qquad b = 67.33 = 67.3 \qquad \textbf{Ans.}$$

$$\cos g = \frac{(F_R)_z}{F_R} = \frac{-125.00}{430.23}; \qquad g = 106.89 = 107 \qquad \textbf{Ans.}$$

Ans:
$F_R = 430$ N
a = 28.9
b = 67.3
g = 107

© Pearson Education Limited 2017. All rights reserved. This material is protected under all copyright laws as they currently exist.
No portion of this material may be reproduced, in any form or by any means, without permission in writing from the publisher.

2–67.

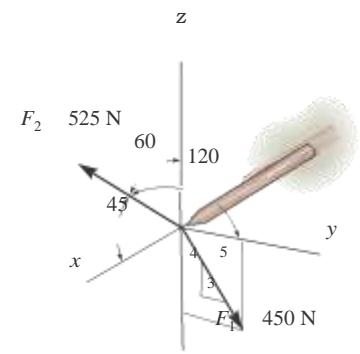

Determine the magnitude and coordinate direction angles of the resultant force, and sketch this vector on the coordinate system.

Solution

Cartesian Vector Notation. For $\mathbf{F}_1$ and $\mathbf{F}_2$,

$$\mathbf{F}_1 = 450\left(\frac{3}{5}\mathbf{j} - \frac{4}{5}\mathbf{k}\right) = \{270\mathbf{j} - 360\mathbf{k}\}\text{ N}$$

$$\mathbf{F}_2 = 525(\cos 45\,\mathbf{i} + \cos 120\,\mathbf{j} + \cos 60\,\mathbf{k}) = \{371.23\mathbf{i} - 262.5\mathbf{j} + 262.5\mathbf{k}\}\text{ N}$$

Resultant Force.

$$\mathbf{F}_R = \mathbf{F}_1 + \mathbf{F}_2$$
$$= \{270\mathbf{j} - 360\mathbf{k}\} + \{371.23\mathbf{i} - 262.5\mathbf{j} + 262.5\mathbf{k}\}$$
$$= \{371.23\mathbf{i} + 7.50\mathbf{j} - 97.5\mathbf{k}\}\text{ N}$$

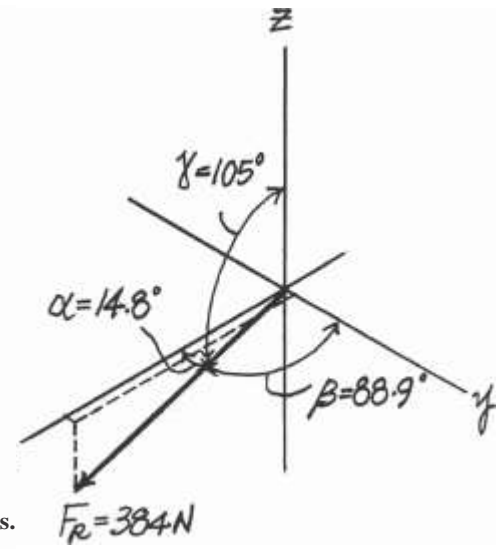

The magnitude of the resultant force is

$$F_R = \sqrt{(F_R)_x^2 + (F_R)_y^2 + (F_R)_z^2} = \sqrt{371.23^2 + 7.50^2 + (-97.5)^2}$$
$$= 383.89\text{ N} = 384\text{ N} \qquad \textbf{Ans.}$$

The coordinate direction angles are

$$\cos\alpha = \frac{(F_R)_x}{F_R} = \frac{371.23}{383.89}; \qquad \alpha = 14.76 = 14.8 \qquad \textbf{Ans.}$$

$$\cos\beta = \frac{(F_R)_y}{F_R} = \frac{7.50}{383.89}; \qquad \beta = 88.88 = 88.9 \qquad \textbf{Ans.}$$

$$\cos\gamma = \frac{(F_R)_z}{F_R} = \frac{-97.5}{383.89}; \qquad \gamma = 104.71 = 105 \qquad \textbf{Ans.}$$

Ans:

$$F_R = 384\text{ N}$$
$$\cos\alpha = \frac{371.23}{383.89};\ \alpha = 14.8$$
$$\cos\beta = \frac{7.50}{383.89};\ \beta = 88.9$$
$$\cos\gamma = \frac{-97.5}{383.89};\ \gamma = 105$$

© Pearson Education Limited 2017. All rights reserved. This material is protected under all copyright laws as they currently exist.
No portion of this material may be reproduced, in any form or by any means, without permission in writing from the publisher.

***2–**

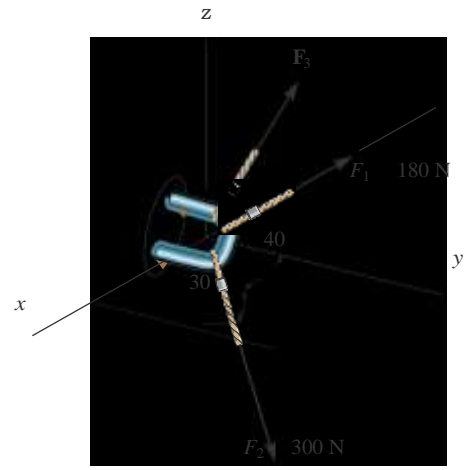

68. Determine the magnitude and coordinate direction angles of $\mathbf{F}_3$ so that the resultant of the three forces acts along the positive y axis and has a magnitude of 600 N.

SOLUTION

Given:

F 600 N
F_1 180 N

F_2 300 N

$_1$ 30

$_2$ 40

Initial guesses:

40 50

50 F_3 45 N

Given

$F_{Rx} = F_x;$ 0 F_1 $F_2 \cos$ $_1$ $\sin$ $_2$ $F_3 \cos$

$F_{Ry} = F_y;$ F $F_2 \cos$ $_1$ $\cos$ $_2$ $F_3 \cos$

$F_{Rz} = F_z;$ 0 $F_2 \sin$ $_1$ $F_3 \cos$

$\cos^2$ $\cos^2$ $\cos^2$ 1

F_3

88.3

Find F_3 F_3 428 N 20.6 deg

69.5

Ans:
F_3 = 428 N
a = 88.3
b = 20.6
g = 69.5

© Pearson Education Limited 2017. All rights reserved. This material is protected under all copyright laws as they currently exist.
No portion of this material may be reproduced, in any form or by any means, without permission in writing from the publisher.

2–

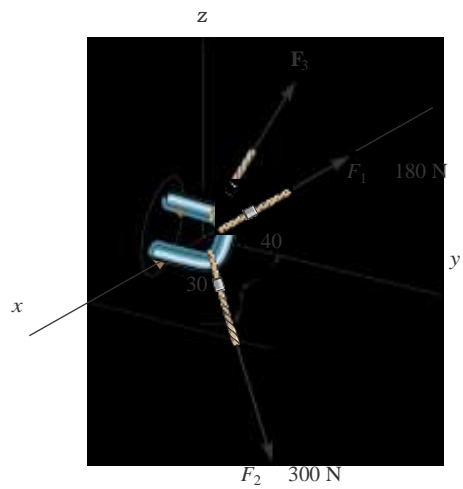

69. Determine the magnitude and coordinate direction angles of $\mathbf{F}_3$ so that the resultant of the three forces is zero.

SOLUTION

Given:

F_1 180 N $_1$ 30

F_2 300 N $_2$ 40

Initial guesses: 40 50

50 F_3 45 N

Given

$F_{Rx} = F_x$; 0 F_1 $F_2 \cos$ $_1$ sin $_2$ $F_3 \cos$

$F_{Ry} = F_y$; 0 $F_2 \cos$ $_1$ cos $_2$ $F_3 \cos$

$F_{Rz} = F_z$; 0 $F_2 \sin$ $_1$ $F_3 \cos$

cos ^{2} cos ^{2} cos ^{2} 1

F_3

87.0

Find F_3 F_3 250 N 142.9 deg **Ans.**

53.1

Ans:
F_3 = 250 N
a = 87.0
b = 142.9

© Pearson Education Limited 2017. All rights reserved. This material is protected under all copyright laws as they currently exist.
No portion of this material may be reproduced, in any form or by any means, without permission in writing from the publisher.

$g = 53.1$

© Pearson Education Limited 2017. All rights reserved. This material is protected under all copyright laws as they currently exist.
No portion of this material may be reproduced, in any form or by any means, without permission in writing from the publisher.

2–70.

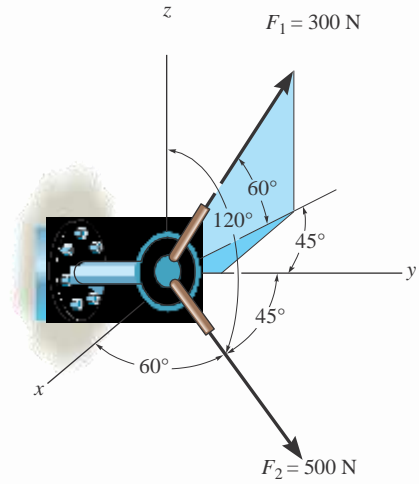

The screw eye is subjected to the two forces shown. Express each force in Cartesian vector form and then determine the resultant force. Find the magnitude and coordinate direction angles of the resultant force.

SOLUTION

$\mathbf{F}_1 = 300(-\cos 60° \sin 45° \mathbf{i} + \cos 60° \cos 45° \mathbf{j} + \sin 60° \mathbf{k})$

$= \{-106.07\mathbf{i} + 106.07\mathbf{j} + 259.81\mathbf{k}\}$ N

$= \{-106\mathbf{i} + 106\mathbf{j} + 260\mathbf{k}\}$ N **Ans.**

$\mathbf{F}_2 = 500(\cos 60° \mathbf{i} + \cos 45° \mathbf{j} + \cos 120° \mathbf{k})$

$= \{250.0\mathbf{i} + 353.55\mathbf{j} - 250.0\mathbf{k}\}$ N

$= \{250\mathbf{i} + 354\mathbf{j} - 250\mathbf{k}\}$ N **Ans.**

$\mathbf{F}_R = \mathbf{F}_1 + \mathbf{F}_2$

$= -106.07\mathbf{i} + 106.07\mathbf{j} + 259.81\mathbf{k} + 250.0\mathbf{i} + 353.55\mathbf{j} - 250.0\mathbf{k}$

$= 143.93\mathbf{i} + 459.62\mathbf{j} + 9.81\mathbf{k}$

$= \{144\mathbf{i} + 460\mathbf{j} + 9.81\mathbf{k}\}$ N **Ans.**

$F_R = \sqrt{143.93^2 + 459.62^2 + 9.81^2} = 481.73 \text{ N} = 482 \text{ N}$ **Ans.**

$$\mathbf{u}_{F_R} = \frac{\mathbf{F}_R}{F_R} = \frac{143.93\mathbf{i} + 459.62\mathbf{j} + 9.81\mathbf{k}}{481.73} = 0.2988\mathbf{i} + 0.9541\mathbf{j} + 0.02036\mathbf{k}$$

$\cos a = 0.2988$ $\quad a = 72.6°$ **Ans.**

$\cos b = 0.9541$ $\quad b = 17.4°$ **Ans.**

$\cos g = 0.02036$ $\quad g = 88.8°$ **Ans.**

Ans:
$\mathbf{F}_1 = \{-106\mathbf{i} + 106\mathbf{j} + 260\mathbf{k}\}$ N
$\mathbf{F}_2 = \{250\mathbf{i} + 354\mathbf{j} - 250\mathbf{k}\}$ N
$\mathbf{F}_R = \{144\mathbf{i} + 460\mathbf{j} + 9.81\mathbf{k}\}$ N
$F_R = 482$ N

© Pearson Education Limited 2017. All rights reserved. This material is protected under all copyright laws as they currently exist.
No portion of this material may be reproduced, in any form or by any means, without permission in writing from the publisher.

a = 72.6
b = 17.4
g = 88.8

© Pearson Education Limited 2017. All rights reserved. This material is protected under all copyright laws as they currently exist.
No portion of this material may be reproduced, in any form or by any means, without permission in writing from the publisher.

2–71.

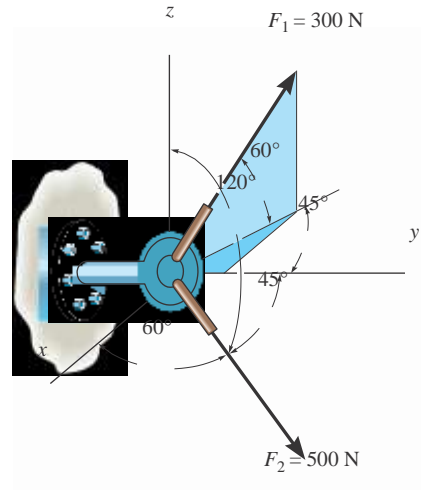

Determine the coordinate direction angles of $\mathbf{F}_1$.

SOLUTION

$$\mathbf{F}_1 = 300(-\cos 60° \sin 45° \mathbf{i} + \cos 60° \cos 45° \mathbf{j} + \sin 60° \mathbf{k})$$

$$= \{-106.07\mathbf{i} + 106.07\mathbf{j} + 259.81\mathbf{k}\} \text{ N}$$

$$= \{-106\mathbf{i} + 106\mathbf{j} + 260\mathbf{k}\} \text{ N}$$

$$\mathbf{u}_1 = \frac{\mathbf{F}_1}{300} = -0.3536\mathbf{i} + 0.3536\mathbf{j} + 0.8660\mathbf{k}$$

$a_1 = \cos^{-1}(-0.3536) = 111°$ **Ans.**

$b_1 = \cos^{-1}(0.3536) = 69.3°$ **Ans.**

$g_1 = \cos^{-1}(0.8660) = 30.0°$ **Ans.**

Ans:
$a_1 = 111$
$b_1 = 69.3$
$g_1 = 30.0$

© Pearson Education Limited 2017. All rights reserved. This material is protected under all copyright laws as they currently exist.
No portion of this material may be reproduced, in any form or by any means, without permission in writing from the publisher.

***2–72.**

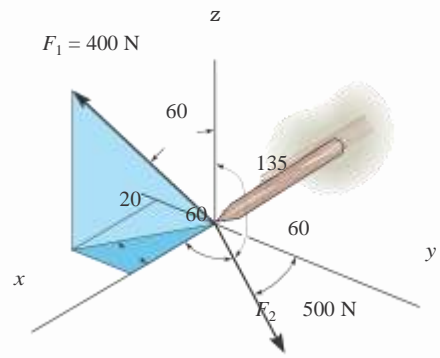

Determine the magnitude and coordinate direction angles of the resultant force, and sketch this vector on the coordinate system.

Solution

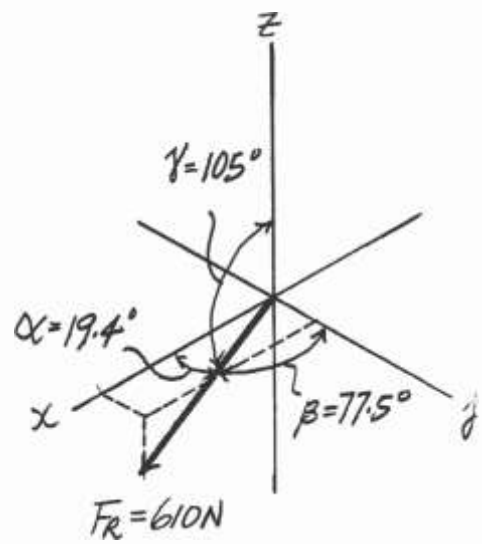

Cartesian Vector Notation. For $\mathbf{F}_1$ and $\mathbf{F}_2$,

$\mathbf{F}_1 = 400\,(\sin 60\ \cos 20\ \mathbf{i} - \sin 60\ \sin 20\ \mathbf{j} + \cos 60\ \mathbf{k})$

$= \{325.52\mathbf{i} - 118.48\mathbf{j} + 200\mathbf{k}\}$ N

$\mathbf{F}_2 = 500\,(\cos 60\ \mathbf{i} + \cos 60\ \mathbf{j} + \cos 135\ \mathbf{k})$

$= \{250\mathbf{i} + 250\mathbf{j} - 353.55\mathbf{k}\}$ N

Resultant Force.

$\mathbf{F}_R = \mathbf{F}_1 + \mathbf{F}_2$

$= (325.52\mathbf{i} - 118.48\mathbf{j} + 200\mathbf{k}) + (250\mathbf{i} + 250\mathbf{j} - 353.55\mathbf{k})$

$= \{575.52\mathbf{i} + 131.52\mathbf{j} - 153.55\,\mathbf{k}\}$ N

The magnitude of the resultant force is

$$F_R = \sqrt{(F_R)_x^2 + (F_R)_y^2 + (F_R)_z^2} = \sqrt{575.52^2 + 131.52^2 + (-153.55)^2}$$

$$= 610.00 \text{ N} = 610 \text{ N} \qquad \textbf{Ans.}$$

The coordinate direction angles are

$$\cos a = \frac{(F_R)_x}{F_R} = \frac{575.52}{610.00} \qquad a = 19.36 = 19.4 \qquad \textbf{Ans.}$$

$$\cos b = \frac{(F_R)_y}{F_R} = \frac{131.52}{610.00} \qquad b = 77.549 = 77.5 \qquad \textbf{Ans.}$$

$$\cos g = \frac{(F_R)_z}{F_R} = \frac{-153.55}{610.00} \qquad g = 104.58 = 105 \qquad \textbf{Ans.}$$

Ans:
$F_R = 610$ N
a = 19.4
b = 77.5
g = 105

© Pearson Education Limited 2017. All rights reserved. This material is protected under all copyright laws as they currently exist.
No portion of this material may be reproduced, in any form or by any means, without permission in writing from the publisher.

2–73.

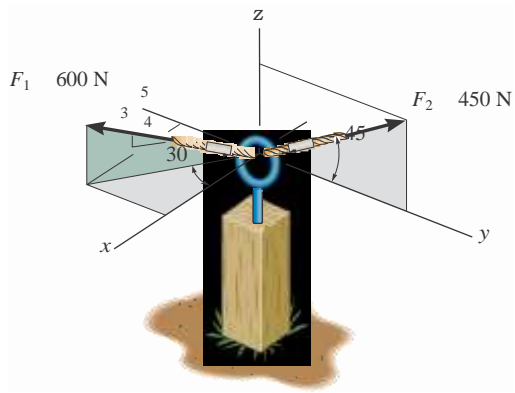

Determine the coordinate direction angles of force $\mathbf{F}_1$.

SOLUTION

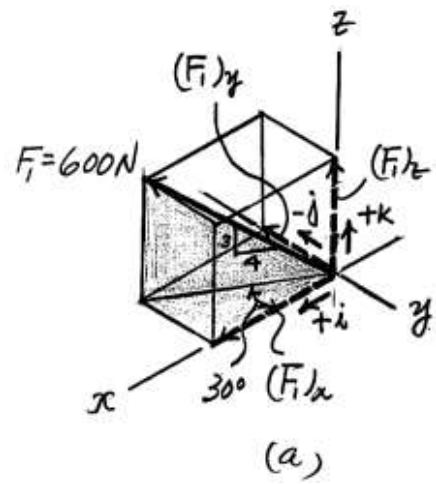

Rectangular Components: By referring to Figs. *a*, the *x*, *y*, and *z* components of $\mathbf{F}_1$ can be written as

$$(F_1)_x = 600\left(\frac{4}{5}\right)\cos 30^\circ \text{ N} \qquad (F_1)_y = 600\left(\frac{4}{5}\right)\sin 30^\circ \text{ N} \qquad (F_1)_z = 600\left(\frac{3}{5}\right) \text{ N}$$

Thus, $\mathbf{F}_1$ expressed in Cartesian vector form can be written as

$$\mathbf{F}_1 = 600\left(\frac{4}{5}\cos 30^\circ(+\mathbf{i}) + \frac{4}{5}\sin 30^\circ(-\mathbf{j}) + \frac{3}{5}(+\mathbf{k})\right) \text{ N}$$

$$= 600[0.6928\mathbf{i} - 0.4\mathbf{j} + 0.6\mathbf{k}] \text{ N}$$

Therefore, the unit vector for $\mathbf{F}_1$ is given by

$$\mathbf{u}_{F_1} = \frac{\mathbf{F}_1}{F_1} = \frac{600(0.6928\mathbf{i} - 0.4\mathbf{j} + 0.6\mathbf{k}}{600} = 0.6928\mathbf{i} - 0.4\mathbf{j} + 0.6\mathbf{k}$$

The coordinate direction angles of $\mathbf{F}_1$ are

$$a = \cos^{-1}(u_{F_1})_x = \cos^{-1}(0.6928) = 46.1^\circ \qquad \textbf{Ans.}$$

$$b = \cos^{-1}(u_{F_1})_y = \cos^{-1}(-0.4) = 114^\circ \qquad \textbf{Ans.}$$

$$g = \cos^{-1}(u_{F_1})_z = \cos^{-1}(0.6) = 53.1^\circ \qquad \textbf{Ans.}$$

Ans:

© Pearson Education Limited 2017. All rights reserved. This material is protected under all copyright laws as they currently exist.
No portion of this material may be reproduced, in any form or by any means, without permission in writing from the publisher.

a = 46.1
b = 114 g
= 53.1

© Pearson Education Limited 2017. All rights reserved. This material is protected under all copyright laws as they currently exist.
No portion of this material may be reproduced, in any form or by any means, without permission in writing from the publisher.

2–74.

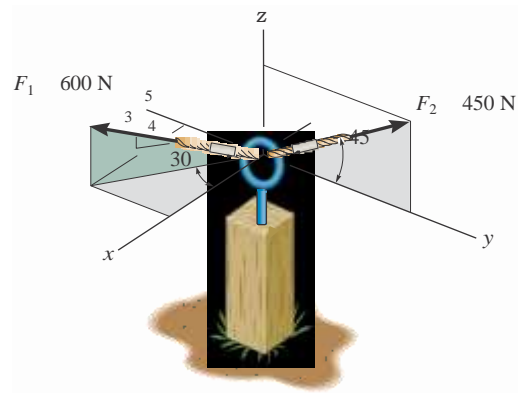

Determine the magnitude and coordinate direction angles of the resultant force acting on the eyebolt.

SOLUTION

Force Vectors: By resolving $\mathbf{F}_1$ and $\mathbf{F}_2$ into their x, y, and z components, as shown in Figs. a and b, respectively, they are expressed in Cartesian vector form as

$$\mathbf{F}_1 = 600\left(\frac{4}{5}\right)\cos 30°(+\mathbf{i}) + 600\left(\frac{4}{5}\right)\sin 30°(-\mathbf{j}) + 600\left(\frac{3}{5}\right)(+\mathbf{k})$$

$$= 5415.69\mathbf{i} - 240\mathbf{j} + 360\mathbf{k}6 \text{ N}$$

$$\mathbf{F}_2 = 0\mathbf{i} + 450\cos 45°(+\mathbf{j}) + 450\sin 45°(+\mathbf{k})$$

$$= 5318.20\mathbf{j} + 318.20\mathbf{k}6 \text{ N}$$

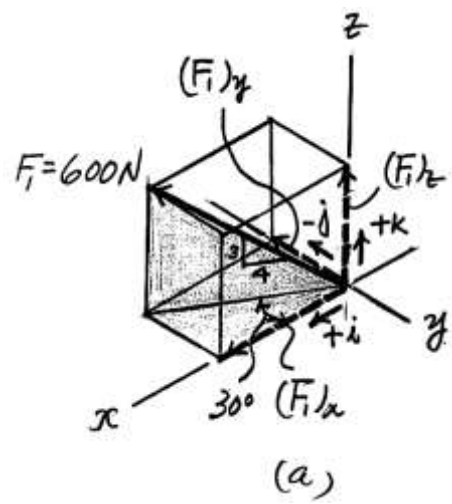

Resultant Force: The resultant force acting on the eyebolt can be obtained by vectorally adding $\mathbf{F}_1$ and $\mathbf{F}_2$. Thus,

$$\mathbf{F}_R = \mathbf{F}_1 + \mathbf{F}_2$$

$$= (415.69\mathbf{i} - 240\mathbf{j} + 360\mathbf{k}) + (318.20\mathbf{j} + 318.20\mathbf{k})$$

$$= 5415.69\mathbf{i} + 78.20\mathbf{j} + 678.20\mathbf{k}6 \text{ N}$$

The magnitude of $\mathbf{F}_R$ is given by

$$F_R = \sqrt{(F_R)_x^2 + (F_R)_y^2 + (F_R)_z^2}$$
$$= \sqrt{(415.69)^2 + (78.20)^2 + (678.20)^2} = 799.29 \text{ N} = 799 \text{ N} \qquad \textbf{Ans.}$$

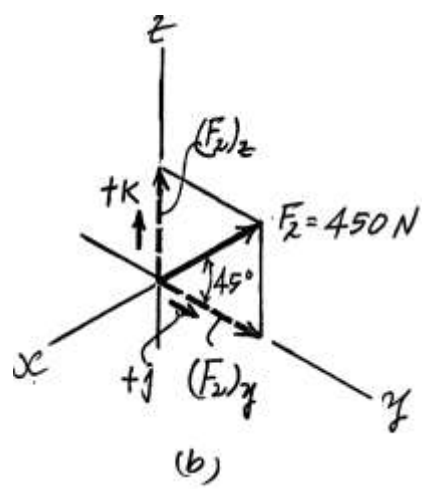

The coordinate direction angles of $\mathbf{F}_R$ are

$$a = \cos^{-1}\left(\frac{(F_R)_x}{F_R}\right) = \cos^{-1}\left(\frac{415.69}{799.29}\right) = 58.7° \qquad \textbf{Ans.}$$

$$b = \cos^{-1}\left(\frac{(F_R)_y}{F_R}\right) = \cos^{-1}\left(\frac{78.20}{799.29}\right) = 84.4° \qquad \textbf{Ans.}$$

$$g = \cos^{-1}\left(\frac{(F_R)_z}{F_R}\right) = \cos^{-1}\left(\frac{678.20}{799.29}\right) = 32.0° \qquad \textbf{Ans.}$$

Ans:
$F_R = 799$ N
a = 58.7
b = 84.4

© Pearson Education Limited 2017. All rights reserved. This material is protected under all copyright laws as they currently exist.
No portion of this material may be reproduced, in any form or by any means, without permission in writing from the publisher.

$g = 32.0$

© Pearson Education Limited 2017. All rights reserved. This material is protected under all copyright laws as they currently exist.
No portion of this material may be reproduced, in any form or by any means, without permission in writing from the publisher.

2–75.

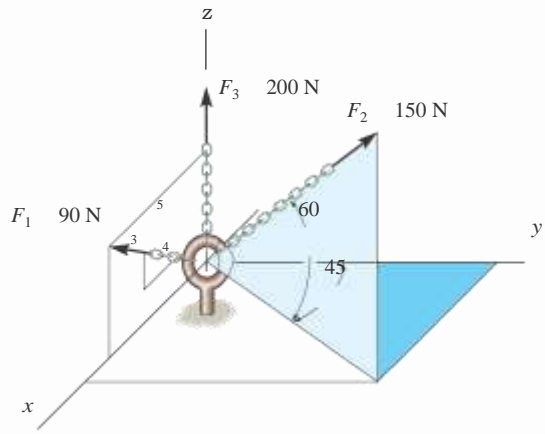

Express each force in Cartesian vector form.

Solution

Cartesian Vector Notation. For $\mathbf{F}_1$, $\mathbf{F}_2$ and $\mathbf{F}_3$,

$$\mathbf{F}_1 = 90\left(\frac{4}{5}\mathbf{i} + \frac{3}{5}\mathbf{k}\right) = \{72.0\mathbf{i} + 54.0\mathbf{k}\}\text{ N}$$ **Ans.**

$$\mathbf{F}_2 = 150\,(\cos 60\ \sin 45\ \mathbf{i} + \cos 60\ \cos 45\ \mathbf{j} + \sin 60\ \mathbf{k})$$

$$= \{53.03\mathbf{i} + 53.03\mathbf{j} + 129.90\mathbf{k}\}\text{ N}$$

$$= \{53.0\mathbf{i} + 53.0\mathbf{j} + 130\mathbf{k}\}\text{ N}$$ **Ans.**

$$\mathbf{F}_3 = \{200\,\mathbf{k}\}$$ **Ans.**

Ans:
$\mathbf{F}_1 = \{72.0\mathbf{i} + 54.0\mathbf{k}\}$ N
$\mathbf{F}_2 = \{53.0\mathbf{i} + 53.0\mathbf{j} + 130\mathbf{k}\}$ N
$\mathbf{F}_3 = \{200\,\mathbf{k}\}$

© Pearson Education Limited 2017. All rights reserved. This material is protected under all copyright laws as they currently exist.
No portion of this material may be reproduced, in any form or by any means, without permission in writing from the publisher.

***2–76.**

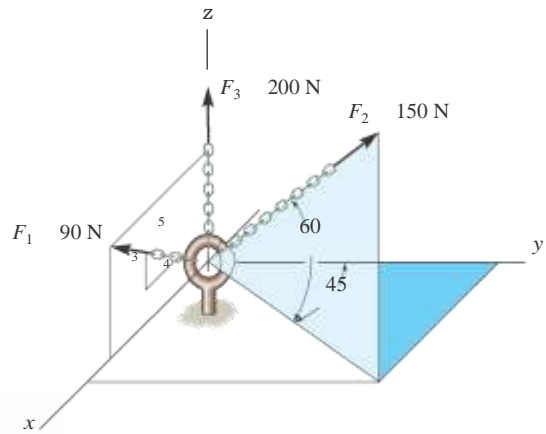

Determine the magnitude and coordinate direction angles of the resultant force, and sketch this vector on the coordinate system.

Solution

Cartesian Vector Notation. For $\mathbf{F}_1$, $\mathbf{F}_2$ and $\mathbf{F}_3$,

$$\mathbf{F}_1 = 90\left(\frac{4}{5}\mathbf{i} + \frac{3}{5}\mathbf{k}\right) = \{72.0\mathbf{i} + 54.0\mathbf{k}\}\text{ N}$$

$$\mathbf{F}_2 = 150\,(\cos 60\ \sin 45\ \mathbf{i} + \cos 60\ \cos 45\ \mathbf{j} + \sin 60\ \mathbf{k})$$

$$= \{53.03\mathbf{i} + 53.03\mathbf{j} + 129.90\mathbf{k}\}\text{ N}$$

$$\mathbf{F}_3 = \{200\text{ k}\}\text{ N}$$

Resultant Force.

$$\mathbf{F} = \mathbf{F}_1 + \mathbf{F}_2 + \mathbf{F}_3$$

$$= (72.0\mathbf{i} + 54.0\mathbf{k}) + (53.03\mathbf{i} + 53.03\mathbf{j} + 129.90\mathbf{k}) + (200\mathbf{k})$$

$$= \{125.03\mathbf{i} + 53.03\mathbf{j} + 383.90\}\text{ N}$$

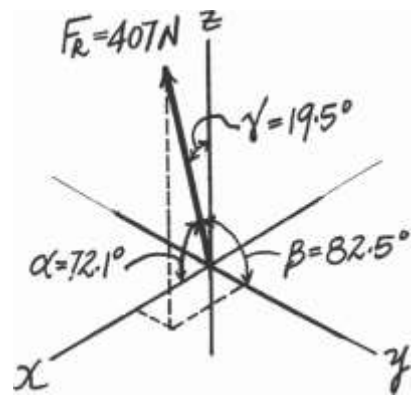

The magnitude of the resultant force is

$$F_R = \sqrt{(F_R)_x^2 + (F_R)_y^2 + (F_R)_z^2} = \sqrt{125.03^2 + 53.03^2 + 383.90^2}$$

$$= 407.22\text{ N} = 407\text{ N} \qquad \textbf{Ans.}$$

And the coordinate direction angles are

$$\cos a = \frac{(F_R)_x}{F_R} = \frac{125.03}{407.22}; \qquad a = 72.12 = 72.1 \qquad \textbf{Ans.}$$

$$\cos b = \frac{(F_R)_y}{F_R} = \frac{53.03}{407.22}; \qquad b = 82.52 = 82.5 \qquad \textbf{Ans.}$$

$$\cos g = \frac{(F_R)_z}{F_R} = \frac{383.90}{407.22}; \qquad g = 19.48 = 19.5 \qquad \textbf{Ans.}$$

Ans:
$F_R = 407$ N
a = 72.1
b = 82.5
g = 19.5

© Pearson Education Limited 2017. All rights reserved. This material is protected under all copyright laws as they currently exist.
No portion of this material may be reproduced, in any form or by any means, without permission in writing from the publisher.

2–77.

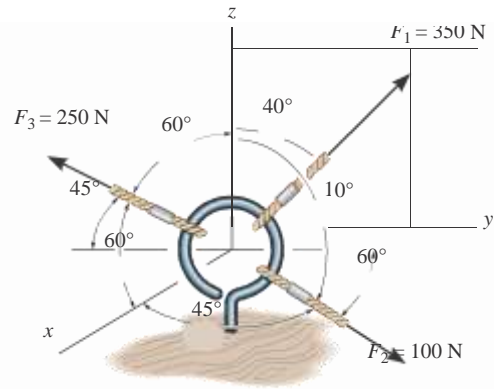

The cables attached to the screw eye are subjected to the three forces shown. Express each force in Cartesian vector form and determine the magnitude and coordinate direction angles of the resultant force.

SOLUTION

Cartesian Vector Notation:

$\mathbf{F}_1 = 3505\sin 40°\mathbf{j} + \cos 40°\mathbf{k}6 \text{ N}$

$= 5224.98\mathbf{j} + 268.12\mathbf{k}6 \text{ N}$

$= 5225\mathbf{j} + 268\mathbf{k}6 \text{ N}$ **Ans.**

$\mathbf{F}_2 = 1005\cos 45°\mathbf{i} + \cos 60°\mathbf{j} + \cos 120°\mathbf{k}6 \text{ N}$

$= 570.71\mathbf{i} + 50.0\mathbf{j} - 50.0\mathbf{k}6 \text{ N}$

$= 570.7\mathbf{i} + 50.0\mathbf{j} - 50.0\mathbf{k}6 \text{ N}$ **Ans.**

$\mathbf{F}_3 = 2505\cos 60°\mathbf{i} + \cos 135°\mathbf{j} + \cos 60°\mathbf{k}6 \text{ N}$

$= 5125.0\mathbf{i} - 176.78\mathbf{j} + 125.0\mathbf{k}6 \text{ N}$

$= 5125\mathbf{i} - 177\mathbf{j} + 125\mathbf{k}6 \text{ N}$ **Ans.**

Resultant Force:

$\mathbf{F}_R = \mathbf{F}_1 + \mathbf{F}_2 + \mathbf{F}_3$

$= 5170.71 + 125.02\mathbf{i} + 1224.98 + 50.0 - 176.782\mathbf{j} + 1268.12 - 50.0 + 125.02\mathbf{k}6 \text{ N}$

$= 5195.71\mathbf{i} + 98.20\mathbf{j} + 343.12\mathbf{k}6 \text{ N}$

The magnitude of the resultant force is

$$F_R = \sqrt{F_{R_x}^2 + F_{R_y}^2 + F_{R_z}^2}$$
$$= \sqrt{195.71^2 + 98.20^2 + 343.12^2}$$
$$= 407.03 \text{ N} = 407 \text{ N}$$ **Ans.**

The coordinate direction angles are

$$\cos a = \frac{F_{R_x}}{F_R} = \frac{195.71}{407.03} \qquad a = 61.3°$$ **Ans.**

$$\cos b = \frac{F_{R_y}}{F_R} = \frac{98.20}{407.03} \qquad b = 76.0°$$ **Ans.**

$$\cos g = \frac{F_{R_z}}{F_R} = \frac{343.12}{407.03} \qquad g = 32.5°$$ **Ans.**

Ans:

$\mathbf{F}_1 = \{225\mathbf{j} + 268\mathbf{k}\}$ N

$\mathbf{F}_2 = \{70.7\mathbf{i} + 50.0\mathbf{j} - 50.0\mathbf{k}\}$ N
$\mathbf{F}_3 = \{125\mathbf{i} - 177\mathbf{j} + 125\mathbf{k}\}$ N
$F_R = 407$ N
a = 61.3
b = 76.0

© Pearson Education Limited 2017. All rights reserved. This material is protected under all copyright laws as they currently exist.
No portion of this material may be reproduced, in any form or by any means, without permission in writing from the publisher.

$g = 32.5$

© Pearson Education Limited 2017. All rights reserved. This material is protected under all copyright laws as they currently exist.
No portion of this material may be reproduced, in any form or by any means, without permission in writing from the publisher.

2–

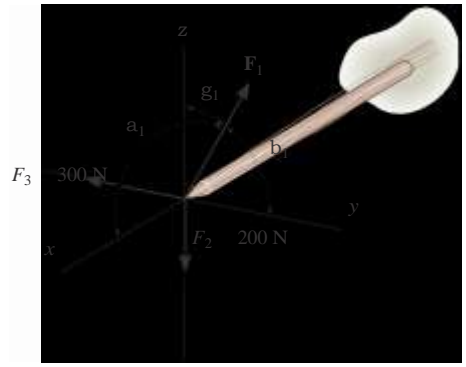

78. The mast is subjected to the three forces shown. Determine the coordinate direction angles a_1, b_1, g_1 of $\mathbf{F}_1$ so that the resultant force acting on the mast is $\mathbf{F}_R = \{350\mathbf{i}\}$ N.

Solution

$\mathbf{F}_1 = 500 \cos a_1\mathbf{i} + 500 \cos b_1\mathbf{j} + 500 \cos g_1\mathbf{k}$

$\mathbf{F}_R = \mathbf{F}_1 + (-300\mathbf{j}) + (-200\mathbf{k})$

$350\mathbf{i} = 500 \cos a_1\mathbf{i} + (500 \cos b_1 - 300)\mathbf{j} + (500 \cos g_1 - 200)\mathbf{k}$

$350 = 500 \cos a_1; \qquad a_1 = 45.6$ **Ans.**

$0 = 500 \cos b_1 - 300; \qquad b_1 = 53.1$ **Ans.**

$0 = 500 \cos g_1 - 200; \qquad g_1 = 66.4$ **Ans.**

Ans:
$a_1 = 45.6$
$b_1 = 53.1$
$g_1 = 66.4$

© Pearson Education Limited 2017. All rights reserved. This material is protected under all copyright laws as they currently exist.
No portion of this material may be reproduced, in any form or by any means, without permission in writing from the publisher.

2–

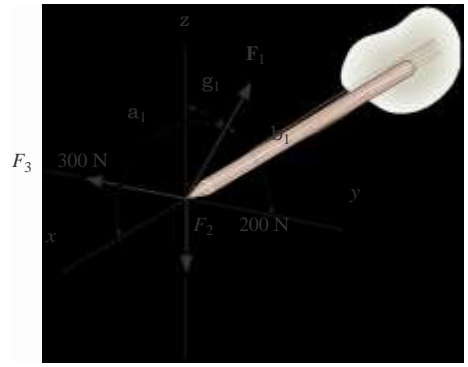

79. The mast is subjected to the three forces shown. Determine the coordinate direction angles a_1, b_1, g_1 of $\mathbf{F}_1$ so that the resultant force acting on the mast is zero.

Solution

$\mathbf{F}_1 = 5500 \cos a_1 \mathbf{i} + 500 \cos b_1 \mathbf{j} + 500 \cos g_1 \mathbf{k} 6 \text{N}$

$\mathbf{F}_2 = 5 -200\mathbf{k} 6 \text{N}$

$\mathbf{F}_3 = 5 -300\mathbf{j} 6 \text{N}$

$\mathbf{F}_R = \mathbf{F}_1 + \mathbf{F}_2 + \mathbf{F}_3 = 0$

$500 \cos a_1 = 0; \quad a_1 = 90$ **Ans.**

$500 \cos b_1 = 300; \quad b_1 = 53.1$ **Ans.**

$500 \cos g_1 = 200; \quad g_1 = 66.4$ **Ans.**

Ans:
$a_1 = 90$
$b_1 = 53.1$
$g_1 = 66.4$

© Pearson Education Limited 2017. All rights reserved. This material is protected under all copyright laws as they currently exist.
No portion of this material may be reproduced, in any form or by any means, without permission in writing from the publisher.

***2–80.**

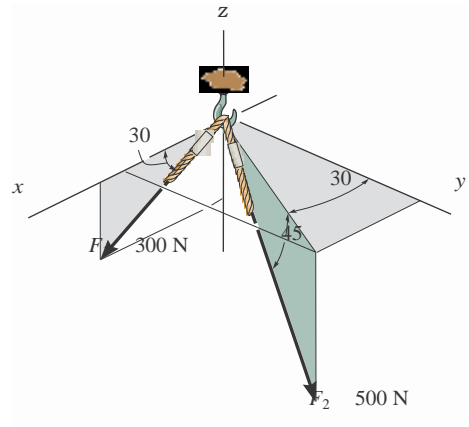

Express each force as a Cartesian vector.

SOLUTION

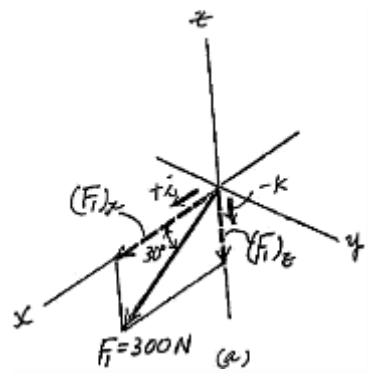

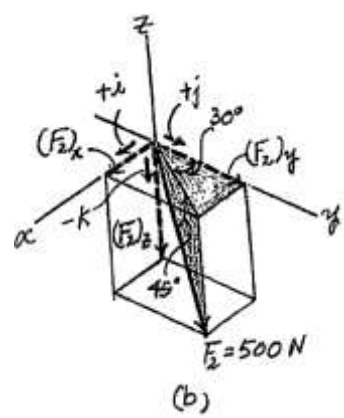

Rectangular Components: By referring to Figs. *a* and *b*, the *x*, *y*, and *z* components of $\mathbf{F}_1$ and $\mathbf{F}_2$ can be written as

$(F_1)_x = 300 \cos 30° = 259.8 \text{ N}$ $\qquad$ $(F_2)_x = 500 \cos 45° \sin 30° = 176.78 \text{ N}$

$(F_1)_y = 0$ $\qquad$ $(F_2)_y = 500 \cos 45° \cos 30° = 306.19 \text{ N}$

$(F_1)_t = 300 \sin 30° = 150 \text{ N}$ $\qquad$ $(F_2)_z = 500 \sin 45° = 353.55 \text{ N}$

Thus, $\mathbf{F}_1$ and $\mathbf{F}_2$ can be written in Cartesian vector form as

$$\mathbf{F}_1 = 259.81(+\mathbf{i}) + 0\mathbf{j} + 150(-\mathbf{k})$$

$$= \{260\mathbf{i} - 150\mathbf{k}\} \text{ N} \qquad \textbf{Ans.}$$

$$\mathbf{F}_2 = 176.78(+\mathbf{i}) + 306.19(+\mathbf{j}) + 353.55(-\mathbf{k})$$

$$= 2\{177\mathbf{i} + 306\mathbf{j} - 354\mathbf{k}\} \text{ N} \qquad \textbf{Ans.}$$

Ans:
$\mathbf{F}_1 = \{260\mathbf{i} - 150\mathbf{k}\}$ N
$\mathbf{F}_2 = 2\{177\mathbf{i} + 306\mathbf{j} - 354\mathbf{k}\}$ N

© Pearson Education Limited 2017. All rights reserved. This material is protected under all copyright laws as they currently exist.
No portion of this material may be reproduced, in any form or by any means, without permission in writing from the publisher.

2–81.

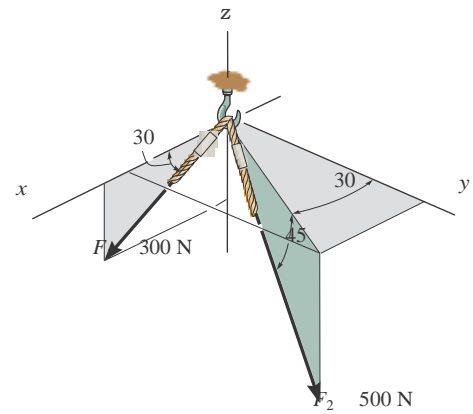

Determine the magnitude and coordinate direction angles of the resultant force acting on the hook.

SOLUTION

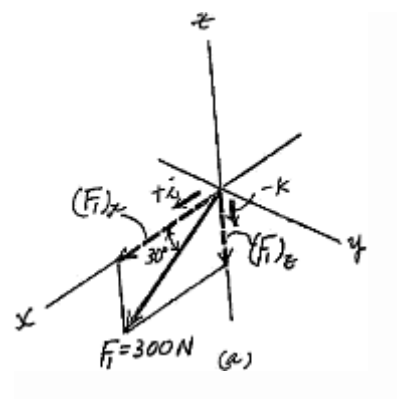

Force Vectors: By resolving $\mathbf{F}_1$ and $\mathbf{F}_2$ into their x, y, and z components, as shown in Figs. a and b, respectively, $\mathbf{F}_1$ and $\mathbf{F}_2$ can be expessed in Cartesian vector form as

$$\mathbf{F}_1 = 300\cos 30°(+\mathbf{i}) + 0\mathbf{j} + 300\sin 30°(-\mathbf{k})$$

$$= \{259.81\mathbf{i} - 150\mathbf{k}\}\text{ N}$$

$$\mathbf{F}_2 = 500\cos 45°\sin 30°(+\mathbf{i}) + 500\cos 45°\cos 30°(+\mathbf{j}) + 500\sin 45°(-\mathbf{k})$$
$$= \{176.78\mathbf{i} - 306.19\mathbf{j} - 353.55\mathbf{k}\}\text{ N}$$

Resultant Force: The resultant force acting on the hook can be obtained by vectorally adding $\mathbf{F}_1$ and $\mathbf{F}_2$. Thus,

$$\mathbf{F}_R = \mathbf{F}_1 + \mathbf{F}_2$$

$$= (259.81\mathbf{i} - 150\mathbf{k}) + (176.78\mathbf{i} + 306.19\mathbf{j} - 353.55\mathbf{k})$$

$$= \{436.58\mathbf{i}) + 306.19\mathbf{j} - 503.55\mathbf{k}\}\text{ N}$$

The magnitude of $\mathbf{F}_R$ is

$$F_R = \sqrt{(F_R)_x^2 + (F_R)_y^2 (F_R)_z^2}$$

$$= \sqrt{(436.58)^2 + (306.19)^2 + (-503.55)^2} = 733.43\text{ N} = 733\text{ N} \qquad \textbf{Ans.}$$

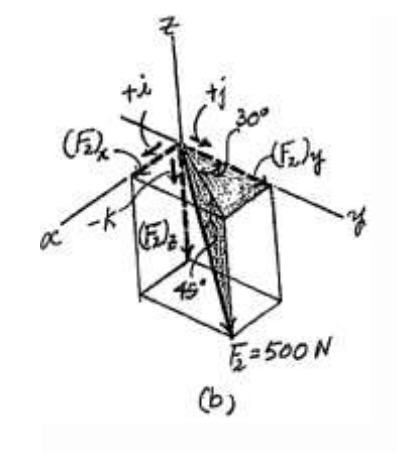

The coordinate direction angles of $\mathbf{F}_R$ are

$$u_x = \cos^{-1}\left(\frac{(F_R)_x}{F_R}\right) = \cos^{-1}\left(\frac{436.58}{733.43}\right) = 53.5° \qquad \textbf{Ans.}$$

$$u_y = \cos^{-1}\left(\frac{(F_R)_y}{F_R}\right) = \cos^{-1}\left(\frac{306.19}{733.43}\right) = 65.3° \qquad \textbf{Ans.}$$

$$u_z = \cos^{-1}\left(\frac{(F_R)_z}{F_R}\right) = \cos^{-1}\left(\frac{-503.55}{733.43}\right) = 133° \qquad \textbf{Ans.}$$

Ans:

© Pearson Education Limited 2017. All rights reserved. This material is protected under all copyright laws as they currently exist.
No portion of this material may be reproduced, in any form or by any means, without permission in writing from the publisher.

$F_R = 733$ N
$u_x = 53.5$
$u_y = 65.3$
$u_z = 133$

© Pearson Education Limited 2017. All rights reserved. This material is protected under all copyright laws as they currently exist.
No portion of this material may be reproduced, in any form or by any means, without permission in writing from the publisher.

2–82.

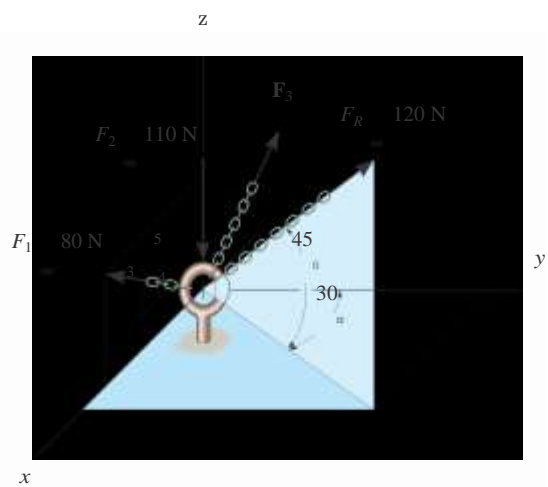

Three forces act on the ring. If the resultant force $\mathbf{F}_R$ has a magnitude and direction as shown, determine the magnitude and the coordinate direction angles of force $\mathbf{F}_3$.

SOLUTION

Cartesian Vector Notation:

$$\mathbf{F}_R = 120\{\cos 45°\sin 30°\mathbf{i} + \cos 45°\cos 30°\mathbf{j} + \sin 45°\mathbf{k}\}\text{ N}$$

$$= \{42.43\mathbf{i} + 73.48\mathbf{j} + 84.85\mathbf{k}\}\text{ N}$$

$$\mathbf{F}_1 = 80\left(\frac{4}{5}\mathbf{i} + \frac{3}{5}\mathbf{k}\right)\text{ N} = \{64.0\mathbf{i} + 48.0\mathbf{k}\}\text{ N}$$

$$\mathbf{F}_2 = \{-110\mathbf{k}\}\text{ N}$$

$$\mathbf{F}_3 = \{F_{3_x}\mathbf{i} + F_{3_y}\mathbf{j} + F_{3_z}\mathbf{k}\}\text{ N}$$

Resultant Force:

$$\mathbf{F}_R = \mathbf{F}_1 + \mathbf{F}_2 + \mathbf{F}_3$$

$$\{42.43\mathbf{i} + 73.48\mathbf{j} + 84.85\mathbf{k}\} = (64.0 + F_{3_x})\mathbf{i} + F_{3_y}\mathbf{j} + (48.0 - 110 + F_{3_z})\mathbf{k}$$

Equating **i**, **j** and **k** components, we have

$$64.0 + F_{3_x} = 42.43 \qquad F_{3_x} = -21.57\text{ N}$$

$$F_{3_y} = 73.48\text{ N}$$

$$48.0 - 110 + F_{3_z} = 84.85 \qquad F_{3_z} = 146.85\text{ N}$$

The magnitude of force $\mathbf{F}_3$ is

$$F_3 = \sqrt{F_{3_x}^2 + F_{3_y}^2 + F_{3_z}^2}$$

$$= \sqrt{(-21.57)^2 + 73.48^2 + 146.85^2}$$

$$= 165.62\text{ N} = 166\text{ N} \qquad \textbf{Ans.}$$

The coordinate direction angles for $\mathbf{F}_3$ are

$$\cos a = \frac{F_{3_x}}{F_3} = \frac{-21.57}{165.62} \qquad a = 97.5° \qquad \textbf{Ans.}$$

$$\cos b = \frac{F_{3_y}}{F_3} = \frac{73.48}{165.62} \qquad b = 63.7° \qquad \textbf{Ans.}$$

$$\cos g = \frac{F_{3_z}}{F_3} = \frac{146.85}{165.62} \qquad g = 27.5° \qquad \textbf{Ans.}$$

Ans:
$F_3 = 166$ N
a = 97.5

© Pearson Education Limited 2017. All rights reserved. This material is protected under all copyright laws as they currently exist.
No portion of this material may be reproduced, in any form or by any means, without permission in writing from the publisher.

b = 63.7
g = 27.5

© Pearson Education Limited 2017. All rights reserved. This material is protected under all copyright laws as they currently exist.
No portion of this material may be reproduced, in any form or by any means, without permission in writing from the publisher.

2–83.

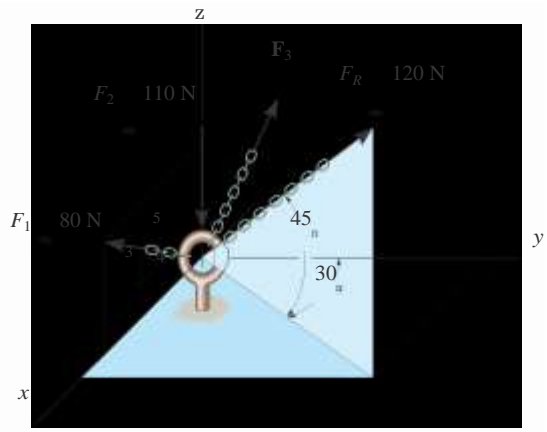

Determine the coordinate direction angles of $\mathbf{F}_1$ and $\mathbf{F}_R$.

SOLUTION

Unit Vector of $\mathbf{F_1}$ ***and*** $\mathbf{F}_R$***:***

$$\mathbf{u}_{F_1} = \frac{4}{5}\mathbf{i} + \frac{3}{5}\mathbf{k} = 0.8\mathbf{i} + 0.6\mathbf{k}$$

$$\mathbf{u}_R = \cos 45° \sin 30°\mathbf{i} + \cos 45° \cos 30°\mathbf{j} + \sin 45°\mathbf{k}$$

$$= 0.3536\mathbf{i} + 0.6124\mathbf{j} + 0.7071\mathbf{k}$$

Thus, the coordinate direction angles $\mathbf{F}_1$ and $\mathbf{F}_R$ are

$\cos a_{F_1} = 0.8$ $\quad a_{F_1} = 36.9°$ **Ans.**

$\cos b_{F_1} = 0$ $\quad b_{F_1} = 90.0°$ **Ans.**

$\cos g_{F_1} = 0.6$ $\quad g_{F_1} = 53.1°$ **Ans.**

$\cos a_R = 0.3536$ $\quad a_R = 69.3°$ **Ans.**

$\cos b_R = 0.6124$ $\quad b_R = 52.2°$ **Ans.**

$\cos g_R = 0.7071$ $\quad g_R = 45.0°$ **Ans.**

Ans:
$a_{F_1} = 36.9$
$b_{F_1} = 90.0$
$g_{F_1} = 53.1$
$a_R = 69.3$
$b_R = 52.2$
$g_R = 45.0$

© Pearson Education Limited 2017. All rights reserved. This material is protected under all copyright laws as they currently exist.
No portion of this material may be reproduced, in any form or by any means, without permission in writing from the publisher.

***2–84.**

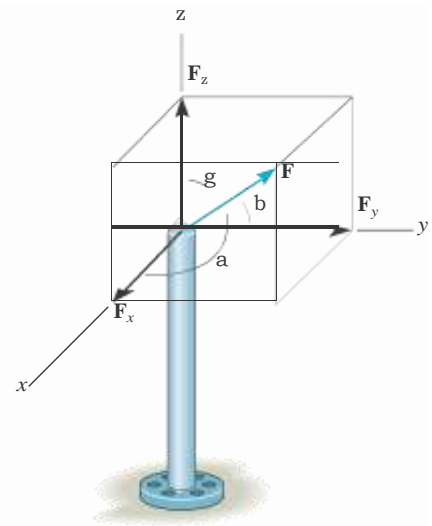

The pole is subjected to the force **F**, which has components acting along the *x, y, z* axes as shown. If the magnitude of **F** is 3 kN, $b = 30°$, and $g = 75°$, determine the magnitudes of its three components.

SOLUTION

$$\cos^2 a + \cos^2 b + \cos^2 g = 1$$

$$\cos^2 a + \cos^2 30° + \cos^2 75° = 1$$

$$a = 64.67°$$

$F_x = 3 \cos 64.67° = 1.28$ kN **Ans.**

$F_y = 3 \cos 30° = 2.60$ kN **Ans.**

$F_z = 3 \cos 75° = 0.776$ kN **Ans.**

Ans:
$F_x = 1.28$ kN
$F_y = 2.60$ kN
$F_z = 0.776$ kN

© Pearson Education Limited 2017. All rights reserved. This material is protected under all copyright laws as they currently exist.
No portion of this material may be reproduced, in any form or by any means, without permission in writing from the publisher.

2–85.

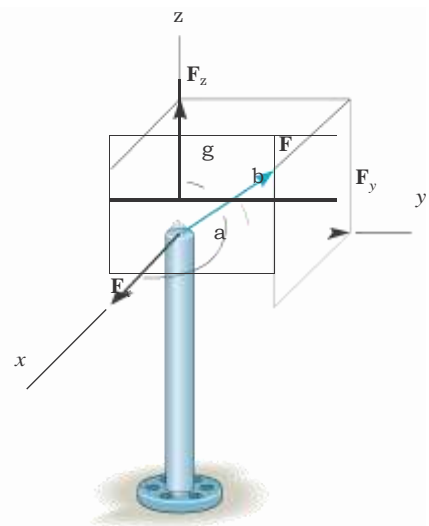

The pole is subjected to the force **F** which has components $F_x = 1.5$ kN and $F_z = 1.25$ kN. If $b = 75°$, determine the magnitudes of **F** and $\mathbf{F}_y$.

SOLUTION

$$\cos^2 a + \cos^2 b + \cos^2 g = 1$$

$$a\frac{1.5}{F}b^2 + \cos^2 75° + a\frac{1.25}{F}b^2 = 1$$

$F = 2.02$ kN **Ans.**

$F_y = 2.02 \cos 75° = 0.523$ kN **Ans.**

Ans:
$F = 2.02$ kN, $F_y = 0.523$ kN

© Pearson Education Limited 2017. All rights reserved. This material is protected under all copyright laws as they currently exist.
No portion of this material may be reproduced, in any form or by any means, without permission in writing from the publisher.

2–86.

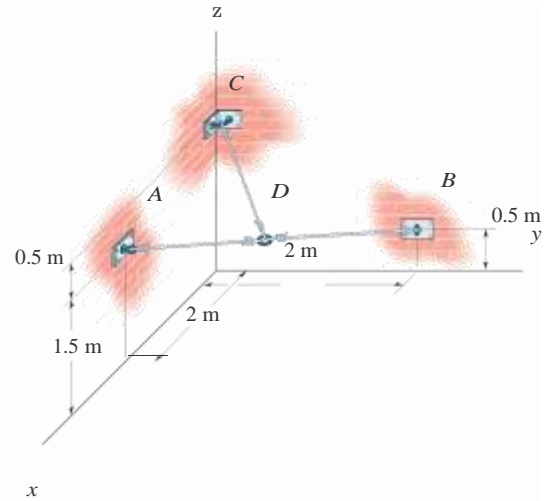

Determine the lengths of wires *AD, BD*, and *CD*. The ring at *D* is midway between *A* and *B*.

SOLUTION

$$D\left(\frac{2+0}{2}, \frac{0+2}{2}, \frac{1.5+0.5}{2}\right) \text{ m} = D(1, 1, 1) \text{ m}$$

$$\mathbf{r}_{AD} = (1-2)\mathbf{i} + (1-0)\mathbf{j} + (1-1.5)\mathbf{k}$$

$$= -1\mathbf{i} + 1\mathbf{j} - 0.5\mathbf{k}$$

$$\mathbf{r}_{BD} = (1-0)\mathbf{i} + (1-2)\mathbf{j} + (1-0.5)\mathbf{k}$$

$$= 1\mathbf{i} - 1\mathbf{j} + 0.5\mathbf{k}$$

$$\mathbf{r}_{CD} = (1-0)\mathbf{i} + (1-0)\mathbf{j} + (1-2)\mathbf{k}$$

$$= 1\mathbf{i} + 1\mathbf{j} - 1\mathbf{k}$$

$$r_{AD} = \sqrt{(-1)^2 + 1^2 + (-0.5)^2} = 1.50 \text{ m} \qquad \textbf{Ans.}$$

$$r_{BD} = \sqrt{1^2 + (-1)^2 + 0.5^2} = 1.50 \text{ m} \qquad \textbf{Ans.}$$

$$r_{CD} = \sqrt{1^2 + 1^2 + (-1)^2} = 1.73 \text{ m} \qquad \textbf{Ans.}$$

Ans:

© Pearson Education Limited 2017. All rights reserved. This material is protected under all copyright laws as they currently exist.
No portion of this material may be reproduced, in any form or by any means, without permission in writing from the publisher.

$r_{AD} = 1.50 \text{ m}$
$r_{BD} = 1.50 \text{ m}$
$r_{CD} = 1.73 \text{ m}$

© Pearson Education Limited 2017. All rights reserved. This material is protected under all copyright laws as they currently exist.
No portion of this material may be reproduced, in any form or by any means, without permission in writing from the publisher.

2–87.

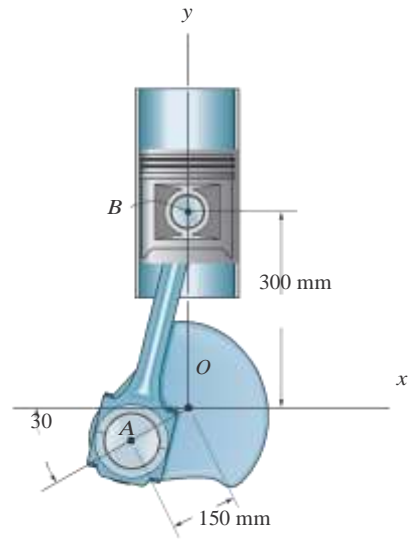

Determine the length of the connecting rod AB by first formulating a Cartesian position vector from A to B and then determining its magnitude.

Solution

Position Vector. The coordinates of points A and B are $A(-150\cos 30\,,\ -150\sin 30\,)$ mm and $B(0,\ 300)$ mm respectively. Then

$$\mathbf{r}_{AB} = [0 - (-150\cos 30\,)]\mathbf{i} + [300 - (-150\sin 30\,)]\mathbf{j}$$

$$= \{129.90\mathbf{i} + 375\mathbf{j}\}\text{ mm}$$

Thus, the magnitude of $\mathbf{r}_{AB}$ is

$$r_{AB} = \sqrt{129.90^2 + 375^2} = 396.86\text{ mm} = 397\text{ mm}$$ **Ans.**

Ans:
$r_{AB} = 397$ mm

© Pearson Education Limited 2017. All rights reserved. This material is protected under all copyright laws as they currently exist.
No portion of this material may be reproduced, in any form or by any means, without permission in writing from the publisher.

***2–88.**

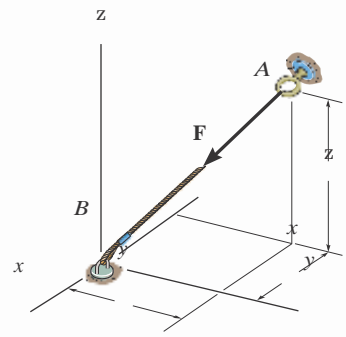

If $\mathbf{F} = \{350\mathbf{i} - 250\mathbf{j} - 450\mathbf{k}\}$ N and cable AB is 9 m long, determine the x, y, z coordinates of point A.

SOLUTION

Position Vector: The position vector $\mathbf{r}_{AB}$, directed from point A to point B, is given by

$$\mathbf{r}_{AB} = [0 - (-x)]\mathbf{i} + (0 - y)\mathbf{j} + (0 - z)\mathbf{k}$$

$$= x\mathbf{i} - y\mathbf{j} - z\mathbf{k}$$

Unit Vector: Knowing the magnitude of $\mathbf{r}_{AB}$ is 9 m, the unit vector for $\mathbf{r}_{AB}$ is given by

$$\mathbf{u}_{AB} = \frac{\mathbf{r}_{AB}}{r_{AB}} = \frac{x\mathbf{i} - y\mathbf{j} - z\mathbf{k}}{9}$$

The unit vector for force **F** is

$$\mathbf{u}_F = \frac{\mathbf{F}}{F} = \frac{350\mathbf{i} - 250\mathbf{j} - 450\mathbf{k}}{\sqrt{350^2 + (-250)^2 + (-450)^2}} = 0.5623\mathbf{i} - 0.4016\mathbf{j} - 0.7229\mathbf{k}$$

Since force **F** is also directed from point A to point B, then

$$\mathbf{u}_{AB} = \mathbf{u}_F$$

$$\frac{x\mathbf{i} - y\mathbf{j} - z\mathbf{k}}{9} = 0.5623\mathbf{i} - 0.4016\mathbf{j} - 0.7229\mathbf{k}$$

Equating the **i**, **j**, and **k** components,

$\frac{x}{9} = 0.5623$ $\quad$ $x = 5.06$ m $\quad$ **Ans.**

$\frac{-y}{9} = -0.4016$ $\quad$ $y = 3.61$ m $\quad$ **Ans.**

$\frac{-z}{9} = 0.7229$ $\quad$ $z = 6.51$ m $\quad$ **Ans.**

Ans:
$x = 5.06$ m
$y = 3.61$ m
$z = 6.51$ m

© Pearson Education Limited 2017. All rights reserved. This material is protected under all copyright laws as they currently exist.
No portion of this material may be reproduced, in any form or by any means, without permission in writing from the publisher.

2–89.

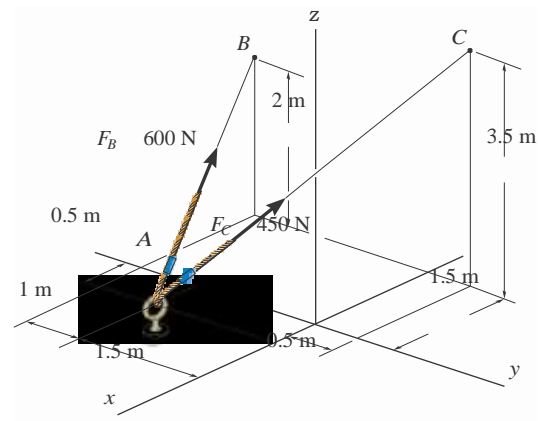

Determine the magnitude and coordinate direction angles of the resultant force acting at A.

SOLUTION

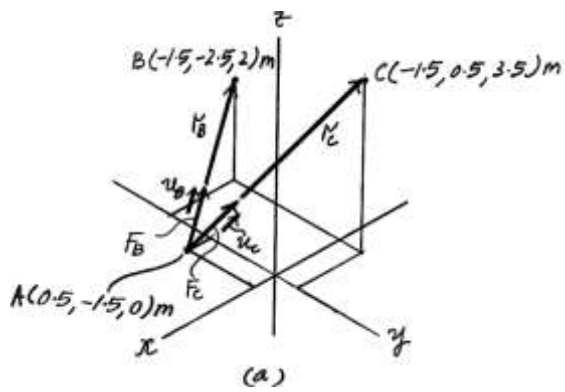

Force Vectors: The unit vectors $\mathbf{u}_B$ and $\mathbf{u}_C$ of $\mathbf{F}_B$ and $\mathbf{F}_C$ must be determined first. From Fig. *a*

$$\mathbf{u}_B = \frac{\mathbf{r}_B}{r_B} = \frac{(-1.5 - 0.5)\mathbf{i} + [-2.5 - (-1.5)]\mathbf{j} + (2 - 0)\mathbf{k}}{\sqrt{(-1.5 - 0.5)^2 + [-2.5 - (-1.5)]^2 + (2 - 0)^2}}$$

$$= -\frac{2}{3}\mathbf{i} - \frac{1}{3}\mathbf{j} + \frac{2}{3}\mathbf{k}$$

$$\mathbf{u}_C = \frac{\mathbf{r}_C}{r_C} = \frac{(-1.5 - 0.5)\mathbf{i} + [0.5 - (-1.5)]\mathbf{j} + (3.5 - 0)\mathbf{k}}{\sqrt{(-1.5 - 0.5)^2 + [0.5 - (-1.5)]^2 + (3.5 - 0)^2}}$$

$$= -\frac{4}{9}\mathbf{i} + \frac{4}{9}\mathbf{j} + \frac{7}{9}\mathbf{k}$$

Thus, the force vectors $\mathbf{F}_B$ and $\mathbf{F}_C$ are given by

$$\mathbf{F}_B = F_B\mathbf{u}_B = 600\left(-\frac{2}{3}\mathbf{i} - \frac{1}{3}\mathbf{j} + \frac{2}{3}\mathbf{k}\right) = \{-400\mathbf{i} - 200\mathbf{j} + 400\mathbf{k}\}\ \text{N}$$

$$\mathbf{F}_C = F_C\mathbf{u}_C = 450\left(-\frac{4}{9}\mathbf{i} + \frac{4}{9}\mathbf{j} + \frac{7}{9}\mathbf{k}\right) = \{-200\mathbf{i} + 200\mathbf{j} + 350\mathbf{k}\}\ \text{N}$$

Resultant Force:

$$\mathbf{F}_R = \mathbf{F}_B + \mathbf{F}_C = (-400\mathbf{i} - 200\mathbf{j} + 400\mathbf{k}) + (-200\mathbf{i} + 200\mathbf{j} + 350\mathbf{k})$$

$$= \{-600\mathbf{i} + 750\mathbf{k}\}\ \text{N}$$

The magnitude of $\mathbf{F}_R$ is

$$F_R = \sqrt{(F_R)_x^2 + (F_R)_y^2 + (F_R)_z^2}$$

$$= \sqrt{(-600)^2 + 0^2 + 750^2} = 960.47\ \text{N} = 960\ \text{N}$$

The coordinate direction angles of $\mathbf{F}_R$ are

$$\alpha = \cos^{-1}\left(\frac{(F_R)_x}{F_R}\right) = \cos^{-1}\left(\frac{-600}{960.47}\right) = 129^\circ \qquad \textbf{Ans.}$$

$$\beta = \cos^{-1}\left(\frac{(F_R)_y}{F_R}\right) = \cos^{-1}\left(\frac{0}{960.47}\right) = 90^\circ \qquad \textbf{Ans.}$$

$$\gamma = \cos^{-1}\left(\frac{(F_R)_z}{F_R}\right) = \cos^{-1}\left(\frac{760}{960.47}\right) = 38.7^\circ \qquad \textbf{Ans.}$$

Ans:

© Pearson Education Limited 2017. All rights reserved. This material is protected under all copyright laws as they currently exist.
No portion of this material may be reproduced, in any form or by any means, without permission in writing from the publisher.

a = 129
b = 90
g = 38.7

© Pearson Education Limited 2017. All rights reserved. This material is protected under all copyright laws as they currently exist.
No portion of this material may be reproduced, in any form or by any means, without permission in writing from the publisher.

2–

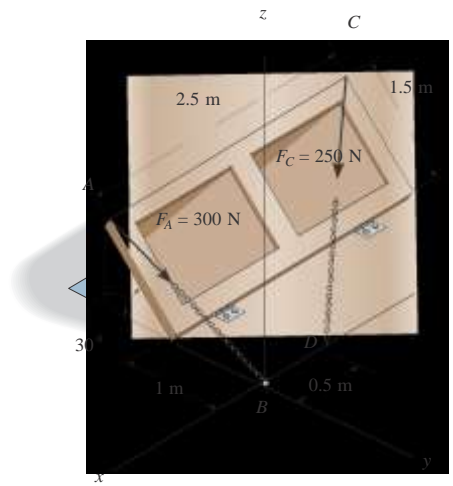

90. The door is held opened by means of two chains. If the tension in AB and CD is $\mathbf{F}_A = 300$ N and $\mathbf{F}_C = 250$ N, respectively, express each of these forces in Cartesian vector form.

Solution

Unit Vector: First determine the position vector $\mathbf{r}_{AB}$ and $\mathbf{r}_{CD}$. The coordinates of points A and C are

$$A(0, -(1 + 1.5\cos 30°), 1.5\sin 30°)\text{ m} = A(0, -2.299, 0.750)\text{ m}$$

$$C(-2.50, -(1 + 1.5\cos 30°), 1.5\sin 30°)\text{ m} = C(-2.50, -2.299, 0.750)\text{ m}$$

Then

$$\mathbf{r}_{AB} = (0 - 0)\mathbf{i} + [0 - (-2.299)]\mathbf{j} + (0 - 0.750)\mathbf{k}\text{ m}$$

$$= 2.299\mathbf{j} - 0.750\mathbf{k}\text{ m}$$

$$r_{AB} = \sqrt{2.299^2 + (-0.750)^2} = 2.418\text{ m}$$

$$\mathbf{u}_{AB} = \frac{\mathbf{r}_{AB}}{r_{AB}} = \frac{2.299\mathbf{j} - 0.750\mathbf{k}}{2.418} = 0.9507\mathbf{j} - 0.3101\mathbf{k}$$

$$\mathbf{r}_{CD} = [-0.5 - (-2.5)]\mathbf{i} + [0 - (-2.299)]\mathbf{j} + (0 - 0.750)\mathbf{k}\text{ m}$$

$$= 2.00\mathbf{i} + 2.299\mathbf{j} - 0.750\mathbf{k}\text{ m}$$

$$r_{CD} = \sqrt{2.00^2 + 2.299^2 + (-0.750)^2} = 3.318\text{ m}$$

$$\mathbf{u}_{CD} = \frac{\mathbf{r}_{CD}}{r_{CD}} = \frac{2.00\mathbf{i} + 2.299\mathbf{j} - 0.750\mathbf{k}}{3.318} = 0.6373\mathbf{i} + 0.7326\mathbf{j} - 0.2390\mathbf{k}$$

Force Vector:

$$\mathbf{F}_A = F_A\mathbf{u}_{AB} = 300[0.9507\mathbf{j} - 0.3101\mathbf{k}]\text{ N}$$

$$= 285.21\mathbf{j} - 93.04\mathbf{k}\text{ N}$$

$$= 285\mathbf{j} - 93.0\mathbf{k}\text{ N} \qquad \textbf{Ans.}$$

$$\mathbf{F}_C = F_C\mathbf{u}_{CD} = 250[0.6373\mathbf{i} + 0.7326\mathbf{j} - 0.2390\mathbf{k}]\text{ N}$$

$$= 159.33\mathbf{i} + 183.15\mathbf{j} - 59.75\mathbf{k}\text{ N}$$

$$= 159\mathbf{i} + 183\mathbf{j} - 59.7\mathbf{k}\text{ N} \qquad \textbf{Ans.}$$

Ans:
$\mathbf{F}_A = \{285\mathbf{j} - 93.0\mathbf{k}\}$ N
$\mathbf{F}_C = \{159\mathbf{i} + 183\mathbf{j} - 59.7\mathbf{k}\}$ N

© Pearson Education Limited 2017. All rights reserved. This material is protected under all copyright laws as they currently exist.
No portion of this material may be reproduced, in any form or by any means, without permission in writing from the publisher.

2–91.

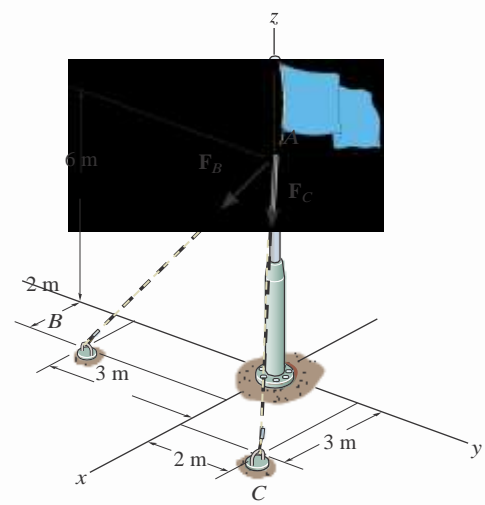

If $F_B = 560$ N and $F_C = 700$ N, determine the magnitude and coordinate direction angles of the resultant force acting on the flag pole.

SOLUTION

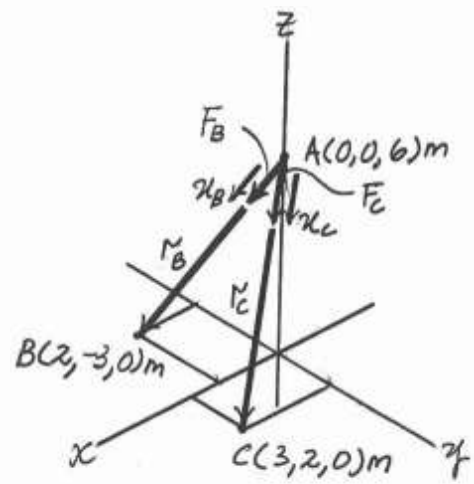

Force Vectors: The unit vectors $\mathbf{u}_B$ and $\mathbf{u}_C$ of $\mathbf{F}_B$ and $\mathbf{F}_C$ must be determined first. From Fig. *a*

$$\mathbf{u}_B = \frac{\mathbf{r}_B}{r_B} = \frac{(2-0)\mathbf{i} + (-3-0)\mathbf{j} + (0-6)\mathbf{k}}{\sqrt{(2-0)^2 + (-3-0)^2 + (0-6)^2}} = \frac{2}{7}\mathbf{i} - \frac{3}{7}\mathbf{j} - \frac{6}{7}\mathbf{k}$$

$$\mathbf{u}_C = \frac{\mathbf{r}_C}{r_C} = \frac{(3-0)\mathbf{i} + (2-0)\mathbf{j} + (0-6)\mathbf{k}}{\sqrt{(3-0)^2 + (2-0)^2 + (0-6)^2}} = \frac{3}{7}\mathbf{i} + \frac{2}{7}\mathbf{j} - \frac{6}{7}\mathbf{k}$$

Thus, the force vectors $\mathbf{F}^B$ and $\mathbf{F}^C$ are given by

$$\mathbf{F}_B = F_B\,\mathbf{u}_B = 560\left(-\frac{2}{7}\mathbf{i} - \frac{3}{7}\mathbf{j} - \frac{6}{7}\mathbf{k}\right) = \{-160\mathbf{i} - 240\mathbf{j} - 480\mathbf{k}\}\ \text{N}$$

$$\mathbf{F}_C = F_C\,\mathbf{u}_C = 700\left(-\frac{3}{7}\mathbf{i} + \frac{2}{7}\mathbf{j} - \frac{6}{7}\mathbf{k}\right) = \{-300\mathbf{i} + 200\mathbf{j} - 600\mathbf{k}\}\ \text{N}$$

Resultant Force:

$$\mathbf{F}_R = \mathbf{F}_B + \mathbf{F}_C = \{(-160\mathbf{i} - 240\mathbf{j} - 480\mathbf{k}) + (-300\mathbf{i} + 200\mathbf{j} - 600\mathbf{k})\}\ \text{N}$$

$$\mathbf{F}_R = \{-460\mathbf{i} - 40\mathbf{j} - 1080\mathbf{k}\}\ \text{N}$$

The magnitude of $\mathbf{F}_R$ is

$$F_R = \sqrt{F_{R_x}^2 + F_{R_y}^2 + F_{R_z}^2}$$

$$= \sqrt{(-460)^2 + (-40)^2 + (-1080)^2} = 1174.56\ \text{N} = 1.17\ \text{kN} \qquad \textbf{Ans.}$$

The coordinate direction angles of $\mathbf{F}_R$ are

$$\alpha = \cos^{-1}\left[\frac{F_{R_x}}{F_R}\right] = \cos^{-1}\left(\frac{-460}{1174.56}\right) = 157° \qquad \textbf{Ans.}$$

$$\beta = \cos^{-1}\left[\frac{F_{R_y}}{F_R}\right] = \cos^{-1}\left(\frac{-40}{1174.56}\right) = 92.0° \qquad \textbf{Ans.}$$

$$\gamma = \cos^{-1}\left[\frac{F_{R_z}}{F_R}\right] = \cos^{-1}\left(\frac{-1080}{1174.56}\right) = 66.9° \qquad \textbf{Ans.}$$

(a)

© Pearson Education Limited 2017. All rights reserved. This material is protected under all copyright laws as they currently exist.
No portion of this material may be reproduced, in any form or by any means, without permission in writing from the publisher.

Ans:
F_R = 1.17 kN
a = 66.9
b = 92.0
g = 157

© Pearson Education Limited 2017. All rights reserved. This material is protected under all copyright laws as they currently exist.
No portion of this material may be reproduced, in any form or by any means, without permission in writing from the publisher.

***2–92.**

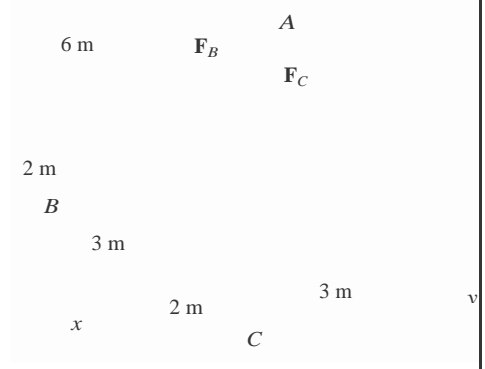

If $F = 700$ N, and $F_C = 560$ N, determine the magnitude and coordinate direction angles of the resultant force acting on the flag pole.

SOLUTION

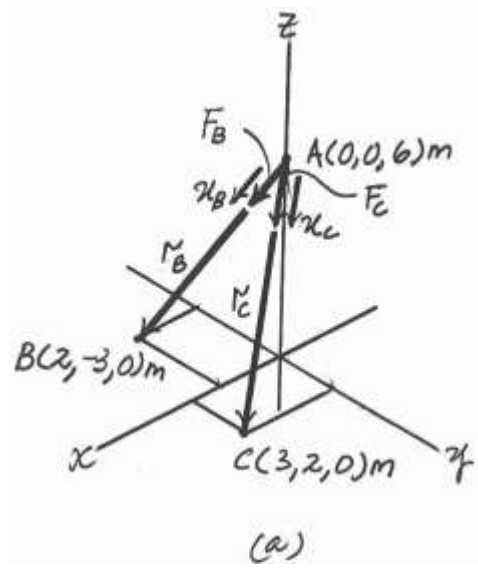

Force Vectors: The unit vectors $\mathbf{u}$ and $\mathbf{u}_C$ of $\mathbf{F}$ and $\mathbf{F}_C$ must be determined first. From Fig. *a*

$$\mathbf{u} = \frac{\mathbf{r}}{r} = \frac{(2-0)\mathbf{i} + (-3-0)\mathbf{j} + (0-6)\mathbf{k}}{\sqrt{(2-0)^2 + (-3-0)^2 + (0-6)^2}} = \frac{2}{7}\mathbf{i} - \frac{3}{7}\mathbf{j} - \frac{6}{7}\mathbf{k}$$

$$\mathbf{u}_C = \frac{\mathbf{r}_C}{r_C} = \frac{(3-0)\mathbf{i} + (2-0)\mathbf{j} + (0-6)\mathbf{k}}{\sqrt{(3-0)^2 + (2-0)^2 + (0-6)^2}} = \frac{3}{7}\mathbf{i} + \frac{2}{7}\mathbf{j} - \frac{6}{7}\mathbf{k}$$

Thus, the force vectors $\mathbf{F}$ and $\mathbf{F}_C$ are given by

$$\mathbf{F} = F\,\mathbf{u} = 700\left(\frac{2}{7}\mathbf{i} - \frac{3}{7}\mathbf{j} - \frac{6}{7}\mathbf{k}\right) = \{200\mathbf{i} - 300\mathbf{j} - 600\mathbf{k}\}\text{ N}$$

$$\mathbf{F}_C = F_C\,\mathbf{u}_C = 560\left(\frac{3}{7}\mathbf{i} + \frac{2}{7}\mathbf{j} - \frac{6}{7}\mathbf{k}\right) = \{240\mathbf{i} + 160\mathbf{j} - 480\mathbf{k}\}\text{ N}$$

Resultant Force:

$$\mathbf{F}_R = \mathbf{F} + \mathbf{F}_C = (200\mathbf{i} - 300\mathbf{j} - 600\mathbf{k}) + (240\mathbf{i} + 160\mathbf{j} - 480\mathbf{k})$$
$$= \{440\mathbf{i} - 140\mathbf{j} - 1080\mathbf{k}\}\text{ N}$$

The magnitude of $\mathbf{F}_R$ is

$$F_R = \sqrt{(F_{R_x})^2 + (F_{R_y})^2 + (F_{R_z})^2}$$
$$= \sqrt{(440)^2 + (-140)^2 + (-1080)^2} = 1174.56\text{ N} = 1.17\text{ kN} \qquad \textbf{Ans.}$$

The coordinate direction angles of $\mathbf{F}_R$ are

$$= \cos^{-1}\left[\frac{(F_{R_x})}{F_R}\right] = \cos^{-1}\left(\frac{440}{1174.56}\right) = 68.0° \qquad \textbf{Ans.}$$

$$\beta = \cos^{-1}\left[\frac{(F_{R_y})}{F_R}\right] = \cos^{-1}\left(\frac{-140}{1174.56}\right) = 96.8° \qquad \textbf{Ans.}$$

$$\gamma = \cos^{-1}\left[\frac{(F_{R_z})}{F_R}\right] = \cos^{-1}\left(\frac{1080}{1174.56}\right) = 157° \qquad \textbf{Ans.}$$

(a)

Ans:
F_R = 1.17 kN
a = 68.0
b = 96.8
g = 157

© Pearson Education Limited 2017. All rights reserved. This material is protected under all copyright laws as they currently exist.
No portion of this material may be reproduced, in any form or by any means, without permission in writing from the publisher.

2–93.

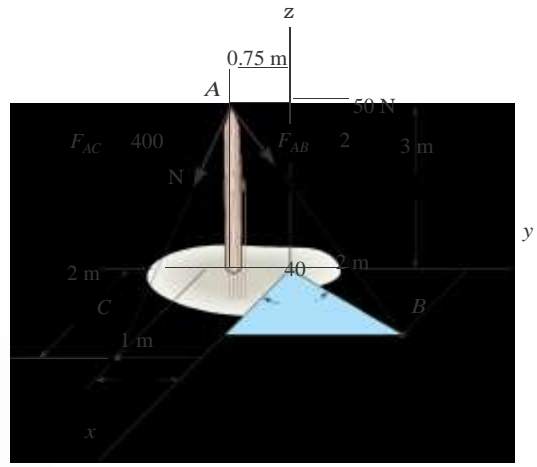

Express each of the forces in Cartesian vector form and determine the magnitude and coordinate direction angles of the resultant force.

Solution

Unit Vectors. The coordinates for points A, B and C are (0, −0.75, 3) m, B(2 cos 40 , 2 sin 40 , 0) m and C(2, −1, 0) m respectively.

$$\mathbf{u}_{AB} = \frac{\mathbf{r}_{AB}}{r_{AB}} = \frac{(2\cos 40 - 0)\mathbf{i} + [2\sin 40 - (-0.75)]\mathbf{j} + (0-3)\mathbf{k}}{\sqrt{(2\cos 40 - 0)^2 + [2\sin 40 - (-0.75)]^2 + (0-3)^2}}$$

$$= 0.3893\mathbf{i} + 0.5172\mathbf{j} - 0.7622\mathbf{k}$$

$$\mathbf{u}_{AC} = \frac{\mathbf{r}_{AC}}{r_{AC}} = \frac{(2-0)\mathbf{i} + [-1-(-0.75)]\mathbf{j} + (0-3)\mathbf{k}}{\sqrt{(2-0)^2 + [-1-(-0.75)]^2 + (0-3)^2}}$$

$$= 0.5534\mathbf{i} - 0.0692\mathbf{j} - 0.8301\mathbf{k}$$

Force Vectors

$$\mathbf{F}_{AB} = F_{AB}\mathbf{u}_{AB} = 250\,(0.3893\mathbf{i} + 0.5172\mathbf{j} - 0.7622\mathbf{k})$$

$$= \{97.32\mathbf{i} + 129.30\mathbf{j} - 190.56\mathbf{k}\}\text{ N}$$

$$= \{97.3\mathbf{i} + 129\mathbf{j} - 191\mathbf{k}\}\text{ N}$$ **Ans.**

$$\mathbf{F}_{AC} = F_{AC}\mathbf{u}_{AC} = 400\,(0.5534\mathbf{i} - 0.06917\mathbf{j} - 0.8301\mathbf{k})$$

$$= \{221.35\mathbf{i} - 27.67\mathbf{j} - 332.02\mathbf{k}\}\text{ N}$$

$$= \{221\mathbf{i} - 27.7\mathbf{j} - 332\mathbf{k}\}\text{ N}$$ **Ans.**

Resultant Force

$$\mathbf{F}_R = \mathbf{F}_{AB} + \mathbf{F}_{AC}$$

$$= \{97.32\mathbf{i} + 129.30\mathbf{j} - 190.56\mathbf{k}\} + \{221.35\mathbf{i} - 27.67\mathbf{j} - 332.02\mathbf{k}\}$$

$$= \{318.67\mathbf{i} + 101.63\mathbf{j} - 522.58\,\mathbf{k}\}\text{ N}$$

The magnitude of $\mathbf{F}_R$ is

$$F_R = \sqrt{(F_R)_x^2 + (F_R)_y^2 + (F_R)_z^2} = \sqrt{318.67^2 + 101.63^2 + (-522.58)^2}$$

$$= 620.46\text{ N} = 620\text{ N}$$

And its coordinate direction angles are

$$\cos a = \frac{(F_R)_x}{F_R} = \frac{318.67}{620.46}; \qquad a = 59.10 = 59.1$$ **Ans.**

$$\cos b = \frac{(F_R)_y}{F_R} = \frac{101.63}{620.46}; \qquad b = 80.57 = 80.6$$ **Ans.**

$$\cos g = \frac{(F_R)_z}{F_R} = \frac{-522.58}{620.46}; \qquad g = 147.38 = 147$$ **Ans.**

$\mathbf{F}_{AB} = \{97.3\mathbf{i} - 129\mathbf{j} - 191\mathbf{k}\}$ N

$\mathbf{F}_{AC} = \{221\mathbf{i} - 27.7\mathbf{j} - 332\mathbf{k}\}$ N

cos a = 59.1
cos b = 80.6
cos g = 147

© Pearson Education Limited 2017. All rights reserved. This material is protected under all copyright laws as they currently exist.
No portion of this material may be reproduced, in any form or by any means, without permission in writing from the publisher.

2–94.

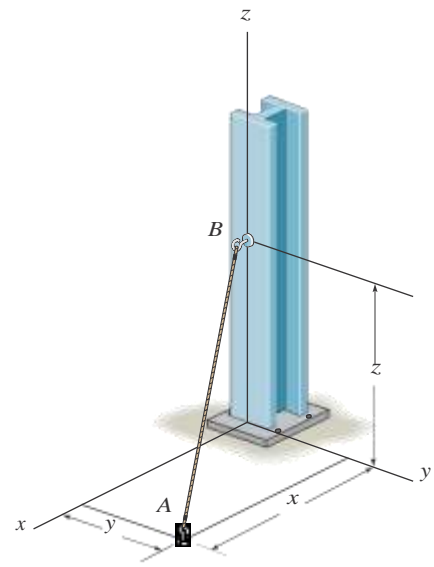

The 8-m-long cable is anchored to the ground at A. If $x = 4$ m and $y = 2$ m, determine the coordinate z to the highest point of attachment along the column.

Solution

$\mathbf{r} = \{4\mathbf{i} + 2\mathbf{j} + z\mathbf{k}\}$ m

$r = \sqrt{(4)^2 + (2)^2 + (z)^2} = 8$

$z = 6.63$ m **Ans.**

Ans:
6.63 m

© Pearson Education Limited 2017. All rights reserved. This material is protected under all copyright laws as they currently exist.
No portion of this material may be reproduced, in any form or by any means, without permission in writing from the publisher.

2–95.

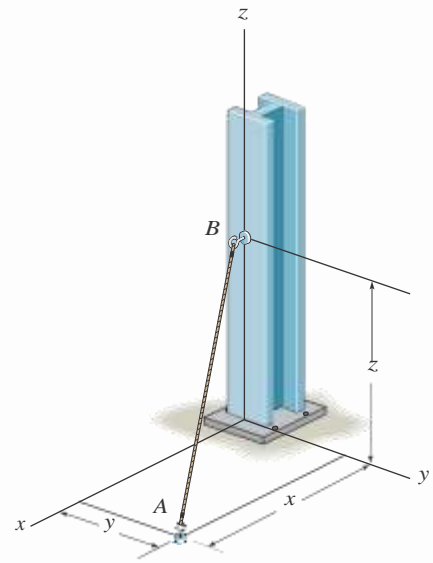

The 8-m-long cable is anchored to the ground at A. If $z = 5$ m, determine the location $+x$, $+y$ of point A. Choose a value such that $x = y$.

Solution

$\mathbf{r} = \{x\mathbf{i} + y\mathbf{j} + 5\mathbf{k}\}$ m

$r = \sqrt{(x)^2 + (y)^2 + (5)^2} = 8$

$x = y$, thus

$2x^2 = 8^2 - 5^2$

$x = y = 4.42$ m **Ans.**

Ans:
4.42 m

© Pearson Education Limited 2017. All rights reserved. This material is protected under all copyright laws as they currently exist.
No portion of this material may be reproduced, in any form or by any means, without permission in writing from the publisher.

***2–96.**

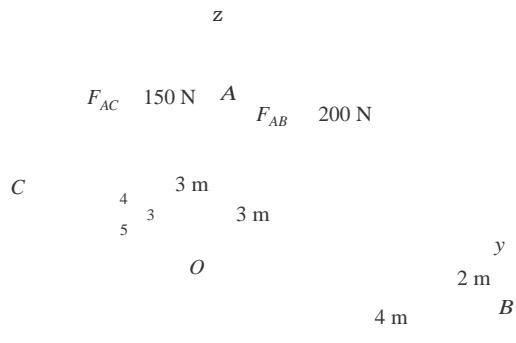

Determine the magnitude and coordinate direction angles of the resultant force acting at point A on the post.

Solution

Unit Vector. The coordinates for points A, B and C are $A(0, 0, 3)$ m, $B(2, 4, 0)$ m and $C(-3, -4, 0)$ m respectively

$$\mathbf{r}_{AB} = (2 - 0)\mathbf{i} + (4 - 0)\mathbf{j} + (0 - 3)\mathbf{k} = \{2\mathbf{i} + 4\mathbf{j} - 3\mathbf{k}\}\text{ m}$$

$$\mathbf{u}_{AB} = \frac{\mathbf{r}_{AB}}{r_{AB}} = \frac{2\mathbf{i} + 4\mathbf{j} - 3\mathbf{k}}{\sqrt{2^2 + 4^2 + (-3)^2}} = \frac{2}{\sqrt{29}}\mathbf{i} + \frac{4}{\sqrt{29}}\mathbf{j} - \frac{3}{\sqrt{29}}\mathbf{k}$$

$$\mathbf{r}_{AC} = (-3 - 0)\mathbf{i} + (-4 - 0)\mathbf{j} + (0 - 3)\mathbf{k} = \{-3\mathbf{i} - 4\mathbf{j} - 3\mathbf{k}\}\text{ m}$$

$$\mathbf{u}_{AC} = \frac{\mathbf{r}_{AC}}{r_{AC}} = \frac{-3\mathbf{i} - 4\mathbf{j} - 3\mathbf{k}}{\sqrt{(-3)^2 + (-4)^2 + (-3)^2}} = -\frac{3}{\sqrt{34}}\mathbf{i} - \frac{4}{\sqrt{34}}\mathbf{j} - \frac{3}{\sqrt{34}}\mathbf{k}$$

Force Vectors

$$\mathbf{F}_{AB} = F_{AB}\mathbf{u}_{AB} = 200\left(\frac{2}{\sqrt{29}}\mathbf{i} + \frac{4}{\sqrt{29}}\mathbf{j} - \frac{3}{\sqrt{29}}\mathbf{k}\right)$$

$$= \{74.28\mathbf{i} + 148.56\mathbf{j} - 111.42\mathbf{k}\}\text{ N}$$

$$\mathbf{F}_{AC} = F_{AC}\mathbf{u}_{AC} = 150\left(-\frac{3}{\sqrt{34}}\mathbf{i} - \frac{4}{\sqrt{34}}\mathbf{j} - \frac{3}{\sqrt{34}}\mathbf{k}\right)$$

$$= \{-77.17\mathbf{i} - 102.90\mathbf{j} - 77.17\mathbf{k}\}\text{ N}$$

Resultant Force

$$\mathbf{F}_R = \mathbf{F}_{AB} + \mathbf{F}_{AC}$$

$$= \{74.28\mathbf{i} + 148.56\mathbf{j} - 111.42\mathbf{k}\} + \{-77.17\mathbf{i} - 102.90\mathbf{j} - 77.17\mathbf{k}\}$$

$$= \{-2.896\mathbf{i} + 45.66\mathbf{j} - 188.59\,\mathbf{k}\}\text{ N}$$

The magnitude of the resultant force is

$$F_R = \sqrt{(F_R)_x^2 + (F_R)_y^2 + (F_R)_z^2} = \sqrt{(-2.896)^2 + 45.66^2 + (-188.59)^2}$$

$$= 194.06\text{ N} = 194\text{ N} \qquad \textbf{Ans.}$$

And its coordinate direction angles are

$$\cos a = \frac{(F_R)_x}{F_R} = \frac{-2.896}{194.06}; \qquad a = 90.86 = 90.9 \qquad \textbf{Ans.}$$

$$\cos b = \frac{(F_R)_y}{F_R} = \frac{45.66}{194.06}; \qquad b = 76.39 = 76.4 \qquad \textbf{Ans.}$$

$$\frac{(F_R)_z}{} \quad \frac{-188.59}{}$$

Ans:

© Pearson Education Limited 2017. All rights reserved. This material is protected under all copyright laws as they currently exist.
No portion of this material may be reproduced, in any form or by any means, without permission in writing from the publisher.

$\cos g = \frac{F_R}{194.06}$; $g = 166.36 = 166$ **Ans.**

$F_R = 194$ N
a = 90.9
b = 76.4
g = 166

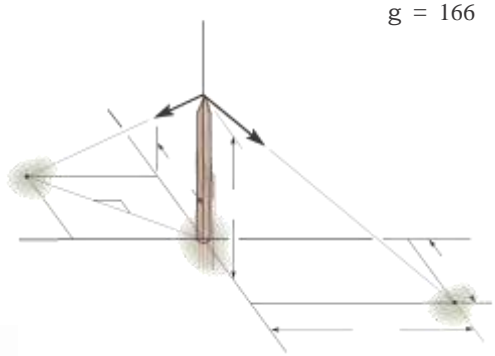

© Pearson Education Limited 2017. All rights reserved. This material is protected under all copyright laws as they currently exist.
No portion of this material may be reproduced, in any form or by any means, without permission in writing from the publisher.

2–

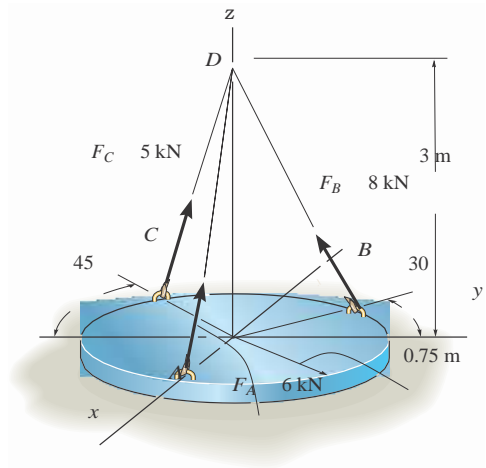

97. The cylindrical plate is subjected to the three cable forces which are concurrent at point D. Express each force which the cables exert on the plate as a Cartesian vector, and determine the magnitude and coordinate direction angles of the resultant force.

Solution

$\mathbf{r}_A = (0 - 0.75)\mathbf{i} + (0 - 0)\mathbf{j} + (3 - 0)\mathbf{k} = \{-0.75\mathbf{i} + 0\mathbf{j} + 3\mathbf{k}\}\text{ m}$

$r_A = \sqrt{(-0.75)^2 + 0^2 + 3^2} = 3.0923\text{ m}$

$\mathbf{F}_A = F_A\left(\frac{\mathbf{r}_A}{r_A}\right) = 6\left(\frac{-0.75\mathbf{i} + 3\mathbf{k}}{3.0923}\right)$

$= \{-1.4552\mathbf{i} + 5.8209\mathbf{k}\}\text{ kN}$

$= \{-1.46\mathbf{i} + 5.82\mathbf{k}\}\text{ kN}$ **Ans.**

$\mathbf{r}_C = \{0 - (0.75\sin 45)\}\mathbf{i} + \{0 - (-0.75\cos 45)\}\mathbf{j} + (3 - 0)\mathbf{k}$

$= \{0.5303\mathbf{i} + 0.5303\mathbf{j} + 3\mathbf{k}\}\text{ m}$

$r_C = \sqrt{(0.5303)^2 + (0.5303)^2 + 3^2} = 3.0923\text{ m}$

$\mathbf{F}_C = F_C\left(\frac{\mathbf{r}_C}{r_C}\right) = 5\left(\frac{0.5303\mathbf{i} + 0.5303\mathbf{j} + 3\mathbf{k}}{3.0923}\right)$

$= \{0.8575\mathbf{i} + 0.8575\mathbf{j} + 4.8507\mathbf{k}\}\text{ kN}$

$= \{0.857\mathbf{i} + 0.857\mathbf{j} + 4.85\mathbf{k}\}\text{ kN}$ **Ans.**

$\mathbf{r}_B = \{0 - (0.75\sin 30)\}\mathbf{i} + (0 - 0.75\cos 30)\mathbf{j} + (3 - 0)\mathbf{k}$

$= \{0.375\mathbf{i} - 0.6495\mathbf{j} + 3\mathbf{k}\}\text{ m}$

$\mathbf{r}_B = \sqrt{(0.375)^2 + (-0.6495)^2 + 3^2} = 3.0923\text{ m}$

$\mathbf{F}_B = F_B\left(\frac{\mathbf{r}_B}{r_B}\right) = 8\left(\frac{0.375\mathbf{i} - 0.6495\mathbf{j} + 3\mathbf{k}}{3.0923}\right)$

$= \{0.9701\mathbf{i} - 1.6803\mathbf{j} + 7.7611\mathbf{k}\}\text{ kN}$

$= \{0.970\mathbf{i} - 1.68\mathbf{j} + 7.76\mathbf{k}\}\text{ kN}$ **Ans.**

© Pearson Education Limited 2017. All rights reserved. This material is protected under all copyright laws as they currently exist.
No portion of this material may be reproduced, in any form or by any means, without permission in writing from the publisher.

2–97 (Continued)

$$\mathbf{F}_R = \mathbf{F}_A + \mathbf{F}_B + \mathbf{F}_C$$

$$= \{-1.4552\mathbf{i} + 5.8209\mathbf{k}\} + \{0.9701\mathbf{i} - 1.6803\mathbf{j} + 7.7611\mathbf{k}\} + \{0.8575\mathbf{i} + 0.8575\mathbf{j} + 4.8507\mathbf{k}\}$$

$$= \{0.3724\mathbf{i} - 0.8228\mathbf{j} + 18.4327\mathbf{k}\} \text{ kN}$$

$$F_R = \sqrt{(0.3724)^2 + (-0.8228)^2 + (18.4327)^2}$$

$$= 18.4548 \text{ kN} = 18.5 \text{ kN}$$ **Ans.**

$$\mathbf{u}_R = \frac{\mathbf{F}_R}{F_R} = \frac{0.3724\mathbf{i} - 0.8228\mathbf{j} + 18.4327\mathbf{k}}{18.4548}$$

$$= 0.02018\mathbf{i} - 0.04459\mathbf{j} + 0.9988\mathbf{k}$$

$\cos a = 0.02018 \qquad a = 88.8$ **Ans.**

$\cos b = -0.04458 \qquad b = 92.6$ **Ans.**

$\cos g = 0.9988 \qquad g = 2.81$ **Ans.**

Ans:
$\mathbf{F}_A = \{-1.46\mathbf{i} + 5.82\mathbf{k}\}$ kN
$\mathbf{F}_C = \{0.857\mathbf{i} + 0.857\mathbf{j} + 4.85\mathbf{k}\}$ kN
$\mathbf{F}_B = \{0.970\mathbf{i} - 1.68\mathbf{j} + 7.76\mathbf{k}\}$ kN
$F_R = 18.5$ kN
$a = 88.8$
$b = 92.6$
$g = 2.81$

© Pearson Education Limited 2017. All rights reserved. This material is protected under all copyright laws as they currently exist.
No portion of this material may be reproduced, in any form or by any means, without permission in writing from the publisher.

2–

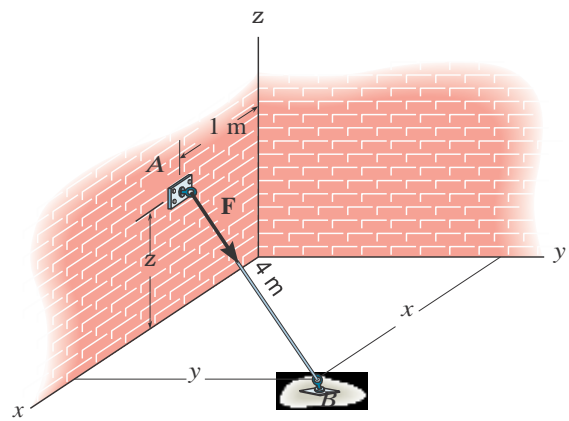

98. The cord exerts a force $\mathbf{F} = \{12\mathbf{i} + 9\mathbf{j} - 8\mathbf{k}\}$ kN on the hook. If the cord is 4 m long, determine the location x,y of the point of attachment B, and the height z of the hook.

Solution

Given:

$$F = \begin{matrix} 12 \\ 9 \\ 8 \end{matrix} \text{ N}$$

$L = 4\text{m}$

$a = 1\text{m}$

Initial guesses $x = 1\text{m}$ $y = 1\text{m}$ $z = 1\text{m}$

$$\text{Given} \quad \begin{matrix} x \\ y \\ z \end{matrix} = \begin{matrix} a \\ L\dfrac{|F|}{F} \end{matrix} \qquad \begin{matrix} x \\ y \\ z \end{matrix} = \text{Find}(x\ y\ z) \qquad \begin{matrix} x \\ y \\ z \end{matrix} = \begin{matrix} 3.82 \\ 2.12\ \text{m} \\ 1.88 \end{matrix}$$ **Ans.**

© Pearson Education Limited 2017. All rights reserved. This material is protected under all copyright laws as they currently exist.
No portion of this material may be reproduced, in any form or by any means, without permission in writing from the publisher.

Ans:
$x = 3.82$ m
$y = 2.12$ m
$z = 1.88$ m

© Pearson Education Limited 2017. All rights reserved. This material is protected under all copyright laws as they currently exist.
No portion of this material may be reproduced, in any form or by any means, without permission in writing from the publisher.

2–99.

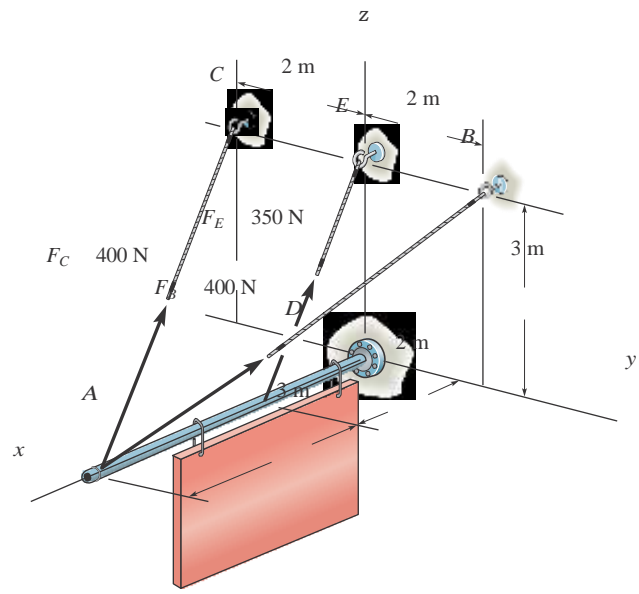

The three supporting cables exert the forces shown on the sign. Represent each force as a Cartesian vector.

Solution

$\mathbf{r}_C = (0 - 5)\mathbf{i} + (-2 - 0)\mathbf{j} + (3 - 0)\mathbf{k} = \{-5\mathbf{i} - 2\mathbf{j} + 3\mathbf{k}\}$ m

$r_C = \sqrt{(-5)^2 + (-2)^2 + 3^2} = \sqrt{38}$ m

$\mathbf{r}_B = (0 - 5)\mathbf{i} + (2 - 0)\mathbf{j} + (3 - 0)\mathbf{k} = \{-5\mathbf{i} + 2\mathbf{j} + 3\mathbf{k}\}$ m

$r_B = \sqrt{(-5)^2 + 2^2 + 3^2} = \sqrt{38}$ m

$\mathbf{r}_E = (0 - 2)\mathbf{i} + (0 - 0)\mathbf{j} + (3 - 0)\mathbf{k} = \{-2\mathbf{i} + 0\mathbf{j} + 3\mathbf{k}\}$ m

$r_E = \sqrt{(-2)^2 + 0^2 + 3^2} = \sqrt{13}$ m

$\mathbf{F} = F_{\mathbf{u}} = F\left(\frac{\mathbf{r}}{r}\right)$

$\mathbf{F}_C = 400\left(\frac{-5\mathbf{i} - 2\mathbf{j} + 3\mathbf{k}}{\sqrt{38}}\right) = \{-324\mathbf{i} - 130\mathbf{j} + 195\mathbf{k}\}$ N **Ans.**

$\mathbf{F}_B = 400\left(\frac{-5\mathbf{i} + 2\mathbf{j} + 3\mathbf{k}}{\sqrt{38}}\right) = \{-324\mathbf{i} + 130\mathbf{j} + 195\mathbf{k}\}$ N **Ans.**

$\mathbf{F}_E = 350\left(\frac{-2\mathbf{i} + 0\mathbf{j} + 3\mathbf{k}}{\sqrt{13}}\right) = \{-194\mathbf{i} + 291\mathbf{k}\}$ N **Ans.**

Ans:
$\mathbf{F}_C = \{-324\mathbf{i} - 130\mathbf{j} + 195\mathbf{k}\}$ N
$\mathbf{F}_B = \{-324\mathbf{i} + 130\mathbf{j} + 195\mathbf{k}\}$ N
$\mathbf{F}_E = \{-194\mathbf{i} + 291\mathbf{k}\}$ N

© Pearson Education Limited 2017. All rights reserved. This material is protected under all copyright laws as they currently exist.
No portion of this material may be reproduced, in any form or by any means, without permission in writing from the publisher.

***2–100.**

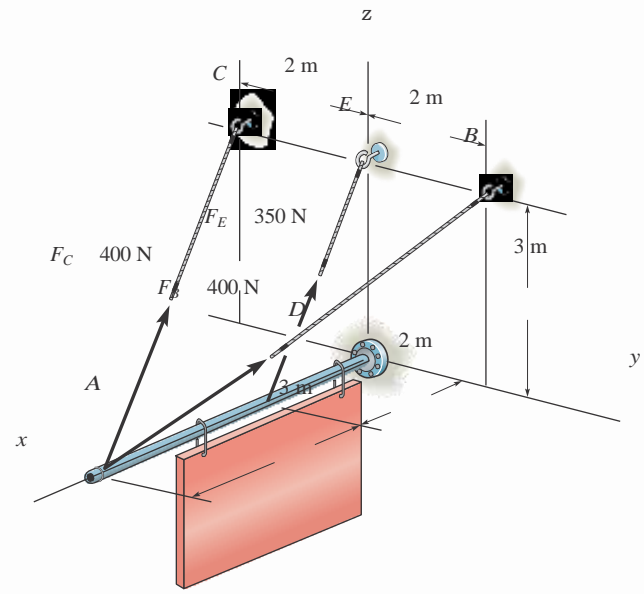

Determine the magnitude and coordinate direction angles of the resultant force of the two forces acting on the sign at point A.

Solution

$\mathbf{r}_C = (0 - 5)\mathbf{i} + (-2 - 0)\mathbf{j} + (3 - 0)\mathbf{k} = \{-5\mathbf{i} - 2\mathbf{j} + 3\mathbf{k}\}$

$r_C = \sqrt{(-5)^2 + (-2)^2 + (3)^2} = \sqrt{38}\text{ m}$

$\mathbf{F}_C = 400\left(\frac{\mathbf{r}_C}{r_C}\right) = 400\left(\frac{(-5\mathbf{i} - 2\mathbf{j} + 3\mathbf{k})}{\sqrt{38}}\right)$

$\mathbf{F}_C = (-324.4428\mathbf{i} - 129.777\mathbf{j} + 194.666\mathbf{k})$

$\mathbf{r}_B = (0 - 5)\mathbf{i} + (2 - 0)\mathbf{j} + (3 - 0)\mathbf{k} = \{-5\mathbf{i} + 2\mathbf{j} + 3\mathbf{k}\}$

$r_B = \sqrt{(-5)^2 + 2^2 + 3^2} = \sqrt{38}\text{ m}$

$\mathbf{F}_B = 400\left(\frac{\mathbf{r}_B}{r_B}\right) = 400\left(\frac{(-5\mathbf{i} + 2\mathbf{j} + 3\mathbf{k})}{\sqrt{38}}\right)$

$\mathbf{F}_B = (-324.443\mathbf{i} + 129.777\mathbf{j} + 194.666\mathbf{k})$

$\mathbf{F}_R = \mathbf{F}_C + \mathbf{F}_B = (-648.89\mathbf{i} + 389.33\mathbf{k})$

$F_R = \sqrt{(-648.89)^2 + (389.33)^2 + 0^2} = 756.7242$

$F_R = 757\text{ N}$ **Ans.**

$a = \cos^{-1}\left(\frac{-648.89}{756.7242}\right) = 149.03 = 149$ **Ans.**

$b = \cos^{-1}\left(\frac{0}{756.7242}\right) = 90.0$ **Ans.**

$g = \cos^{-1}\left(\frac{389.33}{756.7242}\right) = 59.036 = 59.0$ **Ans.**

Ans:
$F_R = 757\text{ N}$
$a = 149$
$b = 90.0$
$g = 59.0$

© Pearson Education Limited 2017. All rights reserved. This material is protected under all copyright laws as they currently exist.
No portion of this material may be reproduced, in any form or by any means, without permission in writing from the publisher.

2–

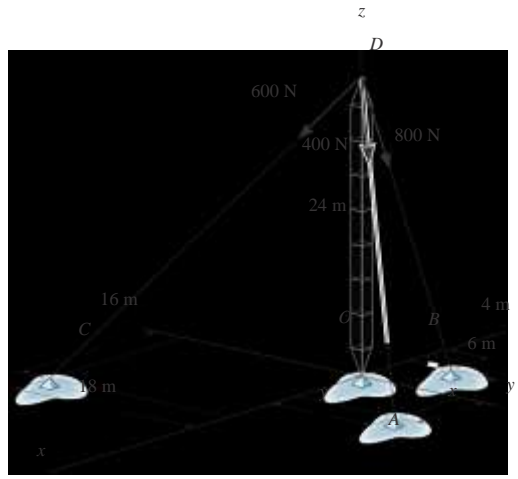

101. The tower is held in place by three cables. If the force of each cable acting on the tower is shown, determine the magnitude and coordinate direction angles a, b, g, of the resultant force. Take $x = 20$ m, $y = 15$ m.

Solution

$$\mathbf{F}_{DA} = 400\left(\frac{2}{34.66}\mathbf{i} + \frac{15}{34.66}\mathbf{j} - \frac{24}{34.66}\mathbf{k}\right)\text{ N}$$

$$\mathbf{F}_{DB} = 800\left(\frac{-6}{25.06}\mathbf{i} + \frac{4}{25.06}\mathbf{j} - \frac{24}{25.06}\mathbf{k}\right)\text{ N}$$

$$\mathbf{F}_{DC} = 600\left(\frac{16}{34}\mathbf{i} + \frac{18}{34}\mathbf{j} - \frac{24}{34}\mathbf{k}\right)\text{ N}$$

$$\mathbf{F}_R = \mathbf{F}_{DA} + \mathbf{F}_{DB} + \mathbf{F}_{DC}$$

$$= \{321.66\mathbf{i} - 16.82\mathbf{j} - 1466.71\mathbf{k}\}\text{ N}$$

$$F_R = \sqrt{(321.66)^2 + (-16.82)^2 + (-1466.71)^2}$$

$$= 1501.66\text{ N} = 1.50\text{ kN}$$ **Ans.**

$$\alpha = \cos^{-1}\left(\frac{321.66}{1501.66}\right) = 77.6$$ **Ans.**

$$\beta = \cos^{-1}\left(\frac{-16.82}{1501.66}\right) = 90.6$$ **Ans.**

$$\gamma = \cos^{-1}\left(\frac{-1466.71}{1501.66}\right) = 168$$ **Ans.**

Ans:
$F_R = 1.50$ kN
a = 77.6
b = 90.6
g = 168

© Pearson Education Limited 2017. All rights reserved. This material is protected under all copyright laws as they currently exist.
No portion of this material may be reproduced, in any form or by any means, without permission in writing from the publisher.

2–102.

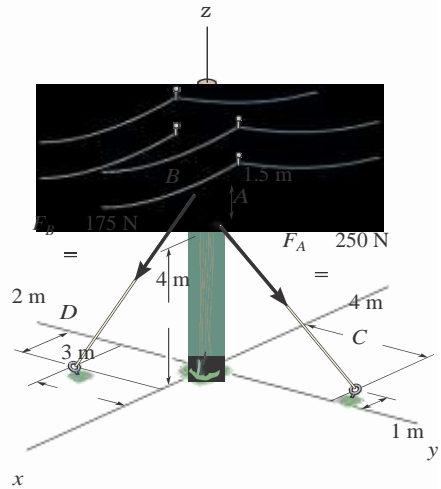

The guy wires are used to support the telephone pole. Represent the force in each wire in Cartesian vector form. Neglect the diameter of the pole.

SOLUTION

Unit Vector:

$$\mathbf{r}_{AC} = \{(-1 - 0)\mathbf{i} + (4 - 0)\mathbf{j} + (0 - 4)\mathbf{k}\}\text{ m} = \{-1\mathbf{i} + 4\mathbf{j} - 4\mathbf{k}\}\text{ m}$$

$$r_{AC} = \sqrt{(-1)^2 + 4^2 + (-4)^2} = 5.745\text{ m}$$

$$\mathbf{u}_{AC} = \frac{\mathbf{r}_{AC}}{r_{AC}} = \frac{-1\mathbf{i} + 4\mathbf{j} - 4\mathbf{k}}{5.745} = -0.1741\mathbf{i} + 0.6963\mathbf{j} - 0.6963\mathbf{k}$$

$$\mathbf{r}_{BD} = \{(2 - 0)\mathbf{i} + (-3 - 0)\mathbf{j} + (0 - 5.5)\mathbf{k}\}\text{ m} = \{2\mathbf{i} - 3\mathbf{j} - 5.5\mathbf{k}\}\text{ m}$$

$$r_{BD} = \sqrt{2^2 + (-3)^2 + (-5.5)^2} = 6.576\text{ m}$$

$$\mathbf{u}_{BD} = \frac{\mathbf{r}_{BD}}{r_{BD}} = \frac{2\mathbf{i} - 3\mathbf{j} - 5.5\mathbf{k}}{6.576} = 0.3041\mathbf{i} - 0.4562\mathbf{j} - 0.8363\mathbf{k}$$

Force Vector:

$$\mathbf{F}_A = F_A\mathbf{u}_{AC} = 250\{-0.1741\mathbf{i} + 0.6963\mathbf{j} - 0.6963\mathbf{k}\}\text{ N}$$

$$= \{-43.52\mathbf{i} + 174.08\mathbf{j} - 174.08\mathbf{k}\}\text{ N}$$

$$= \{-43.5\mathbf{i} + 174\mathbf{j} - 174\mathbf{k}\}\text{ N} \qquad \textbf{Ans.}$$

$$\mathbf{F}_B = F_B\mathbf{u}_{BD} = 175\{0.3041\mathbf{i} + 0.4562\mathbf{j} - 0.8363\mathbf{k}\}\text{ N}$$

$$= \{53.22\mathbf{i} - 79.83\mathbf{j} - 146.36\mathbf{k}\}\text{ N}$$

$$= \{53.2\mathbf{i} - 79.8\mathbf{j} - 146\mathbf{k}\}\text{ N} \qquad \textbf{Ans.}$$

Ans:
$\mathbf{F}_A = \{-43.5\mathbf{i} + 174\mathbf{j} - 174\mathbf{k}\}$ N

© Pearson Education Limited 2017. All rights reserved. This material is protected under all copyright laws as they currently exist.
No portion of this material may be reproduced, in any form or by any means, without permission in writing from the publisher.

$$\mathbf{F}_B = \{53.2\mathbf{i} - 79.8\mathbf{j} - 146\mathbf{k}\}\ \text{N}$$

© Pearson Education Limited 2017. All rights reserved. This material is protected under all copyright laws as they currently exist.
No portion of this material may be reproduced, in any form or by any means, without permission in writing from the publisher.

2–103.

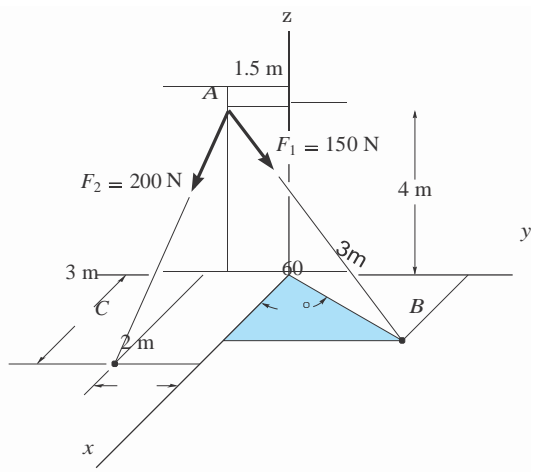

Determine the magnitude and coordinate direction angles of the resultant force acting at point A.

SOLUTION

$$\mathbf{r}_{AC} = \{3\mathbf{i} - 0.5\mathbf{j} - 4\mathbf{k}\}\text{ m}$$

$$|\mathbf{r}_{AC}| = \sqrt{3^2 + (-0.5)^2 + (-4)^2} = \sqrt{25.25} = 5.02494$$

$$\mathbf{F}_2 = 200\left(\frac{3\mathbf{i} - 0.5\mathbf{j} - 4\mathbf{k}}{5.02494}\right) = (119.4044\mathbf{i} - 19.9007\mathbf{j} - 159.2059\mathbf{k})$$

$$\mathbf{r}_{AB} = (3\cos 60°\mathbf{i} + (1.5 + 3\sin 60°)\mathbf{j} - 4\mathbf{k})$$

$$\mathbf{r}_{AB} = (1.5\mathbf{i} + 4.0981\mathbf{j} + 4\mathbf{k})$$

$$|\mathbf{r}_{AB}| = \sqrt{(1.5)^2 + (4.0981)^2 + (-4)^2} = 5.9198$$

$$\mathbf{F}_1 = 150\left(\frac{1.5\mathbf{i} + 4.0981\mathbf{j} - 4\mathbf{k}}{5.9198}\right) = (38.0079\mathbf{i} + 103.8396\mathbf{j} - 101.3545\mathbf{k})$$

$$\mathbf{F}_R = \mathbf{F}_1 + \mathbf{F}_2 = (157.4124\mathbf{i} + 83.9389\mathbf{j} - 260.5607\mathbf{k})$$

$$F_R = \sqrt{(157.4124)^2 + (83.9389)^2 + (-260.5604)^2} = 315.7786 = 316\text{ N} \qquad \textbf{Ans.}$$

$$\alpha = \cos^{-1}\left(\frac{157.4124}{315.7786}\right) = 60.100° = 60.1° \qquad \textbf{Ans.}$$

$$\beta = \cos^{-1}\left(\frac{83.9389}{315.7786}\right) = 74.585° = 74.6° \qquad \textbf{Ans.}$$

$$\gamma = \cos^{-1}\left(\frac{-260.5607}{315.7786}\right) = 145.60° = 146° \qquad \textbf{Ans.}$$

Ans:
F_R = 316 N
α = 60.1
β = 74.6
γ = 146

© Pearson Education Limited 2017. All rights reserved. This material is protected under all copyright laws as they currently exist.
No portion of this material may be reproduced, in any form or by any means, without permission in writing from the publisher.

***2–**

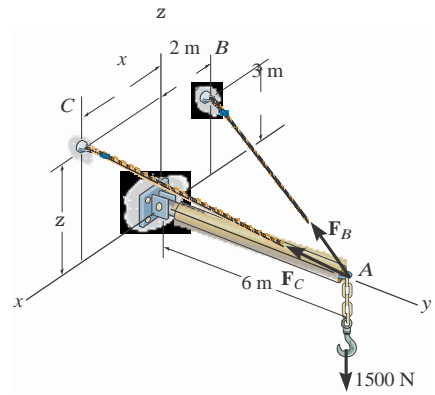

104. Two cables are used to secure the overhang boom in position and support the 1500-N load. If the resultant force is directed along the boom from point A towards O, determine the magnitudes of the resultant force and forces $\mathbf{F}_B$ and $\mathbf{F}_C$. Set $x = 3$ m and $z = 2$ m.

Solution

Force Vectors: The unit vectors $\mathbf{u}_B$ and $\mathbf{u}_C$ must be determined first. From Fig. a,

$$\mathbf{u}_B = \frac{\mathbf{r}_B}{r_B} = \frac{(-2-0)\mathbf{i} + (0-6)\mathbf{j} + (3-0)\mathbf{k}}{\sqrt{(-2-0)^2 + (0-6)^2 + (3-0)^2}} = -\frac{2}{7}\mathbf{i} - \frac{6}{7}\mathbf{j} + \frac{3}{7}\mathbf{k}$$

$$\mathbf{u}_C = \frac{\mathbf{r}_C}{r_C} = \frac{(3-0)\mathbf{i} + (0-6)\mathbf{j} + (2-0)\mathbf{k}}{\sqrt{(3-0)^2 + (0-6)^2 + (2-0)^2}} = \frac{3}{7}\mathbf{i} - \frac{6}{7}\mathbf{j} + \frac{2}{7}\mathbf{k}$$

Thus, the force vectors $\mathbf{F}_B$ and $\mathbf{F}_C$ are given by

$$\mathbf{F}_B = F_B\mathbf{u}_B = -\frac{2}{7}F_B\mathbf{i} - \frac{6}{7}F_B\mathbf{j} + \frac{3}{7}F_B\mathbf{k}$$

$$\mathbf{F}_C = F_C\mathbf{u}_C = \frac{3}{7}F_C\mathbf{i} - \frac{6}{7}F_C\mathbf{j} + \frac{2}{7}F_C\mathbf{k}$$

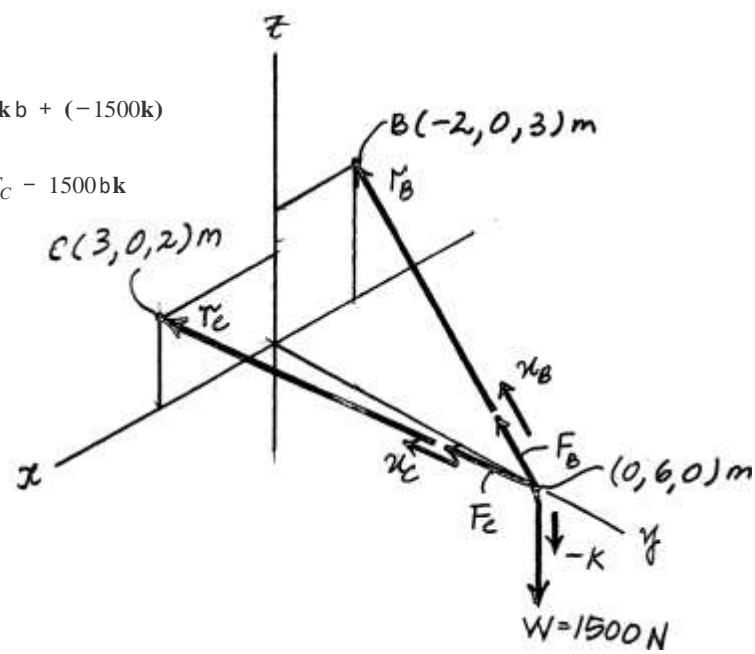

Since the resultant force $\mathbf{F}_R$ is directed along the negative y axis, and the load $\mathbf{W}$ is directed along the z axis, these two forces can be written as

$$\mathbf{F}_R = -F_R\mathbf{j} \qquad \text{and} \qquad \mathbf{W} = [-1500\mathbf{k}]\ \text{N}$$

Resultant Force: The vector addition of $\mathbf{F}_B$, $\mathbf{F}_C$, and $\mathbf{W}$ is equal to $\mathbf{F}_R$. Thus,

$$\mathbf{F}_R = \mathbf{F}_B + \mathbf{F}_C + \mathbf{W}$$

$$-F_R\mathbf{j} = \left(-\frac{2}{7}F_B\mathbf{i} - \frac{6}{7}F_B\mathbf{j} + \frac{3}{7}F_B\mathbf{k}\right) + \left(\frac{3}{7}F_C\mathbf{i} - \frac{6}{7}F_C\mathbf{j} + \frac{2}{7}F_C\mathbf{k}\right) + (-1500\mathbf{k})$$

$$-F_R\mathbf{j} = \left(-\frac{2}{7}F_B + \frac{3}{7}F_C\right)\mathbf{i} + \left(-\frac{6}{7}F_B - \frac{6}{7}F_C\right)\mathbf{j} + \left(\frac{3}{7}F_B + \frac{2}{7}F_C - 1500\right)\mathbf{k}$$

Equating the $\mathbf{i}$, $\mathbf{j}$, and $\mathbf{k}$ components,

$$0 = -\frac{2}{7}F_B + \frac{3}{7}F_C \qquad \textbf{(1)}$$

$$-F_R = -\frac{6}{7}F_B - \frac{6}{7}F_C \qquad \textbf{(2)}$$

$$0 = \frac{3}{7}F_B + \frac{2}{7}F_C - 1500 \qquad \textbf{(3)}$$

Solving Eqs. (1), (2), and (3) yields

$F_C = 1615.38\ \text{N} = 1.62\ \text{kN}$ **Ans.**

$F_B = 2423.08\ \text{N} = 2.42\ \text{kN}$ **Ans.**

$F_R = 3461.53\ \text{N} = 3.46\ \text{kN}$ **Ans.**

Ans:
$F_C = 1.62$ kN
$F_B = 2.42$ kN
$F_R = 3.46$ kN

© Pearson Education Limited 2017. All rights reserved. This material is protected under all copyright laws as they currently exist.
No portion of this material may be reproduced, in any form or by any means, without permission in writing from the publisher.

2–

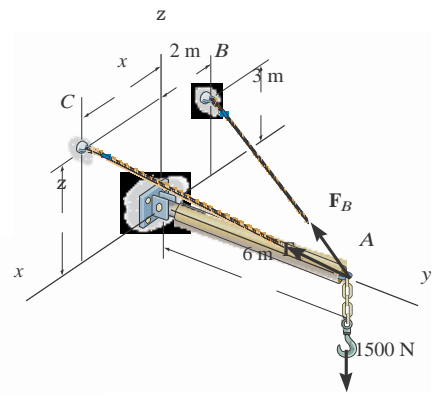

105. Two cables are used to secure the overhang boom in position and support the 1500-N load. If the resultant force is directed along the boom from point A towards O, determine the values of x and z for the coordinates of point C and the magnitude of the resultant force. Set $\mathbf{F}_B = 1610$ N and $\mathbf{F}_C = 2400$ N.

Solution

Force Vectors: From Fig. *a*,

$$\mathbf{u}_B = \frac{\mathbf{r}_B}{r_B} = \frac{(-2-0)\mathbf{i} + (0-6)\mathbf{j} + (3-0)\mathbf{k}}{\sqrt{(-2-0)^2 + (0-6)^2 + (3-0)^2}} = -\frac{2}{7}\mathbf{i} - \frac{6}{7}\mathbf{j} + \frac{3}{7}\mathbf{k}$$

$$\mathbf{u}_C = \frac{\mathbf{r}_C}{r_C} = \frac{(x-0)\mathbf{i} + (0-6)\mathbf{j} + (z-0)\mathbf{k}}{\sqrt{(x-0)^2 + (0-6)^2 + (z-0)^2}} = \frac{x}{\sqrt{x^2+z^2+36}}\mathbf{i} - \frac{6}{\sqrt{x^2+z^2+36}}\mathbf{j} + \frac{z}{\sqrt{x^2+z^2+36}}\mathbf{k}$$

Thus,

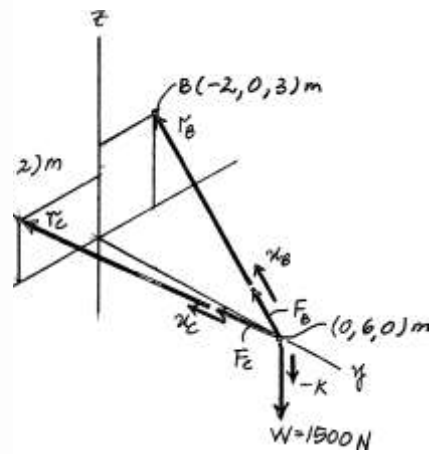

$$\mathbf{F}_B = F_B\mathbf{u}_B = 1610\left(-\frac{2}{7}\mathbf{i} - \frac{6}{7}\mathbf{j} + \frac{3}{7}\mathbf{k}\right) = -460\mathbf{i} - 1380\mathbf{j} + 690\mathbf{k}\ \text{N}$$

$$\mathbf{F}_C = F_C\mathbf{u}_C = 2400\left(\frac{x}{\sqrt{x^2+z^2+36}}\mathbf{i} - \frac{6}{\sqrt{x^2+z^2+36}}\mathbf{j} + \frac{z}{\sqrt{x^2+z^2+36}}\mathbf{k}\right)$$

$$= \frac{2400x}{\sqrt{x^2+z^2+36}}\mathbf{i} - \frac{14400}{\sqrt{x^2+z^2+36}}\mathbf{j} + \frac{2400z}{\sqrt{x^2+z^2+36}}\mathbf{k}$$

Since the resultant force $\mathbf{F}_R$ is directed along the negative y axis, and the load is directed along the z axis, these two forces can be written as

$$\mathbf{F}_R = -F_R\mathbf{j} \quad \text{and} \quad \mathbf{W} = [-1500\mathbf{k}]\ \text{N}$$

Resultant Force:

$$\mathbf{F}_R = \mathbf{F}_B + \mathbf{F}_C + \mathbf{W}$$

$$-F_R\mathbf{j} = (-460\mathbf{i} - 1380\mathbf{j} + 690\mathbf{k}) + \left(\frac{2400x}{\sqrt{x^2+z^2+36}}\mathbf{i} - \frac{14400}{\sqrt{x^2+z^2+36}}\mathbf{j} + \frac{2400z}{\sqrt{x^2+z^2+36}}\mathbf{k}\right) + (-1500\mathbf{k})$$

$$-F_R\mathbf{j} = \left(\frac{2400x}{\sqrt{x^2+z^2+36}} - 460\right)\mathbf{i} - \left(\frac{14400}{\sqrt{x^2+z^2+36}} + 1380\right)\mathbf{j} + \left(\frac{2400z}{\sqrt{x^2+z^2+36}} + 690 - 1500\right)\mathbf{k}$$

Equating the $\mathbf{i}$, $\mathbf{j}$, and $\mathbf{k}$ components,

$$0 = \frac{2400x}{\sqrt{x^2+z^2+36}} - 460 \qquad \frac{2400x}{\sqrt{x^2+z^2+36}} = 460 \qquad \textbf{(1)}$$

$$-F_R = -\left(\frac{14400}{\sqrt{x^2+z^2+36}} + 1380\right) \qquad F_R = \left(\frac{14400}{\sqrt{x^2+z^2+36}} + 1380\right) \qquad \textbf{(2)}$$

$$0 = 690 + \frac{2400z}{\sqrt{x^2+z^2+36}} - 1500 \qquad \frac{2400z}{\sqrt{x^2+z^2+36}} = 810 \qquad \textbf{(3)}$$

© Pearson Education Limited 2017. All rights reserved. This material is protected under all copyright laws as they currently exist.
No portion of this material may be reproduced, in any form or by any means, without permission in writing from the publisher.

2–105 (Continued)

Dividing Eq. (1) by Eq. (3), yields

$x = 0.5679$ **(4)**

Substituting Eq. (4) into Eq. (1), and solving

$z = 2.197 \text{ m} = 2.20 \text{ m}$ **Ans.**

Substituting $z = 2.197$ m into Eq. (4), yields,

$x = 1.248 \text{ m} = 1.25 \text{ m}$ **Ans.**

Substituting $x = 1.248$ m and $z = 2.197$ m into Eq. (2), yields

$F_R = 3591.85 \text{ N} = 3.59 \text{ kN}$ **Ans.**

Ans:
$Z = 2.20$ m X
$= 1.25$ m F_R
$= 3.59$ kN

© Pearson Education Limited 2017. All rights reserved. This material is protected under all copyright laws as they currently exist.
No portion of this material may be reproduced, in any form or by any means, without permission in writing from the publisher.

2–106.

Given the three vectors **A**, **B**, and **D**, show that $\mathbf{A} \cdot (\mathbf{B} + \mathbf{D}) = (\mathbf{A} \cdot \mathbf{B}) + (\mathbf{A} \cdot \mathbf{D})$.

SOLUTION

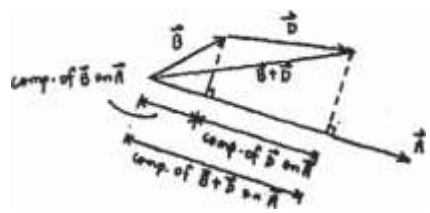

Since the component of $(\mathbf{B} + \mathbf{D})$ is equal to the sum of the components of **B** and **D**, then

$$\mathbf{A} \cdot (\mathbf{B} + \mathbf{D}) = \mathbf{A} \cdot \mathbf{B} + \mathbf{A} \cdot \mathbf{D} \qquad \textbf{(QED)}$$

Also,

$$\begin{aligned}
\mathbf{A} \cdot (\mathbf{B} + \mathbf{D}) &= (A_x\,\mathbf{i} + A_y\,\mathbf{j} + A_z\mathbf{k}) \cdot [(B_x + D_x)\mathbf{i} + (B_y + D_y)\mathbf{j} + (B_z + D_z)\mathbf{k}] \\
&= A_x\,(B_x + D_x) + A_y\,(B_y + D_y) + A_z\,(B_z + D_z) \\
&= (A_xB_x + A_yB_y + A_zB_z) + (A_xD_x + A_yD_y + A_zD_z) \\
&= (\mathbf{A} \cdot \mathbf{B}) + (\mathbf{A} \cdot \mathbf{D}) \qquad \textbf{(QED)}
\end{aligned}$$

© Pearson Education Limited 2017. All rights reserved. This material is protected under all copyright laws as they currently exist.
No portion of this material may be reproduced, in any form or by any means, without permission in writing from the publisher.

2–

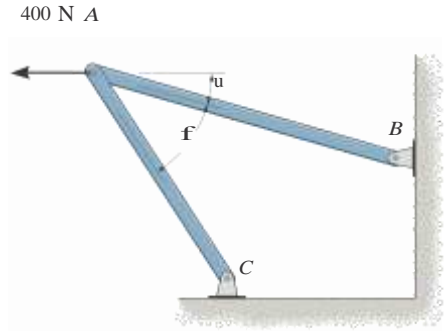

107. Determine the design angle u (0° ... u ... 90°) for strut *AB* so that the 400-N horizontal force has a component of 500 N directed from *A* towards *C*. What is the component of force acting along member *AB*? Take f = 40°.

Solution

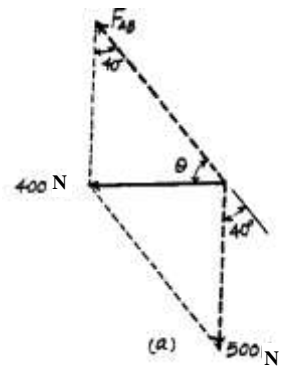

Parallelogram Law: The parallelogram law of addition is shown in Fig. (a).

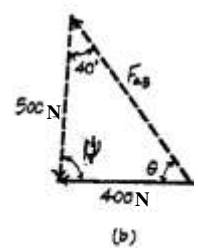

Trigonometry: Using law of sines [Fig. (b)], we have

$$\frac{\sin u}{500} = \frac{\sin 40}{400}$$

$$\sin u = 0.8035$$

$$u = 53.46 = 53.5 \qquad \textbf{Ans.}$$

Thus, f = 180 − 40 − 53.46 = 86.54

Using law of sines [Fig. (b)]

$$\frac{F_{AB}}{\sin 86.54} = \frac{400}{\sin 40}$$

$$F_{AB} = 621 \text{ N} \qquad \textbf{Ans.}$$

Ans:
u = 53.5
F_{AB} = 621 N

© Pearson Education Limited 2017. All rights reserved. This material is protected under all copyright laws as they currently exist.
No portion of this material may be reproduced, in any form or by any means, without permission in writing from the publisher.

***2–108.**

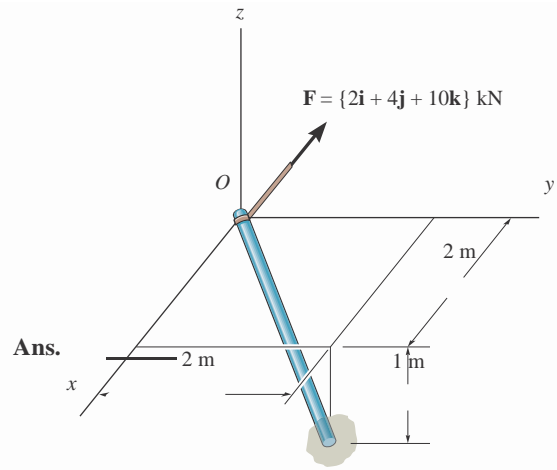

Determine the projection of the force **F** along the pole.

SOLUTION

$$\text{Proj } F = \mathbf{F} \cdot \mathbf{u}_a = 12\,\mathbf{i} + 4\,\mathbf{j} + 10\,\mathbf{k}\left(\frac{2}{3}\,\mathbf{i} + \frac{2}{3}\,\mathbf{j} - \frac{1}{3}\,\mathbf{k}\right)$$

Ans. $\text{Proj } F = 0.667 \text{ kN}$

Ans:
$\text{Proj } F = 0.667 \text{ kN}$

© Pearson Education Limited 2017. All rights reserved. This material is protected under all copyright laws as they currently exist.
No portion of this material may be reproduced, in any form or by any means, without permission in writing from the publisher.

2–109.

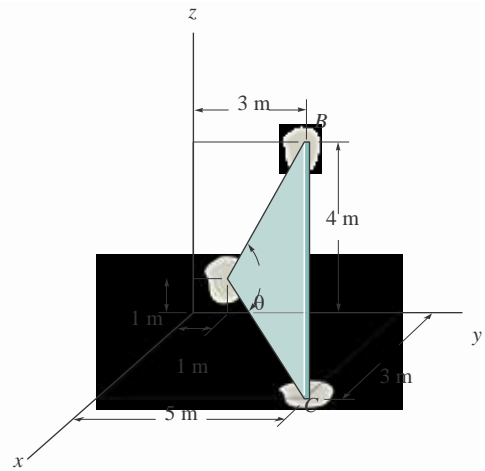

Determine the angle u between the sides of the triangular plate.

SOLUTION

A

$\mathbf{r}_{AC} = 53\,\mathbf{i} + 4\,\mathbf{j} - 1\,\mathbf{k}6\text{ m}$

$\mathbf{r}_{AB} = 52\,\mathbf{j} + 3\,\mathbf{k}6\text{ m}$

$r_{AB} = \sqrt{122^2 + 132^2} = 3.6056\text{ m}$

$\mathbf{r}_{AC} \cdot \mathbf{r}_{AB} = 0 + 4122 + 1-12132 = 5$

$$u = \cos^{-1}\left(\frac{\mathbf{r}_{AC} \cdot \mathbf{r}_{AB}}{r_{AC} r_{AB}}\right) = \cos^{-1}\frac{5}{15.0990213.60562}$$

$u = 74.219° = 74.2°$ **Ans.**

© Pearson Education Limited 2017. All rights reserved. This material is protected under all copyright laws as they currently exist.
No portion of this material may be reproduced, in any form or by any means, without permission in writing from the publisher.

Ans:
u = 74.2

© Pearson Education Limited 2017. All rights reserved. This material is protected under all copyright laws as they currently exist.
No portion of this material may be reproduced, in any form or by any means, without permission in writing from the publisher.

2–110.

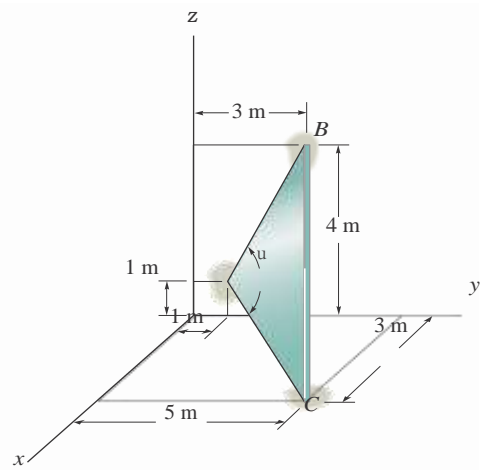

Determine the length of side BC of the triangular plate. Solve the problem by finding the magnitude of $\mathbf{r}_{BC}$; then check the result by first finding θ, r_{AB}, and r_{AC} and then using the cosine law.

SOLUTION

$$\mathbf{r}_{BC} = \{3\,\mathbf{i} + 2\,\mathbf{j} - 4\,\mathbf{k}\}\text{ m}$$

$$r_{BC} = \sqrt{(3)^2 + (2)^2 + (-4)^2} = 5.39\text{ m}$$ **Ans.**

Also,

$$\mathbf{r}_{AC} = \{3\,\mathbf{i} + 4\,\mathbf{j} - 1\,\mathbf{k}\}\text{ m}$$

$$r_{AC} = \sqrt{(3)^2 + (4)^2 + (-1)^2} = 5.0990\text{ m}$$

$$\mathbf{r}_{AB} = \{2\,\mathbf{j} + 3\,\mathbf{k}\}\text{ m}$$

$$r_{AB} = \sqrt{(2)^2 + (3)^2} = 3.6056\text{ m}$$

$$\mathbf{r}_{AC} \cdot \mathbf{r}_{AB} = 0 + 4(2) + (-1)(3) = 5$$

$$u = \cos^{-1}\left(\frac{\mathbf{r}_{AC} \cdot \mathbf{r}_{AB}}{r_{AC}\,r_{AB}}\right) = \cos^{-1}\frac{5}{(5.0990)(3.6056)}$$

$$u = 74.219°$$

$$r_{BC} = \sqrt{(5.0990)^2 + (3.6056)^2 - 2(5.0990)(3.6056)\cos 74.219°}$$

$$r_{BC} = 5.39\text{ m}$$ **Ans.**

Ans:

© Pearson Education Limited 2017. All rights reserved. This material is protected under all copyright laws as they currently exist.
No portion of this material may be reproduced, in any form or by any means, without permission in writing from the publisher.

$r_{BC} = 5.39 \text{ m}$

© Pearson Education Limited 2017. All rights reserved. This material is protected under all copyright laws as they currently exist.
No portion of this material may be reproduced, in any form or by any means, without permission in writing from the publisher.

2–

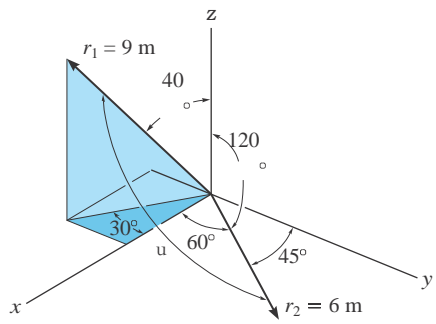

111. Determine the magnitude of the projected component of $\mathbf{r}_1$ along $\mathbf{r}_2$, and the projection of $\mathbf{r}_2$ along $\mathbf{r}_1$.

SOLUTION

Given:

r_1 9 m

r_2 6 m

60°

45°

120°

30°

40°

Write the vectors and unit vectors

$\mathbf{r_{1v}}$ r_1 sin cos sin cos $\mathbf{r_{1v}}$ 5.01 2.89 m 6.89

$\mathbf{r_{2v}}$ r_2 cos cos cos $\mathbf{r_{2v}}$ 3 4.24 m 3

$\mathbf{u_1}$ $\dfrac{\mathbf{r_{1v}}}{|\mathbf{r_{1v}}|}$ $\mathbf{u_2}$ $\dfrac{\mathbf{r_{2v}}}{|\mathbf{r_{2v}}|}$ $\mathbf{u_1}$ 0.557 0.321 0.766 $\mathbf{u_2}$ 0.5 0.707 0.5

The magnitude of the projection of $\mathbf{r_1}$ along $\mathbf{r_2}$. $|\mathbf{r_{1v}}|$ 2.99 m **Ans.**
$\mathbf{u_2}$

The magnitude of the projection of $\mathbf{r_2}$ along $\mathbf{r_1}$. $\mathbf{r_{2v}}$ 1.99 m **Ans.**
$\mathbf{u_1}$

© Pearson Education Limited 2017. All rights reserved. This material is protected under all copyright laws as they currently exist.
No portion of this material may be reproduced, in any form or by any means, without permission in writing from the publisher.

Ans:

$|r_1 \ddagger l_2| = 2.99$ m, $|r_2 \ddagger l_1| = 1.99$ m

© Pearson Education Limited 2017. All rights reserved. This material is protected under all copyright laws as they currently exist.
No portion of this material may be reproduced, in any form or by any means, without permission in writing from the publisher.

***2–112.**

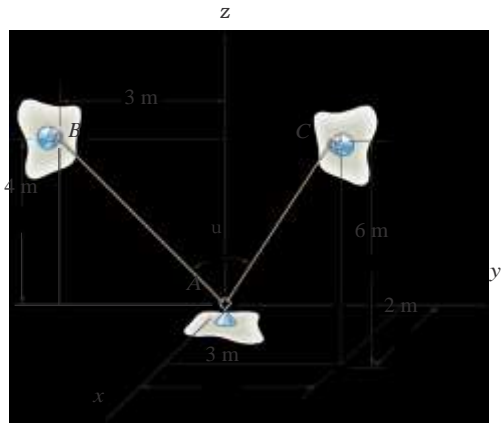

Determine the angle between the two cords.

SOLUTION

Given:

a 3 m

b 2 m

c 6 m

d 3 m

e 4 m

$$\mathbf{r}_{AC} \quad \begin{matrix} b \\ a \\ c \end{matrix} \text{ m} \qquad \mathbf{r}_{AB} \quad \begin{matrix} 0 \\ d \\ e \end{matrix} \text{ m} \qquad \text{acos} \frac{\mathbf{r}_{AC}\ \mathbf{r}_{AB}}{|\mathbf{r}_{AC}|\ |\mathbf{r}_{AB}|} \qquad 64.6^\circ \qquad \textbf{Ans.}$$

Ans:
64.6°

© Pearson Education Limited 2017. All rights reserved. This material is protected under all copyright laws as they currently exist.
No portion of this material may be reproduced, in any form or by any means, without permission in writing from the publisher.

2–113.

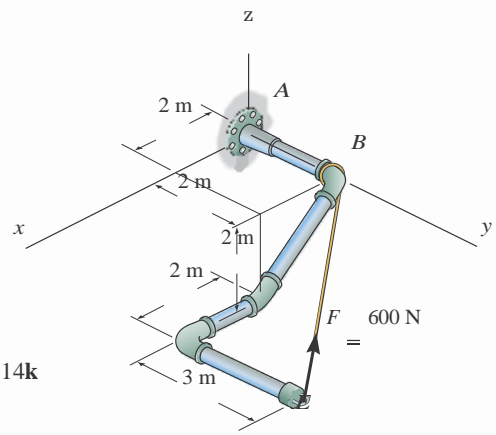

Determine the magnitudes of the components of F = 600 N acting along and perpendicular to segment *DE* of the pipe assembly.

SOLUTION

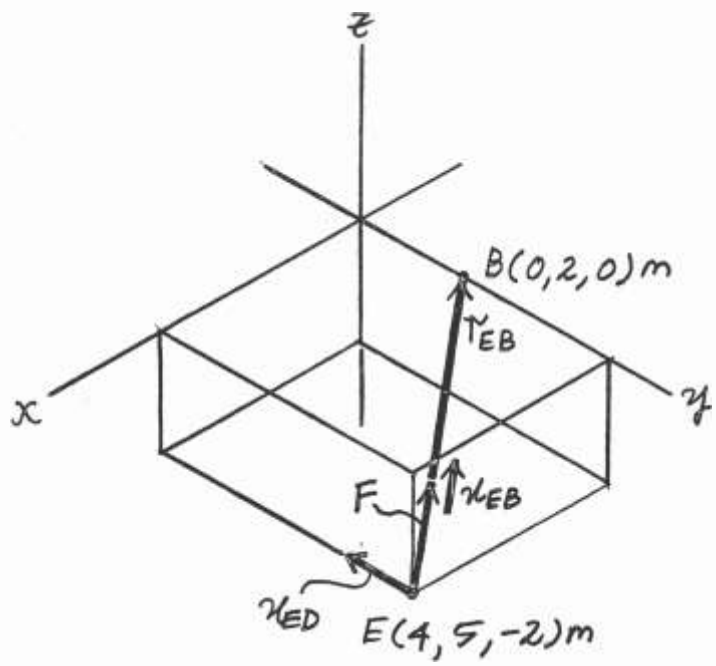

Unit Vectors: The unit vectors $\mathbf{u}_{EB}$ and $\mathbf{u}_{ED}$ must be determined first. From Fig. *a*,

$$\mathbf{u}_{EB} = \frac{\mathbf{r}_{EB}}{r_{EB}} = \frac{(0-4)\mathbf{i} + (2-5)\mathbf{j} + [0-(-2)]\mathbf{k}}{\sqrt{(0-4)^2 + (2-5)^2 + [0-(-2)]^2}} = -0.7428\mathbf{i} - 0.5571\mathbf{j} + 0.3714\mathbf{k}$$

$$\mathbf{u}_{ED} = -\mathbf{j}$$

Thus, the force vector **F** is given by

$$\mathbf{F} = F\mathbf{u}_{EB} = 600(-0.7428\mathbf{i} - 0.5571\mathbf{j} + 0.3714\mathbf{k}) = [-445.66\mathbf{i} - 334.25\mathbf{j} + 222.83\mathbf{k}]\ \text{N}$$

Vector Dot Product: The magnitude of the component of **F** *p*arallel to segment *DE* of the pipe assembly is

$$(F_{ED})_{paral} = \mathbf{F} \cdot \mathbf{u}_{ED} = (-445.66\mathbf{i} - 334.25\mathbf{j} + 222.83\mathbf{k}) \cdot (-\mathbf{j})$$

$$= (-445.66)(0) + (-334.25)(-1) + (222.83)(0)$$

$$= 334.25 = 334\ \text{N} \qquad \textbf{Ans.}$$

The component of **F** perpendicular to segment *DE* of the pipe assembly is

$$(F_{ED})_{per} = \sqrt{F^2 - (F_{ED})_{paral}^2} = \sqrt{600^2 - 334.25^2} = 498\ \text{N} \qquad \textbf{Ans.}$$

Ans:

© Pearson Education Limited 2017. All rights reserved. This material is protected under all copyright laws as they currently exist.
No portion of this material may be reproduced, in any form or by any means, without permission in writing from the publisher.

$(F_{ED}) = 334$ N
$(F_{ED})_{\#} = 498$ N

© Pearson Education Limited 2017. All rights reserved. This material is protected under all copyright laws as they currently exist.
No portion of this material may be reproduced, in any form or by any means, without permission in writing from the publisher.

2–114.

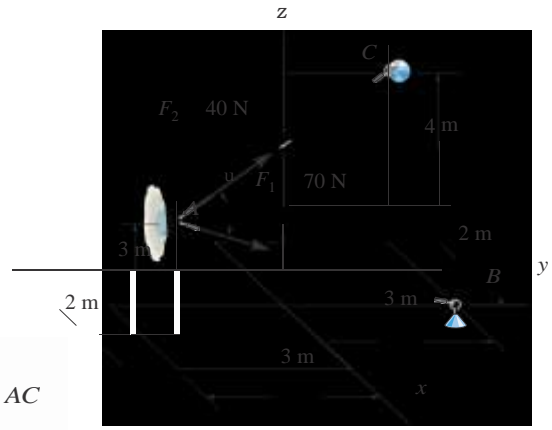

Determine the angle u between the two cables.

Solution

Unit Vectors. Here, the coordinates of points A, B and C are $A(2, -3, 3)$ m, $B(0, 3, 0)$ and $C(-2, 3, 4)$ m respectively. Thus, the unit vectors along AB and AC are

$$\mathbf{u}_{AB} = \frac{(0-2)\mathbf{i} + [3-(-3)]\mathbf{j} + (0-3)\mathbf{k}}{\sqrt{(0-2)^2 + [3-(-3)]^2 + (0-3)^2}} = -\frac{2}{7}\mathbf{i} + \frac{6}{7}\mathbf{j} - \frac{3}{7}\mathbf{k}$$

$$\mathbf{u}_{AC} = \frac{(-2-2)\mathbf{i} + [3-(-3)]\mathbf{j} + (4-3)\mathbf{k}}{\sqrt{(-2-2)^2 + [3-(-3)]^2 + (4-3)^2}} = -\frac{4}{2\sqrt{53}}\mathbf{i} + \frac{6}{2\sqrt{53}}\mathbf{j} + \frac{1}{2\sqrt{53}}\mathbf{k}$$

The Angle U Between AB and AC.

$$\mathbf{u}_{AB} \cdot \mathbf{u}_{AC} = \left(-\frac{2}{7}\mathbf{i} + \frac{6}{7}\mathbf{j} - \frac{3}{7}\mathbf{k}\right) \cdot \left(-\frac{4}{2\sqrt{53}}\mathbf{i} + \frac{6}{2\sqrt{53}}\mathbf{j} + \frac{1}{2\sqrt{53}}\mathbf{k}\right)$$

$$= \left(-\frac{2}{7}\right)\left(-\frac{4}{2\sqrt{53}}\right) + \frac{6}{7}\left(\frac{6}{2\sqrt{53}}\right) + \left(-\frac{3}{7}\right)\left(\frac{1}{2\sqrt{53}}\right)$$

$$= \frac{41}{7\sqrt{53}}$$

Then

$$u = \cos^{-1}(\mathbf{u}_{AB} \cdot \mathbf{u}_{AC}) = \cos^{-1}\left(\frac{41}{7\sqrt{53}}\right) = 36.43 = 36.4 \qquad \textbf{Ans.}$$

© Pearson Education Limited 2017. All rights reserved. This material is protected under all copyright laws as they currently exist.
No portion of this material may be reproduced, in any form or by any means, without permission in writing from the publisher.

Ans:
$u = 36.4$

© Pearson Education Limited 2017. All rights reserved. This material is protected under all copyright laws as they currently exist.
No portion of this material may be reproduced, in any form or by any means, without permission in writing from the publisher.

2–115.

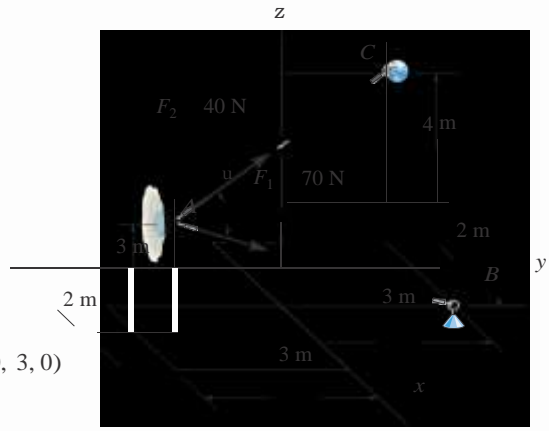

Determine the magnitude of the projection of the force $\mathbf{F_1}$ along cable AC.

Solution

Unit Vectors. Here, the coordinates of points A, B and C are $A(2, -3, 3)$m, $B(0, 3, 0)$ and $C(-2, 3, 4)$ m respectively. Thus, the unit vectors along AB and AC are

$$\mathbf{u}_{AB} = \frac{(0-2)\mathbf{i} + [3-(-3)]\mathbf{j} + (0-3)\mathbf{k}}{\sqrt{(0-2)^2 + [3-(-3)]^2 + (0-3)^2}} = -\frac{2}{7}\mathbf{i} + \frac{6}{7}\mathbf{j} - \frac{3}{7}\mathbf{k}$$

$$\mathbf{u}_{AC} = \frac{(-2-2)\mathbf{i} + [3-(-3)]\mathbf{j} + (4-3)\mathbf{k}}{\sqrt{(-2-2)^2 + [3-(-3)]^2 + (4-3)^2}} = -\frac{4}{\sqrt{53}}\mathbf{i} + \frac{6}{\sqrt{53}}\mathbf{j} + \frac{1}{\sqrt{53}}\mathbf{k}$$

Force Vector, For $\mathbf{F}_1$,

$$\mathbf{F}_1 = F_1\mathbf{u}_{AB} = 70\left(-\frac{2}{7}\mathbf{i} + \frac{6}{7}\mathbf{j} - \frac{3}{7}\mathbf{k}\right) = \{-20\mathbf{i} + 60\mathbf{j} - 30\mathbf{k}\}\text{ N}$$

Projected Component of $\mathbf{F_1}$. Along AC, it is

$$(F_1)_{AC} = \mathbf{F}_1 \cdot \mathbf{u}_{AC} = (-20\mathbf{i} + 60\mathbf{j} - 30\mathbf{k}) \cdot \left(-\frac{4}{\sqrt{53}}\mathbf{i} + \frac{6}{\sqrt{53}}\mathbf{j} + \frac{1}{\sqrt{53}}\mathbf{k}\right)$$

$$= (-20)\left(-\frac{4}{\sqrt{53}}\right) + 60\left(\frac{6}{\sqrt{53}}\right) + (-30)\left(\frac{1}{\sqrt{53}}\right)$$

$$= 56.32\text{ N} = 56.3\text{ N} \qquad \textbf{Ans.}$$

The positive sign indicates that this component points in the same direction as $\mathbf{u}_{AC}$.

© Pearson Education Limited 2017. All rights reserved. This material is protected under all copyright laws as they currently exist.
No portion of this material may be reproduced, in any form or by any means, without permission in writing from the publisher.

Ans:
$(F_1)_{AC} = 56.3$ N

© Pearson Education Limited 2017. All rights reserved. This material is protected under all copyright laws as they currently exist.
No portion of this material may be reproduced, in any form or by any means, without permission in writing from the publisher.

***2–**

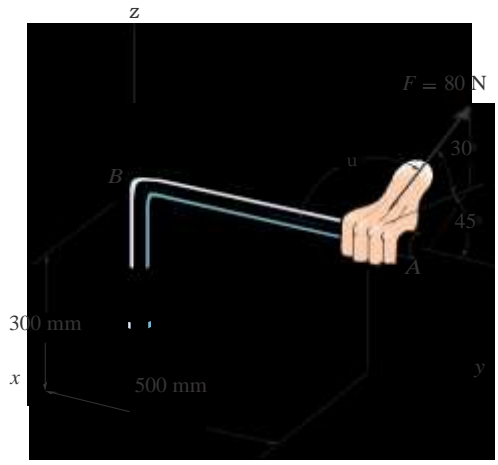

116. A force of $F = 80$ N is applied to the handle of the wrench. Determine the angle u between the tail of the force and the handle AB.

Solution

Given:

a 300 mm

b 500 mm

F 80 N

$_1$ 30°

$_2$ 45°

$$\mathbf{F_v} \quad F \begin{matrix} \cos\ _1 \sin\ _2 \\ \cos\ _1 \cos\ _2 \\ \sin\ _1 \end{matrix} \qquad \mathbf{u_{ab}} \quad \begin{matrix} 0 \\ 1 \\ 0 \end{matrix}$$

$$\text{acos} \frac{\mathbf{F_v}\ \mathbf{u_{ab}}}{F} \qquad 127.8° \qquad \textbf{Ans.}$$

Ans:

© Pearson Education Limited 2017. All rights reserved. This material is protected under all copyright laws as they currently exist.
No portion of this material may be reproduced, in any form or by any means, without permission in writing from the publisher.

127.8°

© Pearson Education Limited 2017. All rights reserved. This material is protected under all copyright laws as they currently exist.
No portion of this material may be reproduced, in any form or by any means, without permission in writing from the publisher.

2–117.

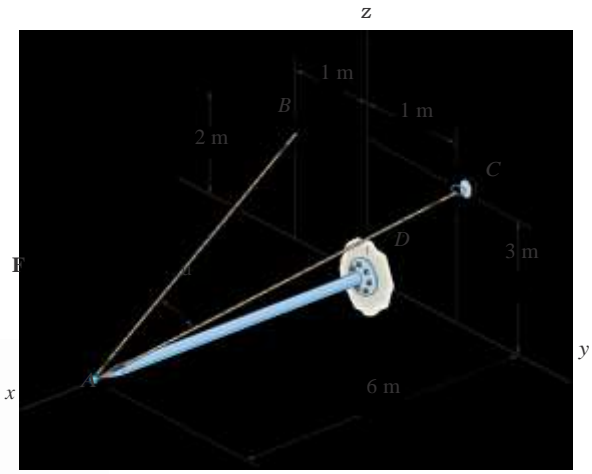

Determine the angle u between the cables *AB* and *AC*.

Solution

Unit Vectors. Here, the coordinates of points A, B and C are $A(6, 0, 0)$ m, $B(0, -1, 2)$ m and $C(0, 1, 3)$ respectively. Thus, the unit vectors along AB and AC are

$$\mathbf{u}_{AB} = \frac{(0-6)\mathbf{i} + (-1-0)\mathbf{j} + (2-0)\mathbf{k}}{\sqrt{(0-6)^2 + (-1-0)^2 + (2-0)^2}} = -\frac{6}{\sqrt{41}}\mathbf{i} - \frac{1}{\sqrt{41}}\mathbf{j} + \frac{2}{\sqrt{41}}\mathbf{k}$$

$$\mathbf{u}_{AC} = \frac{(0-6)\mathbf{i} + (1-0)\mathbf{j} + (3-0)\mathbf{k}}{\sqrt{(0-6)^2 + (1-0)^2 + (3-0)^2}} = -\frac{6}{\sqrt{46}}\mathbf{i} + \frac{1}{\sqrt{46}}\mathbf{j} + \frac{3}{\sqrt{46}}\mathbf{k}$$

The Angle u Between *AB* and *AC*.

$$\mathbf{u}_{AB} \cdot \mathbf{u}_{AC} = \left(-\frac{6}{\sqrt{41}}\mathbf{i} - \frac{1}{\sqrt{41}}\mathbf{j} + \frac{2}{\sqrt{41}}\mathbf{k}\right) \cdot \left(-\frac{6}{\sqrt{46}}\mathbf{i} + \frac{1}{\sqrt{46}}\mathbf{j} + \frac{3}{\sqrt{46}}\mathbf{k}\right)$$

$$= \left(-\frac{6}{\sqrt{41}}\right)\left(-\frac{6}{\sqrt{46}}\right) + \left(-\frac{1}{\sqrt{41}}\right)\left(\frac{1}{\sqrt{46}}\right) + \left(\frac{2}{\sqrt{41}}\right)\left(\frac{3}{\sqrt{46}}\right)$$

$$= \frac{41}{\sqrt{1886}}$$

Then

$$u = \cos^{-1}(U_{AB} \cdot U_{AC}) = \cos^{-1}\left(\frac{41}{\sqrt{1886}}\right) = 19.24998 = 19.2 \qquad \textbf{Ans.}$$

© Pearson Education Limited 2017. All rights reserved. This material is protected under all copyright laws as they currently exist.
No portion of this material may be reproduced, in any form or by any means, without permission in writing from the publisher.

Ans:
$u = 19.2$

© Pearson Education Limited 2017. All rights reserved. This material is protected under all copyright laws as they currently exist.
No portion of this material may be reproduced, in any form or by any means, without permission in writing from the publisher.

2–118.

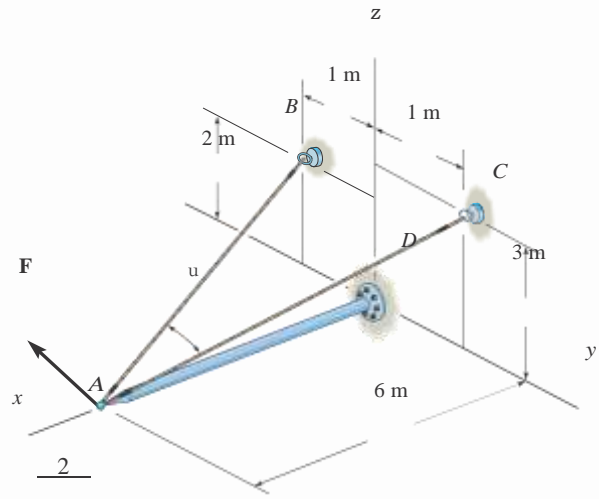

Determine the magnitude of the projected component of the force $\mathbf{F} = \{400\mathbf{i} - 200\mathbf{j} + 500\mathbf{k}\}$ N acting along the cable BA.

Solution

Unit Vector. Here, the coordinates of points A and B are $A(6, 0, 0)$ m and $B(0, -1, 2)$ m respectively. Thus the unit vector along BA is

$$\mathbf{r}_{BA} = (6 - 0)\mathbf{i} + [0 - (-1)]\mathbf{j} + (0 - 2)\mathbf{k} = 6\mathbf{i} + 1\mathbf{j} - 2\mathbf{k}$$

$$\mathbf{u}_{BA} = \frac{\mathbf{r}_{BA}}{r_{BA}} = \frac{6\mathbf{i} + 1\mathbf{j} - 2\mathbf{k}}{\sqrt{(6 - 0)^2 + [0 - (-1)]^2 + (0 - 2)^2}} = \frac{6}{\sqrt{41}}\mathbf{i} + \frac{1}{\sqrt{41}}\mathbf{j} - \frac{2}{\sqrt{41}}\mathbf{k}$$

Projected component of F. Along BA, it is

$$F_{BA} = \mathbf{F} \cdot \mathbf{u}_{BA} = (400\mathbf{i} - 200\mathbf{j} + 500\mathbf{k}) \cdot \left(\frac{6}{\sqrt{41}}\mathbf{i} + \frac{1}{\sqrt{41}}\mathbf{j} - \frac{2}{\sqrt{41}}\mathbf{k}\right)$$

$$= 400\left(\frac{6}{\sqrt{41}}\right) + (-200)\left(\frac{1}{\sqrt{41}}\right) + 500\left(-\frac{2}{\sqrt{41}}\right)$$

$$= 187.41 \text{ N} = 187 \text{ N} \qquad \textbf{Ans.}$$

The positive sign indicates that this component points in the same direction as $\mathbf{u}_{BA}$.

© Pearson Education Limited 2017. All rights reserved. This material is protected under all copyright laws as they currently exist.
No portion of this material may be reproduced, in any form or by any means, without permission in writing from the publisher.

Ans:
$F_{BA} = 187$ N

© Pearson Education Limited 2017. All rights reserved. This material is protected under all copyright laws as they currently exist.
No portion of this material may be reproduced, in any form or by any means, without permission in writing from the publisher.

2–119.

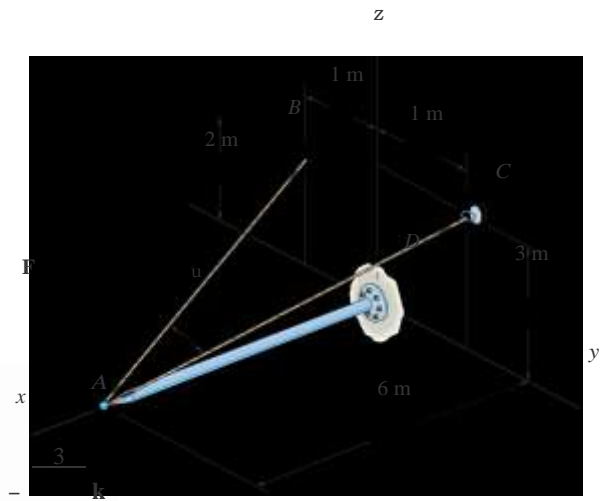

Determine the magnitude of the projected component of the force $\mathbf{F} = \{400\mathbf{i} - 200\mathbf{j} + 500\mathbf{k}\}$ N acting along the cable CA.

Solution

Unit Vector. Here, the coordinates of points A and C are $A(6, 0, 0)$ m and $C(0, 1, 3)$ m respectively. Thus, the unit vector along CA is

$$\mathbf{u}_{CA} = \frac{\mathbf{r}_{CA}}{r_{CA}} = \frac{(6-0)\mathbf{i} + (0-1)\mathbf{j} + (0-3)\mathbf{k}}{\sqrt{(6-0)^2 + (0-1)^2 + (0-3)^2}} = \frac{6}{\sqrt{46}}\mathbf{i} - \frac{1}{\sqrt{46}}\mathbf{j} - \frac{3}{\sqrt{46}}\mathbf{k}$$

Projected component of F. Along CA, it is

$$\mathbf{F}_{CA} = \mathbf{F} \cdot \mathbf{u}_{CA} = (400\mathbf{i} - 200\mathbf{j} + 500\mathbf{k}) \cdot \left(\frac{6}{\sqrt{46}}\mathbf{i} - \frac{1}{\sqrt{46}}\mathbf{j} - \frac{3}{\sqrt{46}}\mathbf{k}\right)$$

$$= 400\left(\frac{6}{\sqrt{46}}\right) + (-200)\left(-\frac{1}{\sqrt{46}}\right) + 500\left(-\frac{3}{\sqrt{46}}\right)$$

$$= 162.19 \text{ N} = 162 \text{ N} \qquad \textbf{Ans.}$$

The positive sign indicates that this component points in the same direction as $\mathbf{u}_{CA}$.

© Pearson Education Limited 2017. All rights reserved. This material is protected under all copyright laws as they currently exist.
No portion of this material may be reproduced, in any form or by any means, without permission in writing from the publisher.

Ans:
$F_{CA} = 162$ N

© Pearson Education Limited 2017. All rights reserved. This material is protected under all copyright laws as they currently exist.
No portion of this material may be reproduced, in any form or by any means, without permission in writing from the publisher.

***2–**

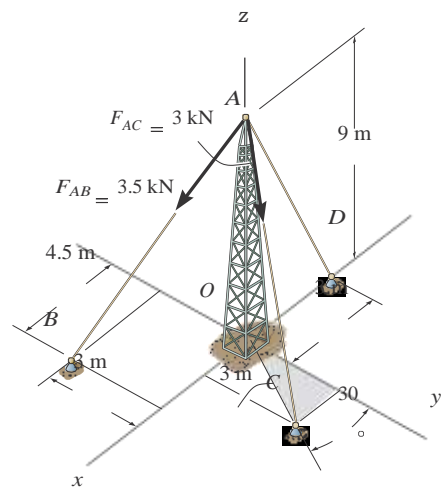

120. Determine the magnitude of the projected component of force $\mathbf{F}_{AB}$ acting along the z axis.

Solution

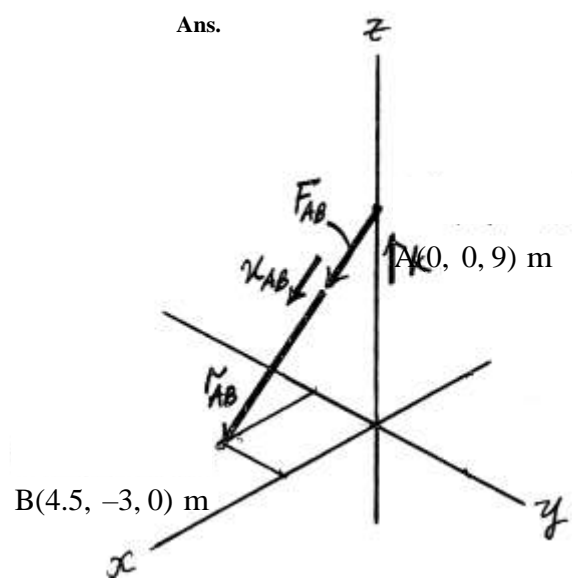

Unit Vector: The unit vector $\mathbf{u}_{AB}$ must be determined first. From Fig. *a*,

$$\mathbf{u}_{AB} = \frac{\mathbf{r}_{AB}}{r_{AB}} = \frac{(4.5-0)\mathbf{i} + (-3-0)\mathbf{j} + (0-9)\mathbf{k}}{\sqrt{(4.5-0)^2 + (-3-0)^2 + (0-9)^2}} = \frac{3}{7}\mathbf{i} - \frac{2}{7}\mathbf{j} - \frac{6}{7}\mathbf{k}$$

Thus, the force vector $\mathbf{F}_{AB}$ is given by

$$\mathbf{F}_{AB} = \mathbf{F}_{AB}\mathbf{u}_{AB} = 3.5\left(\frac{3}{7}\mathbf{i} - \frac{2}{7}\mathbf{j} - \frac{6}{7}\mathbf{k}\right) = \{1.5\mathbf{i} - 1\mathbf{j} - 3\mathbf{k}\}\text{ kN}$$

Vector Dot Product: The projected component of $\mathbf{F}_{AB}$ along the z axis is

$$(F_{AB})_z = \mathbf{F}_{AB} \cdot \mathbf{k} = (1.5\mathbf{i} - 1\mathbf{j} - 3\mathbf{k}) \cdot \mathbf{k}$$
$$= -3\text{ kN}$$

The negative sign indicates that $(F_{AB})_z$ is directed towards the negative z axis. Thus

$(F_{AB})_z = 3$ kN **Ans.**

Ans:
$(F_{AB})_z = 3$ kN

© Pearson Education Limited 2017. All rights reserved. This material is protected under all copyright laws as they currently exist.
No portion of this material may be reproduced, in any form or by any means, without permission in writing from the publisher.

2–

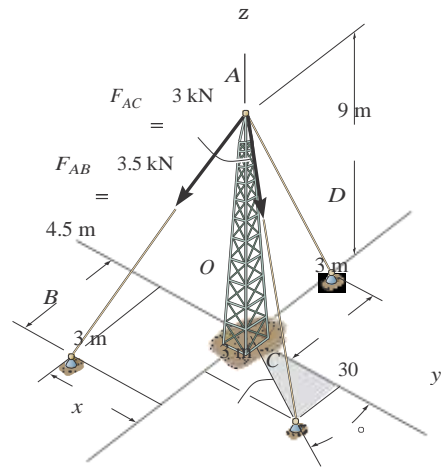

121. Determine the magnitude of the projected component of force $\mathbf{F}_{AC}$ acting along the z axis.

Solution

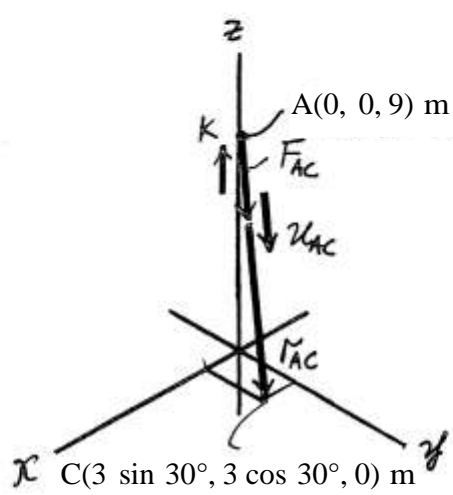

Unit Vector: The unit vector $\mathbf{u}_{AC}$ must be determined first. From Fig. *a*,

$$\mathbf{u}_{AC} = \frac{\mathbf{r}_{AC}}{r_{AC}} = \frac{(3\sin 30° - 0)\mathbf{i} + (3\cos 30° - 0)\mathbf{j} + (0 - 9)\mathbf{k}}{\sqrt{(3\sin 30° - 0)^2 + (3\cos 30° - 0)^2 + (0 - 9)^2}} = 0.1581\mathbf{i} + 0.2739\mathbf{j} - 0.9487\mathbf{k}$$

Thus, the force vector $\mathbf{F}_{AC}$ is given by

$$\mathbf{F}_{AC} = \mathbf{F}_{AC}\mathbf{u}_{AC} = 3(0.1581\mathbf{i} + 0.2739\mathbf{j} - 0.9487\mathbf{k}) = \{0.4743\mathbf{i} + 0.8217\mathbf{j} - 2.8461\mathbf{k}\}\text{ kN}$$

Vector Dot Product: The projected component of $\mathbf{F}_{AC}$ along the z axis is

$$(F_{AC})_z = \mathbf{F}_{AC} \cdot \mathbf{k} = (0.4743\mathbf{i} + 0.8217\mathbf{j} - 2.8461\mathbf{k}) \cdot \mathbf{k}$$
$$= -2.8461\text{ kN}$$

The negative sign indicates that $(F_{AC})_z$ is directed towards the negative z axis. Thus

$(F_{AC})_z = 2.846$ kN **Ans.**

Ans:
$(F_{AC})_z = 2.846$ kN

© Pearson Education Limited 2017. All rights reserved. This material is protected under all copyright laws as they currently exist.
No portion of this material may be reproduced, in any form or by any means, without permission in writing from the publisher.

2–122.

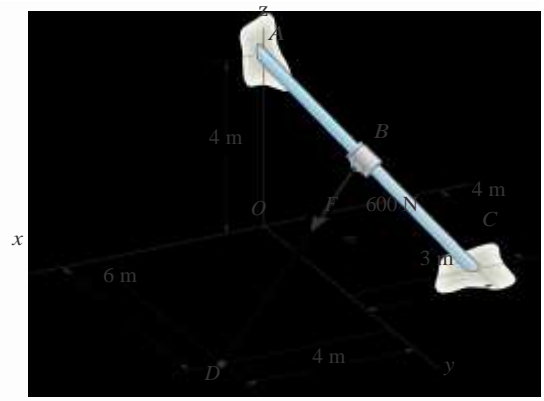

Determine the components of **F** that act along rod *AC* and perpendicular to it. Point *B* is located at the midpoint of the rod.

SOLUTION

$\mathbf{r}_{AC} = (-3\mathbf{i} + 4\mathbf{j} - 4\mathbf{k}), \qquad r_{AC} = \sqrt{(-3)^2 + 4^2 + (-4)^2} = \sqrt{41}\text{ m}$

$$\mathbf{r}_{AB} = \frac{\mathbf{r}_{AC}}{2} = \frac{-3\mathbf{i} + 4\mathbf{j} + 4\mathbf{k}}{2} = -1.5\mathbf{i} + 2\mathbf{j} - 2\mathbf{k}$$

$\mathbf{r}_{AD} = \mathbf{r}_{AB} + \mathbf{r}_{BD}$

$\mathbf{r}_{BD} = \mathbf{r}_{AD} - \mathbf{r}_{AB}$

$= (4\mathbf{i} + 6\mathbf{j} - 4\mathbf{k}) - (-1.5\mathbf{i} + 2\mathbf{j} - 2\mathbf{k})$

$= \{5.5\mathbf{i} + 4\mathbf{j} - 2\mathbf{k}\}\text{ m}$

$r_{BD} = \sqrt{(5.5)^2 + (4)^2 + (-2)^2} = 7.0887\text{ m}$

$$\mathbf{F} = 600\left(\frac{\mathbf{r}_{BD}}{r_{BD}}\right) = 465.528\mathbf{i} + 338.5659\mathbf{j} - 169.2829\mathbf{k}$$

Component of **F** along $\mathbf{r}_{AC}$ is $\mathbf{F}_{||}$

$$F_{||} = \frac{\mathbf{F}\cdot\mathbf{r}_{AC}}{r_{AC}} = \frac{(465.528\mathbf{i} + 338.5659\mathbf{j} - 169.2829\mathbf{k})\cdot(-3\mathbf{i} + 4\mathbf{j} - 4\mathbf{k})}{\sqrt{41}}$$

$F_{||} = 99.1408 = 99.1\text{ N}$ **Ans.**

Component of *F* perpendicular to $\mathbf{r}_{AC}$ is $F_{\perp}$

$F_{\perp}^2 + F_{||}^2 = F^2 = 600^2$

$F_{\perp}^2 = 600^2 - 99.1408^2$

$F_{\perp} = 591.75 = 592\text{ N}$ **Ans.**

Ans:

© Pearson Education Limited 2017. All rights reserved. This material is protected under all copyright laws as they currently exist.
No portion of this material may be reproduced, in any form or by any means, without permission in writing from the publisher.

$F_{||} = 99.1$ N
$F_{\#} = 592$ N

© Pearson Education Limited 2017. All rights reserved. This material is protected under all copyright laws as they currently exist.
No portion of this material may be reproduced, in any form or by any means, without permission in writing from the publisher.

2–123.

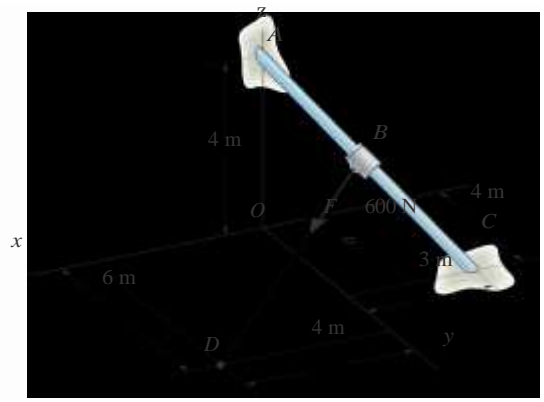

Determine the components of **F** that act along rod *AC* and perpendicular to it. Point *B* is located 3 m along the rod from end *C*.

SOLUTION

$\mathbf{r}_{CA} = 3\mathbf{i} - 4\mathbf{j} + 4\mathbf{k}$

$r_{CA} = 6.403124$

$\mathbf{r}_{CB} = \dfrac{3}{6.403124}(\mathbf{r}_{CA}) = 1.40556\mathbf{i} - 1.874085\mathbf{j} + 1.874085\mathbf{k}$

$\mathbf{r}_{OB} = \mathbf{r}_{OC} + \mathbf{r}_{CB}$

$= -3\mathbf{i} + 4\mathbf{j} + \mathbf{r}_{CB}$

$= -1.59444\mathbf{i} + 2.1259\mathbf{j} + 1.874085\mathbf{k}$

$\mathbf{r}_{OD} = \mathbf{r}_{OB} + \mathbf{r}_{BD}$

$\mathbf{r}_{BD} = \mathbf{r}_{OD} - \mathbf{r}_{OB} = (4\mathbf{i} + 6\mathbf{j}) - \mathbf{r}_{OB}$

$= 5.5944\mathbf{i} + 3.8741\mathbf{j} - 1.874085\mathbf{k}$

$r_{BD} = \sqrt{(5.5944)^2 + (3.8741)^2 + (-1.874085)^2} = 7.0582$

$\mathbf{F} = 600\left(\dfrac{\mathbf{r}_{BD}}{r_{BD}}\right) = 475.568\mathbf{i} + 329.326\mathbf{j} - 159.311\mathbf{k}$

$\mathbf{r}_{AC} = (-3\mathbf{i} + 4\mathbf{j} - 4\mathbf{k}), \qquad r_{AC} = \sqrt{41}$

Component of **F** along $\mathbf{r}_{AC}$ is $\mathbf{F}_{||}$

$$F_{||} = \frac{\mathbf{F} \cdot \mathbf{r}_{AC}}{r_{AC}} = \frac{(475.568\mathbf{i} + 329.326\mathbf{j} - 159.311\mathbf{k}) \cdot (-3\mathbf{i} + 4\mathbf{j} - 4\mathbf{k})}{\sqrt{41}}$$

$F_{||} = 82.4351 = 82.4$ N **Ans.**

Component of **F** perpendicular to $\mathbf{r}_{AC}$ is $\mathbf{F}^{\perp}$

$F^{\perp 2} + F_{||}^2 = F^2 = 600^2$

$F^{\perp 2} = 600^2 - 82.4351^2$

$F^{\perp} = 594$ N **Ans.**

Ans:
$F_{\parallel} = 82.4$ N
$F_{\perp} = 592$ N

© Pearson Education Limited 2017. All rights reserved. This material is protected under all copyright laws as they currently exist.
No portion of this material may be reproduced, in any form or by any means, without permission in writing from the publisher.

***2–124.**

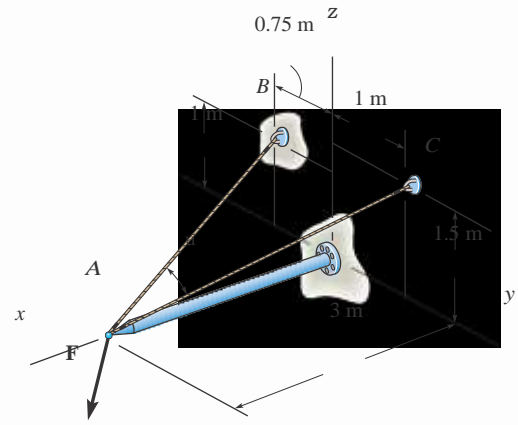

Determine the magnitudes of the projected components of the force $\mathbf{F} = [60\mathbf{i} + 12\mathbf{j} - 40\mathbf{k}]$ N along the cables AB and AC.

Solution

$$\mathbf{F} = \{60\,\mathbf{i} + 12\,\mathbf{j} - 40\,\mathbf{k}\}\text{ N}$$

$$\mathbf{u}_{AB} = \frac{-3\,\mathbf{i} - 0.75\,\mathbf{j} + 1\,\mathbf{k}}{\sqrt{(-3)^2 + (-0.75)^2 + (1)^2}}$$

$$= -0.9231\,\mathbf{i} - 0.2308\,\mathbf{j} + 0.3077\,\mathbf{k}$$

$$\mathbf{u}_{AC} = \frac{-3\,\mathbf{i} + 1\,\mathbf{j} + 1.5\,\mathbf{k}}{\sqrt{(-3)^2 + (1)^2 + (1.5)^2}}$$

$$= -0.8571\,\mathbf{i} + 0.2857\,\mathbf{j} + 0.4286\,\mathbf{k}$$

$$\text{Proj } F_{AB} = \mathbf{F} \cdot \mathbf{u}_{AB} = (60)(-0.9231) + (12)(-0.2308) + (-40)(0.3077)$$

$$= -70.46\text{ N}$$

$$|\text{Proj } F_{AB}| = 70.5\text{ N}$$ **Ans.**

$$\text{Proj } F_{AC} = \mathbf{F} \cdot \mathbf{u}_{AC} = (60)(-0.8571) + (12)(0.2857) + (-40)(0.4286)$$

$$= -65.14\text{ N}$$

$$|\text{Proj } F_{AC}| = 65.1\text{ N}$$ **Ans.**

Ans:
$|\text{Proj } F_{AB}| = 70.5$ N
$|\text{Proj } F_{AC}| = 65.1$ N

© Pearson Education Limited 2017. All rights reserved. This material is protected under all copyright laws as they currently exist.
No portion of this material may be reproduced, in any form or by any means, without permission in writing from the publisher.

2–125.

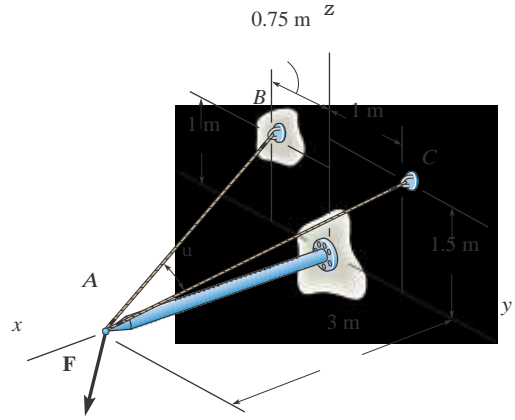

Determine the angle u between cables *AB* and *AC*.

Solution

$\mathbf{r}_{AB} = \{-3\,\mathbf{i} - 0.75\,\mathbf{j} + 1\,\mathbf{k}\}$ m

$r_{AB} = \sqrt{(-3)^2 + (-0.75)^2 + (1)^2} = 3.25$ m

$\mathbf{r}_{AC} = \{-3\,\mathbf{i} + 1\,\mathbf{j} + 1.5\,\mathbf{k}\}$ m

$r_{AC} = \sqrt{(-3)^2 + (1)^2 + (1.5)^2} = 3.50$ m

$\mathbf{r}_{AB} \cdot \mathbf{r}_{AC} = (-3)(-3) + (-0.75)(1) + (1)(1.5) = 9.75$

$$u = \cos^{-1}\left(\frac{\mathbf{r}_{AB} \cdot \mathbf{r}_{AC}}{r_{AB}\, r_{AC}}\right) = \cos^{-1}\left(\frac{9.75}{(3.25)(3.50)}\right)$$

$u = 31.0$ **Ans.**

Ans:
u = 31.0

© Pearson Education Limited 2017. All rights reserved. This material is protected under all copyright laws as they currently exist.
No portion of this material may be reproduced, in any form or by any means, without permission in writing from the publisher.

2–126.

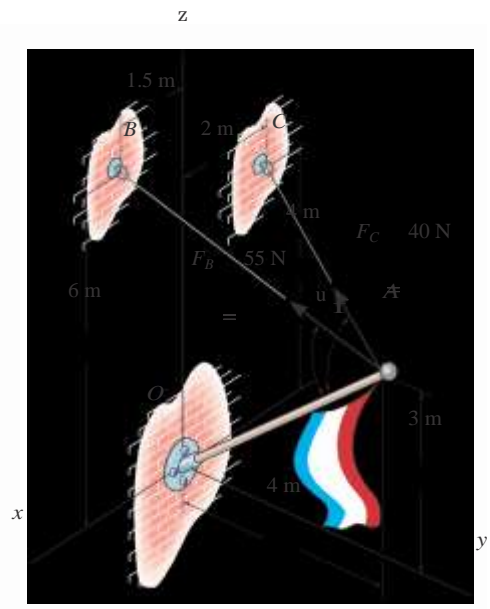

Determine the angles u and f made between the axes *OA* of the flag pole and *AB* and *AC*, respectively, of each cable.

SOLUTION

$\mathbf{r}_{AC} = \{-2\mathbf{i} - 4\mathbf{j} + 1\mathbf{k}\}$ m; $r_{AC} = 4.58$ m

$\mathbf{r}_{AB} = \{1.5\mathbf{i} - 4\mathbf{j} + 3\mathbf{k}\}$ m; $r_{AB} = 5.22$ m

$\mathbf{r}_{AO} = \{-4\mathbf{j} - 3\mathbf{k}\}$ m; $r_{AO} = 5.00$ m

$\mathbf{r}_{AB} \cdot \mathbf{r}_{AO} = (1.5)(0) + (-4)(-4) + (3)(-3) = 7$

$$u = \cos^{-1}\left(\frac{\mathbf{r}_{AB} \cdot \mathbf{r}_{AO}}{r_{AB}\, r_{AO}}\right)$$

$$= \cos^{-1}\left(\frac{7}{5.22(5.00)}\right) = 74.4^\circ \qquad \textbf{Ans.}$$

$\mathbf{r}_{AC} \cdot \mathbf{r}_{AO} = (-2)(0) + (-4)(-4) + (1)(-3) = 13$

$$f = \cos^{-1}\left(\frac{\mathbf{r}_{AC} \cdot \mathbf{r}_{AO}}{r_{AC}\, r_{AO}}\right)$$

$$= \cos^{-1}\left(\frac{13}{4.58(5.00)}\right) = 55.4^\circ \qquad \textbf{Ans.}$$

Ans:
u = 74.4

© Pearson Education Limited 2017. All rights reserved. This material is protected under all copyright laws as they currently exist.
No portion of this material may be reproduced, in any form or by any means, without permission in writing from the publisher.

$\mathbf{f} = 55.4$

© Pearson Education Limited 2017. All rights reserved. This material is protected under all copyright laws as they currently exist.
No portion of this material may be reproduced, in any form or by any means, without permission in writing from the publisher.

2–127.

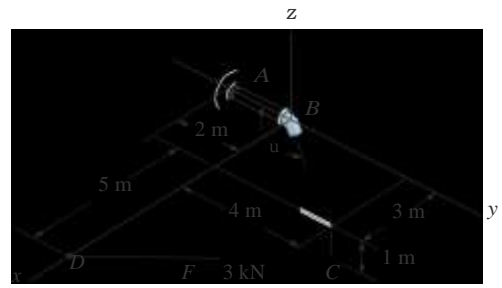

Determine the angle u between BA and BC.

Solution

Unit Vectors. Here, the coordinates of points A, B and C are $A(0, -2, 0)$ m, $B(0, 0, 0)$ m and $C(3, 4, -1)$ m respectively. Thus, the unit vectors along BA and BC are

$$\mathbf{u}_{BA} = -\mathbf{j} \qquad \mathbf{u}_{BE} = \frac{(3-0)\,\mathbf{i} + (4-0)\,\mathbf{j} + (-1-0)\,\mathbf{k}}{\sqrt{(3-0)^2 + (4-0)^2 + (-1-0)^2}} = \frac{3}{\sqrt{26}}\,\mathbf{i} + \frac{4}{\sqrt{26}}\,\mathbf{j} - \frac{1}{\sqrt{26}}\,\mathbf{k}$$

The Angle U Between BA and BC.

$$\mathbf{u}_{BA}\,\mathbf{u}_{BC} = (-\mathbf{j}) \cdot \left(\frac{3}{\sqrt{26}}\,\mathbf{i} + \frac{4}{\sqrt{26}}\,\mathbf{j} - \frac{1}{\sqrt{26}}\,\mathbf{k}\right)$$

$$= (-1)\left(\frac{4}{\sqrt{26}}\right) = -\frac{4}{\sqrt{26}}$$

Then

$$u = \cos^{-1}(\mathbf{u}_{BA} \cdot \mathbf{u}_{BC}) = \cos^{-1}\left(-\frac{4}{\sqrt{26}}\right) = 141.67 = 142 \qquad \textbf{Ans.}$$

© Pearson Education Limited 2017. All rights reserved. This material is protected under all copyright laws as they currently exist.
No portion of this material may be reproduced, in any form or by any means, without permission in writing from the publisher.

Ans:
$u = 142$

© Pearson Education Limited 2017. All rights reserved. This material is protected under all copyright laws as they currently exist.
No portion of this material may be reproduced, in any form or by any means, without permission in writing from the publisher.

***2–128.**

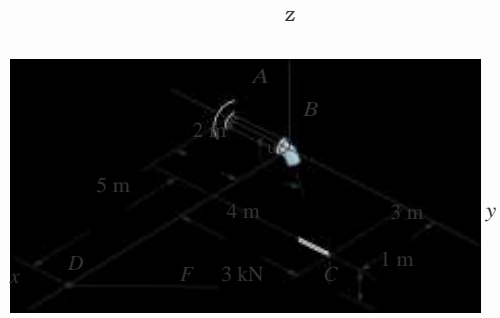

Determine the magnitude of the projected component of the 3 kN force acting along the axis BC of the pipe.

Solution

Unit Vectors. Here, the coordinates of points B, C and D are B (0, 0, 0) m, C(3, 4, −1) m and D(8, 0, 0). Thus the unit vectors along BC and CD are

$$\mathbf{u}_{BC} = \frac{(3-0)\,\mathbf{i} + (4-0)\,\mathbf{j} + (-1-0)\,\mathbf{k}}{\sqrt{(3-0)^2 + (4-0)^2 + (-1-0)^2}} = \frac{3}{\sqrt{26}}\,\mathbf{i} + \frac{4}{\sqrt{26}}\,\mathbf{j} - \frac{1}{\sqrt{26}}\,\mathbf{k}$$

$$\mathbf{u}_{CD} = \frac{(8-3)\,\mathbf{i} + (0-4)\,\mathbf{j} + [0-(-1)]\,\mathbf{k}}{\sqrt{(8-3)^2 + (0-4)^2 + [0-(-1)]^2}} = \frac{5}{\sqrt{42}}\,\mathbf{i} - \frac{4}{\sqrt{42}}\,\mathbf{j} + \frac{1}{\sqrt{42}}\,\mathbf{k}$$

Force Vector. For $\mathbf{F}$,

$$\mathbf{F} = F\mathbf{u}_{CD} = 3\left(\frac{5}{\sqrt{42}}\,\mathbf{i} - \frac{4}{\sqrt{42}}\,\mathbf{j} + \frac{1}{\sqrt{42}}\,\mathbf{k}\right)$$

$$= \left(\frac{15}{\sqrt{42}}\,\mathbf{i} - \frac{12}{\sqrt{42}}\,\mathbf{j} + \frac{3}{\sqrt{42}}\,\mathbf{k}\right)\text{ kN}$$

Projected Component of F. Along BC, it is

$$(F_{BC}) = \mathbf{F}\cdot\mathbf{u}_{BC} = \left(\frac{15}{\sqrt{42}}\,\mathbf{i} - \frac{12}{\sqrt{42}}\,\mathbf{j} + \frac{3}{\sqrt{42}}\,\mathbf{k}\right)\cdot\left(\frac{3}{\sqrt{26}}\,\mathbf{i} + \frac{4}{\sqrt{26}}\,\mathbf{j} - \frac{1}{\sqrt{26}}\,\mathbf{k}\right)$$

$$= \left(\frac{15}{\sqrt{42}}\right)\left(\frac{3}{\sqrt{26}}\right) + \left(-\frac{12}{\sqrt{42}}\right)\left(\frac{4}{\sqrt{26}}\right) + \left(\frac{3}{\sqrt{42}}\right)\left(-\frac{1}{\sqrt{26}}\right)$$

$$= \left(-\frac{6}{\sqrt{1092}}\right) = (-0.1816\text{ kN}) = 0.182\text{ kN} \qquad \textbf{Ans.}$$

The negative signs indicate that this component points in the direction opposite to that of $\mathbf{u}_{BC}$.

© Pearson Education Limited 2017. All rights reserved. This material is protected under all copyright laws as they currently exist.
No portion of this material may be reproduced, in any form or by any means, without permission in writing from the publisher.

Ans:
0.182 kN

© Pearson Education Limited 2017. All rights reserved. This material is protected under all copyright laws as they currently exist.
No portion of this material may be reproduced, in any form or by any means, without permission in writing from the publisher.

2-129.

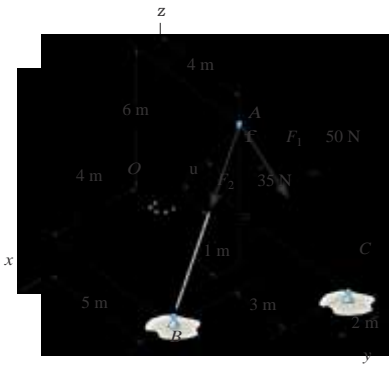

Determine the angles and between the axis *OA* of the pole and each cable, *AB* and *AC*.

Solution

Given:

F_1 50 N

F_2 35 N

a 1 m

b 3 m

c 2 m

d 5 m

e 4 m

f 6 m

g 4 m

$$\mathbf{r}_{AO} \quad \begin{matrix} 0 \\ g \\ f \end{matrix} \qquad \mathbf{r}_{AB} \quad \begin{matrix} e \\ a \\ f \end{matrix} \qquad \mathbf{r}_{AC} \quad \begin{matrix} c \\ a \quad b \\ f \end{matrix}$$

$$\text{acos} \frac{\mathbf{r}_{AO} \cdot \mathbf{r}_{AB}}{|\mathbf{r}_{AO}|\,|\mathbf{r}_{AB}|} \qquad 52.4^\circ \qquad \textbf{Ans.}$$

$$\text{acos} \frac{\mathbf{r}_{AO} \cdot \mathbf{r}_{AC}}{|\mathbf{r}_{AO}|\,|\mathbf{r}_{AC}|} \qquad 68.2^\circ \qquad \textbf{Ans.}$$

Ans:

© Pearson Education Limited 2017. All rights reserved. This material is protected under all copyright laws as they currently exist.
No portion of this material may be reproduced, in any form or by any means, without permission in writing from the publisher.

$u = 52.4$
$\bar{f} = 68.2$

© Pearson Education Limited 2017. All rights reserved. This material is protected under all copyright laws as they currently exist.
No portion of this material may be reproduced, in any form or by any means, without permission in writing from the publisher.

2-130.

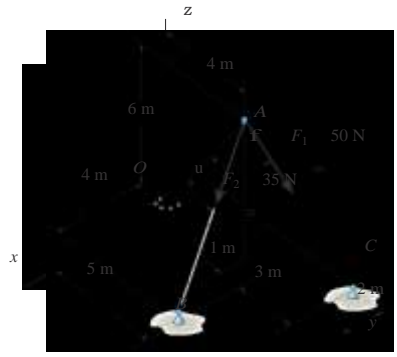

The two cables exert the forces shown on the pole. Determine the magnitude of the projected component of each force acting along the axis *OA* of the pole.

Solution

Given:

$F_1 \quad 50\ \text{N}$

$F_2 \quad 35\ \text{N}$

$a \quad 1\ \text{m}$

$b \quad 3\ \text{m}$

$c \quad 2\ \text{m}$

$d \quad 5\ \text{m}$

$e \quad 4\ \text{m}$

$f \quad 6\ \text{m}$

$g \quad 4\ \text{m}$

$$\mathbf{r_{AB}} = \begin{matrix} e \\ a \\ f \end{matrix} \qquad \mathbf{r_{AC}} = \begin{matrix} c \\ a \\ f \end{matrix} \qquad \mathbf{r_{AO}} = \begin{matrix} 0 \\ g \\ f \end{matrix} \qquad \mathbf{u_{AO}} = \frac{\mathbf{r_{AO}}}{|\mathbf{r_{AO}}|}$$

$$\mathbf{F_{1v}} = F_1 \frac{\mathbf{r_{AC}}}{|\mathbf{r_{AC}}|} \qquad F_{1AO} = \mathbf{F_{1v}} \cdot \mathbf{u_{AO}} \qquad F_{1AO} = 18.5\ \text{N} \qquad \textbf{Ans.}$$

$$\mathbf{F_{2v}} = F_2 \frac{\mathbf{r_{AB}}}{|\mathbf{r_{AB}}|} \qquad F_{2AO} = \mathbf{F_{2v}} \cdot \mathbf{u_{AO}} \qquad F_{2AO} = 21.3\ \text{N} \qquad \textbf{Ans.}$$

Ans:
$F_{1AO} = 18.5\ \text{N}$

© Pearson Education Limited 2017. All rights reserved. This material is protected under all copyright laws as they currently exist.
No portion of this material may be reproduced, in any form or by any means, without permission in writing from the publisher.

$F_{2AO} = 21.3$ N

© Pearson Education Limited 2017. All rights reserved. This material is protected under all copyright laws as they currently exist.
No portion of this material may be reproduced, in any form or by any means, without permission in writing from the publisher.

2–131.

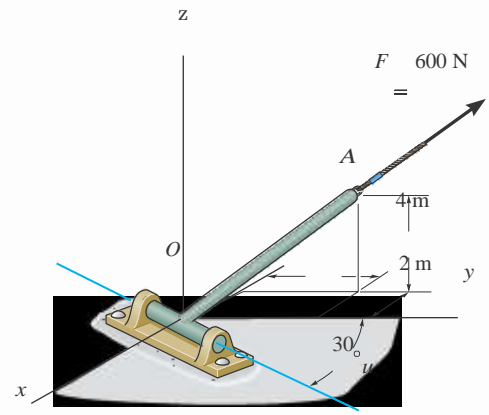

Determine the magnitude of the projection of force $F = 600$ N along the u axis.

SOLUTION

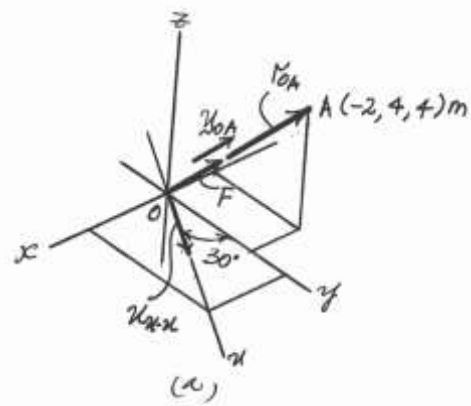

Unit Vectors: The unit vectors $\mathbf{u}_{OA}$ and $\mathbf{u}_u$ must be determined first. From Fig. *a*,

$$\mathbf{u}_{OA} = \frac{\mathbf{r}_{OA}}{r_{OA}} = \frac{(-2-0)\mathbf{i} + (4-0)\mathbf{j} + (4-0)\mathbf{k}}{3(-2-0)^2 + (4-0)^2 + (4-0)^2} = -\frac{1}{3}\mathbf{i} + \frac{2}{3}\mathbf{j} + \frac{2}{3}\mathbf{k}$$

$$\mathbf{u}_u = \sin 30°\mathbf{i} + \cos 30°\mathbf{j}$$

Thus, the force vectors $\mathbf{F}$ is given by

$$\mathbf{F} = F\mathbf{u}_{OA} = 600\left(-\frac{1}{3}\mathbf{i} - \frac{2}{3}\mathbf{j} + \frac{2}{3}\mathbf{k}\right) = -200\mathbf{i} + 400\mathbf{j} + 400\mathbf{k}\ \text{N}$$

Vector Dot Product: The magnitude of the projected component of $\mathbf{F}$ along the u axis is

$$\mathbf{F}_u = \mathbf{F} \cdot \mathbf{u}_u = (-200\mathbf{i} + 400\mathbf{j} + 400\mathbf{k}) \cdot (\sin 30°\mathbf{i} + \cos 30°\mathbf{j})$$

$$= (-200)(\sin 30°) + 400(\cos 30°) + 400(0)$$

$$= 246\ \text{N} \qquad \textbf{Ans.}$$

Ans:
$F_u = 246$ N

© Pearson Education Limited 2017. All rights reserved. This material is protected under all copyright laws as they currently exist.
No portion of this material may be reproduced, in any form or by any means, without permission in writing from the publisher.

***2–132.**

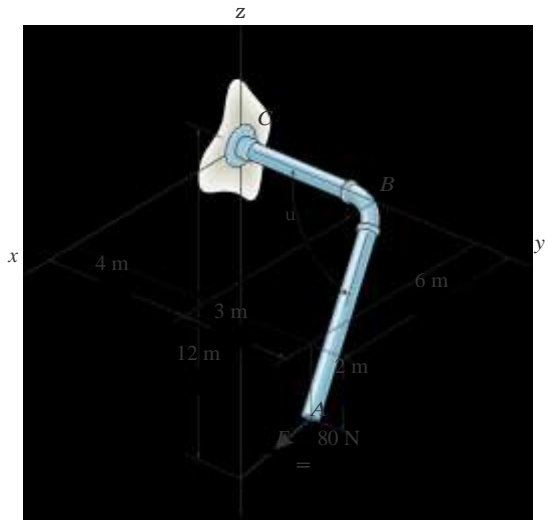

Determine the projected component of the force **F** acting along the axis *AB* of the pipe.

Solution

Given:

F 80 N

a 4 m b

3 m c

12 m d

2 m

e 6 m

Find the force and the unit vector

$$\mathbf{r_A} \quad \begin{matrix} e \\ a \quad b \\ d \quad c \end{matrix} \qquad \mathbf{r_A} \quad \begin{matrix} 6 \\ 7 \quad \text{m} \\ 10 \end{matrix} \qquad \mathbf{F_v} \quad F \frac{\mathbf{r_A}}{|\mathbf{r_A}|} \qquad \mathbf{F_v} \quad \begin{matrix} 35.3 \\ 41.2 \quad \text{N} \\ 58.8 \end{matrix}$$

$$\mathbf{r_{AB}} \quad \begin{matrix} e \\ b \\ d \end{matrix} \qquad \mathbf{r_{AB}} \quad \begin{matrix} 6 \\ 3 \quad \text{m} \\ 2 \end{matrix} \qquad \mathbf{u_{AB}} \quad \frac{\mathbf{r_{AB}}}{|\mathbf{r_{AB}}|} \qquad \mathbf{u_{AB}} \quad \begin{matrix} 0.9 \\ 0.4 \\ 0.3 \end{matrix}$$

Now find the projection using the Dot product.

F_{AB} $\mathbf{F_v}\ \mathbf{u_{AB}}$ F_{AB} 31.1 N **Ans.**

© Pearson Education Limited 2017. All rights reserved. This material is protected under all copyright laws as they currently exist.
No portion of this material may be reproduced, in any form or by any means, without permission in writing from the publisher.

Ans:
F_{AB} 31.1 N

© Pearson Education Limited 2017. All rights reserved. This material is protected under all copyright laws as they currently exist.
No portion of this material may be reproduced, in any form or by any means, without permission in writing from the publisher.

2–133.

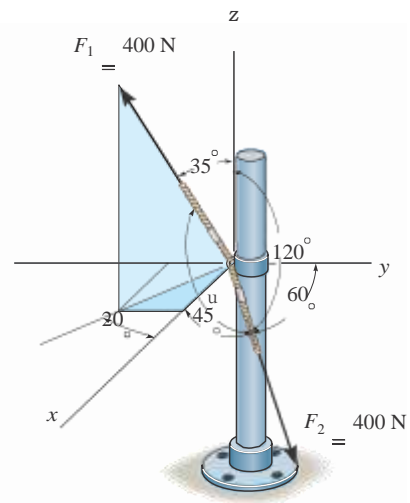

The cables each exert a force of 400 N on the post. Determine the magnitude of the projected component of $\mathbf{F}_1$ along the line of action of $\mathbf{F}_2$.

SOLUTION

Force Vector:

$$\mathbf{u}_{F_1} = \sin 35° \cos 20° \mathbf{i} - \sin 35° \sin 20° \mathbf{j} + \cos 35° \mathbf{k}$$

$$= 0.5390\mathbf{i} - 0.1962\mathbf{j} + 0.8192\mathbf{k}$$

$$\mathbf{F}_1 = F_1 \mathbf{u}_{F_1} = 400(0.5390\mathbf{i} - 0.1962\mathbf{j} + 0.8192\mathbf{k}) \text{ N}$$

$$= \{215.59\mathbf{i} - 78.47\mathbf{j} + 327.66\mathbf{k}\} \text{ N}$$

Unit Vector: The unit vector along the line of action of $\mathbf{F}_2$ is

$$\mathbf{u}_{F_2} = \cos 45°\mathbf{i} + \cos 60°\mathbf{j} + \cos 120°\mathbf{k}$$

$$= 0.7071\mathbf{i} + 0.5\mathbf{j} - 0.5\mathbf{k}$$

Projected Component of $\mathbf{F}_1$ ***Along Line of Action of*** $\mathbf{F}_2$:

$$(F_1)_{F_2} = \mathbf{F}_1 \cdot \mathbf{u}_{F_2} = (215.59\mathbf{i} - 78.47\mathbf{j} + 327.66\mathbf{k}) \cdot (0.7071\mathbf{i} + 0.5\mathbf{j} - 0.5\mathbf{k})$$

$$= (215.59)(0.7071) + (-78.47)(0.5) + (327.66)(-0.5)$$

$$= -50.6 \text{ N}$$

Negative sign indicates that the force component $(\mathbf{F}_1)F_2$ acts in the opposite sense of direction to that of $\mathbf{u}_{F2}$.
thus the magnitude is $(F_1)_{F_2} = 50.6$ N **Ans.**

Ans:
$(F_1)_{F_2} = 50.6$ N

© Pearson Education Limited 2017. All rights reserved. This material is protected under all copyright laws as they currently exist.
No portion of this material may be reproduced, in any form or by any means, without permission in writing from the publisher.

2–134.

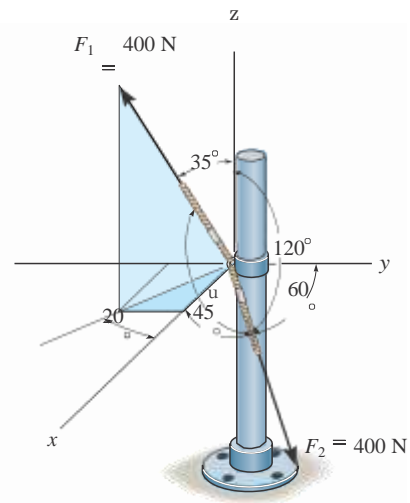

Determine the angle u between the two cables attached to the post.

SOLUTION

Unit Vector:

$$\mathbf{u}_{F_1} = \sin 35° \cos 20°\mathbf{i} - \sin 35° \sin 20°\mathbf{j} + \cos 35°\mathbf{k}$$

$$= 0.5390\mathbf{i} - 0.1962\mathbf{j} + 0.8192\mathbf{k}$$

$$\mathbf{u}_{F_2} = \cos 45°\mathbf{i} + \cos 60°\mathbf{j} + \cos 120°\mathbf{k}$$

$$= 0.7071\mathbf{i} + 0.5\mathbf{j} - 0.5\mathbf{k}$$

The Angle Between Two Vectors u: The dot product of two unit vectors must be determined first.

$$\mathbf{u}_{F_1} \cdot \mathbf{u}_{F_2} = (0.5390\mathbf{i} - 0.1962\mathbf{j} + 0.8192\mathbf{k}) \cdot (0.7071\mathbf{i} + 0.5\mathbf{j} - 0.5\mathbf{k})$$

$$= 0.5390(0.7071) + (-0.1962)(0.5) + 0.8192(-0.5)$$

$$= -0.1265$$

Then,

$$u = \cos^{-1}(\mathbf{u}_{F_1} \cdot \mathbf{u}_{F_2}) = \cos^{-1}(-0.1265) = 97.3° \qquad \textbf{Ans.}$$

Ans:
u = 97.3

© Pearson Education Limited 2017. All rights reserved. This material is protected under all copyright laws as they currently exist.
No portion of this material may be reproduced, in any form or by any means, without permission in writing from the publisher.

2–135.

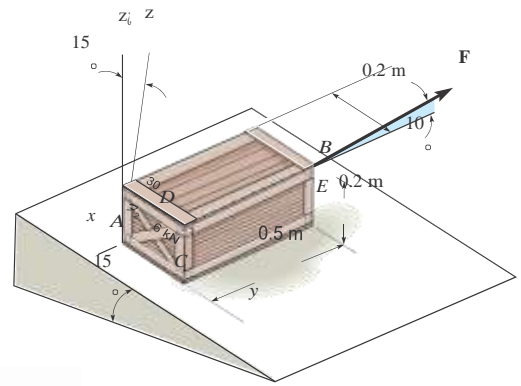

If the force $F = 100$ N lies in the plane $DBEC$, which is parallel to the x–z plane, and makes an angle of 10 with the extended line DB as shown, determine the angle that **F** makes with the diagonal AB of the crate.

Solution

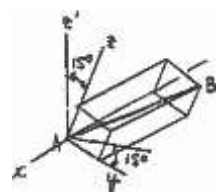

Use the x, y, z axes.

$$\mathbf{u}_{AB} = \left(\frac{-0.5\mathbf{i} + 0.2\mathbf{j} + 0.2\mathbf{k}}{0.57446}\right)$$

$$= -0.8704\mathbf{i} + 0.3482\mathbf{j} + 0.3482\mathbf{k}$$

$$\mathbf{F} = -100\cos 10\ \mathbf{i} + 100\sin 10\ \mathbf{k}$$

$$u = \cos^{-1}\left(\frac{\mathbf{F}\cdot\mathbf{u}_{AB}}{F\,u_{AB}}\right)$$

$$= \cos^{-1}\left(\frac{-100(\cos 10)(-0.8704) + 0 + 100\sin 10\ (0.3482)}{100(1)}\right)$$

$$= \cos^{-1}(0.9176) = 23.4$$ **Ans.**

Ans:
u = 23.4

© Pearson Education Limited 2017. All rights reserved. This material is protected under all copyright laws as they currently exist.
No portion of this material may be reproduced, in any form or by any means, without permission in writing from the publisher.

***2–136.**

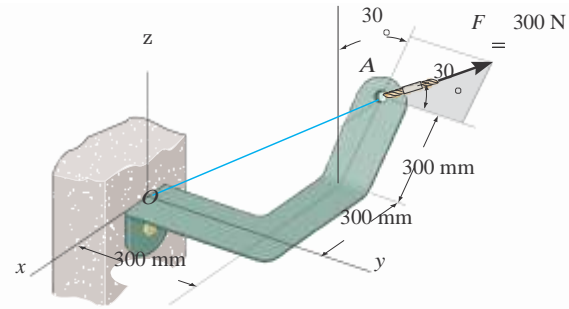

Determine the magnitudes of the projected components of the force F = 300 N acting along the x and y axes.

SOLUTION

Force Vector: The force vector **F** must be determined first. From Fig. *a*,

$$\mathbf{F} = -300 \sin 30° \sin 30° \mathbf{i} + 300 \cos 30° \mathbf{j} + 300 \sin 30° \cos 30° \mathbf{k}$$

$$= [-75\mathbf{i} + 259.81\mathbf{j} + 129.90\mathbf{k}] \text{ N}$$

Vector Dot Product: The magnitudes of the projected component of **F** along the x and y axes are

$$F_x = \mathbf{F} \cdot \mathbf{i} = (-75\mathbf{i} + 259.81\mathbf{j} + 129.90\mathbf{k}) \cdot \mathbf{i}$$

$$= -75(1) + 259.81(0) + 129.90(0)$$

$$= -75 \text{ N}$$

$$F_y = \mathbf{F} \cdot \mathbf{j} = (-75\mathbf{i} + 259.81\mathbf{j} + 129.90\mathbf{k}) \cdot \mathbf{j}$$

$$= -75(0) + 259.81(1) + 129.90(0)$$

$$= 260 \text{ N}$$

The negative sign indicates that $\mathbf{F}_x$ is directed towards the negative x axis. Thus

$$F_x = 75 \text{ N}, \qquad F_y = 260 \text{ N} \qquad \textbf{Ans.}$$

Ans:
$F_x = 75$ N
$F_y = 260$ N

© Pearson Education Limited 2017. All rights reserved. This material is protected under all copyright laws as they currently exist.
No portion of this material may be reproduced, in any form or by any means, without permission in writing from the publisher.

2–137.

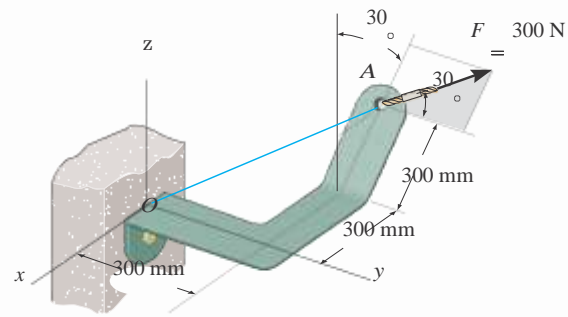

Determine the magnitude of the projected component of the force F = 300 N acting along line *OA*.

SOLUTION

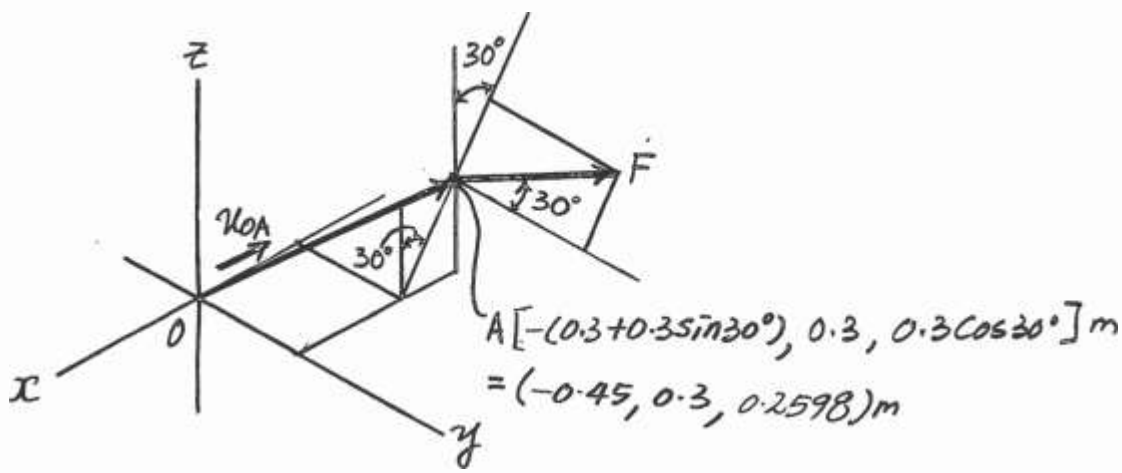

Force and Unit Vector: The force vector **F** and unit vector $\mathbf{u}_{OA}$ must be determined first. From Fig. a

$$\mathbf{F} = (-300 \sin 30° \sin 30°\mathbf{i} + 300 \cos 30°\mathbf{j} + 300 \sin 30° \cos 30°\mathbf{k})$$

$$= \{-75\mathbf{i} + 259.81\mathbf{j} + 129.90\mathbf{k}\}\ \text{N}$$

$$\mathbf{u}_{OA} = \frac{\mathbf{r}_{OA}}{r_{OA}} = \frac{(-0.45 - 0)\mathbf{i} + (0.3 - 0)\mathbf{j} + (0.2598 - 0)\mathbf{k}}{\sqrt{(-0.45 - 0)^2 + (0.3 - 0)^2 + (0.2598 - 0)^2}} = -0.75\mathbf{i} + 0.5\mathbf{j} + 0.4330\mathbf{k}$$

Vector Dot Product: The magnitude of the projected component of **F** along line *OA* is

$$F_{OA} = \mathbf{F} \cdot \mathbf{u}_{OA} = (-75\mathbf{i} + 259.81\mathbf{j} + 129.90\mathbf{k}) \cdot (-0.75\mathbf{i} + 0.5\mathbf{j} + 0.4330\mathbf{k})$$

$$= (-75)(-0.75) + 259.81(0.5) + 129.90(0.4330)$$

$$= 242\ \text{N} \qquad \textbf{Ans.}$$

Ans:
$F_{OA} = 242$ N

© Pearson Education Limited 2017. All rights reserved. This material is protected under all copyright laws as they currently exist.
No portion of this material may be reproduced, in any form or by any means, without permission in writing from the publisher.

2–

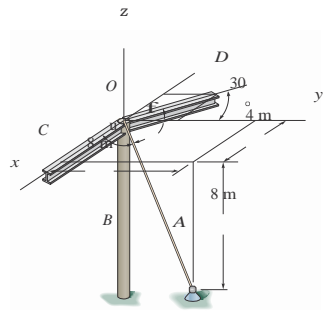

138. Cable *OA* is used to support column *OB*. Determine the angle u it makes with beam *OC*.

Solution

Unit Vector:

$$\mathbf{u}_{OC} = 1\mathbf{i}$$

$$\mathbf{u}_{OA} = \frac{(4-0)\mathbf{i} + (8-0)\mathbf{j} + (-8-\mathbf{O})\mathbf{k}}{\sqrt{(4-0)^2 + (8-0)^2 + (-8-\mathbf{O})^2}}$$

$$= \frac{1}{3}\mathbf{i} + \frac{2}{3}\mathbf{j} - \frac{2}{3}\mathbf{k}$$

The Angles Between Two Vectors U:

$$\mathbf{u}_{OC} \cdot \mathbf{u}_{OA} = (1\mathbf{i}) \cdot \left(\frac{1}{3}\mathbf{i} + \frac{2}{3}\mathbf{j} - \frac{2}{3}\mathbf{k}\right) = 1\left(\frac{1}{3}\right) + 0\left(\frac{2}{3}\right) + (0)\left(-\frac{2}{3}\right) = \frac{1}{3}$$

Then,

$$U = \cos^{-1}(\mathbf{u}_{OC} \cdot \mathbf{u}_{OA}) = \cos^{-1}\frac{1}{3} = 70.5 \qquad \textbf{Ans.}$$

Ans:
u = 70.5

© Pearson Education Limited 2017. All rights reserved. This material is protected under all copyright laws as they currently exist.
No portion of this material may be reproduced, in any form or by any means, without permission in writing from the publisher.

2–

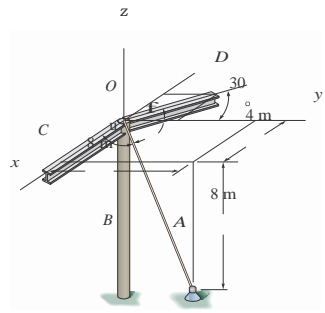

139. Cable OA is used to support column OB. Determine the angle θ it makes with beam OD.

Solution

Unit Vector:

$$\mathbf{u}_{OD} = -\sin 30\,\mathbf{i} + \cos 30\,\mathbf{j} = -0.5\mathbf{i} + 0.8660\mathbf{j}$$

$$\mathbf{u}_{OA} = \frac{(4-0)\mathbf{i} + (8-0)\mathbf{j} + (-8-0)\mathbf{k}}{\sqrt{(4-0)^2 + (8-0)^2 + (-8-0)^2}}$$

$$= \frac{1}{3}\mathbf{i} + \frac{2}{3}\mathbf{j} - \frac{2}{3}\mathbf{k}$$

The Angles Between Two Vectors. θ:

$$\mathbf{u}_{OD} \cdot \mathbf{u}_{OA} = (-0.5\mathbf{i} + 0.8660\mathbf{j}) \cdot \left(\frac{1}{3}\mathbf{i} + \frac{2}{3}\mathbf{j} - \frac{2}{3}\mathbf{k}\right)$$

$$= (-0.5)\left(\frac{1}{3}\right) + (0.8660)\left(\frac{2}{3}\right) + 0\left(-\frac{2}{3}\right)$$

$$= 0.4107$$

Then,

$$\theta = \cos^{-1}(\mathbf{u}_{OD} \cdot \mathbf{u}_{OA}) = \cos^{-1} 0.4107 = 65.8 \qquad \textbf{Ans.}$$

Ans:
$\theta = 65.8$