Test Bank for Managerial Economics and Business Strategy 9th Edition Baye 1259290611 9781259290619
Full link download:
Test Bank:
https://testbankpack.com/p/test-bank-for-economics-and-business-strategy-9th-edition-baye-1259290611-9781259290619/
Solution Manual:
https://testbankpack.com/p/solution-manual-for-managerial-economics-and-business-strategy-9th-edition-baye-1259290611-9781259290619/

Chapter 02
Market Forces: Demand and Supply

Multiple Choice Questions

1. In a competitive market, the market demand is $Q^d = 60 - 6P$ and the market supply is $Q^s = 4P$. A price ceiling of $3 will result in a:
A. shortage of 30 units.
B. shortage of 15 units.
C. surplus of 30 units.
D. surplus of 12 units.

Answer: A
Learning Objective: 02-04
Topic: Price Restrictions and Market Equilibrium
Blooms: Apply
AACSB: Analytical Thinking
Difficulty: 02 Medium

2. In a competitive market, the market demand is $Q^d = 60 - 6P$ and the market supply is $Q^s = 4P$. The full economic price under a price ceiling of $3 is:
A. 6.
B. 7.
C. 8.
D. 9.

Answer: C
Learning Objective: 02-04
Topic: Price Restrictions and Market Equilibrium
Blooms: Apply
AACSB: Analytical Thinking
Difficulty: 03 Hard

3. The buyer side of the market is known as the:
A. income side.

B. demand side.
C. supply side.
D. seller side.

Answer: B
Learning Objective: 02-01
Topic: Demand
Blooms: Remember
AACSB: Knowledge Application
Difficulty: 01 Easy

© 2017 by McGraw-Hill Education. This is proprietary material solely for authorized instructor use. Not authorized for sale or distribution in any manner. This document may not be copied, scanned, duplicated, forwarded, distributed, or posted on a website, in whole or part.

4. The law of demand states that, holding all else constant:
A. as price falls, demand will fall also.
B. as price rises, demand will also rise.
C. price has no effect on quantity demanded.
D. as price falls, quantity demanded rises.

Answer: D
Learning Objective: 02-01
Topic: Demand
Blooms: Remember
AACSB: Knowledge Application
Difficulty: 01 Easy

5. Which of the following would NOT shift the demand for good A?
A. Drop in price of good A
B. Drop in price of good B
C. Consumer income
D. Change in the level of advertising of good A

Answer: A
Learning Objective: 02-01
Topic: Demand
Blooms: Understand
AACSB: Knowledge Application
Difficulty: 02 Medium

6. Changes in the price of good A lead to a change in:
A. demand for good A.
B. demand for good B.
C. the quantity demanded for good A.
D. the quantity demanded for good B.

Answer: C
Learning Objective: 02-01
Topic: Demand
Blooms: Understand
AACSB: Knowledge Application
Difficulty: 02 Medium

7. A change in income will NOT lead to:
A. a movement along the demand curve.
B. a leftward shift of the demand curve.
C. a rightward shift of the demand curve.
D. All of the statements associated with the question are correct.

Answer: A
Learning Objective: 02-01
Topic: Demand
Blooms: Understand

© 2017 by McGraw-Hill Education. This is proprietary material solely for authorized instructor use. Not authorized for sale or distribution in any manner. This document may not be copied, scanned, duplicated, forwarded, distributed, or posted on a website, in whole or part.

AACSB: Knowledge Application
Difficulty: 02 Medium

8. If good A is an inferior good, an increase in income leads to:
A. a decrease in the demand for good B.
B. a decrease in the demand for good A.
C. an increase in the demand for good A.
D. no change in the quantity demanded for good A.

Answer: B
Learning Objective: 02-01
Topic: Demand
Blooms: Remember
AACSB: Knowledge Application
Difficulty: 01 Easy

9. Which of the following is probably NOT a normal good?
A. Designer dresses
B. Lobster
C. Macaroni and cheese
D. Expensive automobiles

Answer: C
Learning Objective: 02-01
Topic: Demand
Blooms: Understand
AACSB: Knowledge Application
Difficulty: 02 Medium

10. An increase in the price of steak will probably lead to:
A. an increase in demand for chicken.
B. an increase in demand for steak.
C. no change in the demand for steak or chicken.
D. an increase in the supply for chicken.

Answer: A
Learning Objective: 02-01
Topic: Demand
Blooms: Understand
AACSB: Knowledge Application
Difficulty: 02 Medium

© 2017 by McGraw-Hill Education. This is proprietary material solely for authorized instructor use. Not authorized for sale or distribution in any manner. This document may not be copied, scanned, duplicated, forwarded, distributed, or posted on a website, in whole or part.

11. Which of the following pairs of goods are probably complements?
A. Televisions and roller skates
B. Frozen yogurt and ice
cream C. Steak and chicken
D. Hamburgers and ketchup

Answer: D
Learning Objective: 02-01
Topic: Demand
Blooms: Understand
AACSB: Knowledge Application
Difficulty: 02 Medium

12. If A and B are complements, an increase in the price of good A would:
A. have no effect on the quantity demanded of B.
B. lead to an increase in demand for B.
C. lead to a decrease in demand for B.
D. None of the statements associated with this question are correct.

Answer: C
Learning Objective: 02-01
Topic: Demand
Blooms: Remember
AACSB: Knowledge Application
Difficulty: 01 Easy

13. Graphically, a decrease in advertising will cause the demand curve to:
A. become steeper.
B. shift rightward.
C. become flatter.
D. shift leftward.

Answer: D
Learning Objective: 02-01
Topic: Demand
Blooms: Understand
AACSB: Knowledge Application
Difficulty: 02 Medium

14. Persuasive advertising influences demand by:
A. providing information about the availability of a product.
B. offering reduced prices for the product.
C. altering the underlying tastes of consumers.
D. None of the statements are correct.

Answer: C
Learning Objective: 02-01
Topic: Demand

© 2017 by McGraw-Hill Education. This is proprietary material solely for authorized instructor use. Not authorized for sale or distribution in any manner. This document may not be copied, scanned, duplicated, forwarded, distributed, or posted on a website, in whole or part.

Blooms: Understand
AACSB: Knowledge Application
Difficulty: 02 Medium

15. Which of the following can explain an increase in the demand for housing in retirement communities?
A. A drop in real estate prices
B. An increase in the population of the elderly
C. A drop in the average age of retirees
D. Mandatory government legislation

Answer: B
Learning Objective: 02-01
Topic: Demand
Blooms: Understand
AACSB: Knowledge Application
Difficulty: 02 Medium

16. The demand function recognizes that the quantity of a good consumed depends on:
A. the prices of other goods only.
B. price and supply shifters.
C. demand shifters and price.
D. demand shifters only.

Answer: C
Learning Objective: 02-01
Topic: Demand
Blooms: Remember
AACSB: Knowledge Application
Difficulty: 01 Easy

17. Suppose the demand for good X is given by $Q^d_x = 10 + a_xP_x + a_yP_y + a_MM$. From the law of demand we know that a_x will be:
A. less than zero. B.
greater than zero. C.
zero.
D. None of the statements associated with this question are correct.

Answer: A
Learning Objective: 02-01
Topic: Demand
Blooms: Understand
AACSB: Knowledge Application
Difficulty: 02 Medium

© 2017 by McGraw-Hill Education. This is proprietary material solely for authorized instructor use. Not authorized for sale or distribution in any manner. This document may not be copied, scanned, duplicated, forwarded, distributed, or posted on a website, in whole or part.

18. Suppose the demand for good X is given by $Q^d_x = 10 + a_xP_x + a_yP_y + a_MM$. If a_y is positive, then:
A. goods y and x are complements.
B. goods y and x are inferior goods.
C. goods y and x are normal goods.
D. goods y and x are substitutes.

Answer: D
Learning Objective: 02-01
Topic: Demand
Blooms: Understand
AACSB: Knowledge Application
Difficulty: 02 Medium

19. Suppose the demand for good X is given by $Q^d_x = 10 + a_xP_x + a_yP_y + a_MM$. If a_M is negative, then good y is:
A. a normal good.
B. an inferior good.
C. a complement.
D. a substitute.

Answer: B
Learning Objective: 02-01
Topic: Demand
Blooms: Understand
AACSB: Knowledge Application
Difficulty: 02 Medium

20. Suppose the demand for good X is given by $Q^d_x = 10 - 2P_x + P_y + M$. The price of good X is \$1, the price of good Y is \$10, and income is \$100. Given these prices and income, how much of good X will be purchased?
A. 115
B. 515
C. 1,000
D. None of the statements associated with this question are correct.

Answer: D
Learning Objective: 02-01
Topic: Demand
Blooms: Apply
AACSB: Analytical Thinking
Difficulty: 02 Medium

© 2017 by McGraw-Hill Education. This is proprietary material solely for authorized instructor use. Not authorized for sale or distribution in any manner. This document may not be copied, scanned, duplicated, forwarded, distributed, or posted on a website, in whole or part.

21. Other things held constant, the greater the price of a good:
A. the lower the demand.
B. the higher the demand.
C. the greater the consumer surplus.
D. the lower the consumer surplus.

Answer: D
Learning Objective: 02-02
Topic: Demand
Blooms: Understand
AACSB: Knowledge Application
Difficulty: 02 Medium

22. The curve which summarizes the total quantity producers are willing and able to produce at differing prices is the:
A. market demand curve. B.
consumer surplus curve. C.
average cost curve.
D. market supply curve.

Answer: D
Learning Objective: 02-01
Topic: Supply
Blooms: Remember
AACSB: Knowledge Application
Difficulty: 01 Easy

23. The law of supply states that, holding all else constant, as the price of a good falls:
A. quantity demanded rises.
B. quantity supplied falls. C.
quantity supplied rises. D.
quantity demanded falls.

Answer: B
Learning Objective: 02-01
Topic: Supply
Blooms: Remember
AACSB: Knowledge Application
Difficulty: 01 Easy

24. The economic principle that producers are willing to produce more output when price is high is depicted by the:
A. upward slope of the supply curve.
B. extreme steepness of the supply curve.
C. downward slope of the supply curve.
D. interaction of the supply and demand curves.

Answer: A
Learning Objective: 02-01

© 2017 by McGraw-Hill Education. This is proprietary material solely for authorized instructor use. Not authorized for sale or distribution in any manner. This document may not be copied, scanned, duplicated, forwarded, distributed, or posted on a website, in whole or part.

Topic: Supply
Blooms: Understand
AACSB: Knowledge Application
Difficulty: 02 Medium

25. For a steel factory, a decrease in the cost of electricity to the plant will cause the supply curve to:
A. become flatter.
B. shift to the left.
C. shift to the right.
D. become parallel to the price axis.

Answer: C
Learning Objective: 02-01
Topic: Supply
Blooms: Understand
AACSB: Knowledge Application
Difficulty: 02 Medium

26. Changes in the price of a good lead to:
A. changes in the quantity supplied of the good.
B. changes in supply.
C. changes in demand.
D. no effects in quantity supplied or demanded.

Answer: A
Learning Objective: 02-01
Topic: Supply
Blooms: Remember
AACSB: Knowledge Application
Difficulty: 01 Easy

27. Technological advances will cause the supply curve to:
A. shift to the left.
B. shift to the right.
C. become flatter.
D. become steeper.

Answer: B
Learning Objective: 02-01
Topic: Supply
Blooms: Remember
AACSB: Knowledge Application
Difficulty: 01 Easy

© 2017 by McGraw-Hill Education. This is proprietary material solely for authorized instructor use. Not authorized for sale or distribution in any manner. This document may not be copied, scanned, duplicated, forwarded, distributed, or posted on a website, in whole or part.

28. An ad valorem tax causes the supply curve to:
A. shift to the right.
B. become flatter.
C. become steeper.
D. shift to the left.

Answer: C
Learning Objective: 02-04
Topic: Supply
Blooms: Remember
AACSB: Knowledge Application
Difficulty: 02 Medium

29. Suppose the supply of good X is given by $Q^s_x = 10 + 2P_x$. How many units of good X are produced if the price of good X is 20?
A. 10
B. 20
C. 30
D. None of the statements associated with this question are correct.

Answer: D
Learning Objective: 02-01
Topic: Supply
Blooms: Apply
AACSB: Analytical Thinking
Difficulty: 01 Easy

30. If a shortage exists in a market, the natural tendency is
for: A. demand to increase.
B. price to increase.
C. quantity supplied to decrease.
D. no change to occur in the market.

Answer: B
Learning Objective: 02-03
Topic: Market equilibrium
Blooms: Understand
AACSB: Knowledge Application
Difficulty: 02 Medium

31. Suppose market demand and supply are given by $Q^d = 100 - 2P$ and $Q^s = 5 + 3P$. The equilibrium price is:
A. $15.
B. $19.
C. $17.
D. $20.

Answer: B

© 2017 by McGraw-Hill Education. This is proprietary material solely for authorized instructor use. Not authorized for sale or distribution in any manner. This document may not be copied, scanned, duplicated, forwarded, distributed, or posted on a website, in whole or part.

Learning Objective: 02-03
Topic: Market equilibrium
Blooms: Apply
AACSB: Analytical Thinking
Difficulty: 02 Medium

32. Suppose market demand and supply are given by $Q^d = 100 - 2P$ and $Q^s = 5 + 3P$. The equilibrium quantity is:
A. 92.
B. 81.
C. 45.
D. 62.

Answer: D
Learning Objective: 02-03
Topic: Market equilibrium
Blooms: Apply
AACSB: Analytical Thinking
Difficulty: 02 Medium

33. The maximum legal price that can be charged in a market is:
A. a price floor.
B. an ad valorem tax.
C. the market equilibrium price.
D. a price ceiling.

Answer: D
Learning Objective: 02-04
Topic: Price restrictions and market equilibrium
Blooms: Remember
AACSB: Knowledge Application
Difficulty: 01 Easy

34. Suppose market demand and supply are given by $Q^d = 100 - 2P$ and $Q^s = 5 + 3P$. If a price ceiling of $15 is imposed:
A. there will be a surplus of 40 units.
B. there will be neither a surplus nor a shortage.
C. there will be a shortage of 40 units.
D. there will be a shortage of 20 units.

Answer: D
Learning Objective: 02-04
Topic: Price restrictions and market equilibrium
Blooms: Apply
AACSB: Analytical Thinking
Difficulty: 02 Medium

© 2017 by McGraw-Hill Education. This is proprietary material solely for authorized instructor use. Not authorized for sale or distribution in any manner. This document may not be copied, scanned, duplicated, forwarded, distributed, or posted on a website, in whole or part.

35. Suppose market demand and supply are given by $Q^d = 100 - 2P$ and $Q^s = 5 + 3P$. If a price ceiling of $15 is imposed, what will be the resulting full economic price?
A. $19
B. $21
C. $6
D. $25

Answer: D
Learning Objective: 02-04
Topic: Price restrictions and market equilibrium
Blooms: Apply
AACSB: Analytical Thinking
Difficulty: 02 Medium

36. The minimum legal price that can be charged in a market is:
A. a price floor.
B. a price ceiling.
C. non-pecuniary price.
D. full economic price.

Answer: A
Learning Objective: 02-04
Topic: Price restrictions and market equilibrium
Blooms: Remember
AACSB: Knowledge Application
Difficulty: 01 Easy

37. Suppose market demand and supply are given by $Q^d = 100 - 2P$ and $Q^s = 5 + 3P$. If a price floor of $30 is set, what will be size of the resulting surplus?
A. 0
B. 45
C. 30
D. 55

Answer: D
Learning Objective: 02-04
Topic: Price restrictions and market equilibrium
Blooms: Apply
AACSB: Analytical Thinking
Difficulty: 02 Medium

© 2017 by McGraw-Hill Education. This is proprietary material solely for authorized instructor use. Not authorized for sale or distribution in any manner. This document may not be copied, scanned, duplicated, forwarded, distributed, or posted on a website, in whole or part.

38. Suppose market demand and supply are given by $Q^d = 100 - 2P$ and $Q^s = 5 + 3P$. If the government sets a price floor of $30 and agrees to purchase all surplus at $30 per unit, the total cost to the government will be:
A. $1,650.
B. $1,375.
C. $900.
D. $1,125.

Answer: A
Learning Objective: 02-04
Topic: Price restrictions and market equilibrium
Blooms: Apply
AACSB: Analytical Thinking
Difficulty: 02 Medium

39. If steak is a normal good, what do you suppose would happen to price and quantity during an economic recession?
A. Price would increase and quantity decrease.
B. Price and quantity would both increase.
C. Price and quantity would both decrease.
D. Price would decrease and quantity increase.

Answer: C
Learning Objective: 02-03
Topic: Comparative statics
Blooms: Understand
AACSB: Knowledge Application
Difficulty: 02 Medium

40. Suppose you produce wooden desks, and government legislation protecting the spotted owl has made it more expensive for you to purchase wood. What do you expect to happen to the equilibrium price and quantity of wooden desks?
A. Price and quantity will increase.
B. Price will increase but quantity will decrease.
C. Price and quantity will decrease.
D. Price will decrease but quantity will increase.

Answer: B
Learning Objective: 02-03
Topic: Comparative statics
Blooms: Analyze
AACSB: Analytical Thinking
Difficulty: 02 Medium

© 2017 by McGraw-Hill Education. This is proprietary material solely for authorized instructor use. Not authorized for sale or distribution in any manner. This document may not be copied, scanned, duplicated, forwarded, distributed, or posted on a website, in whole or part.

41. Suppose that supply increases and demand decreases. What effect will this have on price and quantity?
A. Price will increase and quantity may rise or fall.
B. Price will decrease and quantity will increase.
C. Price will decrease and quantity will decrease.
D. None of the statements associated with this question are correct.

Answer: D
Learning Objective: 02-03
Topic: Comparative statics
Blooms:Apply
AACSB: Analytical Thinking
Difficulty: 03 Hard

42. Suppose both supply and demand decrease. What effect will this have on price?
A. It will fall.
B. It will rise.
C. It may rise or fall.
D. It will remain the same.

Answer: C
Learning Objective: 02-03
Topic: Comparative statics
Blooms:Apply
AACSB: Analytical Thinking
Difficulty: 03 Hard

43. The law of demand states that if the price of a good falls and all other things remain the same, the:
A. quantity demanded for the good falls.
B. quantity demanded for the good rises.
C. demand for the good rises.
D. All of the statements associated with this question are correct.

Answer: B
Learning Objective: 02-01
Topic: Demand
Blooms: Remember
AACSB: Knowledge Application
Difficulty: 01 Easy

44. Demand shifters do NOT include:
A. the price of the good.
B. the consumer's income.
C. the level of advertising.
D. the price of the other goods.

Answer: A
Learning Objective: 02-01
Topic: Demand

© 2017 by McGraw-Hill Education. This is proprietary material solely for authorized instructor use. Not authorized for sale or distribution in any manner. This document may not be copied, scanned, duplicated, forwarded, distributed, or posted on a website, in whole or part.

Blooms: Remember
AACSB: Knowledge Application
Difficulty: 01 Easy

45. Changes in the prices of other goods lead to:
A. a change in quantity demanded.
B. a change in demand.
C. no change in the demand curve.
D. a movement along the demand curve.

Answer: B
Learning Objective: 02-01
Topic: Demand
Blooms: Understand
AACSB: Knowledge Application
Difficulty: 1 Easy

46. Good X is a normal good if an increase in income leads to:
A. an increase in the supply for good X.
B. an increase in the demand for good X.
C. a decrease in the demand for good X.
D. a decrease in the supply for good X.

Answer: B
Learning Objective: 02-01
Topic: Demand
Blooms: Remember
AACSB: Knowledge Application
Difficulty: 01 Easy

47. Which of the following is LEAST likely to be a normal good?
A. Steak
B. Airline travel
C. Bologna
D. A house

Answer: C
Learning Objective: 02-01
Topic: Demand
Blooms: Understand
AACSB: Knowledge Application
Difficulty: 02 Medium

© 2017 by McGraw-Hill Education. This is proprietary material solely for authorized instructor use. Not authorized for sale or distribution in any manner. This document may not be copied, scanned, duplicated, forwarded, distributed, or posted on a website, in whole or part.

48. Suppose good X is a normal good. Then a decrease in income would lead to:
A. an outward shift of the demand curve.
B. an inward shift of the demand curve.
C. no shift of the demand curve.
D. a movement along the demand curve.

Answer: B
Learning Objective: 02-01
Topic: Demand
Blooms: Understand
AACSB: Knowledge Application
Difficulty: 02 Medium

49. An inferior good is a good:
A. that has low quality.
B. that consumers purchase less of when their incomes are higher.
C. that consumers purchase more when their incomes are higher.
D. of high quality.

Answer: B
Learning Objective: 02-01
Topic: Demand
Blooms: Remember
AACSB: Knowledge Application
Difficulty: 01 Easy

50. Suppose that good X is a substitute for good Y. Then an increase in the price of good Y leads to
A. an increase in the demand for good X.
B. a decrease in the demand for good X.
C. a decrease in the supply of good X.
D. an increase in the supply of good X.

Answer: A
Learning Objective: 02-01
Topic: Demand
Blooms: Understand
AACSB: Knowledge Application
Difficulty: 02 Medium

51. Which of the following are <u>least likely</u> to be substitutes?
A. Chicken and beef
B. Cars and trucks
C. Automobile and housing
D. Automobile and gasoline

Answer: D
Learning Objective: 02-01
Topic: Demand

© 2017 by McGraw-Hill Education. This is proprietary material solely for authorized instructor use. Not authorized for sale or distribution in any manner. This document may not be copied, scanned, duplicated, forwarded, distributed, or posted on a website, in whole or part.

Blooms: Understand
AACSB: Knowledge Application
Difficulty: 01 Easy

52. Good Y is a complement to good X if an increase in the price of good Y leads to:
A. an increase in the demand for good X.
B. an increase in the supply of good X.
C. a decrease in the demand for good X.
D. a decrease in the supply of good X.

Answer: C
Learning Objective: 02-01
Topic: Demand
Blooms: Understand
AACSB: Knowledge Application
Difficulty: 02 Medium

53. Which of the following are least likely to be complements?
A. Peanut butter and jelly
B. Bread and butter
C. Sports coats and dress slacks
D. Cars and trucks

Answer: D
Learning Objective: 02-01
Topic: Demand
Blooms: Understand
AACSB: Knowledge Application
Difficulty: 02 Medium

54. Firms advertise in order to cause the demand for their products to:
A. shift to the right.
B. shift to the left.
C. remain unchanged.
D. All of the statements associated with this question are correct.

Answer: A
Learning Objective: 02-01
Topic: Demand
Blooms: Understand
AACSB: Knowledge Application
Difficulty: 02 Medium

© 2017 by McGraw-Hill Education. This is proprietary material solely for authorized instructor use. Not authorized for sale or distribution in any manner. This document may not be copied, scanned, duplicated, forwarded, distributed, or posted on a website, in whole or part.

55. Advertising provides consumers with information about the underlying existence or quality of a product. These types of advertising messages are called:
A. persuasive advertising.
B. informative advertising.
C. green advertising.
D. influential advertising.

Answer: B
Learning Objective: 02-01
Topic: Demand
Blooms: Remember
AACSB: Knowledge Application
Difficulty: 01 Easy

56. Advertising can influence demand by altering the tastes of consumers. This type of advertising is known as:
A. persuasive advertising.
B. informative advertising.
C. strategic advertising.
D. influential advertising.

Answer: A
Learning Objective: 02-01
Topic: Demand
Blooms: Remember
AACSB: Knowledge Application
Difficulty: 01 Easy

57. Which of the following statements is INCORRECT?
A. As the population rises, the market demand curve shifts to the right.
B. As a greater fraction of the population becomes elderly, the demand for medical services will tend to increase.
C. Changes in the composition of the population affect the demand for a product.
D. None of the statements associated with this question are incorrect.

Answer: D
Learning Objective: 02-01
Topic: Demand
Blooms: Understand
AACSB: Knowledge Application
Difficulty: 02 Medium

58. If consumers expect future prices to be higher:
A. they substitute current purchases for future purchases of perishable products.
B. stockpiling will happen when products are durable.
C. the position of the demand will not change.
D. the demand for automobiles today will not change.

Answer: B

© 2017 by McGraw-Hill Education. This is proprietary material solely for authorized instructor use. Not authorized for sale or distribution in any manner. This document may not be copied, scanned, duplicated, forwarded, distributed, or posted on a website, in whole or part.

Learning Objective: 02-01
Topic: Demand
Blooms: Remember
AACSB: Knowledge Application
Difficulty: 02 Medium

59. The demand function:
A. describes how much of good X will be purchased at the alternative price of good X, given all the other variables being constant.
B. recognizes that the quantity of a good consumed depends on its price and demand shifters.
C. shows the relationship between the quantity demanded of X and variables other than its price.
D. does not include expectations.

Answer: B
Learning Objective: 02-01
Topic: Demand
Blooms: Remember
AACSB: Knowledge Application
Difficulty: 03 Hard

60. Which of the following is a linear demand function?
A. $Q_x^d = \alpha_0 + \alpha_X P_X + \alpha_Y P_Y + \alpha_M M + \alpha_H H$
B. $Q_x^d = \alpha P_X^{\alpha X} P_Y^{\alpha Y} M^{\alpha M} H^{\alpha H}$
C. $Q_x^d = \alpha_0 + \alpha_X P_X^2 + \alpha_Y P_Y^2 + \alpha_M M^2 + \alpha_M H^2$
D. $Q_x^d = \alpha + \alpha_X \log P_X + \alpha_Y \log P_Y + \alpha_M \log M + \alpha_M \log H$

Answer: A
Learning Objective: 02-01
Topic: Demand
Blooms: Remember
AACSB: Knowledge Application
Difficulty: 01 Easy

61. Good X is a normal good, and its demand is given by $Q_x^d = \alpha_0 + \alpha_X P_X + \alpha_Y P_Y + \alpha_M M + \alpha_H H$. Then we know that:
A. $\alpha_H > 0$.
B. $\alpha_X > 0$.
C. $\alpha_Y > 0$.
D. $\alpha_M > 0$.

Answer: D
Learning Objective: 02-01
Topic: Demand
Blooms: Understand
AACSB: Knowledge Application
Difficulty: 02 Medium

© 2017 by McGraw-Hill Education. This is proprietary material solely for authorized instructor use. Not authorized for sale or distribution in any manner. This document may not be copied, scanned, duplicated, forwarded, distributed, or posted on a website, in whole or part.

62. Suppose X and Y are complements and demand for X is $Q_x^d = \alpha_0 + \alpha_X P_X + \alpha_Y P_Y + \alpha_M M + \alpha_H H$. Then we know:
A. $\alpha_H > 0$.
B. $\alpha_X > 0$.
C. $\alpha_Y < 0$.
D. $\alpha_M < 0$.

Answer: C
Learning Objective: 02-01
Topic: Demand
Blooms: Understand
AACSB: Knowledge Application
Difficulty: 02 Medium

63. Suppose the demand for X is given by $Q_x^d = 100 - 2P_X + 4P_Y + 10M + 2A$, where P_X represents the price of good X, P_Y is the price of good Y, M is income and A is the amount of advertising on good X. Based on this information, we know that good Y is
A. a substitute for good X.
B. a complement for good X.
C. an inferior good.
D. a normal good.

Answer: A
Learning Objective: 02-01
Topic: Demand
Blooms: Understand
AACSB: Knowledge Application
Difficulty: 02 Medium

64. Suppose the demand for X is given by $Q_x^d = 100 - 2P_X + 4P_Y + 10M + 2A$, where P_X represents the price of good X, P_Y is the price of good Y, M is income, and A is the amount of advertising on good X. Based on this information, we know that good X is a:
A. substitute for good Y and a normal good.
B. complement for good Y and an inferior good.
C. complement for good Y and a normal good.
D. substitute for good Y and an inferior good.

Answer: A
Learning Objective: 02-01
Topic: Demand
Blooms: Understand
AACSB: Knowledge Application
Difficulty: 02 Medium

© 2017 by McGraw-Hill Education. This is proprietary material solely for authorized instructor use. Not authorized for sale or distribution in any manner. This document may not be copied, scanned, duplicated, forwarded, distributed, or posted on a website, in whole or part.

65. Suppose the demand for X is given by $Q_x^d = 100 - 2P_X + 4P_Y + 10M + 2A$, where P_X represents the price of good X, P_Y is the price of good Y, M is income, and A is the amount of advertising on good X. If advertising on good X increases by $10,000, then the demand for X will:
A. decrease by $20,000.
B. decrease by $100,000.
C. increase by $100,000.
D. increase by $20,000.

Answer: D
Learning Objective: 02-01
Topic: Demand
Blooms: Apply
AACSB: Analytical Thinking
Difficulty: 02 Medium

66. Suppose the demand for X is given by $Q_x^d = 100 - 2P_X + 4P_Y + 10M + 2A$, where P_X represents the price of good X, P_Y is the price of good Y, M is income, and A is the amount of advertising on good X. Good X is:
A. an inferior good.
B. a normal good.
C. a Giffen good. D.
a complement.

Answer: B
Learning Objective: 02-01
Topic: Demand
Blooms: Understand
AACSB: Knowledge Application
Difficulty: 02 Medium

67. Consumer surplus is:
A. the value consumers get from a supplier.
B. the value consumers do not pay because of a discount by a supplier.
C. the value consumers get from a good but do not pay for.
D. equal to the amount consumers pay for a good.

Answer: C
Learning Objective: 02-02
Topic: Demand
Blooms: Remember
AACSB: Knowledge Application
Difficulty: 01 Easy

© 2017 by McGraw-Hill Education. This is proprietary material solely for authorized instructor use. Not authorized for sale or distribution in any manner. This document may not be copied, scanned, duplicated, forwarded, distributed, or posted on a website, in whole or part.

68. If the price of good X becomes lower, then the level of consumer surplus becomes
A. lower.
B. higher.
C. unchanged.
D. lower in the short run but higher in the long run.

Answer: B
Learning Objective: 02-02
Topic: Demand
Blooms: Understand
AACSB: Knowledge Application
Difficulty: 01 Easy

69. The market supply curve indicates the total quantity all producers in a competitive market would produce at each price:
A. holding only input price fixed.
B. allowing input price to vary.
C. holding all supply shifters fixed. D.
allowing all supply shifters to vary.

Answer: C
Learning Objective: 02-01
Topic: Supply
Blooms: Understand
AACSB: Knowledge Application
Difficulty: 01 Easy

70. Which of the following is NOT a supply shifter?
A. Level of technology
B. Prices of inputs
C. Average income level
D. Weather

Answer: C
Learning Objective: 02-01
Topic: Supply
Blooms: Understand
AACSB: Knowledge Application
Difficulty: 02 Medium

71. If the price of an input rises, producers will be willing to produce:
A. more output at each given price.
B. less output at each given price.
C. the same output at each given price.
D. None of the statements associated with this question are correct.

Answer: B
Learning Objective: 02-01
Topic: Supply

© 2017 by McGraw-Hill Education. This is proprietary material solely for authorized instructor use. Not authorized for sale or distribution in any manner. This document may not be copied, scanned, duplicated, forwarded, distributed, or posted on a website, in whole or part.

Blooms: Understand
AACSB: Knowledge Application
Difficulty: 02 Medium

72. As additional firms enter an industry, the market supply curve:
A. shifts to the right.
B. shifts to the left.
C. remains the same.
D. None of the statements associated with this question are correct.

Answer: A
Learning Objective: 02-01
Topic: Supply
Blooms: Remember
AACSB: Knowledge Application
Difficulty: 01 Easy

73. An excise tax shifts the supply curve:
A. down by the amount of the tax.
B. up by the amount of the tax.
C. by rotating it counterclockwise.
D. by rotating it clockwise.

Answer: B
Learning Objective: 02-04
Topic: Supply
Blooms: Remember
AACSB: Knowledge Application
Difficulty: 02 Medium

74. An ad valorem tax shifts the supply curve:
A. down by the amount of the tax.
B. up by the amount of the tax.
C. by rotating it counterclockwise.
D. by rotating it clockwise.

Answer: C
Learning Objective: 02-04
Topic: Supply
Blooms: Remember
AACSB: Knowledge Application
Difficulty: 02 Medium

75. If firms expect prices to be higher in the future and the product is not perishable, then:
A. the current supply curve shifts to the left.
B. the current supply curve shifts to the right.
C. producers produce more output to hold back for the future.
D. None of the statements associated with this question are correct.

© 2017 by McGraw-Hill Education. This is proprietary material solely for authorized instructor use. Not authorized for sale or distribution in any manner. This document may not be copied, scanned, duplicated, forwarded, distributed, or posted on a website, in whole or part.

Answer: A
Learning Objective: 02-01
Topic: Supply
Blooms: Understand
AACSB: Knowledge Application
Difficulty: 02 Medium

76. The supply function:
A. describes how much of good X will be produced at an alternative price of good X, given all the other variables being constant.
B. recognizes that the quantity of a good produced depends on its price and supply shifters.
C. shows the relationship between the quantity supplied of X and variables other than its price.
D. does not include technology.

Answer: B
Learning Objective: 02-01
Topic: Supply
Blooms: Remember
AACSB: Knowledge Application
Difficulty: 01 Easy

77. The supply function for good X is given by $Q_x^S = 1{,}000 + P_X - 5P_Y - 2P_W$, where P_X is the price of X, P_Y is the price of good Y, and P_W is the price of input W. If the price of input W increases by $10, then the supply of good X:
A. will increase by 10 units.
B. will increase by 20 units.
C. will decrease by 10 units.
D. None of the statements associated with this question are correct.

Answer: D
Learning Objective: 02-01
Topic: Supply
Blooms: Apply
AACSB: Analytical Thinking
Difficulty: 02 Medium

78. The supply function for good X is given by $Q_x^S = 1{,}000 + P_X - 5P_Y - 2P_W$, where P_X is the price of X, P_Y is the price of good Y, and P_W is the price of input W. If $P_X = 100$, $P_Y = 150$, and $P_W = 50$, then the supply curve is:
A. $Q_x^S = 550$.
B. $Q_x^S = 150 + P_x$.
C. $Q_x^S = 550 + P_x$.
D. $Q_x^S = 350 + P_x$.

Answer: B
Learning Objective: 02-01
Topic: Supply

© 2017 by McGraw-Hill Education. This is proprietary material solely for authorized instructor use. Not authorized for sale or distribution in any manner. This document may not be copied, scanned, duplicated, forwarded, distributed, or posted on a website, in whole or part.

Blooms: Apply
AACSB: Analytical Thinking
Difficulty: 02 Medium

79. If an excise tax is imposed on a good, then the supply curve:
A. shifts up by the amount of the demand elasticity.
B. does not change.
C. shifts down by the amount of the tax.
D. shifts up by the amount of the tax.

Answer: D
Learning Objective: 02-04
Topic: Supply
Blooms: Remember
AACSB: Knowledge Application
Difficulty: 03 Hard

80. Producer surplus is the:
A. area above the supply curve but below the demand curve.
B. area above the supply curve but below the market price of the good.
C. minimum amount required by a producer for producing the good.
D. maximum amount a producer can collect from consumers.

Answer: B
Learning Objective: 02-02
Topic: Supply
Blooms: Remember
AACSB: Knowledge Application
Difficulty: 1 Easy

81. When quantity demanded exceeds quantity supplied:
A. there exists a surplus of a good.
B. the price tends to fall.
C. the price is below the equilibrium price.
D. there is no excess demand.

Answer: C
Learning Objective: 02-01
Topic: Market equilibrium
Blooms: Understand
AACSB: Knowledge Application
Difficulty: 02 Medium

© 2017 by McGraw-Hill Education. This is proprietary material solely for authorized instructor use. Not authorized for sale or distribution in any manner. This document may not be copied, scanned, duplicated, forwarded, distributed, or posted on a website, in whole or part.

82. Competitive market equilibrium:
A. is determined by the intersection of the market demand and supply curves.
B. implies that quantity supplied is sufficiently larger than quantity demanded.
C. is determined by the intersection of the excess demand and excess supply curves.
D. implies that quantity demanded is sufficiently larger than quantity supplied.

Answer: A
Learning Objective: 02-03
Topic: Market equilibrium
Blooms: Remember
AACSB: Knowledge Application
Difficulty: 01 Easy

83. A price ceiling is:
A. the minimum legal price that can be charged in a market.
B. the maximum legal price that can be charged in a market.
C. above the initial equilibrium price.
D. equal to the initial equilibrium price.

Answer: B
Learning Objective: 02-04
Topic: Price restrictions and market equilibrium
Blooms: Remember
AACSB: Knowledge Application
Difficulty: 01 Easy

84. Under a price ceiling, the full economic price is:
A. the dollar price paid to the firm.
B. the opportunity cost of not being able to buy a good when a consumer needs it.
C. lower than the free-market price.
D. higher than the free-market price.

Answer: D
Learning Objective: 02-04
Topic: Price restrictions and market equilibrium
Blooms: Understand
AACSB: Knowledge Application
Difficulty: 02 Medium

85. When an effective price ceiling is in place:
A. every consumer is better off.
B. every consumer is worse off.
C. some consumers are better off and others are worse off.
D. on average the net change in consumer surplus is zero.

Answer: C
Learning Objective: 02-04
Topic: Price restrictions and market equilibrium
Blooms: Understand

© 2017 by McGraw-Hill Education. This is proprietary material solely for authorized instructor use. Not authorized for sale or distribution in any manner. This document may not be copied, scanned, duplicated, forwarded, distributed, or posted on a website, in whole or part.

AACSB: Knowledge Application
Difficulty: 02 Medium

86. A floor price is:
A. the minimum legal price that can be charged in a market.
B. the maximum legal price that can be charged in a market.
C. below the initial market equilibrium price.
D. equal to the initial market equilibrium price.

Answer: A
Learning Objective: 02-04
Topic: Price restrictions and market equilibrium
Blooms: Remember
AACSB: Knowledge Application
Difficulty: 01 Easy

87. The minimum wage:
A. is an example of a price floor.
B. leads to an increase in the number of people employed in unskilled jobs.
C. leads to a decrease in the number of people employed in skilled jobs.
D. causes an increase in social welfare.

Answer: A
Learning Objective: 02-04
Topic: Price restrictions and market equilibrium
Blooms: Understand
AACSB: Knowledge Application
Difficulty: 02 Medium

88. If demand increases, then the:
A. demand curve shifts to the left.
B. demand curve shifts to the right.
C. equilibrium price goes down. D.
equilibrium quantity goes down.

Answer: B
Learning Objective: 02-01
Topic: Demand
Blooms: Remember
AACSB: Knowledge Application
Difficulty: 01 Easy

© 2017 by McGraw-Hill Education. This is proprietary material solely for authorized instructor use. Not authorized for sale or distribution in any manner. This document may not be copied, scanned, duplicated, forwarded, distributed, or posted on a website, in whole or part.

89. If supply increases, then the:
A. supply curve shifts to the left.
B. equilibrium price goes down.
C. equilibrium quantity goes down.
D. demand curve shifts to the right.

Answer: B
Learning Objective: 02-03
Topic: Comparative statics
Blooms: Understand
AACSB: Knowledge Application
Difficulty: 01 Easy

90. Producer surplus is measured as the area:
A. below the demand curve and above the market price.
B. above the demand curve and below the market price.
C. above the supply curve and below the market price.
D. below the supply curve and above the market price.

Answer: C
Learning Objective: 02-02
Topic: Supply
Blooms: Remember
AACSB: Knowledge Application
Difficulty: 2 Medium

91. When the government imposes a price floor above the market price, the result will be that
A. surpluses occur.
B. shortages become a problem.
C. supply and demand will shift up to the new equilibrium.
D. a price floor set above the equilibrium price will have no effect on the market equilibrium.

Answer: A
Learning Objective: 02-04
Topic: Price restrictions and market equilibrium
Blooms: Understand
AACSB: Knowledge Application
Difficulty: 01 Easy

92. Jane pays the market price of $69 for a new pair of running shoes, even though she would be happy to pay a maximum of $100 for the same pair of shoes. This is an example of the concept of:
A. producer surplus.
B. price ceilings.
C. full economic prices.
D. consumer surplus.

Answer: D
Learning Objective: 02-01

© 2017 by McGraw-Hill Education. This is proprietary material solely for authorized instructor use. Not authorized for sale or distribution in any manner. This document may not be copied, scanned, duplicated, forwarded, distributed, or posted on a website, in whole or part.

Topic: Demand
Blooms: Understand
AACSB: Knowledge Application
Difficulty: 02 Medium

93. In a competitive market, the market demand is $Q^d = 70 - 3P$ and the market supply is $Q^s = 6P$. A price ceiling of $4 will result in a:
A. shortage of 24 units.
B. shortage of 34 units.
C. surplus of 58 units.
D. surplus of 34 units.

Answer: B
Learning Objective: 02-04
Topic: Price restrictions and market equilibrium
Blooms: Apply
AACSB: Analytical Thinking
Difficulty: 03 Hard

94. The law of demand indicates that as the price of a good increases, the quantity that:
A. producers are willing to produce of an item increases.
B. producers are willing to produce of an item decreases.
C. buyers are able to purchase increases.
D. buyers are able to purchase decreases.

Answer: D
Learning Objective: 02-01
Topic: Demand
Blooms: Remember
AACSB: Knowledge Application
Difficulty: 01 Easy

95. Which of the following is probably NOT a normal good?
A. Designer jeans
B. Diamond rings
C. Intercity passenger bus travel
D. New automobiles

Answer: C
Learning Objective: 02-01
Topic: Demand
Blooms: Understand
AACSB: Knowledge Application
Difficulty: 02 Medium

© 2017 by McGraw-Hill Education. This is proprietary material solely for authorized instructor use. Not authorized for sale or distribution in any manner. This document may not be copied, scanned, duplicated, forwarded, distributed, or posted on a website, in whole or part.

96. Which of the following pairs of goods are probably complements?
A. Electricity and natural gas
B. Butter and margarine
C. Steak and chicken
D. Ketchup and french fries

Answer: D
Learning Objective: 02-01
Topic: Demand
Blooms: Understand
AACSB: Knowledge Application
Difficulty: 02 Medium

97. Graphically, an increase in the number of vegetarians will cause the demand curve for tofu (a meat substitute) to:
A. shift rightward.
B. shift leftward.
C. become flatter.
D. become steeper.

Answer: A
Learning Objective: 02-01
Topic: Demand
Blooms: Understand
AACSB: Knowledge Application
Difficulty: 01 Easy

98. Suppose the demand for good X is given by $Q^d_x = 20 - 4P_x + 2P_y + M$. The price of good X is $5, the price of good Y is $15, and income is $150. Given these prices and income, how much of good X will be purchased?
A. 160
B. 180
C. 220
D. None of the statements associated with this question are correct.

Answer: B
Learning Objective: 02-01
Topic: Demand
Blooms: Apply
AACSB: Analytical Thinking
Difficulty: 02 Medium

© 2017 by McGraw-Hill Education. This is proprietary material solely for authorized instructor use. Not authorized for sale or distribution in any manner. This document may not be copied, scanned, duplicated, forwarded, distributed, or posted on a website, in whole or part.

99. For a wood furniture manufacturer, an increase in the cost of lumber will cause the supply curve to:
A. become flatter.
B. become steeper.
C. shift to the left.
D. shift to the right.

Answer: C
Learning Objective: 02-01
Topic: Supply
Blooms: Understand
AACSB: Knowledge Application
Difficulty: 01 Easy

100. Demand shifters do NOT include the:
A. price of the good.
B. consumer's tastes and preferences.
C. price of the other related goods.
D. consumer's expectations about future prices of the good.

Answer: A
Learning Objective: 02-01
Topic: Demand
Blooms: Remember
AACSB: Knowledge Application
Difficulty: 01 Easy

101. Good X is an inferior good if a decrease in income leads to:
A. an increase in the supply of good X.
B. a decrease in the supply of good X. C.
an increase in the demand for good X. D.
a decrease in the demand for good X.

Answer: C
Learning Objective: 02-01
Topic: Demand
Blooms: Remember
AACSB: Knowledge Application
Difficulty: 01 Easy

102. All else held constant, as additional firms enter an industry:
A. more output is available at each given price.
B. less output is available at each given price.
C. the same output is available at each given price.
D. output could increase or decrease at each given price.

Answer: A
Learning Objective: 02-01
Topic: Supply

© 2017 by McGraw-Hill Education. This is proprietary material solely for authorized instructor use. Not authorized for sale or distribution in any manner. This document may not be copied, scanned, duplicated, forwarded, distributed, or posted on a website, in whole or part.

Blooms: Understand
AACSB: Knowledge Application
Difficulty: 02 Medium

103. An excise tax of $1.00 per gallon of gasoline placed on the suppliers of gasoline would shift the supply curve:
A. down by $1.00.
B. down by more than $1.00.
C. up by $1.00.
D. up by less than $1.00.

Answer: C
Learning Objective: 02-04
Topic: Supply
Blooms: Remember
AACSB: Knowledge Application
Difficulty: 01 Easy

104. Suppose there is a simultaneous increase in demand and decrease in supply. What effect will this have on the equilibrium price?
A. It will rise.
B. It will fall.
C. It may rise or fall.
D. It will remain the same.

Answer: A
Learning Objective: 02-03
Topic: Comparative statics
Blooms: Understand
AACSB: Knowledge Application
Difficulty: 02 Medium

105. Given a linear demand function of the form $Qx^d = 100 - 0.5Px$, find the inverse linear demand function.
A. $Px = 200 - 2Qx$
B. $Px = 100 - 0.5Qx$
C. $Px = 100 - 2Qx$
D. $Px = 100Qx - 0.5Px$

Answer: A
Learning Objective: 02-01
Topic: Demand
Blooms: Apply
AACSB: Analytical Thinking
Difficulty: 1 Easy

© 2017 by McGraw-Hill Education. This is proprietary material solely for authorized instructor use. Not authorized for sale or distribution in any manner. This document may not be copied, scanned, duplicated, forwarded, distributed, or posted on a website, in whole or part.

106. Given a linear demand function of the form $Q_X^d = 500 - 2P_X - 3P_Y + 0.01M$, find the inverse linear demand function assuming $M = 20{,}000$ and $P_Y = 10$.
A. $P_X = 500 - 2Q_X - 3P_Y + 0.01M$
B. $P_X = 335 - 0.5Q_X$
C. $P_X = 335 - 2Q_X$
D. $P_X = 500 - 2Q_X$

Answer: B
Learning Objective: 02-01
Topic: Demand
Blooms: Apply
AACSB: Analytical Thinking
Difficulty: 02 Medium

107. Given a linear supply function of the form $Q_X^S = -10 + 5P_X$, find the inverse linear supply function.
A. $P_X = 2 + 0.2Q_X$
B. $P_X = -10 + 0.2Q_X$
C. $P_X = -10 + 5Q_X$
D.$P_X=2+5Q_X$

Answer: A
Learning Objective: 02-01
Topic: Supply
Blooms: Apply
AACSB: Analytical Thinking
Difficulty: 01 Easy

108. Given a linear supply function of the form $Q_X^S = 3{,}000 + 3P_X - 2P_r - P_w$, find the inverse linear supply function, assuming $P_r = \$1{,}000$ and $P_w = \$100$.
A. $Q_X^S = 900 + 3P_X$

B. $P_X = 300 + 0.3333Q_X$
C. $P_X = -300 + 0.3333Q_X$
D. $P_X = 2{,}900 + 3P_X$

Answer: C
Learning Objective: 02-01
Topic: Supply
Blooms: Apply
AACSB: Analytical Thinking
Difficulty: 02 Medium

© 2017 by McGraw-Hill Education. This is proprietary material solely for authorized instructor use. Not authorized for sale or distribution in any manner. This document may not be copied, scanned, duplicated, forwarded, distributed, or posted on a website, in whole or part.

109. Suppose the market demand for good X is given by $Q_X^d = 20 – 2P_X$. If the equilibrium price of X is $5 per unit, then consumer surplus is:
A. $100.
B. $75.
C. $50.
D. $25.

Answer: D
Learning Objective: 02-02
Topic: Demand
Blooms: Apply
AACSB: Analytical Thinking
Difficulty: 01 Easy

110. Suppose the market demand for good X is given by $Q_X^d = 20 - 2P_X$. If the equilibrium price of X is $5 per unit, then the total value a consumer receives from consuming the equilibrium quantity is:
A. $100.
B. $75.
C. $50.
D. $25.

Answer: B
Learning Objective: 02-02
Topic: Demand
Blooms: Apply
AACSB: Analytical Thinking
Difficulty: 02 Medium

111. Suppose the market demand for good X is given by $Q_X^d = 20 - 2P_X$. If the equilibrium price of X is $5 per unit, then consumers' expenditure on X is:
A. $5.
B. $25.
C. $50.
D. This cannot be determined from the information contained in the question.

Answer: C
Learning Objective: 02-01
Topic: Demand
Blooms: Apply
AACSB: Analytical Thinking
Difficulty: 01 Easy

© 2017 by McGraw-Hill Education. This is proprietary material solely for authorized instructor use. Not authorized for sale or distribution in any manner. This document may not be copied, scanned, duplicated, forwarded, distributed, or posted on a website, in whole or part.

112. Suppose the market supply for good X is given by $Q_X^S = -100 + 5P_x$. If the equilibrium price of X is $100 per unit, then producer surplus is:
A. $400. B.
$1,600. C.
$16,000.
D. None of the statements associated with this question are correct.

Answer: C
Learning Objective: 02-02
Topic: Supply
Blooms: Apply
AACSB: Analytical Thinking
Difficulty: 01 Easy

113. Suppose the market supply for good X is given by $Q_X^S = -100 + 5P_x$. If the equilibrium price of X is $100 per unit, then producers' revenue from X is:
A. $100. B.
$20,000. C.
$40,000.
D. This cannot be determined from the information contained in the question.

Answer: C
Learning Objective: 02-01
Topic: Supply
Blooms: Apply
AACSB: Analytical Thinking
Difficulty: 02 Medium

114. Consider a market characterized by the following inverse demand and supply functions: $P_x = 10 - 2Q_x$ and $P_x = 2 + 2Q_x$. Compute the surplus received by consumers and producers.
A. $24 and $24, respectively
B. $4 and $4, respectively
C. $2 and $6, respectively
D. $6 and $2, respectively

Answer: B
Learning Objective: 02-02
Topic: Market equilibrium
Blooms: Apply
AACSB: Analytical Thinking
Difficulty: 02 Medium

© 2017 by McGraw-Hill Education. This is proprietary material solely for authorized instructor use. Not authorized for sale or distribution in any manner. This document may not be copied, scanned, duplicated, forwarded, distributed, or posted on a website, in whole or part.

115. Consider a market characterized by the following inverse demand and supply functions: $P_x = 10 - 2Q_x$ and $P_x = 2 + 2Q_x$. Compute the equilibrium price and quantity in this market.
A. $24 and 24 units, respectively
B. $4 and 4 units, respectively
C. $2 and 6 units, respectively
D. $6 and 2 units, respectively

Answer: D
Learning Objective: 02-03
Topic: Market equilibrium
Blooms: Apply
AACSB: Analytical Thinking
Difficulty: 01 Easy

116. Consider a market characterized by the following inverse demand and supply functions: $P_x = 10 - 2Q_x$ and $P_x = 2 + 2Q_x$. Compute the number of units exchanged and the price at which those units will be exchanged when there is an $8 per unit price floor.
A. 1 unit and $6 per unit
B. 1 unit and $8 per unit
C. 3 units and $6 per unit
D. 3 units and $8 per unit

Answer: B
Learning Objective: 02-04
Topic: Price restrictions and market equilibrium
Blooms: Apply
AACSB: Analytical Thinking
Difficulty: 02 Medium

117. Consider a market characterized by the following inverse demand and supply functions: $P_x = 10 - 2Q_x$ and $P_x = 2 + 2Q_x$. An $8 per unit price floor will result in a:
A. shortage of 1 unit.
B. surplus of 2 units.
C. shortage of 3 units.
D. surplus of 3 units.

Answer: B
Learning Objective: 02-04
Topic: Price restrictions and market equilibrium
Blooms: Apply
AACSB: Analytical Thinking
Difficulty: 02 Medium

© 2017 by McGraw-Hill Education. This is proprietary material solely for authorized instructor use. Not authorized for sale or distribution in any manner. This document may not be copied, scanned, duplicated, forwarded, distributed, or posted on a website, in whole or part.

118. Consider a market characterized by the following inverse demand and supply functions: $P_x = 10 - 2Q_x$ and $P_x = 2 + 2Q_x$. Compute the surplus consumers receive when an $8 per unit price floor is imposed on the market.
A. $0
B. $1
C. $3
D. $5

Answer: B
Learning Objective: 02-04
Topic: Price restrictions and market equilibrium
Blooms: Apply
AACSB: Analytical Thinking
Difficulty: 02 Medium

119. Consider a market characterized by the following inverse demand and supply functions: $P_x = 10 - 2Q_x$ and $P_x = 2 + 2Q_x$. Compute the surplus producers receive when an $8 per unit price floor is imposed on the market.
A. $1
B. $2
C. $3
D. $5

Answer: D
Learning Objective: 02-04
Topic: Price restrictions and market equilibrium
Blooms: Apply
AACSB: Analytical Thinking
Difficulty: 03 Hard

120. Consider a market characterized by the following inverse demand and supply functions: $P_x = 10 - 2Q_x$ and $P_x = 2 + 2Q_x$. Compute the loss in social welfare when an $8 per unit price floor is imposed on the market.
A. $0
B. $1
C. $2
D. $3

Answer: C
Learning Objective: 02-04
Topic: Price restrictions and market equilibrium
Blooms: Apply
AACSB: Analytical Thinking
Difficulty: 03 Hard

© 2017 by McGraw-Hill Education. This is proprietary material solely for authorized instructor use. Not authorized for sale or distribution in any manner. This document may not be copied, scanned, duplicated, forwarded, distributed, or posted on a website, in whole or part.

121. The seller side of the market is known as the:
A. income side.
B. demand side.
C. supply side.
D. seller side.

Answer: C
Learning Objective: 02-01
Topic: Supply
Blooms: Remember
AACSB: Knowledge Application
Difficulty: 01 Easy

122. Suppose both supply and demand increase. What effect will this have on the equilibrium price?
A. It will fall.
B. It will rise.
C. It may rise or fall.
D. It will remain the same.

Answer: C
Learning Objective: 02-03
Topic: Comparative statics
Blooms: Understand
AACSB: Knowledge Application
Difficulty: 03 Hard

123. Suppose both supply and demand increase. What effect will this have on the equilibrium quantity?
A. It will fall.
B. It will rise.
C. It may rise or fall.
D. It will remain the same.

Answer: B
Learning Objective: 02-03
Topic: Comparative statics
Blooms: Understand
AACSB: Knowledge Application
Difficulty: 03 Hard

© 2017 by McGraw-Hill Education. This is proprietary material solely for authorized instructor use. Not authorized for sale or distribution in any manner. This document may not be copied, scanned, duplicated, forwarded, distributed, or posted on a website, in whole or part.

124. Suppose supply decreases and demand increases. What effect will this have on the price?
A. It will fall.
B. It will rise.
C. It may rise or fall.
D. It will remain the same.

Answer: B
Learning Objective: 02-03
Topic: Comparative statics
Blooms: Understand
AACSB: Knowledge Application
Difficulty: 03 Hard

125. Suppose supply decreases and demand increases. What effect will this have on the quantity?
A. It will fall.
B. It will rise.
C. It may rise or fall.
D. It will remain the same.

Answer: C
Learning Objective: 02-03
Topic: Comparative statics
Blooms: Understand
AACSB: Knowledge Application
Difficulty: 03 Hard

126. In a competitive market, the market demand is $Q^d = 60 - 6P$ and the market supply is $Q^s = 4P$. A price floor of $9 will result in a:
A. shortage of 30 units.
B. shortage of 12 units.
C. surplus of 30 units.
D. surplus of 12 units.

Answer: C
Learning Objective: 02-04
Topic: Price restrictions and market equilibrium
Blooms: Apply
AACSB: Analytical Thinking
Difficulty: 02 Medium

127. Other things held constant, the lower the price of a good:
A. the lower the demand.
B. the higher the demand.
C. the greater the consumer surplus.
D. the lower the consumer surplus.

Answer: C

© 2017 by McGraw-Hill Education. This is proprietary material solely for authorized instructor use. Not authorized for sale or distribution in any manner. This document may not be copied, scanned, duplicated, forwarded, distributed, or posted on a website, in whole or part.

Learning Objective: 02-02
Topic: Demand
Blooms: Understand
AACSB: Knowledge Application
Difficulty: 02 Medium

128. Other things held constant, the higher the price of a good:
A. the lower the producer surplus.
B. the greater the producer surplus.
C. the higher the supply.
D. the lower the supply.

Answer: B
Learning Objective: 02-02
Topic: Supply
Blooms: Understand
AACSB: Knowledge Application
Difficulty: 02 Medium

129. Other things held constant, the lower the price of a good:
A. the lower the producer surplus.
B. the greater the producer surplus.
C. the higher the supply.
D. the lower the supply.

Answer: A
Learning Objective: 02-02
Topic: Supply
Blooms: Understand
AACSB: Knowledge Application
Difficulty: 02 Medium

130. If A and B are substitute goods, an increase in the price of good A would: A. have no effect on the quantity demanded of B.
B. lead to an increase in demand for B.
C. lead to a decrease in demand for B.
D. None of the statements associated with this question are correct.

Answer: B
Learning Objective: 02-01
Topic: Demand
Blooms: Remember
AACSB: Knowledge Application
Difficulty: 02 Medium

© 2017 by McGraw-Hill Education. This is proprietary material solely for authorized instructor use. Not authorized for sale or distribution in any manner. This document may not be copied, scanned, duplicated, forwarded, distributed, or posted on a website, in whole or part.

131. If A and B are substitute goods, a decrease in the price of good A would: A. have no effect on the quantity demanded of B.
B. lead to an increase in demand for B.
C. lead to a decrease in demand for B.
D. None of the statements associated with this question are correct.

Answer: C
Learning Objective: 02-01
Topic: Demand
Blooms: Remember
AACSB: Knowledge Application
Difficulty: 02 Medium

132. If A and B are complementary goods, a decrease in the price of good A would:
A. have no effect on the quantity demanded of B.
B. lead to an increase in demand for B.
C. lead to a decrease in demand for B.
D. None of the statements associated with this question are correct.

Answer: B
Learning Objective: 02-01
Topic: Demand
Blooms: Understand
AACSB: Knowledge Application
Difficulty: 02 Medium

133. An excise tax of $1.00 per gallon of gasoline placed on the suppliers of gasoline in a market with downward sloping demand and upward sloping supply would raise the equilibrium price:
A. exactly $1.00 per gallon.
B. by less than $1.00 per gallon.
C. by more than $1.00 per gallon.
D. There is too little information to determine the impact on the equilibrium price.

Answer: B
Learning Objective: 02-04
Topic: Comparative statics
Blooms: Understand
AACSB: Knowledge Application
Difficulty: 03 Hard

© 2017 by McGraw-Hill Education. This is proprietary material solely for authorized instructor use. Not authorized for sale or distribution in any manner. This document may not be copied, scanned, duplicated, forwarded, distributed, or posted on a website, in whole or part.

134. Consider a market characterized by the following demand and supply conditions: $Px = 15 - 2Qx$ and $Px = 3 + 2Qx$. The equilibrium price and quantity are, respectively:
A. $3 and 9 units.
B. $9 and 3 units.
C. $12 and 4 units.
D. $4 and 12 units.

Answer: B
Learning Objective: 02-03
Topic: Market equilibrium
Blooms: Apply
AACSB: Analytical Thinking
Difficulty: 02 Medium

135. Consider a market characterized by the following demand and supply conditions: $Px = 50 - 5Qx$ and $Px = 32 + Qx$. The equilibrium price and quantity are, respectively:
A. $35 and 3 units.
B. $3 and 35 units.
C. $82 and 50 units.
D. $20 and 6 units.

Answer: A
Learning Objective: 02-03
Topic: Market equilibrium
Blooms: Apply
AACSB: Analytical Thinking
Difficulty: 02 Medium

136. In a competitive market, the market demand is $Q^d = 400 - 5P$ and the market supply is $Q^s = 10P - 80$. A price ceiling of $32 will result in:
A. a shortage of 80 units.
B. a shortage of 44 units.
C. a surplus of 26 units.
D. neither a shortage nor a surplus.

Answer: D
Learning Objective: 02-04
Topic: Price Restrictions and Market Equilibrium
Blooms: Apply
AACSB: Analytical Thinking
Difficulty: 03 Hard

© 2017 by McGraw-Hill Education. This is proprietary material solely for authorized instructor use. Not authorized for sale or distribution in any manner. This document may not be copied, scanned, duplicated, forwarded, distributed, or posted on a website, in whole or part.

137. In a competitive market, the market demand is $Q^d = 400 - 5P$ and the market supply is $Q^s = 10P - 80$. The full economic price under a price ceiling of $25 is:
A. 46.
B. 37.
C. 32.
D. 29.

Answer: A
Learning Objective: 02-04
Topic: Price Restrictions and Market Equilibrium
Blooms: Apply
AACSB: Analytical Thinking
Difficulty: 03 Hard

138. Suppose market demand and supply are given by $Q^d = 300 - 4P$ and $Q^s = -50 + 3P$. The equilibrium price is:
A. $35.
B. $40.
C. $50.
D. $60.

Answer: C
Learning Objective: 02-03
Topic: Market equilibrium
Blooms: Apply
AACSB: Analytical Thinking
Difficulty: 02 Medium

139. Suppose market demand and supply are given by $Q^d = 300 - 4P$ and $Q^s = -50 + 3P$. The equilibrium quantity is:
A. 100.
B. 80.
C. 115.
D. 120.

Answer: A
Learning Objective: 02-03
Topic: Market equilibrium
Blooms: Apply
AACSB: Analytical Thinking
Difficulty: 02 Medium

© 2017 by McGraw-Hill Education. This is proprietary material solely for authorized instructor use. Not authorized for sale or distribution in any manner. This document may not be copied, scanned, duplicated, forwarded, distributed, or posted on a website, in whole or part.

140. The supply function for good X is given by $Q_x^S = 200 + 4P_X - 3P_Y - 5P_W$, where P_X is the price of X, P_Y is the price of good Y, and P_W is the price of input W. If $P_X = 500$, $P_Y = 250$, and $P_W = 30$, then the supply curve is:
A. $Q_x^S = 1{,}300$.
B. $Q_x^S = -700 + 4P_x$.
C. $Q_x^S = -550 + 4P_x$.
D. $Q_x^S = 150 + 4P_x$.

Answer: B
Learning Objective: 02-01
Topic: Supply
Blooms: Apply
AACSB: Analytical Thinking
Difficulty: 02 Medium

141. In a competitive market, the market demand is $Q^d = 150 - 2P$ and the market supply is $Q^S = 30 + 4P$. A price ceiling of $16 will result in a:
A. shortage of 24 units.
B. shortage of 34 units.
C. surplus of 58 units.
D. surplus of 34 units.

Answer: A
Learning Objective: 02-04
Topic: Price restrictions and market equilibrium
Blooms: Apply
AACSB: Analytical Thinking
Difficulty: 03 Hard

142. Consider a market characterized by the following inverse demand and supply functions: $P_X = 40 - 4Q_X$ and $P_X = 10 + 2Q_X$. Compute the surplus received by consumers and producers.
A. $25 and $25, respectively
B. $20 and $40, respectively
C. $40 and $20, respectively
D. $50 and $25, respectively

Answer: B
Learning Objective: 02-02
Topic: Market equilibrium
Blooms: Apply
AACSB: Analytical Thinking
Difficulty: 02 Medium

© 2017 by McGraw-Hill Education. This is proprietary material solely for authorized instructor use. Not authorized for sale or distribution in any manner. This document may not be copied, scanned, duplicated, forwarded, distributed, or posted on a website, in whole or part.

143. Consider a market characterized by the following inverse demand and supply functions: $P_X = 50 - 4Q_X$ and $P_X = 10 + 2Q_X$. Compute the surplus producers receive when a $30 per unit price floor is imposed on the market.
A. $75
B. $25
C. $35
D. $50

Answer: D
Learning Objective: 02-04
Topic: Price restrictions and market equilibrium
Blooms: Apply
AACSB: Analytical Thinking
Difficulty: 03 Hard

144. The demand for good X is given by $Q_X = 4{,}000 - P_X - 2P_Y + 4P_Z + 0.2M$, where P_Y is the price of good Y, P_Z is the price of good Z, and M is income. If $P_Y = \$800$, $P_Z = \$200$, and $M = \$5{,}000$, what is the inverse demand function for good X?
A. $P_X = 1{,}200 - 2Q_X$
B. $P_X = 4{,}200 - Q_X$
C. $P_X = 3{,}200 - Q_X$
D. $P_X = 4{,}600 - 2Q_X$

Answer: B
Learning Objective: 02-01
Topic: Demand
Blooms: Apply
AACSB: Analytical Thinking
Difficulty: 03 Hard

145. The demand curve for product X is given by $Q_X = 50 - 2P_X$. How much consumer surplus do consumers receive when $P_X = \$5$?
A. $400
B. $200
C. $100
D. $500

Answer: A
Learning Objective: 02-02
Topic: Demand
Blooms: Apply
AACSB: Analytical Thinking
Difficulty: 02 Medium

© 2017 by McGraw-Hill Education. This is proprietary material solely for authorized instructor use. Not authorized for sale or distribution in any manner. This document may not be copied, scanned, duplicated, forwarded, distributed, or posted on a website, in whole or part.

Essay Questions

146. When Iraq invaded Kuwait, the market price of crude petroleum jumped from $21.54 per barrel to $30.50 per barrel—an increase of almost 42 percent. Your boss is puzzled, because the price increase actually occurred before there was a physical reduction in the current amount of oil available for sale.
a. Explain why the price of oil increased so rapidly.
b. One year after the invasion, the price of oil fell to $21.32 per barrel, its prewar level. Explain why.

Answer:
a. The invasion of Iraq led many to believe that an all-out war in the Middle East was very likely. Expectations changed, because if an all-out war did break out, the supply of oil would be drastically reduced, raising the equilibrium price. Because of the likelihood of a future rise in the price of oil (if an all-out war were to occur), many producers chose to hold back their supply of oil on the day of the invasion in order to have more to sell in the event of a war. The impact of the invasion on the market for oil was to decrease the willingness of producers to sell oil at the old price, or in economic terms, a decrease in the supply of oil. Similarly, refineries that bought crude oil to convert into gasoline suddenly wished to buy more oil that day, in order to avoid the higher prices they would have to pay for the input (oil) in the event of an all-out war. This had the effect of increasing the demand for crude oil on the day of the invasion. The end result of these two shifts was a substantial increase in the price of oil, and roughly no change in the total amount of oil sold on the market.
b. In the end, there was no all-out war, and the demand and supply curves shifted back to their initial positions. Consequently, the price of oil one year after the invasion was roughly the same as it was immediately prior to the invasion.
Learning Objective: 02-03
Learning Objective: 02-05
Topic: Comparative statics
Blooms: Analyze
AACSB: Analytical Thinking
Difficulty: 02 Medium

© 2017 by McGraw-Hill Education. This is proprietary material solely for authorized instructor use. Not authorized for sale or distribution in any manner. This document may not be copied, scanned, duplicated, forwarded, distributed, or posted on a website, in whole or part.

147. Caviar and champagne are complements. Recently pollution has been a problem in the Volga River, where much of the world's caviar originates. The sturgeon that live in these waters are laying fewer eggs than before. Show this phenomenon graphically, and explain its effects on the market for caviar and the market for champagne.

Answer:

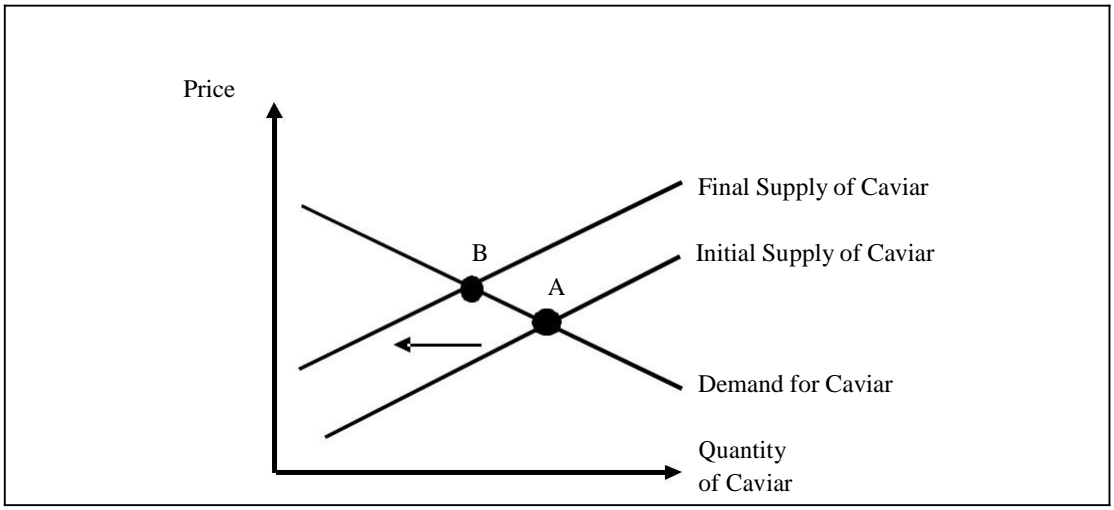

The pollution problem shifts the supply of caviar to the left and results in an increase in the equilibrium price and a decrease in the quantity of caviar sold. This is shown as the movement from A to B in the figure below.

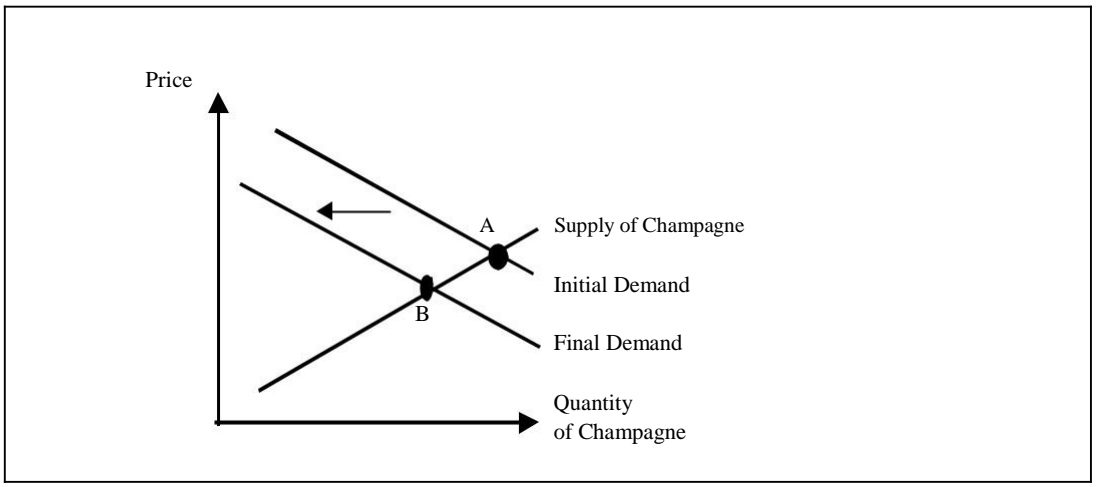

An increase in the price of caviar decreases the demand for champagne since they are complements. This results in a reduction in both the equilibrium price and quantity of champagne sold, as shown by the movement from A to B in the figure below.

Learning Objective: 02-03

© 2017 by McGraw-Hill Education. This is proprietary material solely for authorized instructor use. Not authorized for sale or distribution in any manner. This document may not be copied, scanned, duplicated, forwarded, distributed, or posted on a website, in whole or part.

Learning Objective: 02-05
Topic: Comparative statistics
Blooms: Analyze
AACSB: Analytical Thinking
Difficulty: 02 Medium

148. In early 1998, crude oil prices fell to a nine-year low at $13.28 a barrel. Falling crude oil prices were due in part to technological advances that made locating reservoirs and extraction cheaper. What impact do such lower crude oil prices have on the price of gasoline?

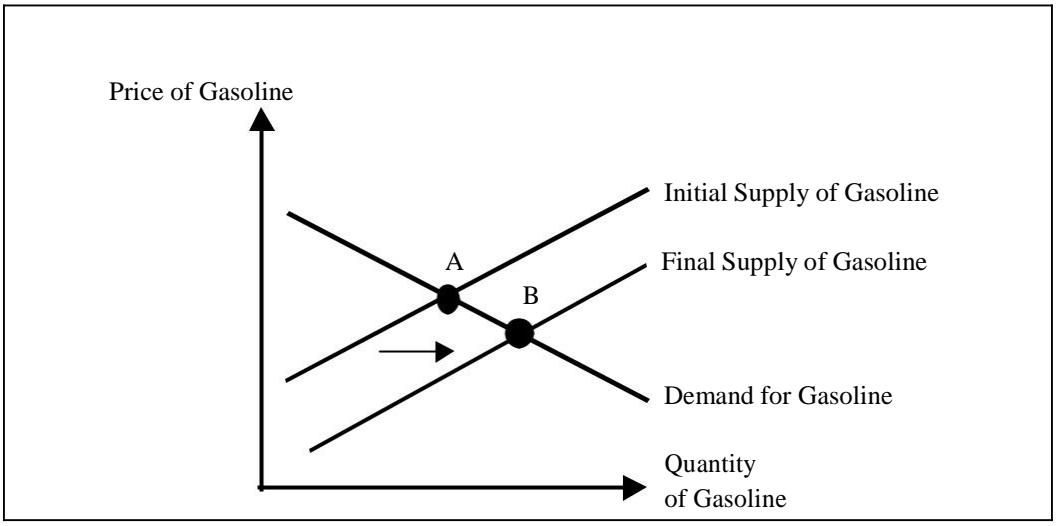

Answer: Since crude oil is an input to producing gasoline, lower crude prices reduce the cost of producing gasoline. Gasoline producers will now be willing to produce more gas at any given price. That is, the supply curve will shift to the right. The equilibrium price and quantity combination moves from point A to point B in the figure below: The equilibrium price of gasoline falls, while the equilibrium quantity rises.

Learning Objective: 02-03
Learning Objective: 02-05
Topic: Comparative statics
Blooms: Understand
AACSB: Knowledge Application
Difficulty: 02 Medium

© 2017 by McGraw-Hill Education. This is proprietary material solely for authorized instructor use. Not authorized for sale or distribution in any manner. This document may not be copied, scanned, duplicated, forwarded, distributed, or posted on a website, in whole or part.

149. You are an aide for the Senate Banking Committee chairman. He comes to you with a bill that proposes setting limits on what ATM owners can charge nonaccount holders, over and above what banks charge their own customers. Currently, large banks charge noncustomers an average fee of $1.35 per transaction in addition to the fees the customer's own bank imposes. The senator asks you to look at a proposal that would place a $0.50 cap on the fees ATM owners can charge noncustomers for accessing their money. If this legislation is enacted, what would be the likely effects?

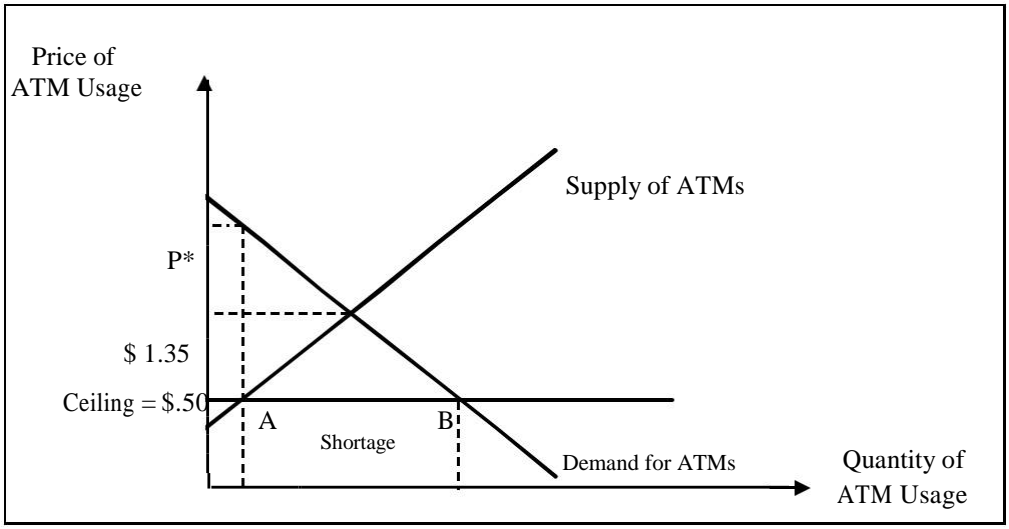

Answer: The proposal is, in essence, an effective price ceiling of $.50. As shown in Figure 2-3, this will create a shortage of ATMs. The amount of the shortage will equal the difference between the quantity demanded and the quantity supplied at the price ceiling, i.e., the difference between points A and B. Longer lines are likely to develop at ATM machines. Including the value of lost time, the full economic price paid for ATM usage will exceed the current price of $1.35 per transaction. The full economic price is denoted P* in the figure below. Note that the actual magnitude of the shortage and full economic price will depend on the relative slopes of the demand and supply curves.

Learning Objective: 02-04
Topic: Price restrictions and market equilibrium
Blooms: Analyze
AACSB: Analytical Thinking
Difficulty: 03 Hard

© 2017 by McGraw-Hill Education. This is proprietary material solely for authorized instructor use. Not authorized for sale or distribution in any manner. This document may not be copied, scanned, duplicated, forwarded, distributed, or posted on a website, in whole or part.

150. Apples and oranges are substitutes. A freeze in Florida destroys most of the orange crop. What would you expect to happen to the market for the following:
a. Oranges?
b. Apples?
c. Orange juice?

Answer:
a. The demand for oranges does not change, but supply shifts left. This implies an increase in price and a decrease in quantity sold in the orange market.
b. Since apples are a substitute for oranges, an increase in the price of oranges increases the demand for apples. As the supply of apples does not change, this implies an increase in both price and quantity sold in the apple market.
c. Oranges are the main input for the production of orange juice. An increase in the price of oranges decreases the supply curve for orange juice. On the other hand, the demand does not change. This results in an increase in price and a decrease in quantity sold in the orange juice market.
Learning Objective: 02-03
Learning Objective: 02-05
Topic: Comparative statics
Blooms: Understand
AACSB: Knowledge Application
Difficulty: 02 Medium

151. In 1987 a 386 PC sold at a price of $6,995. Five years later, you could purchase essentially the same computer for $1,495. Today, you can purchase a faster computer for a fraction of the initial price of a slower 386 PC.
a. Why have computer prices fallen so dramatically?
b. What impact, if any, do you think the growing use of the Internet will have on the price of computers?

Answer:
a. When the PC with a 386 chip was initially introduced, there were relatively few firms producing a PC with a 386 chip. Since then, literally hundreds of firms have entered the market for PCs, shifting the supply of computers to the right. Furthermore, advances in technology make it possible to produce more chips per die, and improvements in clean rooms have reduced the number of computer chips that are discarded during production due to defects. Such improvements have shifted the supply curve even further to the right. The end result, as we all know, is that personal computers are much cheaper today, and more people use PCs than ever before.
b. Since the Internet is a complement for computers, their growing use (due to lower prices for the services) will tend to shift the demand curve for computers to the right. This will put upward pressure on computer prices, offsetting to some extent the price declines brought on by supply-enhancing technological advances.
Learning Objective: 02-03
Learning Objective: 02-05
Topic: Market equilibrium
Blooms: Understand
AACSB: Knowledge Application

© 2017 by McGraw-Hill Education. This is proprietary material solely for authorized instructor use. Not authorized for sale or distribution in any manner. This document may not be copied, scanned, duplicated, forwarded, distributed, or posted on a website, in whole or part.

Difficulty: 02 Medium

152. American Tennishoe, Inc., is concerned because Congress has proposed an excise tax of $1 on each pair of tennis shoes sold in the United States. The company is lobbying against the tax through an advertising campaign that says the tax will raise the price of tennis shoes by $1. Use supply and demand graphs to show how much of the tax will actually be passed on to consumers.

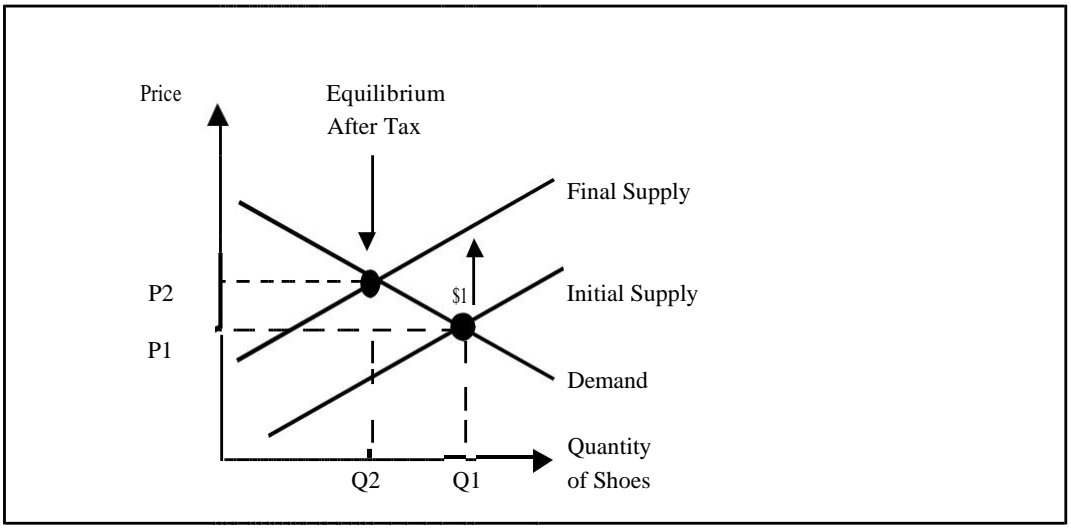

Answer: Suppose shoe producers are responsible for paying the tax to the government. Then the $1 tax shifts the market supply curve upward by $1 for each quantity of shoes. This results in an increase in price from P1 to P2 and a decrease in quantity from Q1 to Q2 in the figure below. Notice that the price goes up by less than the $1 tax.

Learning Objective: 02-04
Learning Objective: 02-05
Topic: Comparative statics
Blooms: Evaluate
AACSB: Analytical Thinking
Difficulty: 02 Medium

© 2017 by McGraw-Hill Education. This is proprietary material solely for authorized instructor use. Not authorized for sale or distribution in any manner. This document may not be copied, scanned, duplicated, forwarded, distributed, or posted on a website, in whole or part.

153. RB, Inc., is a wholesaler specializing in dry foods, such as rice and dry beans. Its manager is troubled by a recent article in *The Wall Street Journal* that says a recession is imminent and that income will fall by 3 percent over the next year. What do you think is likely to happen to the price of the products RB, Inc., sells? Why?

Answer: Beans and rice are probably inferior goods. If so, a reduction in income shifts demand for these goods to the right. Consequently, the ultimate impact of the recession will be to raise the price of goods sold by RB, Inc., and more beans and rice will be sold than before.
Learning Objective: 02-03
Learning Objective: 02-05
Topic: Comparative statics
Blooms: Understand
AACSB: Knowledge Application
Difficulty: 02 Medium

154. Consider the market for two goods that are substitutes, such as pens and pencils. If a technological breakthrough reduced the cost of producing pens:
a. What would happen to the supply of pens?
b. What would happen to the price of pens and the quantity exchanged?
c. What effect would this change in the price of pens have on the market for pencils?
Answer:
a. The cost of producing pens would be reduced for each quantity of output, which would lead to an increase in the supply of pens.
b. Price would be reduced while quantity exchanged would increase.
c. A reduction in the price of pens would reduce the demand for pencils. The price and quantity sold in the market for pencils would both decrease.
Learning Objective: 02-03
Learning Objective: 02-05
Topic: Comparative statics
Blooms: Understand
AACSB: K knowledge Application
Difficulty: 02 Medium

155. Russian state television has imposed a temporary ban on all TV commercials. Your firm specializes in exports to Russia. Ninety percent of its sales consist of consumer goods shipped to Russia. Your supervisor wants to know the likely impact of the ban on your firm's operations. What do you tell her?

Answer: A ban on advertising will likely reduce the demand for your firm's product, resulting ultimately in a lower price and quantity sold.
Learning Objective: 02-03
Learning Objective: 02-05
Topic: Comparative statics
Blooms: Understand
AACSB: Knowledge Application
Difficulty: 02 Medium

© 2017 by McGraw-Hill Education. This is proprietary material solely for authorized instructor use. Not authorized for sale or distribution in any manner. This document may not be copied, scanned, duplicated, forwarded, distributed, or posted on a website, in whole or part.

156. The federal government recently decided to raise the excise tax on hard liquor.
a. Graphically illustrate the effects of this tax on the market for hard liquor.
b. Would a $1 increase in the excise tax on liquor increase the equilibrium price of liquor by $1? Explain.
c. How would the excise tax on hard liquor affect a beer distributor?

Answer:

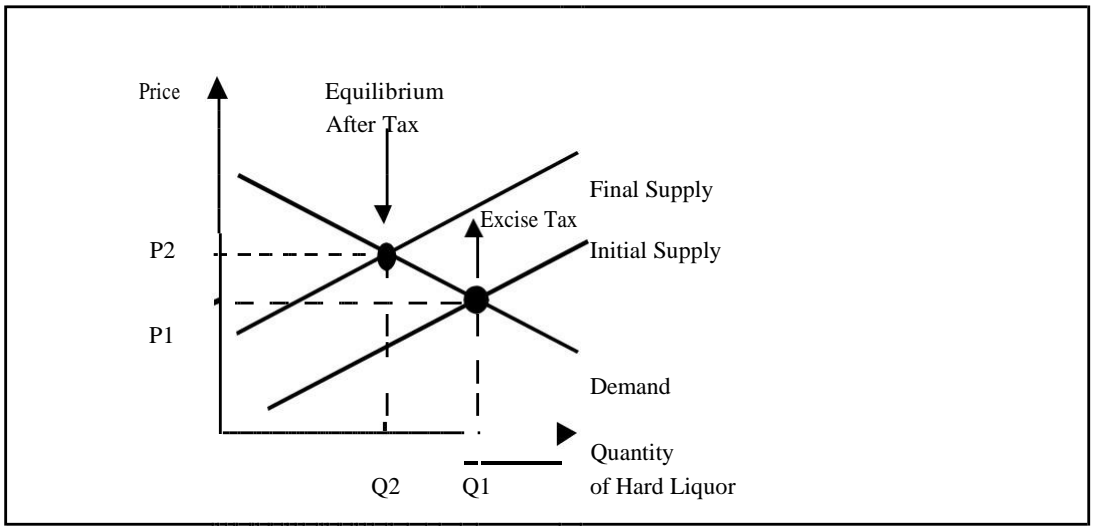

a. As can be seen from the figure shown here, the market supply for hard liquor will decrease by the amount of the excise tax. This results in higher prices (from P1 to P2) and smaller quantities sold in the market for hard liquor (from Q1 to Q2).

b. No, a $1 increase in the excise tax on liquor shifts the initial supply up (leftward) by $1. This reduces the equilibrium quantity exchanged in the market. While the equilibrium price increases to P2 (which is less than the P1 plus the excise tax), it must pay Uncle Sam $1 (the difference between the initial and final supply curve). The firm ends up keeping the price associated with Q2 on the initial supply curve, which is less than the initial equilibrium price, P1. Alternatively, note that adding a $1 excise tax to the initial equilibrium price P1 is greater than the post-tax equilibrium price, P2.
c. Since hard liquor and beer are substitutes in consumption, an increase in the price of hard liquor shifts the demand curve for beer to the right. Hence, both the equilibrium price and quantity of beer will increase. Anticipating this, a beer distributor should increase its production.
Learning Objective: 02-04
Learning Objective: 02-05

© 2017 by McGraw-Hill Education. This is proprietary material solely for authorized instructor use. Not authorized for sale or distribution in any manner. This document may not be copied, scanned, duplicated, forwarded, distributed, or posted on a website, in whole or part.

Topic: Comparative statics
Blooms: Analyze
AACSB: Analytical Thinking
Difficulty: 02 Medium

157. Estimates suggest that the North American Free Trade Agreement (NAFTA) will ultimately result in tariff cuts averaging 38 percent globally. Assuming these estimates are correct, would you expect the price of the average imported goods to fall by 38 percent? Explain.

Answer: A tariff reduction can be viewed as a reduction in a tax on suppliers, which shifts the supply curve for the affected product to the right. If tariffs decline by an average of 38 percent, one would expect prices to fall due to the increase in supply the tax reduction brings forth. However, only if demand is perfectly inelastic will the entire tax (tariff) reduction be passed on to consumers in the form of a 38 percent price decline.
Learning Objective: 02-03
Learning Objective: 02-05
Topic: Comparative statics
Blooms: Analyze
AACSB: Analytical Thinking
Difficulty: 02 Medium

158. The government decides that a specific scarce good should be provided for everyone who wants it at a price of zero and passes a law making it illegal to buy or sell the good. However, people can give the good away. This good is highly desirable for some of the population. What effect will this law have on the market? What would happen in this market if the law were removed?

Answer: The new legislation is essentially a price ceiling. This price ceiling will have two effects. First it will result in a shortage in the market since quantity demanded will now exceed quantity supplied. This shortage will be accompanied by a full economic price that is greater than the previous equilibrium price. The second effect will be the emergence of a black market, where the good will be traded illegally. Since there exists a positive cost associated with possibly being caught selling the good, the black market price will be higher than the previous equilibrium price.
If the law were removed, the full economic price would decrease and the equilibrium quantity would increase. Also, the black market would disappear.
Learning Objective: 02-04
Learning Objective: 02-05
Topic: Price restrictions and market equilibrium
Blooms: Analyze
AACSB: Analytical Thinking
Difficulty: 03 Hard

© 2017 by McGraw-Hill Education. This is proprietary material solely for authorized instructor use. Not authorized for sale or distribution in any manner. This document may not be copied, scanned, duplicated, forwarded, distributed, or posted on a website, in whole or part.

159. You are the manager of a car dealership that sells luxury automobiles, which are normal goods. Although a recession is expected next year, you expect your clients' incomes to increase over the coming year. What will you do about ordering cars for next year as compared to last year? Why?

Answer: Since the income of your clients is expected to rise, demand is expected to increase. Hence, you should order more cars in the coming year as compared to last year's order.
Learning Objective: 02-03
Learning Objective: 02-05
Topic: Comparative statics
Blooms: Understand
AACSB: Knowledge Application
Difficulty 02 Medium

160. You are the manager of Fast & Easy Donuts. Almost all of your donut sales are derived from the drive-through window. You know from experience that coffee is a complement for your donuts. The morning newspaper says that a major storm has just destroyed 50 percent of this year's coffee bean crop. Will this affect how much flour you order? Will it affect how many employees you schedule? What will happen to prices?

Answer: Destruction of 50 percent of this year's coffee bean crop means a decrease in the supply curve of coffee. The equilibrium price and quantity in the market for coffee are higher and lower, respectively. As the price of a cup of coffee increases, the demand curve for its complement, donuts, decreases. Hence, quantities sold in the donut market will be lowered. You should order less flour. Also, you should hire fewer employees since prices and quantity sold are expected to be lower.
Learning Objective: 02-03
Learning Objective: 02-05
Topic: Comparative statics
Blooms: Analyze
AACSB: Analytical Thinking
Difficulty: 02 Medium

© 2017 by McGraw-Hill Education. This is proprietary material solely for authorized instructor use. Not authorized for sale or distribution in any manner. This document may not be copied, scanned, duplicated, forwarded, distributed, or posted on a website, in whole or part.

161. You are an economic advisor to the treasurer of the United States. Congress is considering increasing the sales tax on gasoline by $.03 per gallon. Last year motorists purchased 10 million gallons of gas per month. The demand curve is such that every $.01 increase in price decreases sales by 100,000 gallons per month. You also know that for every $.01 increase in price, producers are willing to provide 50,000 more gallons of gasoline to the market. The legislature has stated that the $.03 tax will increase government revenues by $300,000 per month and raise the price of gasoline by $.03 per gallon. Is this correct?

Answer: Given the information, the supply and demand curves can be described as follows:
$Q^s = 10{,}000{,}000 + 5{,}000{,}000(p^s - p^0)$
$Q^d = 10{,}000{,}000 - 10{,}000{,}000(p^d - p^0)$,
where p^0 is the initial price and the quantity of goods is in millions of units. With an excise tax of $.03, the price paid by a consumer is greater than the price received by a producer by $.03. That is, $p^d = p^s + .03$. If we substitute this for p^d in the demand function, we obtain $p^s - p^0 = -\$.02$ and $Q^s = Q^d = 9.9$ million. The total tax revenue is 9.9 million gallons × $.03/gallon = $297,000 (per month). The new price paid by consumers is $p^d = p^s + \$.03 = p^0 - \$.02 + \$.03 = p^0 + \$.01$. Hence, the price will rise by only $.01, instead of $.03.
Learning Objective: 02-04
Topic: Comparative statics
Blooms: Apply
AACSB: Analytical Thinking
Difficulty: 02 Medium

162. Suppose you are an aide to a U.S. senator who is concerned about the impact of a recently proposed excise tax on the welfare of her constituents. You explained to the senator that one way of measuring the impact on her constituents is to determine how the tax change affects the level of consumer surplus enjoyed by the constituents. Based on your arguments, you are given the go-ahead to conduct a formal analysis, and you obtain the following estimates of demand and supply: $Q^d = 500 - 5P$ and $Q^s = 2P - 60$.
a. Graph the supply and demand curves.
b. What are the equilibrium quantity and equilibrium price?
c. How much consumer surplus exists in this market?
d. If a $2 excise tax is levied on this good, what will happen to the equilibrium price and quantity?
e. What will the consumer surplus be after the tax?

Answer:

© 2017 by McGraw-Hill Education. This is proprietary material solely for authorized instructor use. Not authorized for sale or distribution in any manner. This document may not be copied, scanned, duplicated, forwarded, distributed, or posted on a website, in whole or part.

a.

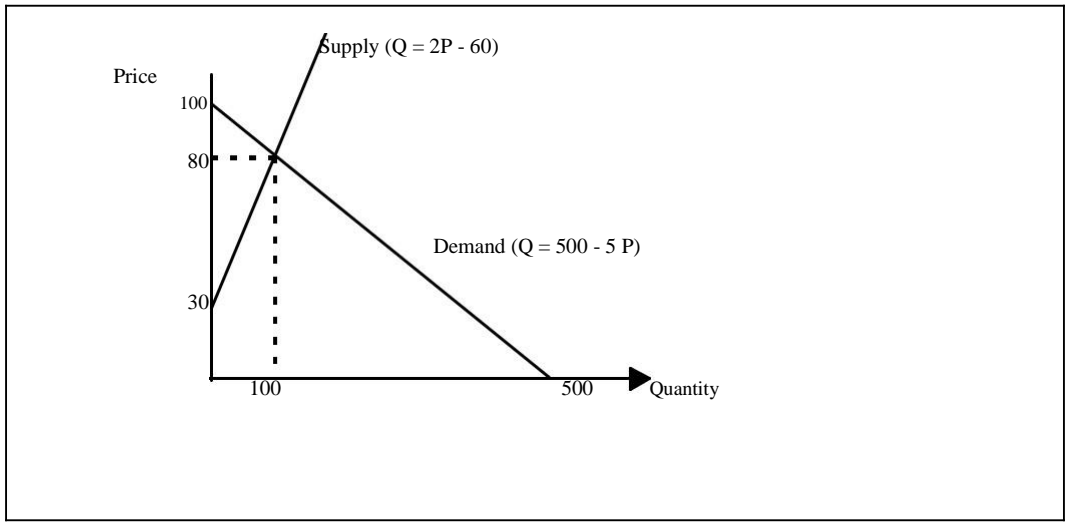

See the figure below.

b. Equilibrium quantity and price are 100 units and $80, respectively.
c. Consumer surplus = 1/2(100 − 80) × (100) = $1,000.
d. Note that before the excise tax, the inverse supply function is $P = 30 + .5Q^s$. A $2 excise tax shifts the inverse supply function up by the amount of the tax, so the inverse supply function after a $2 excise tax must be $P = 32 + .5\ Q^s$. This means that the supply function after the tax is $Q^s = 2P - 64$. [Note that this expression is equivalent to $Q^s = 2\ (P - 2) - 60$, since the producer must pay $2 to the government for each unit sold.] The demand function remains unchanged at $Q^d = 500 - 5P$. Setting $Q^s = Q^d$ and solving for price, we obtain P = $80.57. Plugging this price into either the demand or supply function yields the equilibrium quantity, Q = 97.14.
e. Consumer surplus (post tax) = 1/2(100 − 80.57) × (97.14) = $943.72.

Learning Objective: 02-02
Learning Objective: 02-04
Topic: Market equilibrium
Blooms: Apply
AACSB: Analytical Thinking
Difficulty: 03 Hard

163. The demand for your product has been estimated to be $Q^d_x = 7{,}880 - 4P_x - 2P_y + P_z - 0.1M$. The relevant price and income data are as follows: $P_x = 10$, $P_y = 15$, $P_z = 50$, M = 40,000.
a. Which goods are substitutes for X? Which are complements?
b. Is X an inferior or a normal good?
c. How much X will be purchased?
d. Graph the demand curve for X given the above information.
e. How will the demand curve change if M falls to 35,000?

© 2017 by McGraw-Hill Education. This is proprietary material solely for authorized instructor use. Not authorized for sale or distribution in any manner. This document may not be copied, scanned, duplicated, forwarded, distributed, or posted on a website, in whole or part.

Answer:

a. Z is a substitute for X, while Y is a complement for X.
b. X is an inferior good.
c. $Q^d_x = 7{,}880 - 4(10) - 2(15) + 50 - 0.1(40{,}000) = 3{,}860$.
d.

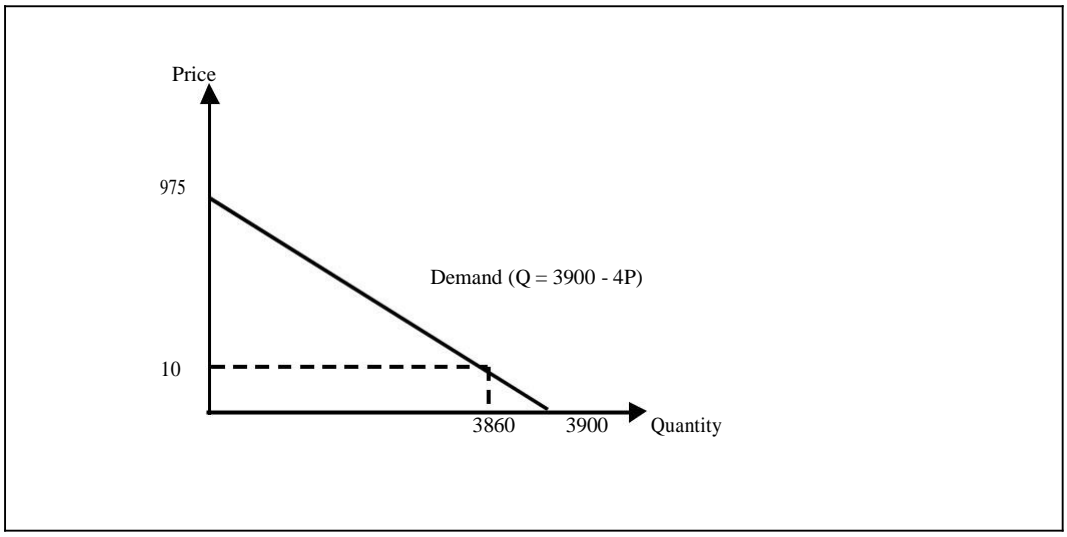

See the figure below.
e. The demand curve will shift out by 500.

Learning Objective: 02-01
Topic: Demand
Blooms: Apply
AACSB: Analytical Thinking
Difficulty: 02 Medium

164. Suppose the supply curve for a product is given by $Q^S_x = -300 + 4P_x + 2P_z$ and $P_x = 30$, $P_z = 40$.
a. How much X is produced?
b. What is the inverse supply curve for X given the above information?
c. Graph this supply curve.
d. Show what happens to this supply curve if the price of Z goes up by $10.

Answer:

a. $Q^S_x = -300 + 4(30) + 2(40) = -100$. Since negative output is impossible, quantity supplied is zero.
b. The inverse supply function is $P = 55 + Q/4$.
c.

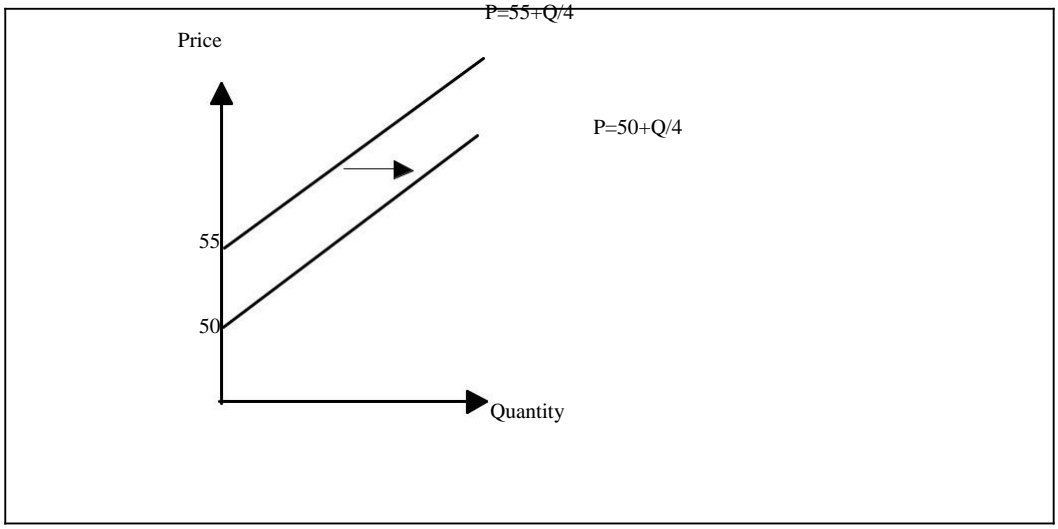

See figure below.
d. After a change in the price of Z, the inverse supply function becomes $P = 50 + Q/4$, as shown below. That is, for every price, the quantity supplied will increase by 20 units compared with the initial case.

© 2017 by McGraw-Hill Education. This is proprietary material solely for authorized instructor use. Not authorized for sale or distribution in any manner. This document may not be copied, scanned, duplicated, forwarded, distributed, or posted on a website, in whole or part.

Learning Objective: 02-01
Topic: Supply
Blooms: Apply
AACSB: Analytical Thinking
Difficulty: 02 Medium

165. Recently, the Brazilian Association of Citrus Exports (Abecitrus) announced that orange production would be down 25 percent this year because of poor weather conditions, disease, and tree stress resulting from three straight bumper crops. What effect will the decreased production of oranges have on the demand for tomato juice?

Answer: A 25 percent reduction in the production of oranges shifts the supply curve for oranges leftward, raising orange prices and decreasing the quantity demanded. Since oranges are inputs in production for orange juice, an increase in orange prices decreases the supply curve for orange juice, which causes orange juice prices to increase and the quantity demanded to decrease. Assuming orange juice and tomato juice are substitutes in consumption, higher orange juice prices cause consumers to switch from drinking orange juice to tomato juice. Thus, demand for tomato juice increases.
Learning Objective: 02-01
Learning Objective: 02-05
Topic: Comparative statics
Blooms: Understand
AACSB: Knowledge Application
Difficulty: 02 Medium

© 2017 by McGraw-Hill Education. This is proprietary material solely for authorized instructor use. Not authorized for sale or distribution in any manner. This document may not be copied, scanned, duplicated, forwarded, distributed, or posted on a website, in whole or part.