Test Bank for Microeconomics 10th Edition Colander 1259655504 9781259655500
Full link download
Test Bank:
https://testbankpack.com/p/test-bank-for-microeconomics-10th-edition-colander-1259655504-9781259655500/

Solution Manual:
https://testbankpack.com/p/solution-manual-for-microeconomics-10th-edition-colander-1259655504-9781259655500/

File: Chapter 02 The Production Possibility Model, Trade, and Globalization

True/False

[Question]
1. The production possibility model can be used to demonstrate the concept of opportunity cost.
Ans: True
AACSB: Reflective Thinking
Bloom's: Remember
Difficulty: 01 Easy
Learning Objective: 02-01
Topic: The Production Possibility Model
Feedback: The production possibility model shows all the possible production combinations and also demonstrates the trade-offs involved in moving from one combination to another.

[Question]
2. Production possibility curves are upward-sloping because increased production of one good implies reduced production of other goods.
Ans: False
AACSB: Reflective Thinking
Bloom's: Understand
Difficulty: 02 Medium
Learning Objective: 02-01
Topic: The Production Possibility Model
Feedback: Production possibility curves are downward-sloping. The rest of the statement is correct.

[Question]
3. An economy that operates inside its production possibility curve is less efficient than it would be if it were operating on its production possibility curve.
Ans: True
AACSB: Reflective Thinking
Bloom's: Understand
Difficulty: 02 Medium
Learning Objective: 02-01
Topic: The Production Possibility Model

Feedback: The production possibility curve represents the most output we can get with a given level of inputs. Operating inside that curve would mean that we can produce more with the given

inputs and, as long as we prefer more to less, represents a less efficient point than a point on the production possibility curve.

[Question]

4. If the principle of increasing marginal opportunity cost holds, the opportunity cost of producing each additional unit of a good should fall as production of that good rises.
Ans: False
AACSB: Reflective Thinking

© 2017 by McGraw-Hill Education. This is proprietary material solely for authorized instructor use. Not authorized for sale or distribution in any manner. This document may not be copied, scanned, duplicated, forwarded, distributed, or posted on a website, in whole or part.

Bloom's: Remember
Difficulty: 01 Easy
Learning Objective: 02-01
Topic: The Production Possibility Model
Feedback: See the definition of the principle of increasing marginal opportunity cost in the text.

[Question]
5. Productive efficiency is not achieved at any point inside the production possibility curve.
Ans: True
AACSB: Reflective Thinking
Bloom's: Understand
Difficulty: 02 Medium
Learning Objective: 02-02
Topic: Comparative Advantage
Feedback: Since it is always possible to reallocate resources at any point inside the production possibility curve in a way that increases output, these points do not represent productive efficiency.

[Question]
6. If a country has a comparative advantage in the production of a good, its resources are better suited to the production of that good than are the resources of other countries.
Ans: True
AACSB: Reflective Thinking
Bloom's: Remember
Difficulty: 01 Easy
Learning Objective: 02-02
Topic: Comparative Advantage
Feedback: See the definition of comparative advantage in the text.

[Question]
7. Two nations with differing comparative advantages will be able to consume more if they specialize and trade with each other than if they did not specialize or trade with each other. Ans: True
AACSB: Reflective Thinking
Bloom's: Understand
Difficulty: 02 Medium
Learning Objective: 02-03
Topic: Trade and Comparative Advantage
Feedback: Trade shifts production of each good to the country or countries with the lowest opportunity costs. As a consequence, total production rises and hence so does total consumption, allowing each country to consume more than if it did not trade.

[Question]
8. Two nations with differing comparative advantages will be able to consume more if each produces the good for which the opportunity cost is highest and trades for the good for which opportunity cost is lowest.

© 2017 by McGraw-Hill Education. This is proprietary material solely for authorized instructor use. Not authorized for sale or distribution in any manner. This document may not be copied, scanned, duplicated, forwarded, distributed, or posted on a website, in whole or part.

Ans: False
AACSB: Reflective Thinking
Bloom's: Understand
Difficulty: 02 Medium
Learning Objective: 02-03
Topic: Trade and Comparative Advantage
Feedback: Each country should produce that good for which opportunity cost is lowest (for which it has a comparative advantage in producing) and trade for the good for which opportunity cost is highest.

[Question]
9. The law of one price means that prices eventually will be the same in all countries and eventually countries will not have a reason to trade.
Ans: False
AACSB: Reflective Thinking
Bloom's: Remember
Difficulty: 01 Easy
Learning Objective: 02-04
Topic: Globalization and the Law of One Price
Feedback: Although the law of one price means that prices eventually will be the same in all countries, this happens because countries *do* trade. As long as the comparative advantages differ, there is a reason to trade.

Multiple Choice

[Question]
10. Which of the following cannot be determined by using a production possibility table? A. What combination of outputs can be produced
B. How much less of one output must be produced if more of another output is produced
C. What combination of outputs is best
D. How much output can be produced from a given level of inputs
Ans: C
AACSB: Reflective Thinking
Bloom's: Remember
Difficulty: Easy
Learning Objective: 02-01
Topic: The Production Possibility Model
Feedback: A production possibility table indicates what combinations of goods can be produced, not what combination is best.

[Question]
11. Suppose each of the following rows represents the choice faced by policy makers given the current set of U.S. institutions and technology. What is the opportunity cost of reducing unemployment from 8 percent to 4 percent?

© 2017 by McGraw-Hill Education. This is proprietary material solely for authorized instructor use. Not authorized for sale or distribution in any manner. This document may not be copied, scanned, duplicated, forwarded, distributed, or posted on a website, in whole or part.

Unemployment	Inflation
10	3
8	4
6	5
5	7
4	10

A. 4 percentage points of unemployment
B. 6 percentage points of unemployment
C. 6 percentage points of inflation
D. 4 percentage points of inflation
Ans: C
AACSB: Analytic
Bloom's: Apply
Difficulty: 03 Hard
Learning Objective: 02-01
Topic: The Production Possibility Model
Feedback: The opportunity cost is what must be given up. In this case, to reduce unemployment from 8 percent to 4 percent, inflation must rise from 4 percent to 10 percent. The change in the inflation rate is the opportunity cost of lowering unemployment.

[Question]
12. Investment in capital goods is one way to increase the standard of living in the future. Investment in capital goods, however, means that we must forgo consumption today. One of the trade-offs facing an economy is consumption today and consumption in the future. The following table presents such a trade-off. With this information we know that the opportunity cost of which of the following is the greatest?

Current consumption	Future consumption
800	100
750	260
650	340
600	380
550	400

A. increasing current consumption from 750 to 800
B. increasing current consumption from 650 to 750
C. increasing current consumption from 600 to 650
D. increasing current consumption from 550 to 600
Ans: A
AACSB: Analytic
Bloom's: Apply
Difficulty: 03 Hard
Learning Objective: 02-01
Topic: The Production Possibility Model
Feedback: The opportunity cost of increasing current consumption increases as current consumption rises. The opportunity cost of increasing consumption from 750 to 800 is 160 future

© 2017 by McGraw-Hill Education. This is proprietary material solely for authorized instructor use. Not authorized for sale or distribution in any manner. This document may not be copied, scanned, duplicated, forwarded, distributed, or posted on a website, in whole or part.

consumption units, but the opportunity cost of increasing current consumption from 550 to 600 is only 20 future consumption units.

[Question]
13. With the resources available, you can make the combinations of Ums and Umies (trinkets from a place called Bandarban) shown in the table. The opportunity cost of producing 60 Umies instead of 30 Umies is:

Number of Ums	Number of Umies
60	0
40	30
20	60
0	90

A. 10 Ums
B. 20 Ums
C. 30 Ums
D. 40 Ums
Ans: B
AACSB: Reflective Thinking
Bloom's: Understand
Difficulty: 02 Medium
Learning Objective: 02-01
Topic: The Production Possibility Model
Feedback: Producing an extra 30 Umies means not producing 20 (40 – 20) Ums.

[Question]
14. Evan can grow both roses and carnations in his garden. His production possibility table is shown below. If he is currently producing 110 roses, his opportunity cost of producing 40 more roses is:

Number of roses	Number of carnations
0	155
60	135
110	109
150	78
180	0

A. 20 carnations
B. 26 carnations
C. 31 carnations
D. 78 carnations
Ans: C
AACSB: Reflective Thinking
Bloom's: Understand
Difficulty: 02 Medium
Learning Objective: 02-01

© 2017 by McGraw-Hill Education. This is proprietary material solely for authorized instructor use. Not authorized for sale or distribution in any manner. This document may not be copied, scanned, duplicated, forwarded, distributed, or posted on a website, in whole or part.

Topic: The Production Possibility Model
Feedback: Producing an extra 40 roses means not producing 31 (109 – 78) carnations.

[Question]
15. Consider the table below, in which each production choice represents a point on a production possibility curve.

Choice	Eggs	Rye
A	10	0
B	8	10
C	6	20
D	4	30
E	2	40
F	0	50

This production possibility table could be graphed as a:
A. straight line with negative slope.
B. curved line with negative slope.
C. straight line with zero slope.
D. curved line with positive slope.
Ans: A
AACSB: Analytic
Bloom's: Apply
Difficulty: 03 Hard
Learning Objective: 02-01
Topic: The Production Possibility Model
Feedback: Graph each point and find out that the graph of the table is a straight line or realize that the opportunity cost of 10 rye is always 2 eggs. Constant opportunity costs are represented by a straight-line production possibility curve.

[Question]
16.

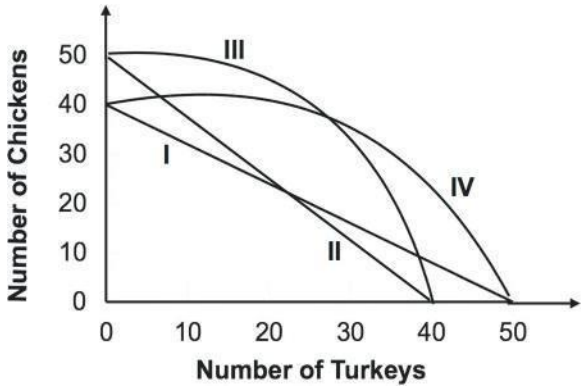

Refer to the graph below.

Suppose that the opportunity cost of producing 10 chickens is always 8 turkeys. Given this, the relevant production possibility curve must be:
A. I.
B. II.

© 2017 by McGraw-Hill Education. This is proprietary material solely for authorized instructor use. Not authorized for sale or distribution in any manner. This document may not be copied, scanned, duplicated, forwarded, distributed, or posted on a website, in whole or part.

C. III.
D. IV.
Ans: B
AACSB: Analytic
Bloom's: Apply
Difficulty: 03 Hard
Learning Objective: 02-01
Topic: The Production Possibility Model
Feedback: This is the only curve along which opportunity cost is constant and equal to 0.8 turkeys per chicken.

[Question]
17.

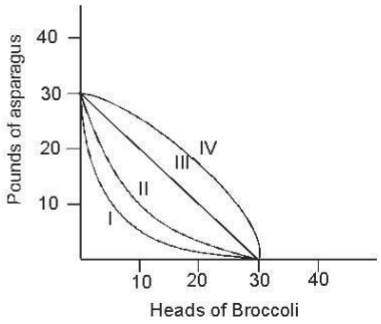

The production possibility table below on the left is for growing broccoli and asparagus in a 320-square-foot garden in one season.

Production Possibility

broccoli	asparagus
30	0
20	18
10	26
0	30

Which curve on the graph on the right corresponds to this table?
A. I
B. II
C. III
D. IV
Ans: D
AACSB: Analytic
Bloom's: Apply
Difficulty: 03 Hard
Learning Objective: 02-01
Topic: The Production Possibility Model
Feedback: Each curve has the same anchor. To determine the correct curve, look at how opportunity cost changes as you choose more broccoli. As you choose more broccoli, the opportunity cost per broccoli increases, meaning the production possibility curve is bowed outward.

[Question]
18. Because you can get more of one good only by giving up some of another good, the shape of a production possibility curve is:
A. upward-sloping.
B. perfectly vertical.

© 2017 by McGraw-Hill Education. This is proprietary material solely for authorized instructor use. Not authorized for sale or distribution in any manner. This document may not be copied, scanned, duplicated, forwarded, distributed, or posted on a website, in whole or part.

C. perfectly horizontal.
D. downward-sloping.
Ans: D
AACSB: Reflective Thinking
Bloom's: Understand
Difficulty: 02 Medium
Learning Objective: 02-01
Topic: The Production Possibility Model
Feedback: The negative slope of a production possibility curve represents the opportunity cost concept—you get more of one benefit only if you get less of another benefit.

[Question]
19.

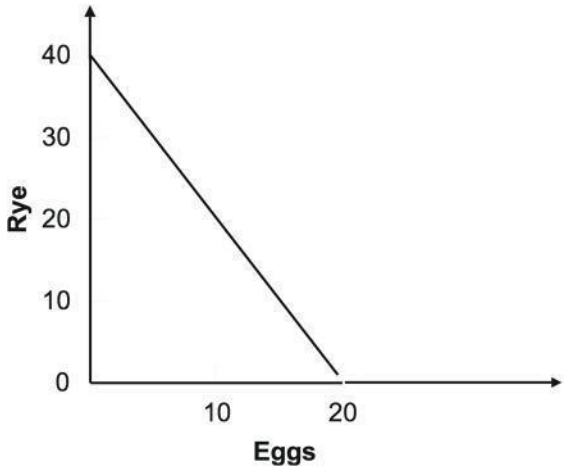

Refer to the production possibility curve for Ricardia below.

The graph indicates that with the resources and technology it has available, Ricardia:
A. can produce either 40 units of rye or 20 units of eggs. B.
can produce both 40 units of rye and 20 units of eggs. C.
cannot produce both 20 units of rye and 10 units of eggs.
D. cannot produce both 20 units of rye and 5 units of eggs.
Ans: A
AACSB: Reflective Thinking
Bloom's: Understand
Difficulty: 02 Medium
Learning Objective: 02-01
Topic: The Production Possibility Model
Feedback: From this graph we can tell that with the given inputs, the following combinations are possible [eggs, rye]: (20, 0), (15, 10), (10, 20), (5, 30), and (0, 40).

© 2017 by McGraw-Hill Education. This is proprietary material solely for authorized instructor use. Not authorized for sale or distribution in any manner. This document may not be copied, scanned, duplicated, forwarded, distributed, or posted on a website, in whole or part.

[Question]
20.

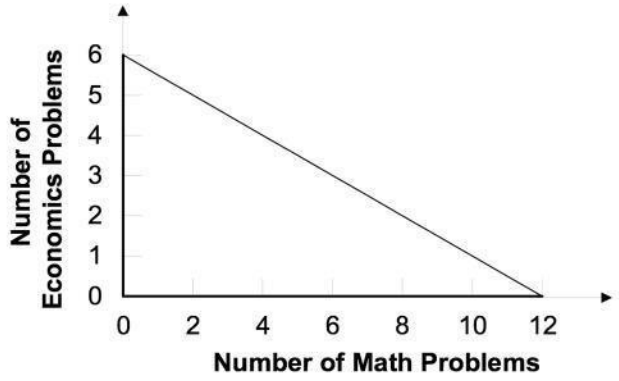

Refer to the graph below.

Laura's production possibility curve for math and economics problems in one night is shown in the graph. Her opportunity cost of finishing six math problems instead of four math problems is:
A. one economics problem.
B. two economics problems.
C. three economics problems.
D. four economics problems.
Ans: A
AACSB: Reflective Thinking
Bloom's: Understand
Difficulty: 02 Medium
Learning Objective: 02-01
Topic: The Production Possibility Model
Feedback: Finishing two more math problems means not finishing one (4 – 3) economics problem.

[Question]
21.

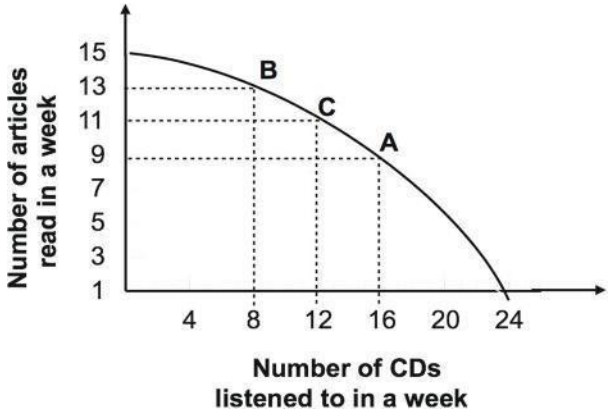

Given the production possibility curve shown, the opportunity cost of listening to each additional CD when moving from point B to point A is on average:

© 2017 by McGraw-Hill Education. This is proprietary material solely for authorized instructor use. Not authorized for sale or distribution in any manner. This document may not be copied, scanned, duplicated, forwarded, distributed, or posted on a website, in whole or part.

A. ½ article.
B. 1 article.
C. 2 articles.
D. 3 articles.
Ans: A
AACSB: Reflective Thinking
Bloom's: Understand
Difficulty: 02 Medium
Learning Objective: 02-01
Topic: The Production Possibility Model
Feedback: Moving from point B to point A means giving up 4 articles for 8 CDS. Thus, the opportunity cost is 4/8, or 1/2 article.

[Question]
22.

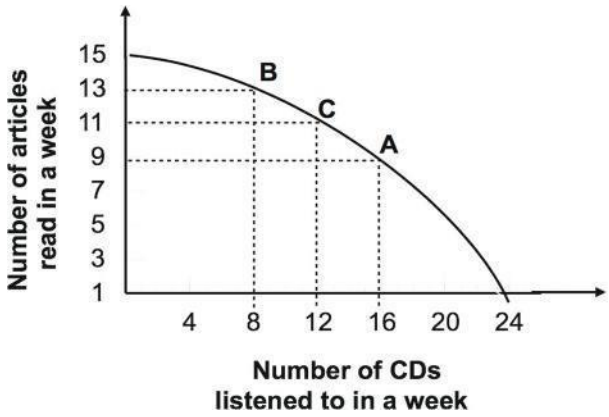

Refer to the graph shown. Given the production possibility curve, the opportunity cost of reading 2 more articles when you are already reading 11 articles is on average:

A. ½ CD per article.
B. 2 CDs per article.
C. 2/3 CD per article.
D. 3 CDs per article.
Ans: B
AACSB: Reflective Thinking
Bloom's: Understand
Difficulty: 02 Medium
Learning Objective: 02-01
Topic: The Production Possibility Model
Feedback: Moving from C to B means giving up 4 CDs for 2 articles, or 2 CDs per article.

[Question]
23. If a production possibility curve representing a trade-off between a grade in English and a grade in math has a negative slope, we know that:
A. there is a direct relationship between grades in English and grades in math. B. there is no relationship between grades in English and grades in math.

© 2017 by McGraw-Hill Education. This is proprietary material solely for authorized instructor use. Not authorized for sale or distribution in any manner. This document may not be copied, scanned, duplicated, forwarded, distributed, or posted on a website, in whole or part.

C. there is an inverse relationship between grades in English and grades in math.
D. one can get better grades in English only if one gets better grades in math.
Ans: C
AACSB: Reflective Thinking
Bloom's: Understand
Difficulty: 02 Medium
Learning Objective: 02-01
Topic: The Production Possibility Model
Feedback: The negative slope of the production possibility curve implies that one can get better grades in English only by sacrificing better grades in math.

[Question]
24. Given a production possibility curve for good X (on the x-axis) and good Y (on the y-axis), the opportunity cost of increasing good X is greatest when the slope of the production possibility curve is:
A. –6.
B. –4.
C. 6.
D. 4. Ans: A AACSB:
Analytic Bloom's:
Analyze Difficulty: 03
Hard Learning Objective:
02-01

Topic: The Production Possibility Model
Feedback: A slope of –6 means that one must give up 6Y to get 1X. A slope of –4 means that one must give up only 4Y to get 1X.

[Question]
25.

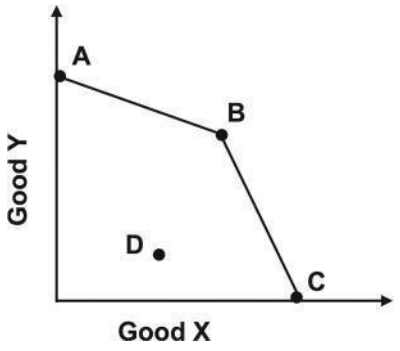

Refer to the graph shown. In the graph, the opportunity cost of good X in terms of good Y is:

A. higher along segment AB than along segment BC.
B. lower along segment AB than along segment BC.
C. the same everywhere on the two segments.
D. always increasing as we move from A to C.

© 2017 by McGraw-Hill Education. This is proprietary material solely for authorized instructor use. Not authorized for sale or distribution in any manner. This document may not be copied, scanned, duplicated, forwarded, distributed, or posted on a website, in whole or part.

Ans: B
AACSB: Analytic
Bloom's: Analyze
Difficulty: 03 Hard
Learning Objective: 02-01
Topic: The Production Possibility Model
Feedback: The slope of the production possibility curve represents the opportunity cost of producing one good in terms of another. Since this slope is greater along BC than along AB, the opportunity cost of producing X in terms of Y is higher along the former. Note that the slope is constant along both BC and AB and slope changes only when we move from one segment to the other.

[Question]
26.

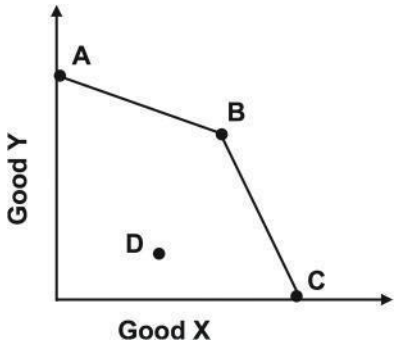

In the graph shown, what change would increase production efficiency?

A. moving from A to D
B. moving from A to B
C. moving from C to D
D. moving from D to B
Ans: D
AACSB: Reflective Thinking
Bloom's: Understand
Difficulty: 02 Medium
Learning Objective: 02-02
Topic: Comparative Advantage
Feedback: Efficiency is increased when a given quantity of inputs is reallocated in such a way as to produce more of each good. Operating inside the production possibility curve is less efficient than an economy operating on its production possibility curve would be.

[Question]
27. England has a relatively cool and cloudy climate that is ill suited for grape growing. It can produce 200 units of wine for every 400 units of cloth. Portugal, in contrast, has a relatively warm and sunny climate that is good for growing grapes. It can produce 200 units of wine for every 100 units of cloth. Which country has the higher opportunity cost of producing cloth? A. Portugal: 2 units of wine for every unit of cloth
B. England: 2 units of wine for every unit of cloth

© 2017 by McGraw-Hill Education. This is proprietary material solely for authorized instructor use. Not authorized for sale or distribution in any manner. This document may not be copied, scanned, duplicated, forwarded, distributed, or posted on a website, in whole or part.

C. Portugal: ½ unit of wine for every unit of cloth
D. England: ½ unit of cloth for every unit of wine
Ans: A
AACSB: Analytic
Bloom's: Apply
Difficulty: 03 Hard
Learning Objective: 02-01
Topic: The Production Possibility Model
Feedback: The opportunity cost for England of producing 1 unit of cloth is ½ unit of wine. The opportunity cost for Portugal of producing 1 unit of cloth is 2 units of wine. Therefore, Portugal has the higher opportunity cost.

[Question]
28. Increasing marginal opportunity cost means that the production possibility curve is:
A. bowed in so that for every additional unit of one good given up, you get fewer and fewer units of the other good.
B. bowed in so that for every additional unit of one good given up, you get more and more units of the other good.
C. bowed out so that for every additional unit of a good given up, you get fewer and fewer units of the other good.
D. bowed out so that for every additional unit of one good given up, you get more and more units of the other good.
Ans: C
AACSB: Reflective Thinking
Bloom's: Understand
Difficulty: 02 Medium
Learning Objective: 02-01
Topic: The Production Possibility Model
Feedback: Increasing marginal opportunity cost means that as you continue to give up equal amounts of one good, you obtain less and less of the other good.

[Question]
29. This production possibility table illustrates:

Eggs	Rye
10	0
8	10
6	20
4	30
2	40
0	50

A. increasing marginal opportunity cost.
B. decreasing marginal opportunity cost.
C. constant marginal opportunity cost.
D. zero opportunity cost.
Ans: C
AACSB: Analytic

© 2017 by McGraw-Hill Education. This is proprietary material solely for authorized instructor use. Not authorized for sale or distribution in any manner. This document may not be copied, scanned, duplicated, forwarded, distributed, or posted on a website, in whole or part.

Bloom's: Apply
Difficulty: 03 Hard
Learning Objective: 02-01
Topic: The Production Possibility Model
Feedback: Since one must always give up 2 eggs for 10 more units of rye, opportunity cost is unchanging.

[Question]
30. The principle of increasing marginal opportunity costs states that the initial opportunity costs are:
A. high but decrease the more you concentrate on the activity.
B. low but increase the more you concentrate on the activity.
C. high but increase the more you concentrate on the activity.
D. low but decrease the more you concentrate on the activity.
Ans: B
AACSB: Reflective Thinking
Bloom's: Remember
Difficulty: 01 Easy
Learning Objective: 02-01
Topic: The Production Possibility Model
Feedback: The principle of increasing marginal opportunity cost states that to get more of something, one must give up ever-increasing quantities of something else. This implies that initial opportunity costs are low, but increase the more you concentrate on the activity.

[Question]
31. To graphically demonstrate the principle of increasing marginal opportunity cost, the production possibility curve must be:
A. flat.
B. straight. C.
bowed out. D.
bowed in.
Ans: C
AACSB: Reflective Thinking
Bloom's: Understand
Difficulty: 02 Medium
Learning Objective: 02-01
Topic: The Production Possibility Model
Feedback: When the production possibility curve is bowed out, as you increase production of one good, the slope of the curve becomes steeper. This implies that more and more of the other good must be given up. This follows the principle of increasing marginal opportunity cost.

[Question]
32. If there were decreasing marginal opportunity costs, the production possibility curve would be:
A. flat.
B. straight.

© 2017 by McGraw-Hill Education. This is proprietary material solely for authorized instructor use. Not authorized for sale or distribution in any manner. This document may not be copied, scanned, duplicated, forwarded, distributed, or posted on a website, in whole or part.

C. bowed out.
D. bowed in.
Ans: D
AACSB: Analytic
Bloom's: Analyze
Difficulty: 03 Hard
Learning Objective: 02-01
Topic: The Production Possibility Model
Feedback: When the production possibility curve is bowed in, as you increase production of one good, the slope of the curve becomes flatter; that is, less and less of the other good must be given up, and so marginal opportunity cost is decreasing.

[Question]
33.

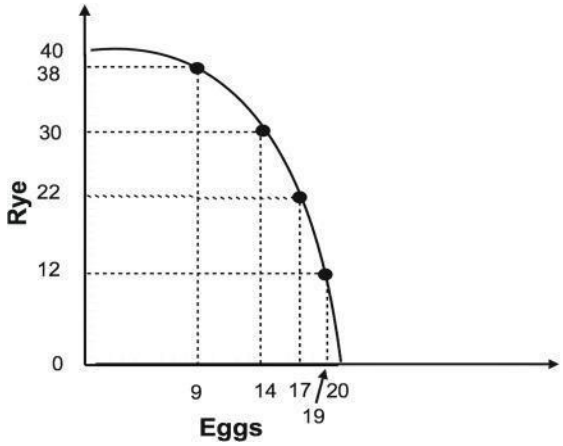

Refer to the graph below.

The graph indicates that as more eggs are produced, the marginal opportunity cost of:
A. both eggs and rye increases.
B. eggs increases while the marginal opportunity cost of rye remains constant.
C. eggs increases while the marginal opportunity cost of rye decreases.
D. eggs decreases while the marginal opportunity cost of rye remains constant. Ans: C
AACSB: Analytic
Bloom's: Apply
Difficulty: 03 Hard
Learning Objective: 02-01
Topic: The Production Possibility Model
Feedback: Since the production possibility curve is bowed outward, we know that it demonstrates the principle of increasing opportunity cost. As more eggs are produced, the marginal opportunity cost of eggs increases and the marginal opportunity cost of rye decreases.

© 2017 by McGraw-Hill Education. This is proprietary material solely for authorized instructor use. Not authorized for sale or distribution in any manner. This document may not be copied, scanned, duplicated, forwarded, distributed, or posted on a website, in whole or part.

[Question]
34.

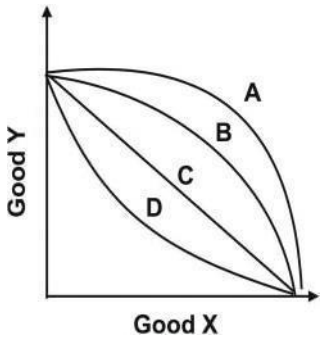

Refer to the graph below.

With which curve does the opportunity cost of an additional unit of good Y decrease as more units of good Y are produced?
A. A
B. B
C. C
D. D
Ans: D
AACSB: Analytic
Bloom's: Analyze
Difficulty: 03 Hard
Learning Objective: 02-01
Topic: The Production Possibility Model
Feedback: A production possibility curve that exhibits decreasing marginal opportunity cost must be bowed inward.

[Question]
35. When you produce cars, it is enormously expensive to produce one car, but then the costs per car decrease as more are produced. This would be an example of:
A. increasing marginal opportunity costs.
B. decreasing marginal opportunity costs.
C. constant marginal opportunity costs.
D. increasing returns to scale.
Ans: B
AACSB: Reflective Thinking
Bloom's: Understand
Difficulty: 02 Medium
Learning Objective: 02-01
Topic: The Production Possibility Model
Feedback: If the marginal cost of producing additional cars declines as more cars are produced, the opportunity cost rises at a decreasing rate.

© 2017 by McGraw-Hill Education. This is proprietary material solely for authorized instructor use. Not authorized for sale or distribution in any manner. This document may not be copied, scanned, duplicated, forwarded, distributed, or posted on a website, in whole or part.

[Question]
36. The principle of increasing marginal opportunity cost does not hold in which of the following cases?
A. All inputs are equally adaptable to the production of all goods.
B. Some inputs are more adaptable to the production of certain goods. C.
Some inputs are less adaptable to the production of certain goods.
D. Each input is adaptable to the production of a limited number of goods.
Ans: A
AACSB: Reflective Thinking
Bloom's: Understand
Difficulty: 02 Medium
Learning Objective: 02-01
Topic: The Production Possibility Model
Feedback: In this case, opportunity costs will not increase as inputs are transferred from the production of one good to the production of another since all inputs are equally effective in the production of all goods.

[Question]
37. The principle of increasing marginal opportunity cost holds in which of the following cases? A. All inputs are equally adaptable to the production of all goods.
B. The production possibility curve is a downward-sloping straight line.
C. Some inputs are better for producing particular goods.
D. Each input can be used to produce only one good.
Ans: C
AACSB: Reflective Thinking
Bloom's: Understand
Difficulty: 02 Medium
Learning Objective: 02-01
Topic: The Production Possibility Model
Feedback: The principle of increasing marginal opportunity cost is based on the assumption that different resources have varying levels of effectiveness in the production of different goods.

[Question]
38. If you move from a point inside the production possibility curve to a point on the production possibility curve, it follows that efficiency is:
A. increased because the economy is now on the production possibility curve.
B. increased only if production of both goods increases.
C. increased as long as the combined output of both goods
increases. D. reduced if less of one good is produced.
Ans: A
AACSB: Reflective Thinking
Bloom's: Understand
Difficulty: 02 Medium
Learning Objective: 02-02
Topic: Comparative Advantage

© 2017 by McGraw-Hill Education. This is proprietary material solely for authorized instructor use. Not authorized for sale or distribution in any manner. This document may not be copied, scanned, duplicated, forwarded, distributed, or posted on a website, in whole or part.

Feedback: According to the text, efficiency is increased when the economy moves from a point inside the production possibility curve to a point on this curve. This is the case because resources are allocated more effectively as a result of this movement.

[Question]
39.

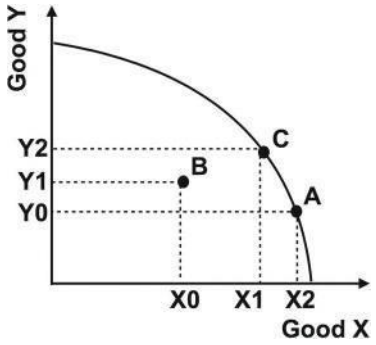

Refer to the graph below.

As you move from point A to point B:
A. production efficiency is increased because we have more of good X.
B. production efficiency is decreased because we have less of good Y.
C. production efficiency is decreased because we are no longer on the production possibility curve.
D. the change in efficiency is unclear.
Ans: C
AACSB: Reflective Thinking
Bloom's: Understand
Difficulty: 02 Medium
Learning Objective: 02-02
Topic: Comparative Advantage
Feedback: According to the text, efficiency is achieved only when the economy is on the production possibility curve. Points inside this frontier are inefficient because more output can always be obtained by reallocating resources.

[Question]
40.

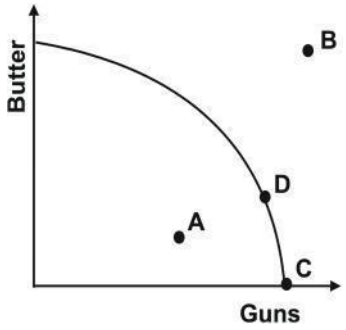

Refer to the graph below.

Given the production possibility curve, which point is unattainable?

© 2017 by McGraw-Hill Education. This is proprietary material solely for authorized instructor use. Not authorized for sale or distribution in any manner. This document may not be copied, scanned, duplicated, forwarded, distributed, or posted on a website, in whole or part.

A. A
B. B
C. C
D. D
Ans: B
AACSB: Reflective Thinking
Bloom's: Remember
Difficulty: 01 Easy
Learning Objective: 02-02
Topic: Comparative Advantage
Feedback: A production possibility curve shows the combinations of output than can be obtained from a given quantity of inputs. All points outside the curve are unattainable, and so B is unattainable.

[Question]
41.

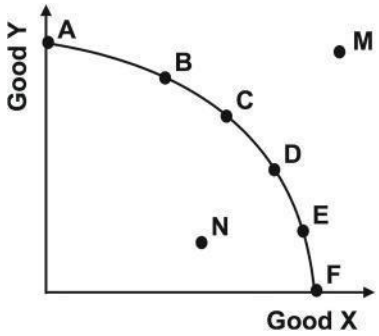

Refer to the graph below.

Productive efficiency is achieved at what points?
A. A, B, and M
B. C, D, and N
C. A, C, and F
D. M, D, and E
Ans: C
AACSB: Reflective Thinking
Bloom's: Remember
Difficulty: 01 Easy
Learning Objective: 02-02
Topic: Comparative Advantage
Feedback: Productive efficiency is achieved when as much output as possible is obtained from a given amount of resources. Points on the production possibility curve (i.e., A through F) represent points of productive efficiency. Points inside the curve (i.e., N) represent points of productive inefficiency (N). Points outside the curve (i.e., M) are unattainable.

[Question]
42.

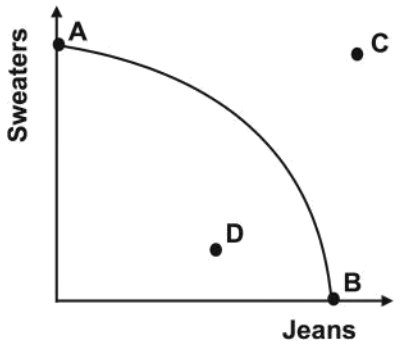

Refer to the graph below.

© 2017 by McGraw-Hill Education. This is proprietary material solely for authorized instructor use. Not authorized for sale or distribution in any manner. This document may not be copied, scanned, duplicated, forwarded, distributed, or posted on a website, in whole or part.

Productive inefficiency occurs at what point?
A. A
B. B
C. C D.
D Ans:
D
AACSB: Reflective Thinking
Bloom's: Understand
Difficulty: 02 Medium
Learning Objective: 02-02
Topic: Comparative Advantage
Feedback: Efficiency is not achieved at D because resources can be reallocated in such a way as to produce more of both goods.

[Question]
43. The term *efficiency* involves achieving a goal
as: A. quickly as possible.
B. cheaply as possible.
C. well as possible.
D. steadily as
possible. Ans: B
AACSB: Reflective Thinking
Bloom's: Remember
Difficulty: 01 Easy
Learning Objective: 02-02
Topic: Comparative Advantage
Feedback: See the definition of efficiency in the text.

[Question]
44. In election campaigns, presidents often promise more of everything (that is, more guns and more butter). What would help those elected president fulfill that promise?
A. The economy becomes more efficient.
B. The United States limits imports into the country.
C. Illegal immigration into the United States is severely limited.
D. A minimum wage bill is passed.

© 2017 by McGraw-Hill Education. This is proprietary material solely for authorized instructor use. Not authorized for sale or distribution in any manner. This document may not be copied, scanned, duplicated, forwarded, distributed, or posted on a website, in whole or part.

Ans: A
AACSB: Reflective Thinking
Bloom's: Remember
Difficulty: 01 Easy
Learning Objective: 02-02
Topic: Comparative Advantage
Feedback: Assuming no trade, to get more of both goods, there must be an increase in inputs or an increase in productive efficiency.

[Question]
45.

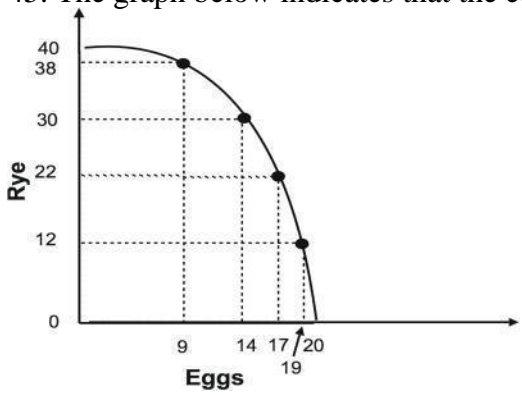

The graph below indicates that the economy can produce both:

A. 20 units of eggs and 5 units of rye, although this would not be production efficient.
B. 10 units of eggs and 20 units of rye, although this would not be production efficient.
C. 20 units of eggs and 5 units of rye, and this would be production efficient.
D. 10 units of eggs and 20 units of rye, and this would be production efficient.
Ans: B
AACSB: Reflective Thinking
Bloom's: Understand
Difficulty: 02 Medium
Learning Objective: 02-02
Topic: Comparative Advantage
Feedback: Producing 20 eggs and 5 units of rye is unattainable. Producing 10 units of eggs and 20 units of rye is inside the production possibility curve, whereas 40 units of rye is on the production possibility curve so that the first combination is less efficient than the second.

[Question]
46.

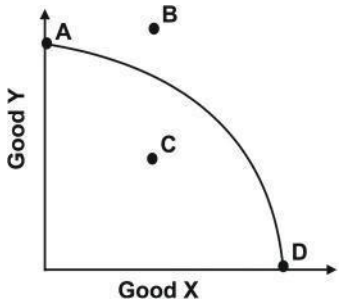

Refer to the graph below.

© 2017 by McGraw-Hill Education. This is proprietary material solely for authorized instructor use. Not authorized for sale or distribution in any manner. This document may not be copied, scanned, duplicated, forwarded, distributed, or posted on a website, in whole or part.

If the production possibility curve shifts along the Good Y axis, which point will remain as a point of efficiency?
A. A
B. B
C. C
D. D
Ans: D
AACSB: Reflective Thinking
Bloom's: Understand
Difficulty: 02 Medium
Learning Objective: 02-02
Topic: Comparative Advantage
Feedback: If the production possibility curve shifts along its y-axis, the x-intercept will remain the same. Point D will remain efficient. Point B may become efficient, but was originally unobtainable.

[Question]
47.

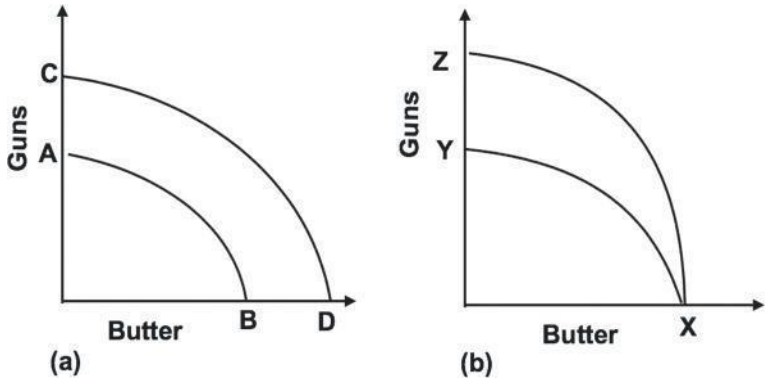

Refer to the graphs shown. The discovery of a new supply of resources used only in the production of guns can be shown by which movement?

A. From A to B to C to D in diagram a
B. From C to D to A to B in diagram a
C. From X to Y to X to Z in diagram b
D. From X to Z to X to Y in diagram b
Ans: C
AACSB: Reflective Thinking
Bloom's: Understand
Difficulty: 02 Medium
Learning Objective: 02-02
Topic: Comparative Advantage
Feedback: Since the new resources will not increase the maximum amount of butter that can be increased but will increase the maximum number of guns, the production possibility curve will rotate up, staying anchored at X.

[Question]

© 2017 by McGraw-Hill Education. This is proprietary material solely for authorized instructor use. Not authorized for sale or distribution in any manner. This document may not be copied, scanned, duplicated, forwarded, distributed, or posted on a website, in whole or part.

48.

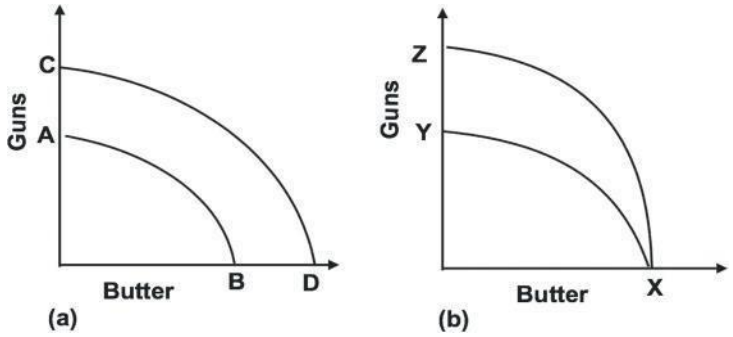

Refer to the graph shown. Destruction of some of the resources necessary to produce both guns and butter would result in what movement?

A. From A to B to C to D in diagram a.
B. From C to D to A to B in diagram a.
C. From X to Y to X to Z in diagram b.
D. From X to Z to X to Y in diagram b.
Ans: B
AACSB: Reflective Thinking
Bloom's: Understand
Difficulty: 02 Medium
Learning Objective: 02-02
Topic: Comparative Advantage
Feedback: If inputs used in the production of both goods are destroyed, the maximum possible output of both good falls, causing the production possibility curve to shift in along both axes.

[Question]
49.

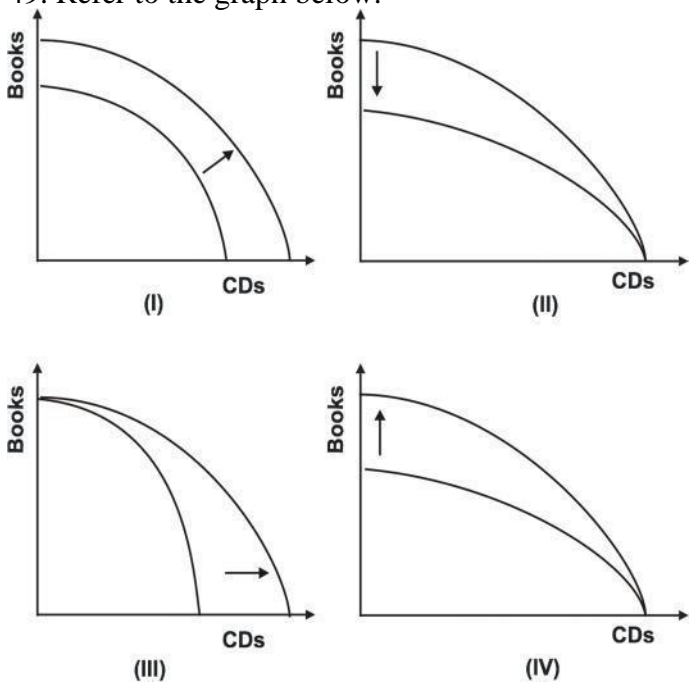

Refer to the graph below.

© 2017 by McGraw-Hill Education. This is proprietary material solely for authorized instructor use. Not authorized for sale or distribution in any manner. This document may not be copied, scanned, duplicated, forwarded, distributed, or posted on a website, in whole or part.

In the 1980s, desktop publishing reduced the cost of producing books. Assuming no change in the cost of producing CDs, which of the shifts reflects this change in technology?
A. I
B. II
C. III
D. IV
Ans: D
AACSB: Reflective Thinking
Bloom's: Understand
Difficulty: 02 Medium
Learning Objective: 02-02
Topic: Comparative Advantage
Feedback: When the cost of producing books is reduced, more books will be produced thus shifting the Y-axis up. The production of CDs will remain unchanged. Since the technological development will increase the production of books but not affect the production of CDs, the correct shift is IV.

[Question]
50.

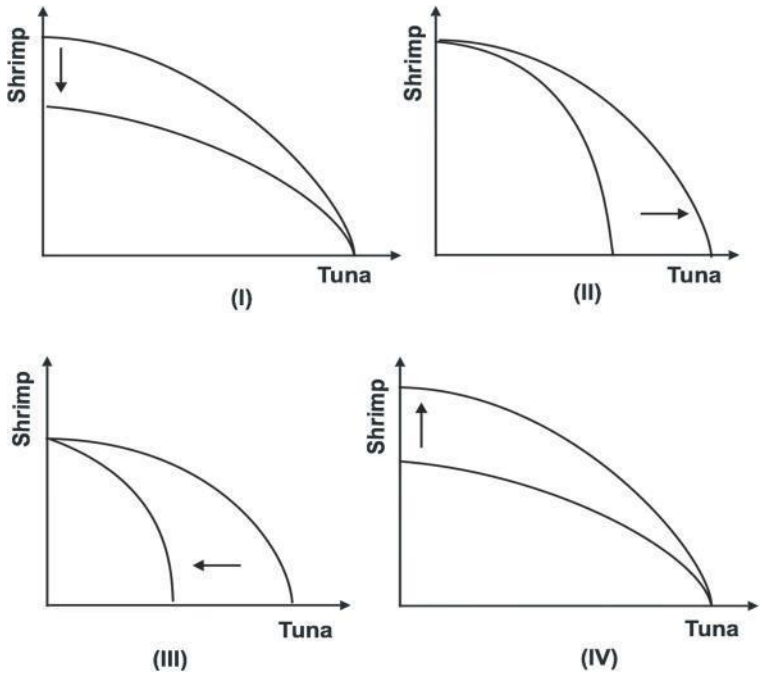

Refer to the graph below.

Which of the shifts explains what would happen to the production possibility curve if restrictions were imposed on tuna fishing?
A. I
B. II
C. III
D. IV

© 2017 by McGraw-Hill Education. This is proprietary material solely for authorized instructor use. Not authorized for sale or distribution in any manner. This document may not be copied, scanned, duplicated, forwarded, distributed, or posted on a website, in whole or part.

Ans: C
AACSB: Reflective Thinking
Bloom's: Understand
Difficulty: 02 Medium
Learning Objective: 02-02
Topic: Comparative Advantage
Feedback: Restrictions will decrease the production of tuna but will not alter the production of shrimp, making III the correct choice.

[Question]
51.

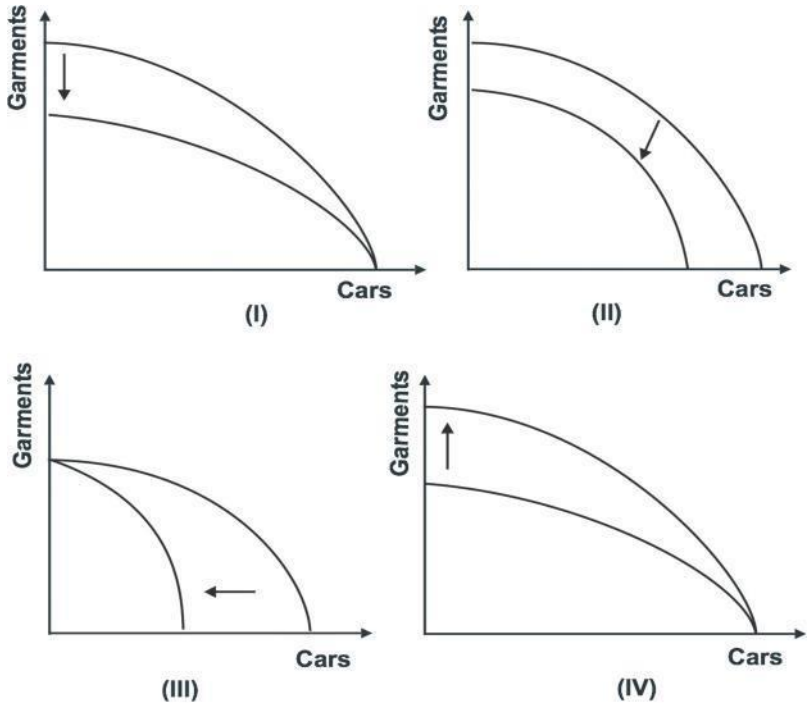

Refer to the graph below.

Which of the shifts explains what would happen to the production possibility curve if a cyclone destroys five major garment factories in the Philippines?
A. I
B. II
C. III
D. IV
Ans: A
AACSB: Reflective Thinking
Bloom's: Understand
Difficulty: 02 Medium
Learning Objective: 02-02
Topic: Comparative Advantage
Feedback: Since the cyclone will reduce the production of garments but not alter the production of cars, I is the correct choice.

© 2017 by McGraw-Hill Education. This is proprietary material solely for authorized instructor use. Not authorized for sale or distribution in any manner. This document may not be copied, scanned, duplicated, forwarded, distributed, or posted on a website, in whole or part.

[Question]
52.

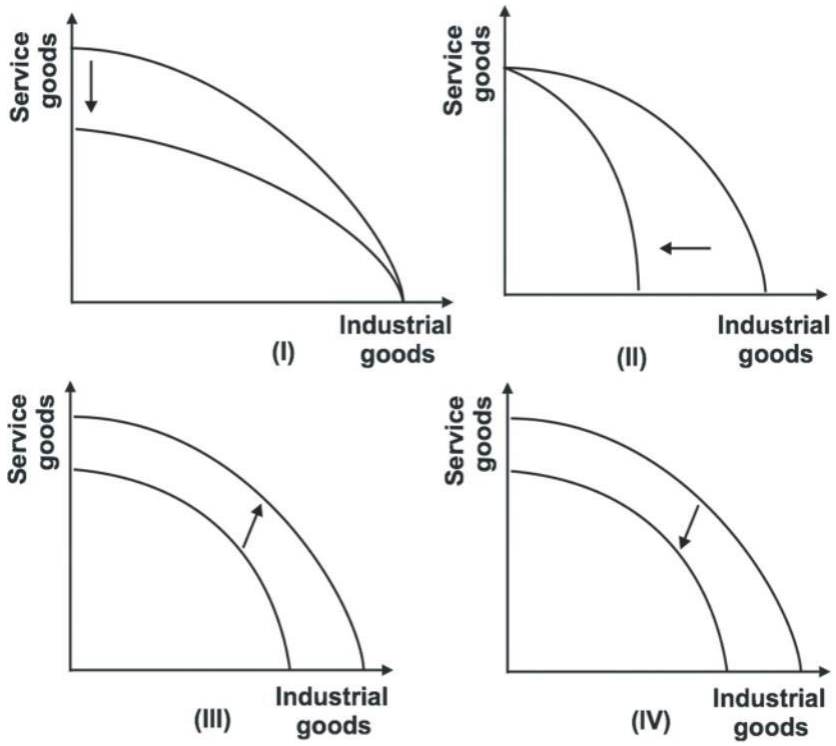

Refer to the graph below.

Which of the shifts explains what will happen to the production possibility curve if political unrest and strikes disrupt all sectors of an economy equally?
A. I
B. II
C. III
D. IV
Ans: D
AACSB: Reflective Thinking
Bloom's: Understand
Difficulty: 02 Medium
Learning Objective: 02-02
Topic: Comparative Advantage
Feedback: Since the entire economy will be adversely affected, the entire production possibility curve will shift in.

[Question]
53.

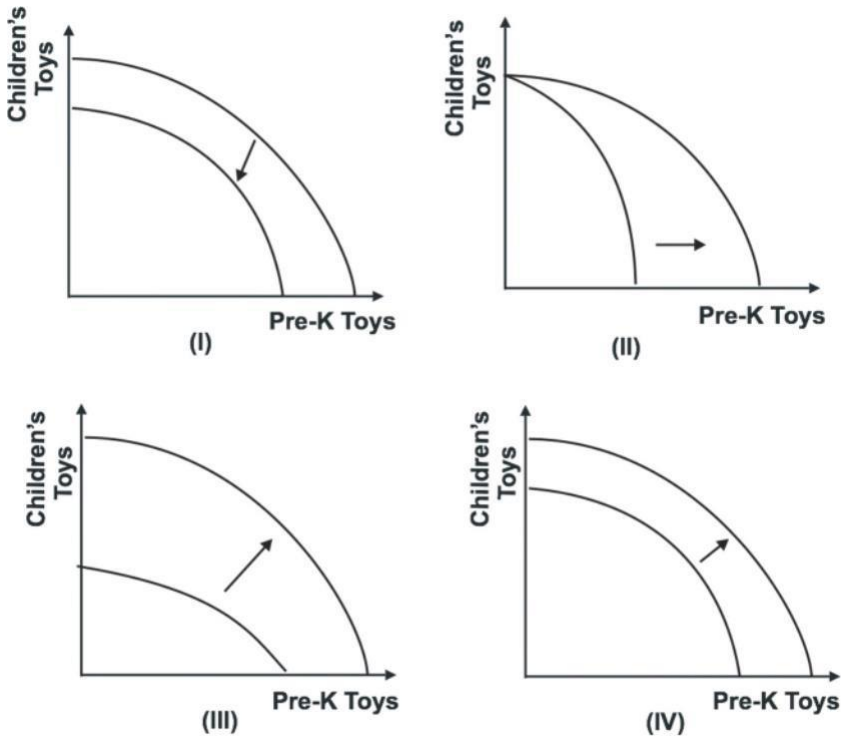

Refer to the graph below.

© 2017 by McGraw-Hill Education. This is proprietary material solely for authorized instructor use. Not authorized for sale or distribution in any manner. This document may not be copied, scanned, duplicated, forwarded, distributed, or posted on a website, in whole or part.

Which of the shifts explains what would happen to the production possibility curve if improved technologies increased the production of prekindergarten (Pre-K) toys by 25 percent and the production of children's toys by 50 percent?
A. I
B. II
C. III
D. IV
Ans: C
AACSB: Analytic
Bloom's: Apply
Difficulty: 03 Hard
Learning Objective: 02-02
Topic: Comparative Advantage
Feedback: Technological development will increase the production of both toys but will increase the production of children's toys by a greater percentage, making III the correct answer.

[Question]
54.

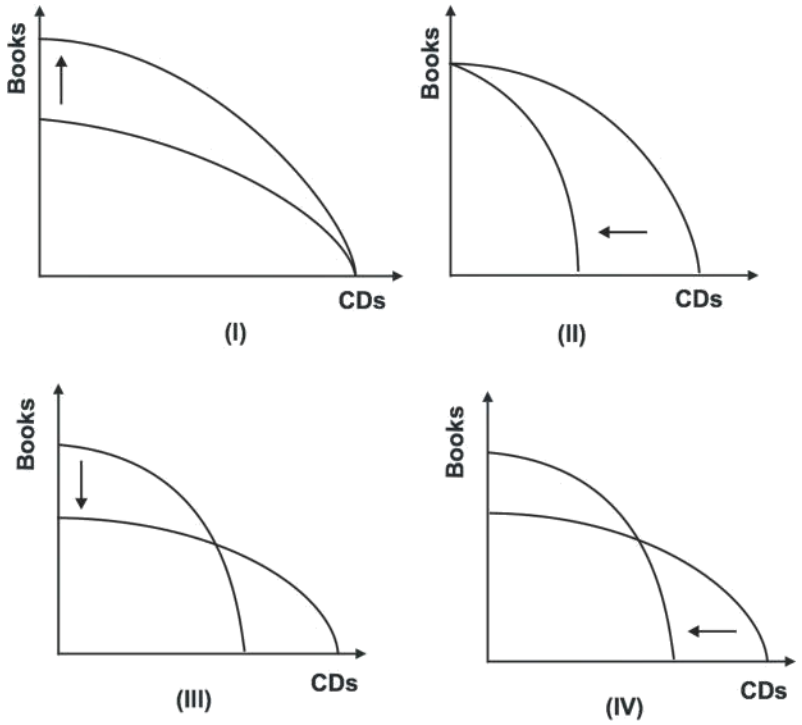

Refer to the graph below.

© 2017 by McGraw-Hill Education. This is proprietary material solely for authorized instructor use. Not authorized for sale or distribution in any manner. This document may not be copied, scanned, duplicated, forwarded, distributed, or posted on a website, in whole or part.

Which of the shifts explains what will happen to the production possibility curve if the cost of producing books goes down while the cost of producing CDs goes up?
A. I
B. II
C. III
D. IV
Ans: D
AACSB: Analytic
Bloom's: Apply
Difficulty: 03 Hard
Learning Objective: 02-02
Topic: Comparative Advantage
Feedback: Since the technological developments will increase the maximum amount of books that can be produced and reduce the maximum amount of CDs, the production possibility curve will pivot as in IV.

[Question]
55. A resource is said to have a comparative advantage if:
A. it is better suited to the production of one good than to the production of an alternative good.
B. it is equally suited to the production of all goods.
C. its suitability to the production of one good changes as it produces more of that good.
D. its suitability to the production of one good does not change as it produces more of that good. Ans: A
AACSB: Reflective Thinking
Bloom's: Remember

© 2017 by McGraw-Hill Education. This is proprietary material solely for authorized instructor use. Not authorized for sale or distribution in any manner. This document may not be copied, scanned, duplicated, forwarded, distributed, or posted on a website, in whole or part.

Difficulty: 01 Easy
Learning Objective: 02-02
Topic: Comparative Advantage
Feedback: The definition of comparative advantage is the ability to be better suited to the production of one good than to the production of another good.

[Question]
56. If no resources had a comparative advantage in the production of any good, the production possibility curve would be:
A. bowed outward.
B. bowed inward.
C. a horizontal line.
D. a downward-sloping straight line.
Ans: D
AACSB: Reflective Thinking
Bloom's: Understand
Difficulty: 02 Medium
Learning Objective: 02-02
Topic: Comparative Advantage
Feedback: Since there is no comparative advantage, you need not give up ever-increasing quantities of one good to gain more of another good. The opportunity cost of gaining more of one good is constant, and the production possibility curve is a straight line connecting the maximum points for each good.

[Question]
57. If a country takes advantage of the comparative advantage of some resources over others, its production possibility curve is likely to be:
A. flat.
B. straight.
C. bowed outward.
D. bowed inward.
Ans: C
AACSB: Reflective Thinking
Bloom's: Understand
Difficulty: 02 Medium
Learning Objective: 02-02
Topic: Comparative Advantage
Feedback: If a country takes advantage of its comparative advantage, this means that it is relatively better at producing one good over another. An outward-bowed production possibility curve reflects this comparative advantage. As the country produces that good for which it does not have a comparative advantage, it must give up ever-increasing amounts of that good for which it has a comparative advantage.

© 2017 by McGraw-Hill Education. This is proprietary material solely for authorized instructor use. Not authorized for sale or distribution in any manner. This document may not be copied, scanned, duplicated, forwarded, distributed, or posted on a website, in whole or part.

[Question]
58. Which of the following is the best example of an economic precept?
A. Predictable irrationality
B. The supply/demand model
C. The production possibility
model D. Laissez-faire
Ans: D
AACSB: Reflective Thinking
Bloom's: Remember
Difficulty: 01 Easy
Learning Objective: 02-03
Topic: Trade and Comparative Advantage
Feedback: Predictable irrationality is an assumption. The supply/demand model is a model as is the production possibility model. Laissez-faire is a precept since it is the application of a model along with normative judgment about the relevance of the model and its assumptions to the real world.

[Question]
59. Laissez-faire is an economic:
A. theorem because it is based on deductive analysis of a model that is based on
assumptions. B. theorem because it is the logical conclusion of a model with carefully stated relationships among variables.
C) precept because it is based on a model and normative judgments about the relevance of the model to the real world.
D. precept because it is the logical conclusion of a model with widely held
assumptions. Ans: C
AACSB: Reflective Thinking
Bloom's: Understand
Difficulty: 02 Medium
Learning Objective: 02-03
Topic: Trade and Comparative Advantage
Feedback: Laissez-faire is the application of a model along with a normative judgment about the relevance of the model and its assumptions to the real world. Thus, it is a precept, not a theorem.

[Question]
60. According to Adam Smith, individuals are directed to do those things for which they have a comparative advantage by:
A. their self interest.
B. corporate management.
C. government policy.
D. the educational system.
Ans: A
AACSB: Reflective Thinking
Bloom's: Remember
Difficulty: 01 Easy
Learning Objective: 02-03

© 2017 by McGraw-Hill Education. This is proprietary material solely for authorized instructor use. Not authorized for sale or distribution in any manner. This document may not be copied, scanned, duplicated, forwarded, distributed, or posted on a website, in whole or part.

Topic: Trade and Comparative Advantage
Feedback: According to Smith, it is not from the benevolence of the butcher, the brewer, or the baker that we expect our dinner but from their regard to their own interest.

[Question]
61. The text attributes the growth of economies over the last 200 years largely to: A. the development of markets.
B. the discovery of additional resources.
C. a decrease in the size of the world population. D. laissez-faire policies.
Ans: A
AACSB: Reflective Thinking
Bloom's: Remember
Difficulty: 01 Easy
Learning Objective: 02-03
Topic: Trade and Comparative Advantage
Feedback: The text attributes growth to the development of markets and the effect of trade on production.

[Question]
62. Given the production possibility tables for the First and Second Bakeries shown, we know that the opportunity cost of producing cookies:

First Bakery		Second Bakery	
Cookies	Pies	Cookies	Pies
0	18	0	9
10	12	30	6
20	6	60	3
30	0	90	0

A. is higher at First Bakery.
B. is higher at Second Bakery.
C. is the same at both bakeries.
D. cannot be computed without further information.
Ans: A
AACSB: Reflective Thinking
Bloom's: Understand
Difficulty: 02 Medium
Learning Objective: 02-02
Topic: Comparative Advantage
Feedback: The opportunity cost of producing cookies at First Bakery is 6 pies for every 10 cookies, or 0.6 pie for each cookie. At Second Bakery, the opportunity cost of producing cookies is 3 pies for every 30 cookies, or 0.1 pie per cookie.

[Question]
63. Given the production possibility tables for First and Second Bakeries shown, we know that the opportunity cost of producing pies:

© 2017 by McGraw-Hill Education. This is proprietary material solely for authorized instructor use. Not authorized for sale or distribution in any manner. This document may not be copied, scanned, duplicated, forwarded, distributed, or posted on a website, in whole or part.

First Bakery		Second Bakery	
Cookies	Pies	Cookies	Pies
0	18	0	9
10	12	30	6
20	6	60	3
30	0	90	0

A. is higher at First Bakery.
B. is higher at Second Bakery.
C. is the same at both bakeries.
D. cannot be computed without further information.
Ans: B
AACSB: Reflective Thinking
Bloom's: Understand
Difficulty: 02 Medium
Learning Objective: 02-02
Topic: Comparative Advantage
Feedback: The opportunity cost of producing pies at First Bakery is 10 cookies for every 6 pies, or 1.67 cookies for each pie. At Second Bakery, the opportunity cost of producing pies is 30 cookies for every 3 pies, or 10 cookies per pie.

[Question]
64. Given the production possibility tables for First and Second Bakeries shown, we can determine that:

First Bakery		Second Bakery	
Cookies	Pies	Cookies	Pies
0	18	0	9
10	12	30	6
20	6	60	3
30	0	90	0

A. First Bakery has a comparative advantage in the production of both goods.
B. Second Bakery has a comparative advantage in the production of pies.
C. First Bakery has a comparative advantage in the production of pies.
D. neither bakery has a comparative advantage.
Ans: C
AACSB: Reflective Thinking
Bloom's: Understand
Difficulty: 02 Medium
Learning Objective: 02-02
Topic: Comparative Advantage
Feedback: Since the opportunity cost of producing pies is lower at First Bakery than at Second Bakery, First Bakery has a comparative advantage in producing pies.

[Question]
65. Mexico has a comparative advantage in producing corn:
A. if its opportunity cost of producing corn is higher than the opportunity cost in other countries.
B. if its opportunity cost of producing corn is the same as the opportunity cost in other countries.

© 2017 by McGraw-Hill Education. This is proprietary material solely for authorized instructor use. Not authorized for sale or distribution in any manner. This document may not be copied, scanned, duplicated, forwarded, distributed, or posted on a website, in whole or part.

C. if its opportunity cost of producing corn is lower than the opportunity cost in other countries.
D. regardless of the opportunity cost in other countries.
Ans: C
AACSB: Reflective Thinking
Bloom's: Remember
Difficulty: 01 Easy
Learning Objective: 02-02
Topic: Comparative Advantage
Feedback: A country has a comparative advantage in the production of a good if its opportunity cost of producing that good is less than that of other countries.

[Question]
66. Suppose New Zealand uses one unit of labor to produce a kiwi and two units of labor to produce an apple. Suppose Australia uses two units of labor to produce a kiwi and one unit of labor to produce an apple. In this case, New Zealand:
A. has a comparative advantage in producing apples.
B. has a comparative advantage in producing kiwis.
C. has a comparative advantage in producing both goods.
D. does not have a comparative advantage in producing either good. Ans: B
AACSB: Analytic
Bloom's: Analyze
Difficulty: 03 Hard
Learning Objective: 02-03
Topic: Trade and Comparative Advantage
Feedback: The opportunity cost of a kiwi in New Zealand is half an apple since apple production is reduced by half when a unit of labor is transferred from apple production to kiwi production to increase kiwi production by one. The opportunity cost of a kiwi in Australia is two apples since apple production is reduced by two when two units of labor are transferred from apple production to kiwi production to increase kiwi production by one.

[Question]
67. Two countries that specialize their production along the lines of comparative advantage and then trade with each other will be able to:
A. both produce and consume more.
B. produce more and consume less.
C. produce less and consume more.
D. both produce and consume less.
Ans: A
AACSB: Reflective Thinking
Bloom's: Understand
Difficulty: 02 Medium
Learning Objective: 02-03
Topic: Trade and Comparative Advantage

© 2017 by McGraw-Hill Education. This is proprietary material solely for authorized instructor use. Not authorized for sale or distribution in any manner. This document may not be copied, scanned, duplicated, forwarded, distributed, or posted on a website, in whole or part.

Feedback: Specialization increases efficiency, which results in higher production. Because more output is produced by the two countries as a result of specialization, both countries will have higher consumption after trade.

[Question]
68. Suppose that in Colombia one unit of labor can produce 8 tons of papayas or 2 tons of bananas and in Brazil, one unit of labor can produce either 4 tons of papayas or 1 ton of bananas. Given this information, which of the following statements is true?
A. Columbia has a comparative advantage in producing papayas but not bananas. B. Columbia has a comparative advantage in producing papayas and bananas.
C. These countries would increase combined consumption if they specialized and traded.
D. These countries cannot gain from trading.
Ans: D
AACSB: Analytic
Bloom's: Apply
Difficulty: 03 Hard
Learning Objective: 02-03
Topic: Trade and Comparative Advantage
Feedback: Because each must give up 4 tons of papayas to increase its production of bananas by 1 ton, neither has a comparative advantage and there will be no gains from trade.

[Question]
69. Suppose that in Colombia one unit of labor can produce 8 tons of papayas or 2 tons of bananas and in Brazil, one unit of labor can produce either 2 tons of papayas or 4 tons of bananas. If each country has two units of labor, which of the following consumption combinations can be attained only with trade?
A. Brazil consumes 8 tons of bananas and no papayas.
B. Colombia consumes 16 tons of papayas and no bananas. C. Brazil consumes 2 tons of papayas and 4 tons of bananas.
D. Colombia consumes 8 tons of papayas and 4 tons of bananas.
Ans: D
AACSB: Analytic
Bloom's: Apply
Difficulty: 03 Hard
Learning Objective: 02-03
Topic: Trade and Comparative Advantage
Feedback: This consumption combination can be reached only through trade as it requires three units of labor to produce in Colombia and only two are available. Colombia could reach this consumption bundle by producing 16 tons of papayas and then trading 8 tons of papayas to Brazil for 4 tons of bananas. Note that all the other consumption combinations can be produced without trade.

[Question]
70. Suppose that in Slovakia one unit of labor can produce either 16 tons of wheat or 32 tons of soy and in Poland one unit of labor can produce either 4 tons of wheat or 2 tons of soy. Given this information, which of the following statements is true?

© 2017 by McGraw-Hill Education. This is proprietary material solely for authorized instructor use. Not authorized for sale or distribution in any manner. This document may not be copied, scanned, duplicated, forwarded, distributed, or posted on a website, in whole or part.

A. Slovakia has a comparative advantage in producing neither wheat nor soy.
B. Slovakia has a comparative advantage in producing both wheat and soy.
C. Poland has a comparative advantage in producing soy but not wheat.
D. Poland has a comparative advantage in producing wheat but not soy.
Ans: D
AACSB: Analytic
Bloom's: Apply
Difficulty: 03 Hard
Learning Objective: 02-03
Topic: Trade and Comparative Advantage
Feedback: Slovakia must give up 2 tons of soy to increase wheat production by 1 ton whereas Poland has to give up only 1/2 a ton of soy, and so Poland has a comparative advantage in producing wheat.

[Question]
71. Suppose that in Slovakia one unit of labor can produce either 20 tons of wheat or 40 tons of soy and in Poland one unit of labor can produce either 40 tons of wheat or 20 tons of soy. If each country has two units of labor, which of the following consumption combinations can be attained only with trade?
A. Slovakia consumes 80 tons of soy.
B. Slovakia consumes 30 tons of both soy and
wheat. C. Poland consumes 80 tons of wheat.
D. Poland consumes 40 tons of wheat and 20 tons of soy.
Ans: B
AACSB: Analytic
Bloom's: Apply
Difficulty: 03 Hard
Learning Objective: 02-03
Topic: Trade and Comparative Advantage
Feedback: Slovakia can reach this consumption combination by producing 80 tons of soy and then trading 50 tons of soy to Poland for 30 tons of wheat. Note that all the other consumption combinations can be produced without trade.

[Question]
72. The production possibility curves of two countries are given below:

Legoland		Elmoland	
Chocolate	Textiles	Chocolate	Textiles
30	0	60	0
20	20	30	15
15	30	20	20
0	60	0	30

Refer to the production possibility curves of the two countries. Without trade, the most each country could produce would be:
A. 15 chocolate and 15 textiles.
B. 20 chocolate and 20 textiles.

© 2017 by McGraw-Hill Education. This is proprietary material solely for authorized instructor use. Not authorized for sale or distribution in any manner. This document may not be copied, scanned, duplicated, forwarded, distributed, or posted on a website, in whole or part.

C. 30 chocolate and 30 textiles.
D. 60 chocolate and 60 textiles.
Ans: B
AACSB: Reflective Thinking
Bloom's: Understand
Difficulty: 02 Medium
Learning Objective: 02-03
Topic: Trade and Comparative Advantage
Feedback: 20-20 is on the curve. Better results are not possible.

[Question]
73. The production possibility curves of two countries are given below:

Legoland		Elmoland	
Chocolate	Textiles	Chocolate	Textiles
30	0	60	0
20	20	30	15
15	30	20	20
0	60	0	30

Refer to the production possibility curves of the two countries. If they specialized and traded, which of the following is the largest bundle each country could have? A. 15 chocolate and 15 textiles
B. 20 chocolate and 20 textiles
C. 30 chocolate and 30 textiles
D. 60 chocolate and 60 textiles
Ans: C
AACSB: Reflective Thinking
Bloom's: Understand
Difficulty: 02 Medium
Learning Objective: 02-03
Topic: Trade and Comparative Advantage
Feedback: Combined, they can produce 60 of each good, which comes to 30-30 when split evenly.

[Question]
74. The production possibility frontiers of Northland and Southland are given. Without trade, Northland produces and consumes 20 apples and 5 bananas and Southland produces and consumes 10 apples and 40 bananas. Could they increase their consumption bundle by changing production and trading?

Northland		Southland	
Apples	Bananas	Apples	Bananas
30	0	30	0
20	5	20	20
10	10	10	40
0	15	0	60

© 2017 by McGraw-Hill Education. This is proprietary material solely for authorized instructor use. Not authorized for sale or distribution in any manner. This document may not be copied, scanned, duplicated, forwarded, distributed, or posted on a website, in whole or part.

A. No; Southland does at least as well at producing both, so it would have no incentive to trade.
B. Yes; they could gain 75 bananas and 60 apples.
C. Yes; they could gain up to 60 apples without losing bananas
D. Yes; they could gain up to 15 bananas without losing apples. Ans: D
AACSB: Analytic
Bloom's: Apply
Difficulty: 03 Hard
Learning Objective: 02-03
Topic: Trade and Comparative Advantage
Feedback: Without trade, 30 apples and 45 bananas are produced. With specialization, a position of 30 apples and 60 bananas is possible.

[Question]
75.

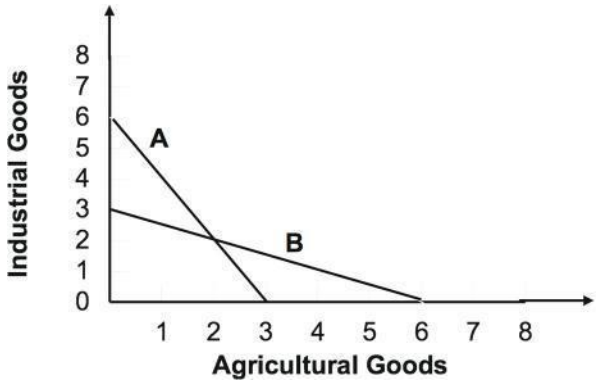

Refer to the graph shown.

Suppose Country X exports agricultural goods to Country Y in exchange for industrial goods. This pattern of trade increases consumption in both countries only if:
A. X and Y share production possibility curve A.
B. X's production possibility curve is B and Y's is A.
C. X's production possibility curve is A and Y's is B.
D. X and Y share production possibility curve B.
Ans: B
AACSB: Analytic
Bloom's: Analyze
Difficulty: 03 Hard
Learning Objective: 02-03
Topic: Trade and Comparative Advantage
Feedback: Since the opportunity cost of producing agricultural goods is lower along B than in A (and vice versa for industrial goods), trade based on comparative advantage will occur only if X's production possibility is B and Y's is A.

[Question]
76.

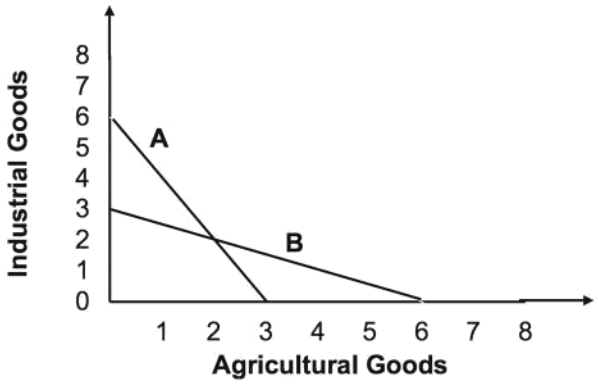

Refer to the graph shown.

© 2017 by McGraw-Hill Education. This is proprietary material solely for authorized instructor use. Not authorized for sale or distribution in any manner. This document may not be copied, scanned, duplicated, forwarded, distributed, or posted on a website, in whole or part.

If Countries X and Y face the production possibility curves A and B, respectively, Country X has a comparative advantage in the production of:
A. neither agricultural goods nor industrial goods.
B. both agricultural goods and industrial goods.
C. agricultural goods only.
D. industrial goods only.
Ans: D
AACSB: Reflective Thinking
Bloom's: Understand
Difficulty: 02 Medium
Learning Objective: 02-03
Topic: Trade and Comparative Advantage
Feedback: Country X is represented by curve A. It must give up 1/2 an agricultural good to produce 1 additional industrial good. Country Y must give up 2 agricultural goods to produce 1 additional industrial good. Therefore, Country X has a comparative advantage in the production of industrial goods.

[Question]
77.

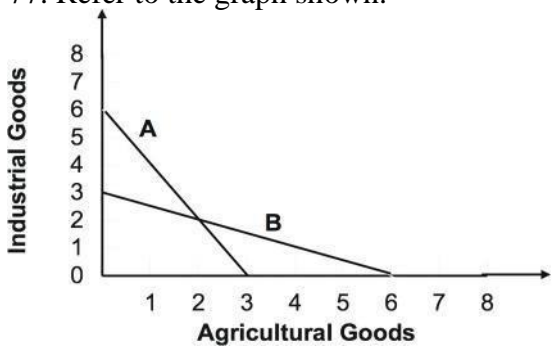

Refer to the graph shown.

If Countries X and Y face the production possibility curves A and B, respectively, Country Y has a comparative advantage in the production of:
A. neither agricultural goods nor industrial goods.
B. both agricultural goods and industrial goods.
C. agricultural goods only.
D. industrial goods only.

© 2017 by McGraw-Hill Education. This is proprietary material solely for authorized instructor use. Not authorized for sale or distribution in any manner. This document may not be copied, scanned, duplicated, forwarded, distributed, or posted on a website, in whole or part.

Ans: C
AACSB: Reflective Thinking
Bloom's: Understand
Difficulty: 02 Medium
Learning Objective: 02-03
Topic: Trade and Comparative Advantage
Feedback: Country X is represented by curve A. It must give up 2 industrial goods to produce 1 additional agricultural good. Country Y must give up 1/2 an industrial good to produce 1 additional agricultural good. Therefore, Country Y has a comparative advantage in the production of agricultural goods.

[Question]
78. Up through the early decades of the 20th century, many countries remained closed to trade, charging high tariffs or imposing strict quotas on imported goods. In 1948, 23 countries joined the General Agreement on Tariffs and Trade (GATT), which sought to set out rules for trade and enhance future negotiations. The reduction in tariffs as a result of GATT probably brought about: A. a decrease in consumption.
B. an increase in consumption.
C. no change in consumption.
D. a reduction in domestic production.
Ans: B
AACSB: Reflective Thinking
Bloom's: Understand
Difficulty: 02 Medium
Learning Objective: 02-03
Topic: Trade and Comparative Advantage
Feedback: By reducing the barriers to trade, countries probably were able to specialize in the goods for which they had lowest opportunity cost and trade, which would increase consumption for all countries.

[Question]
79. John can clean the house in three hours and do the laundry in four. Jane can clean the house in two hours or do the laundry in two. Can they benefit by specialization and trade?
A. Neither can benefit because John has nothing to offer.
B. John could benefit from an exchange, but Jane cannot because she is better at both. C. Both can benefit because John has a comparative advantage in laundry.
D. Both can benefit because John has a comparative advantage in cleaning.
Ans: D
AACSB: Reflective Thinking
Bloom's: Understand
Difficulty: 02 Medium
Learning Objective: 02-03
Topic: Trade and Comparative Advantage
Feedback: Calculate the opportunity costs. It costs John 3/4 of a laundry to clean, whereas it costs Jane 1 laundry to clean. The law of comparative advantage implies that even people who have little talent can be productive and useful members of society.

© 2017 by McGraw-Hill Education. This is proprietary material solely for authorized instructor use. Not authorized for sale or distribution in any manner. This document may not be copied, scanned, duplicated, forwarded, distributed, or posted on a website, in whole or part.

[Question]
80. John and Jane Smith are both economists who are deciding how to split household chores of cooking and cleaning. They discover that John has a comparative advantage in cooking. Does this discovery tell them anything about comparative advantage in cleaning?
A. No; both or neither may have a comparative advantage in cleaning.
B. No; either one may have a comparative advantage in cleaning.
C. Yes; John must also have a comparative advantage in cleaning. D. Yes; Jane must have a comparative advantage in cleaning. Ans: D
AACSB: Reflective Thinking
Bloom's: Understand
Difficulty: 02 Medium
Learning Objective: 02-03
Topic: Trade and Comparative Advantage
Feedback: In a two-good situation, a comparative advantage in one good necessarily implies a comparative disadvantage in the other good.

[Question]
81. Countries gain from trade by producing:
A. the goods they produce at the highest opportunity cost.
B. the goods they can produce at the lowest opportunity cost.
C. where the production possibility curve has a slope of –1.
D. all goods in equal amounts.
Ans: B
AACSB: Reflective Thinking
Bloom's: Understand
Difficulty: 02 Medium
Learning Objective: 02-03
Topic: Trade and Comparative Advantage
Feedback: The principle that the lowest cost rules is the basis for the gains from trade because countries that produce a good at the lowest cost have a comparative advantage in the production of that good.

[Question]
82. Trade based on comparative advantage benefits:
A. consumers in all countries.
B. consumers in some countries but hurts consumers in other countries.
C. neither producers nor consumers.
D. producers in all countries but not consumers. Ans: A
AACSB: Reflective Thinking
Bloom's: Remember
Difficulty: 01 Easy
Learning Objective: 02-03
Topic: Trade and Comparative Advantage

© 2017 by McGraw-Hill Education. This is proprietary material solely for authorized instructor use. Not authorized for sale or distribution in any manner. This document may not be copied, scanned, duplicated, forwarded, distributed, or posted on a website, in whole or part.

Feedback: Trade based on comparative advantage increases the efficiency of production, which results in more goods available to consumers.

[Question]
83. The text argues that the United States has had a comparative advantage in goods and services that:
A. require creativity and innovation.
B. are artistic and well crafted.
C. are mass-
produced. D. are
luxury goods. Ans: A
AACSB: Reflective Thinking
Bloom's: Remember
Difficulty: 01 Easy
Learning Objective: 02-04
Topic: Globalization and the Law of One Price
Feedback: See the text.

[Question]
84. The Apple iPod has been a trendy product. It was designed by Apple in the United States, manufactured in factories in Asia, and sold throughout the world. Many other firms, both American and foreign, began to try to develop alternatives to the iPod. The iPod is an example of American comparative advantage in:
A. innovation.
B. mass production.
C. hand production.
D. consumerism.
Ans: A
AACSB: Reflective Thinking
Bloom's: Remember
Difficulty: 01 Easy
Learning Objective: 02-04
Topic: Globalization and the Law of One Price
Feedback: The text argues that the United States has had a comparative advantage in goods and services that require creativity and innovation. Apple and its iPod seem to be good examples.

[Question]
85. In China many farmers have switched from producing rice to producing vegetables and fruit because they can earn a great deal more money from these specialty crops. Within China there are some who applaud this change, but others worry that China soon may become dependent on rice imports. Even with the low cost of Chinese labor, does the fact that China is importing rice suggest that other countries now have a comparative advantage in rice production?
A. No; China must have a comparative advantage in rice if it imports
rice. B. Yes; but only if there are other countries with even cheaper labor.
C. Yes; countries with more expensive labor can offset that cost with abundant land and farm equipment.

© 2017 by McGraw-Hill Education. This is proprietary material solely for authorized instructor use. Not authorized for sale or distribution in any manner. This document may not be copied, scanned, duplicated, forwarded, distributed, or posted on a website, in whole or part.

D. Maybe; because rice is a standardized product, the role of innovation and creativity in its production is important.
Ans: C
AACSB: Reflective Thinking
Bloom's: Understand
Difficulty: 02 Medium
Learning Objective: 02-04
Topic: Globalization and the Law of One Price
Feedback: Countries with more expensive labor can offset that cost with abundant land and farm equipment.

[Question]
86. According to the law of one price,
A. it is illegal to pay different people different amounts for the same work.
B. it is illegal to charge different people different amounts for the same product.
C. competition, combined with transferable goods and resources, drives the prices of similar goods toward equality.
D. competition, combined with inherent advantages, drives the prices of similar goods toward equality.
Ans: C
AACSB: Reflective Thinking
Bloom's: Remember
Difficulty: 01 Easy
Learning Objective: 02-04
Topic: Globalization and Law of One Price
Feedback: See the definition of law of one price in the text.

[Question]
87. Which of the following is an example of the law of one price?
A. Exchange rates tend to have equivalent values. For example, one euro equals one U.S. dollar.
B. Because people have essentially the same basic needs wherever they live, they tend to buy the same bundle of goods.
C. Because wages are so much lower in China, eventually all U.S. jobs will be outsourced to China, leaving the United States to import all goods at one price.
D. Because their countries have similar institutions, computer programmers in Germany and the United States either are or will be paid about the same. Ans: D

AACSB: Reflective Thinking
Bloom's: Remember
Difficulty: 01 Easy
Learning Objective: 02-04
Topic: Globalization and Law of One Price
Feedback: The law of one price states that the wages of workers in one country will not differ significantly from the wages of workers in another institutionally similar country. Exchange rates might change to equilibrate these salaries. They are rarely equal on a one-to-one basis.

© 2017 by McGraw-Hill Education. This is proprietary material solely for authorized instructor use. Not authorized for sale or distribution in any manner. This document may not be copied, scanned, duplicated, forwarded, distributed, or posted on a website, in whole or part.

[Question]
88. Which of the following is an example of the law of one price in action?
A. Prices are just one of the many factors that firms use when deciding where to locate production.
B. If one county has a comparative advantage in producing a particular good, another country must have a comparative advantage in producing another good.
C. Wages in India are lower than wages in the United States, and so firms move their call centers to India. This tends to raise wages in India and depress wages in the United States.
D. Because most industries in the United States are dominated by one or two firms, the dominant firm sets the price and other firms in the industry follow. Ans: C

AACSB: Reflective Thinking
Bloom's: Remember
Difficulty: 01 Easy
Learning Objective: 02-04
Topic: Globalization and Law of One Price
Feedback: The law of one price states that the wages of workers in one country will not differ significantly from the wages of workers in another institutionally similar country. If wages do differ, production will shift toward the lower-wage country, tending to raise wages in that country and lower wages in the other. Eventually wages will equalize.

[Question]
89. Which of the following factors will help the United States regain comparative advantages in industries in which it has lost comparative advantages?
A. The value of the U.S. dollar falls.
B. The value of the U.S. dollar rises.
C. The United States imports more goods.
D. Wages in the United States rise.
Ans: A
AACSB: Reflective Thinking
Bloom's: Understand
Difficulty: 02 Medium
Learning Objective: 02-04
Topic: Globalization and Law of One Price
Feedback: If the value of the dollar (U.S. exchange rate) falls, U.S. wages will fall relative to wages in other countries. This will help the United States regain its comparative advantages.

[Question]
90. The morel is a prized mushroom that is often abundant in the Western United States in years after forest fires. Suppose two companies are buying morels from workers willing to find them. One company offers to pay workers $5.00 per pound, and the other company will pay workers only $4.00 per pound. Economists would say that:
A. the company willing to pay only $4.00 has a comparative advantage in selling morels.
B. the higher-paying company will attract the more creative and innovative pickers and the lower-paying company will attract the others.

© 2017 by McGraw-Hill Education. This is proprietary material solely for authorized instructor use. Not authorized for sale or distribution in any manner. This document may not be copied, scanned, duplicated, forwarded, distributed, or posted on a website, in whole or part.

C. the lower-paying company will attract the more creative and innovative pickers and the higher-paying company will attract the others.
D. this situation violates the law of one price and is not likely to persist.
Ans: D
AACSB: Analytic
Bloom's: Analyze
Difficulty: 03 Hard
Learning Objective: 02-04
Topic: Globalization and Law of One Price
Feedback: There would be no reason for anyone to sell mushrooms to the low-paying buyer. It will be forced to raise payments to attract sellers.

[Question]
91. Juan works at Texas Burgers in El Paso and earns $8.00 per hour. His twin brother Felipe works in Mexico Burgers in Ciudad Juarez just across the border and earns $3.00 per hour for exactly the same work. An economist looking at this situation sees:
A. an incentive for Felipe to cross the border to get a job and thus reduce the gap.
B. an incentive for Felipe to quit and find another job in Mexico.
C. the tendency of the rich to get richer and the poor to get poorer, widening the gap. D. evidence that the law of one price has no support in the real world.
Ans: A
AACSB: Analytic
Bloom's: Analyze
Difficulty: 03 Hard
Learning Objective: 02-04
Topic: Globalization and Law of One Price
Feedback: Whenever the law of one price does not hold, there is a profit opportunity. Here it is for Felipe to cross the border and seek work in the higher-paying market. Many Mexicans have done just that.

[Question]
92. If U.S. workers are paid $16 an hour and Indian workers are paid the equivalent of $4 an hour but U.S. workers can produce four times as many goods as Indian workers in the same amount of time:
A. workers in the United State are paid too much. B. production will migrate to the United States. C. production will migrate to India.
D. there is no reason to move production from the United States to India. Ans: D
AACSB: Reflective Thinking
Bloom's: Understand
Difficulty: 02 Medium
Learning Objective: 02-04
Topic: Globalization and Law of One Price
Feedback: Because the cost of producing one unit of a good is the same in both countries, there is no reason to move production.

© 2017 by McGraw-Hill Education. This is proprietary material solely for authorized instructor use. Not authorized for sale or distribution in any manner. This document may not be copied, scanned, duplicated, forwarded, distributed, or posted on a website, in whole or part.

[Question]
93. Adam Smith argued that greater specialization and division of labor are likely to: A. improve standards of living.
B. reduce standards of living.
C. reduce worker productivity.
D. replace workers with machines, resulting in massive unemployment.
Ans: A
AACSB: Reflective Thinking
Bloom's: Remember
Difficulty: 01 Easy
Learning Objective: 02-04
Topic: Globalization and the Law of One Price
Feedback: Although greater specialization does lead to the use of more machines, Smith did not believe that massive unemployment would be the result. Instead, workers would be reallocated to their most efficient use in a free market environment.

[Question]
94. If the hourly wage of U.S. workers is $16, the hourly wage of Mexican workers is $2, and U.S. workers produce 5 times as much output per hour as Mexican workers, then, other things equal, it would be efficient to locate production facilities in:
A. the United States since the cost per unit of output will be higher.
B. the United States since the cost per unit of output will be lower.
C. Mexico since the cost per unit of output will be higher.
D. Mexico since the cost per unit of output will be lower.
Ans: D
AACSB: Reflective Thinking
Bloom's: Understand
Difficulty: 02 Medium
Learning Objective: 02-04
Topic: Globalization and the Law of One Price
Feedback: U.S. workers are paid 8 times the Mexican wage, but are only 5 times more productive. If U.S. workers were 8 times as productive as Mexican workers, the cost per unit of output in each country would be the same.

[Question]
95. If the hourly wage of U.S. workers is $16, the hourly wage of Mexican workers is $2, and U.S. workers produce 9 times as much output per hour as Mexican workers, then, all else equal, it would be efficient to locate production facilities in:
A. the United States since the cost per unit of output will be higher.
B. the United States since the cost per unit of output will be lower.
C. Mexico since the cost per unit of output will be higher.
D. Mexico since the cost per unit of output will be lower.
Ans: B
AACSB: Reflective Thinking
Bloom's: Understand

© 2017 by McGraw-Hill Education. This is proprietary material solely for authorized instructor use. Not authorized for sale or distribution in any manner. This document may not be copied, scanned, duplicated, forwarded, distributed, or posted on a website, in whole or part.

Difficulty: 02 Medium
Learning Objective: 02-04
Topic: Globalization and the Law of One Price
Feedback: U.S. workers are paid 8 times the Mexican wage, but are 9 times more productive, and so it costs $16 in the United States to produce the same amount of output in one hour that can be produced for $18 in Mexico in nine hours.

[Question]
96. If the hourly wage of German workers is $6, the hourly wage of Canadian workers is $10, and German workers produce half as much output per hour as Canadian workers, all else equal, it would be efficient to locate production facilities in:
A. Germany since the cost per unit of output will be higher.
B. Germany since the cost per unit of output will be lower. C.
Canada since the cost per unit of output will be higher.
D. Canada since the cost per unit of output will be
lower. Ans: D
AACSB: Reflective Thinking
Bloom's: Understand
Difficulty: 02 Medium
Learning Objective: 02-04
Topic: Globalization and the Law of One Price
Feedback: German workers produce half as much output per hour as Canadian workers, and so it costs $12 in Germany to produce the same amount of output in two hours that can be produced for $10 in Canada in one hour.

[Question]
97.

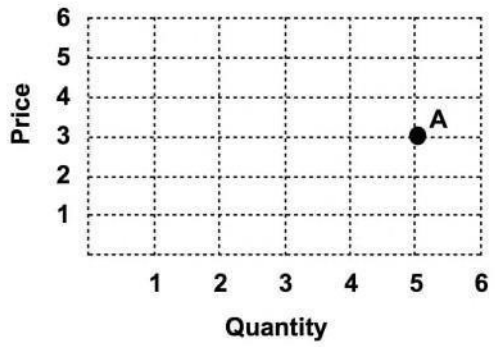

Refer to the graph below.

Point A represents a price of:
A. 3 and a quantity of 3.
B. 3 and a quantity of 5.
C. 5 and a quantity of 3.
D. 5 and a quantity of 5.
Ans: B
AACSB: Reflective Thinking
Bloom's: Remember
Difficulty: 01 Easy

© 2017 by McGraw-Hill Education. This is proprietary material solely for authorized instructor use. Not authorized for sale or distribution in any manner. This document may not be copied, scanned, duplicated, forwarded, distributed, or posted on a website, in whole or part.

Learning Objective: 02-Appendix
Topic: Two Ways to Use Graphs
Feedback: A point on a coordinate space represents the corresponding numbers on the horizontal and vertical number lines.

[Question]
98. If there is a direct relationship between two variables, the graph relating those two variables will be:
A. upward-sloping. B.
downward-sloping. C.
vertical.
D. horizontal.
Ans: A
AACSB: Reflective Thinking
Bloom's: Remember
Difficulty: 01 Easy
Learning Objective: 02- Appendix
Topic: Two Ways to Use Graphs
Feedback: If there is a direct relationship between two variables, as one increases, so will the other, making the graph of them upward-sloping.

[Question]
99. If there is an inverse relationship between two variables, the graph relating the two variables will be:
A. upward-sloping. B.
downward-sloping. C.
vertical.
D. horizontal.
Ans: B
AACSB: Reflective Thinking
Bloom's: Remember
Difficulty: 01 Easy
Learning Objective: 02-Appendix
Topic: Two Ways to Use Graphs
Feedback: If there is an inverse relationship between two variables, as one increases, the other decreases, making the graph of them downward-sloping.

[Question]
100. What kind of relationship exists between the price of gas and the quantity demanded for gas if the quantity demanded for gas falls when the price of gas increases?
A. direct. B.
inverse. C.
normal. D.
perverse.
Ans: B
AACSB: Reflective Thinking

© 2017 by McGraw-Hill Education. This is proprietary material solely for authorized instructor use. Not authorized for sale or distribution in any manner. This document may not be copied, scanned, duplicated, forwarded, distributed, or posted on a website, in whole or part.

Bloom's: Remember
Difficulty: 01 Easy
Learning Objective: 02- Appendix
Topic: Two Ways to Use Graphs
Feedback: If there is an inverse relationship between two variables, as one increases, the other decreases, as is true in this case.

[Question]
101. An inverse relationship occurs between two variables when as one
goes: A. up the other goes up.
B. up the other goes down.
C. up the other does not
change. D. down the other goes
down. Ans: B
AACSB: Reflective Thinking
Bloom's: Remember
Difficulty: 01 Easy
Learning Objective: 02- Appendix
Topic: Two Ways to Use Graphs
Feedback: As one goes up the other goes down is how an inverse relationship is defined in the text.

[Question]
102. If the quantity demanded for a good rises as the price falls, the curve representing this relationship will be:
A. upward-sloping. B.
downward-sloping. C.
horizontal.
D. impossible to determine.
Ans: B
AACSB: Reflective Thinking
Bloom's: Remember
Difficulty: 01 Easy
Learning Objective: 02-Appendix
Topic: Two Ways to Use Graphs
Feedback: An inverse relationship means that as one variable goes up, the other goes down. Thus, a line representing an inverse relationship will be downward-sloping.

[Question]
103. The slope of a line is the:
A. value on the vertical axis divided by the value on the horizontal axis.
B. value on the horizontal axis divided by the value on the vertical axis.
C. change in the value on the vertical axis divided by the change in the value on the horizontal axis.
D. change in the value on the horizontal axis divided by the change in the value on the vertical axis.

© 2017 by McGraw-Hill Education. This is proprietary material solely for authorized instructor use. Not authorized for sale or distribution in any manner. This document may not be copied, scanned, duplicated, forwarded, distributed, or posted on a website, in whole or part.

Ans: C
AACSB: Reflective Thinking
Bloom's: Remember
Difficulty: 01 Easy
Learning Objective: 02-Appendix
Topic: Two Ways to Use Graphs
Feedback: The slope of a line is rise over run, or the change in the y-axis value divided by the change in the x-axis value.

[Question]
104. The slope of a line is zero when it is:
A. horizontal.
B. vertical.
C. an upward-sloping line that makes a 45 degree angle with the horizontal and vertical axes.
D. a downward-sloping line that makes a 45 degree angle with the horizontal and vertical axes. Ans: A
AACSB: Reflective Thinking
Bloom's: Remember
Difficulty: 01 Easy
Learning Objective: 02-Appendix
Topic: Two Ways to Use Graphs
Feedback: When a line is horizontal, its rise is always zero, and so its slope is always zero.

[Question]
105. The slope of a line that is vertical is:
A. zero.
B. 1.
C. infinite.
D. dependent on where it intersects the horizontal axis.
Ans: C
AACSB: Reflective Thinking
Bloom's: Remember
Difficulty: 01 Easy
Learning Objective: 02-Appendix
Topic: Two Ways to Use Graphs
Feedback: A vertical line has no run, and so its slope is infinite.

[Question]
106. A downward-sloping line that makes a 45-degree angle with the horizontal and vertical axes has a slope of:
A. zero.
B. 1. C.
–1.
D. infinity.
Ans: C
AACSB: Reflective Thinking

© 2017 by McGraw-Hill Education. This is proprietary material solely for authorized instructor use. Not authorized for sale or distribution in any manner. This document may not be copied, scanned, duplicated, forwarded, distributed, or posted on a website, in whole or part.

Bloom's: Understand
Difficulty: 02 Medium
Learning Objective: 02-Appendix
Topic: Two Ways to Use Graphs
Feedback: Along such a line, the rise is the negative of the run, and so the slope is –1.

[Question]
107.

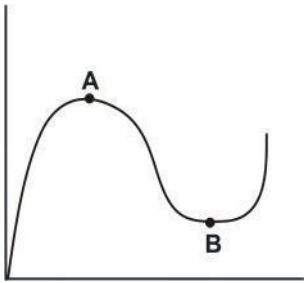

The slopes of the curve at points A and B (maximum and minimum) are:

A. zero and zero.
B. infinity and zero.
C. zero and 1.
D. 1 and zero.
Ans: A
AACSB: Reflective Thinking
Bloom's: Remember
Difficulty: 01 Easy
Learning Objective: 02-Appendix
Topic: Two Ways to Use Graphs
Feedback: As mentioned in the textbook, both maximum and minimum points have slopes of zero.

[Question]
108. In the linear equation $y = mx + b$, m is the:
A. variable on the horizontal axis.
B. variable on the vertical axis.
C. slope.
D. vertical intercept.
Ans: C
AACSB: Reflective Thinking
Bloom's: Remember
Difficulty: 01 Easy
Learning Objective: 02-Appendix
Topic: Equations and Graphs
Feedback: The constant m represents the slope of this curve, which gives the ratio of the change in y for a given change in x.

[Question]
109. In the linear equation $y = mx + b$, an increase in b will:

© 2017 by McGraw-Hill Education. This is proprietary material solely for authorized instructor use. Not authorized for sale or distribution in any manner. This document may not be copied, scanned, duplicated, forwarded, distributed, or posted on a website, in whole or part.

A. shift the curve up.
B. shift the curve down.
C. cause the curve to become steeper.
D. cause the curve to become flatter.
Ans: A
AACSB: Reflective Thinking
Bloom's: Understand
Difficulty: 02 Medium
Learning Objective: 02-Appendix
Topic: Equations and Graphs
Feedback: The constant b represents the vertical intercept of the equation. As a consequence, any increase in b will shift the curve up, all else equal.

[Question]
110. What is 25 percent of 200?
A. 8.
B. 25.
C. 50.
D. 100.
Ans: C
AACSB: Reflective Thinking
Bloom's: Understand
Difficulty: 02 Medium
Learning Objective: 02-Appendix
Topic: Interpreting Graphs about the Real World
Feedback: To find the answer, take the decimal equivalent of 25 percent (i.e., 0.25) and multiply it by 200.

[Question]
111. Consider the following information, which provides percentage change in GDP per year:

	Percentage increase in GDP
2012	-10.0
2013	-5.0
2014	-5.0
2015	4.0
2016	10.0

Given this information, which of the following statements is true?
A. GDP in 2013 is less than in 2012.
B. GDP in 2013 is greater than in 2012.
C. GDP in 2016 is less than in 2015.
D. GDP in 2015 is greater than in 2014.
Ans: B
AACSB: Reflective Thinking

© 2017 by McGraw-Hill Education. This is proprietary material solely for authorized instructor use. Not authorized for sale or distribution in any manner. This document may not be copied, scanned, duplicated, forwarded, distributed, or posted on a website, in whole or part.

Bloom's: Understand
Difficulty: 02 Medium
Learning Objective: 02-Appendix
Topic: Interpreting Graphs about the Real World
Feedback: If growth is positive, then the level of GDP has risen. If growth is negative, the level of GDP has fallen. Since GDP declined in 2013, GDP in 2012 must be greater than in 2013.

© 2017 by McGraw-Hill Education. This is proprietary material solely for authorized instructor use. Not authorized for sale or distribution in any manner. This document may not be copied, scanned, duplicated, forwarded, distributed, or posted on a website, in whole or part.

Web Note 2.1: Wine and Cloth

The principle of comparative advantage was developed by David Ricardo in 1817. You can find Ricardo's now-famous example — trading English cloth for Portuguese wine — in Chapter Seven of *Principles of Political Economy*.

Critics of an over-rigid adherence to the principle of comparative advantage also draw on Ricardo's example. They point out that this principle is *static* — that it depends on relative costs at a particular point in time and ignores the dynamic effects of different industries. In order to make cloth more efficiently, the English developed textile machinery. When it was no longer profitable for the English to export cloth, they could move on to export cloth-making machinery. Winemaking did not lead into other industries as easily.

Can you think of an example of the principle of comparative advantage that is dynamic? What is it?

Web Note 2.2: Gains from Trade

In April 2009, while the economy was still in the recession that began in December 2007, the director of the World Trade Organization urged countries not to implement trade barriers in response to the slowdown in the global economy, arguing that increased protectionism would be counterproductive and stand in the way of economic recovery. His comments are summarized in this blog entry at Real Time Economics, part of the *Wall Street Journal*: WTO Chief on Trade Barriers.

Why might countries be tempted to enact protectionist measures in times of economic crisis? Use basic economic theory to explain how trade can benefit the economies of two trading partners.

Web Note 2.3: Trade and Wages

How does international trade affect wages? Are the wage effects different for workers with different skills? How do these wage effects change the distribution of income in an economy? These are questions that are hotly debated by economists, including Nouriel Roubini's article, ―Trade and Wages‖ and Edward Alden's article on Economix that sets out the issues in the debate.

What are your answers to the three questions posed above?

Web Note: Brexit p. 34

In June 2016, the citizens of the United Kingdom voted to leave the European Union, effectively a divorce between the United Kingdom and other European countries committed to free trade among member countries. The Economist covered the exit of the U.K. from the EU, aka ―Brexit‖ on their website.

Search recent news regarding Brexit. *What are the current issues regarding trade between the UK and EU countries? Are trade barriers or barriers to the migration of labor being considered? What would be the expected effect on the U.K. economy? On the EU economies? Do you support Brexit? Why or why not?*