Test Bank for Organic Chemistry 2nd Edition Klein 1118452283 9781118452288

Full link download:

Test Bank:

https://testbankpack.com/p/test-bank-for-organic-chemistry-2nd-edition-klein-1118452283-9781118452288/

Chapter Two

Topic: Molecular Representation
Section: 2.1
Difficulty Level: Easy

1.

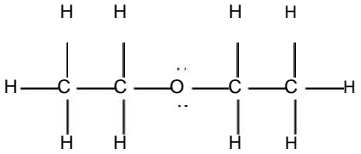

What is the molecular formula for the following compound?

A) C_2H_6O
B) C_4H_6O
C) $C_4H_{10}O$
D) C_2H_4O
E) None of these
Ans: C

Topic: Molecular Representation
Section: 2.1
Difficulty Level: Easy

2.

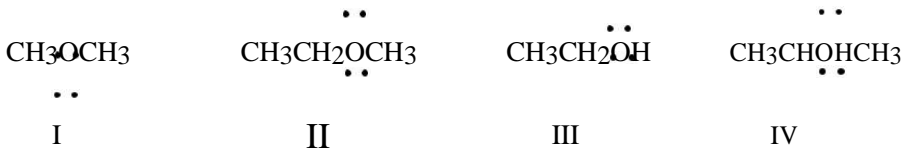

Which of the following compounds have a molecular formula of C_2H_6O?

A) I
B) II
C) III
D) IV
E) Both I & III
Ans: E

Topic: Molecular Representation
Section: 2.1
Difficulty Level: Easy

3.

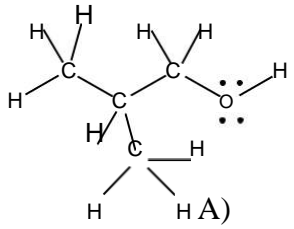

Which of the following is the correct condensed structure for the following compound?

A) $CH_3CH_3CH_2OH$ B) $CH_3CH_2CH_2OH$ C) $(CH_3)_2CHCH_2OH$

D) $CH_3CH_2CH_2OCH_3$

E) $CH_3C_2H_3CH_3OH$

Ans: C

Topic: Molecular Representation
Section: 2.1
Difficulty Level: Easy

4.

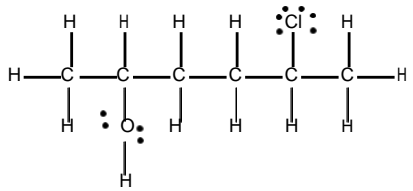

Which of the following is the correct condensed structure for the following compound?

A) $CH_3CHOHCH_2CHClCH_3$

B) $CH_3CHOH(CH_2)_2CHClCH_3$

C) $(CH_3)_2CHOHCH_2CH_2Cl$

D) $CH_3CHCH_2CH_2OHCH_3CHCl$

E) $CH_3C_2H_4CH_3OHCl$

Ans: B

Topic: Molecular Representation
Section: 2.1
Difficulty Level: Medium

5.

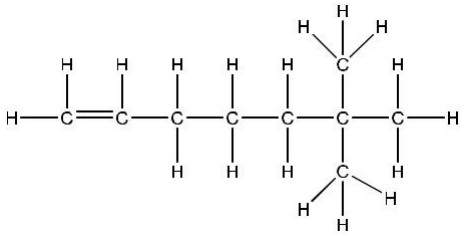

Which of the following is the correct condensed structure for the following compound?

A) $CH_2{=}CH(CH_2)_3C(CH_3)_3$
B) $CH(CH_2)_4C(CH_3)_3$
C) $(CH_3)_2CH(CH_2)_4CH_3$
D) $CH_2CH(CH_2)_3C(CH_3)_3$
E) $(CH)_3(CH_2)_3C(CH_3)_3$
Ans: A

Topic: Molecular Representation
Section: 2.1
Difficulty Level: Medium

6.

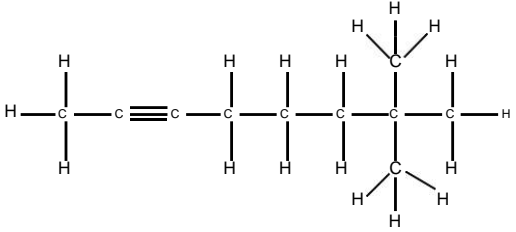

Which of the following is the correct condensed structure for the following compound?

A) $CH_3C_2(CH_2)_3C(CH_3)_3$
B) $CH_3CC(CH_2)_3C(CH_3)_2CH_3$
C) $(CH_3)_3C_2(CH_2)_3CH_3$
D) $CH_3C{\equiv}C(CH_2)_3C(CH_3)_3$
E) $CH_3CC(CH_2)_3C(CH_3)_3$
Ans: D

Topic: Molecular Representation
Section: 2.1
Difficulty Level: Medium

7.

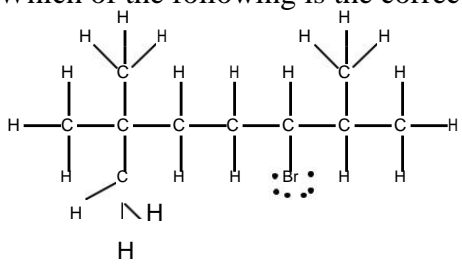

Which of the following is the correct condensed structure for the following compound?

A) $CH_3C(CH_3)_2(CH_2)_2(CH)BrC(CH_3)_2$
B) $CH_3CH_3CH_3C(CH_2)_2C(CH_3)_2CHBr$
C) $(CH_3)_3C(CH_2)_3BrCHCH_3CH_3$
D) $CH_3CH_3CH_3C(CH_2)_2CHBrCHCH_3CH_3$
E) $(CH_3)_3C(CH_2)_2CHBrCH(CH_3)_2$
Ans: E

Topic: Molecular Representation
Section: 2.1
Difficulty Level: Hard

8.

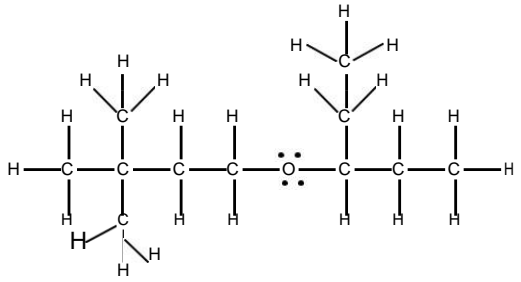

Provide correct condensed structure for the following compound.

Ans: $(CH_3)_3C(CH_2)_2OCH(CH_2CH_3)_2$

Topic: Molecular Representation
Section: 2.1
Difficulty Level: Hard

9.

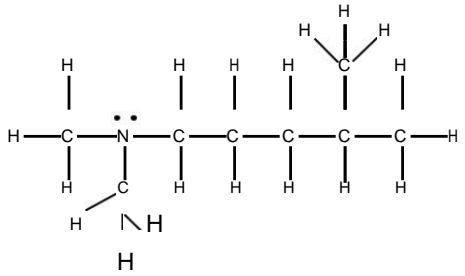

Provide correct condensed structure for the following compound.

Ans: $(CH_3)_2N(CH_2)_3CH(CH_3)_2$

Topic: Molecular Representation
Section: 2.1
Difficulty Level: Easy

10. Which of the following is the correct molecular formula for $(CH_3CH_2)_4C$?

A) C_8H_{20}
B) C_5H_{20}
C) C_9H_{20}
D) C_6H_5
E) C_3H_{20}
Ans: C

Topic: Molecular Representation
Section: 2.1
Difficulty Level: Easy

11.

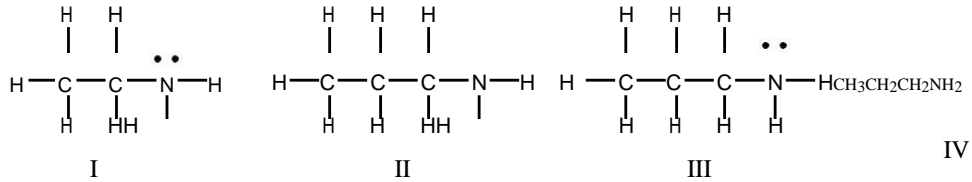

Which of the following is the correct Lewis structure for $CH_3(CH_2)_2NH_2$?

A) I
B) II
C) III
D) IV

E) Both II & III
Ans: C

Topic: Molecular Representation
Section: 2.1
Difficulty Level: Easy

12.

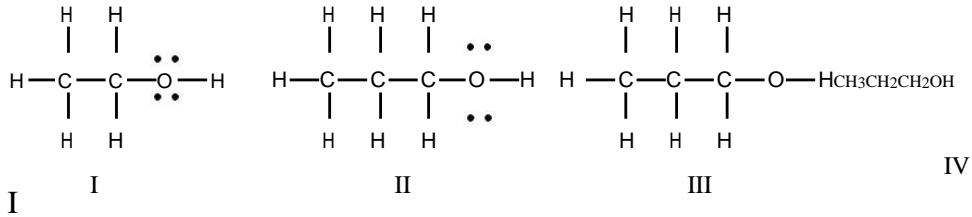

Which of the following is the correct Lewis structure for $CH_3(CH_2)_2OH$?

A) I
B) II
C) III
D) IV

E) Both II & III
Ans: B

Topic: Molecular Representation
Section: 2.1
Difficulty Level: Easy

13.

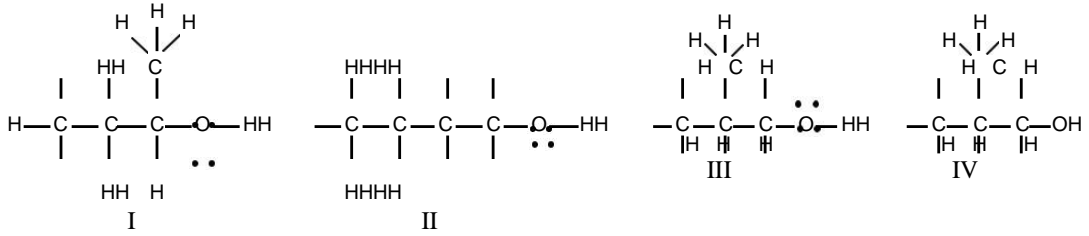

Which of the following is the correct Lewis structure for $(CH_3)_2CHCH_2OH$?

A) I
B) II
C) III
D) IV
E) Both III & IV Ans: C

Topic: Molecular Representation
Section: 2.1
Difficulty Level: Medium

14.

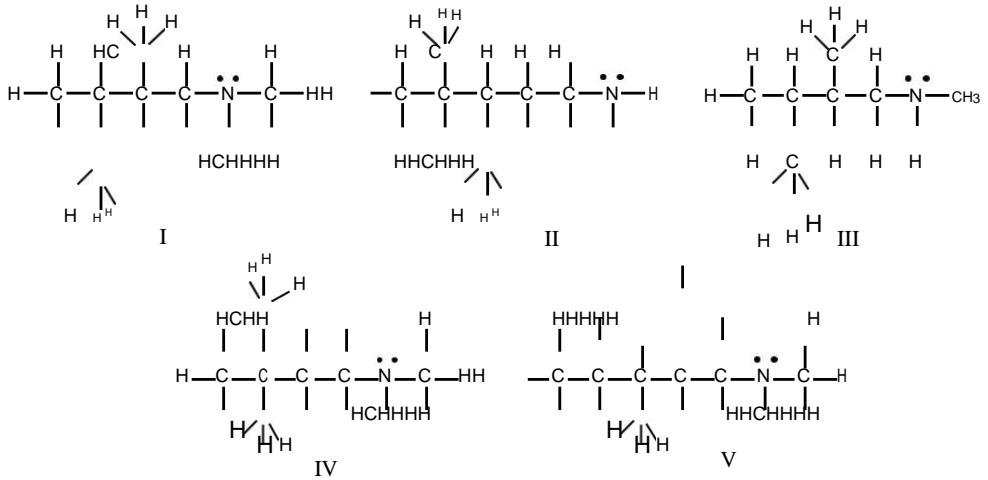

Which of the following is the correct Lewis structure for $(CH_3)_3C(CH_2)_2NHCH_3$?

A) I
B) II
C) III
D) IV
E) V
Ans: D

Topic: Molecular Representation
Section: 2.1
Difficulty Level: Medium

15.

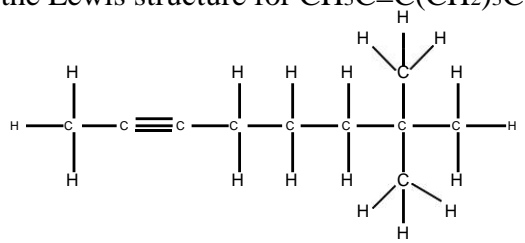

Draw the Lewis structure for $CH_3C{\equiv}C(CH_2)_3C(CH_3)_3$.

Ans:

Topic: Molecular Representation
Section: 2.1
Difficulty Level: Hard

16.

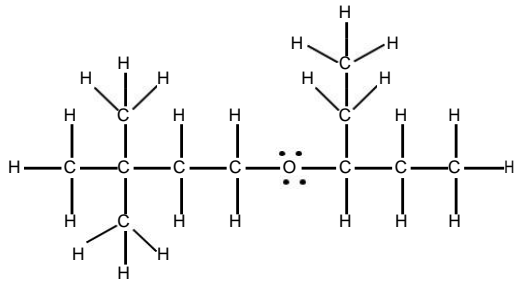

Draw the Lewis structure for $(CH_3)_3C(CH_2)_2OCH(CH_2CH_3)_2$.

Ans:

Topic: Bond Line Structure
Section: 2.2
Difficulty Level: Easy

17.

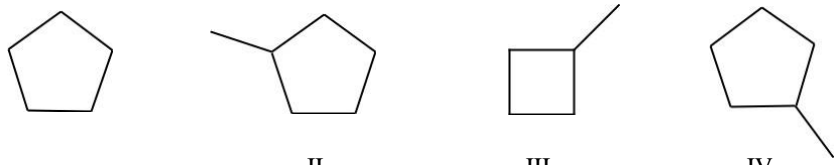

Which of the following bond-line structures are of the same compound?

I II III IV

A) I&II
B) II & III
C) III & IV
D) II&IV
E) None of these

Ans: D

Topic: Bond Line Structure
Section: 2.2
Difficulty Level: Easy

18.

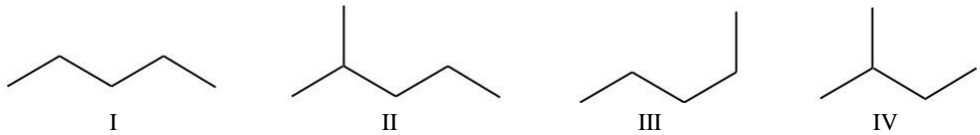

Which of the following bond-line structures are of the same compound?

A) I&III
B) II & III
C) III & IV
D) II&IV

E) None of these
Ans: A

Topic: Bond Line Structure
Section: 2.2
Difficulty Level: Easy

19.

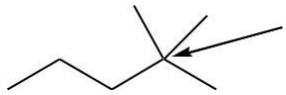

How many H atoms are connected to the indicated carbon atom?

A) one
B) two
C) three
D) four
E) none
Ans: E

Topic: Bond Line Structure
Section: 2.2
Difficulty Level: Easy

20.

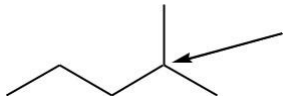

How many H atoms are connected to the indicated carbon atom?

A) one
B) two
C) three
D) four
E) none
Ans: A

Topic: Bond Line Structure
Section: 2.2
Difficulty Level: Easy

21.

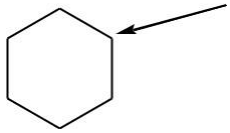

How many H atoms are connected to the indicated carbon atom?

A) one
B) two
C) three
D) four
E) none
Ans: B

Topic: Bond Line Structure
Section: 2.2
Difficulty Level: Easy

22.

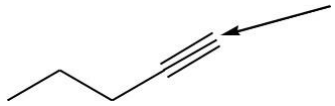

How many H atoms are connected to the indicated carbon atom?

A) one
B) two
C) three
D) four
E) none
Ans: A

Topic: Bond Line Structure
Section: 2.2
Difficulty Level: Easy

23.

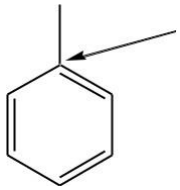

How many H atoms are connected to the indicated carbon atom?

A) one
B) two
C) three
D) four
E) none
Ans: E

Topic: Bond Line Structure
Section: 2.2

Difficulty Level: Easy

24.

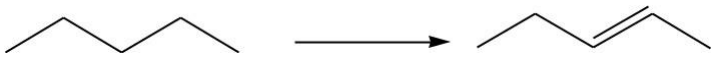

For the following transformation how many H atoms are added or lost?

A) Added one
B) Added two
C) Lost one
D) Lost two
E) No change
Ans: D

Topic: Bond Line Structure
Section: 2.2
Difficulty Level: Easy

25.

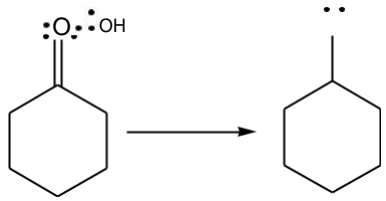

For the following transformation how many H atoms are added or lost?

A) Added one
B) Added two
C) Lost one
D) Lost two
E) No change
Ans: B

Topic: Bond Line Structure
Section: 2.2
Difficulty Level: Easy

26.

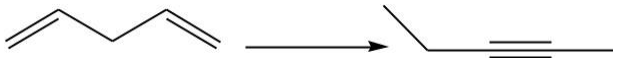

For the following transformation how many H atoms are added or lost?

A) Added one
B) Added two
C) Lost one
D) Lost two
E) No change
Ans: E

Topic: Bond Line Structure
Section: 2.2
Difficulty Level: Easy

27.

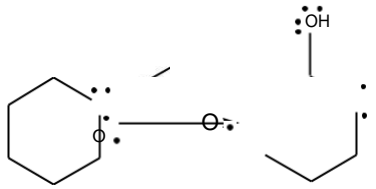

For the following transformation how many H atoms are added or lost?

A) Added one
B) Added two
C) Lost one
D) Lost two
E) No change
Ans: E

Topic: Bond Line Structure
Section: 2.2
Difficulty Level: Medium

28.

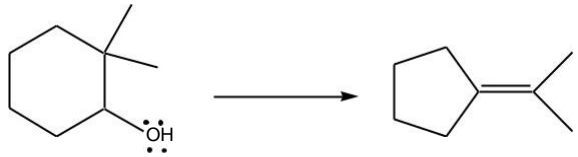

For the following transformation how many H atoms are added or lost?

A) Added one
B) Added two
C) Lost one
D) Lost two
E) No change
Ans: D

Topic: Bond Line Structure
Section: 2.2
Difficulty Level: Medium

29.

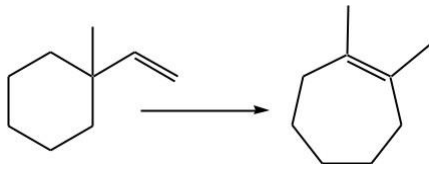

For the following transformation how many H atoms are added or lost?

A) Added one
B) Added two
C) Lost one
D) Lost two
E) No change
Ans: E

Topic: Bond Line Structure
Section: 2.2
Difficulty Level: Easy

30. Which of the following is the correct Lewis structure for the following compound?

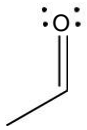

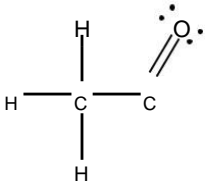

I

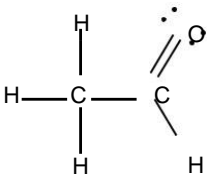

II

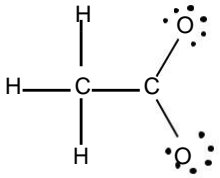

III

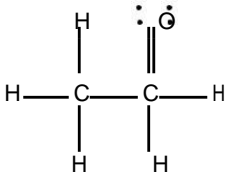

IV

A) I
B) II
C) III
D) IV
E) None of these
Ans: B

Topic: Bond Line Structure
Section: 2.2
Difficulty Level: Easy

31.

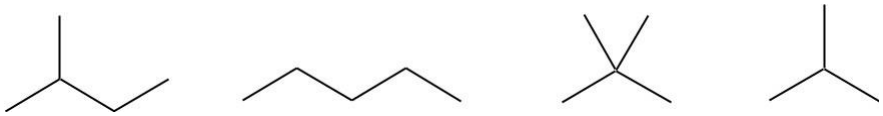

Which of the following is the correct bond-line structure for $(CH_3)_4C$?

I II III IV

A) I
B) II
C) III
D) IV

E) None of these
Ans: C

Topic: Bond Line Structure
Section: 2.2
Difficulty Level: Easy

32.

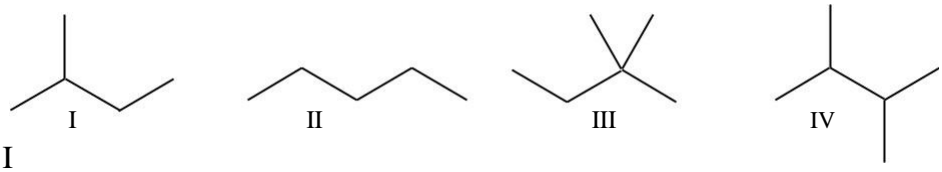

Which of the following is the correct bond-line structure for $(CH_3)_2CHCH_2CH_3$?

I II III IV

A) I
B) II
C) III
D) IV

E) None of these
Ans: A

Topic: Bond Line Structure
Section: 2.2
Difficulty Level: Medium

33.

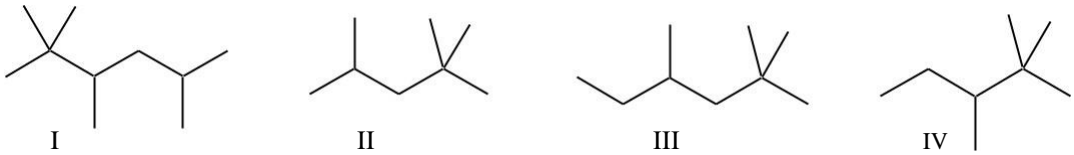

Which of the following is the correct bond-line structure for $(CH_3)_2CHCH_2C(CH_3)_3$?

I II III IV

A) I
B) II
C) III
D) IV
E) None of these
Ans: B

Topic: Bond Line Structure
Section: 2.2

Difficulty Level: Medium

34.

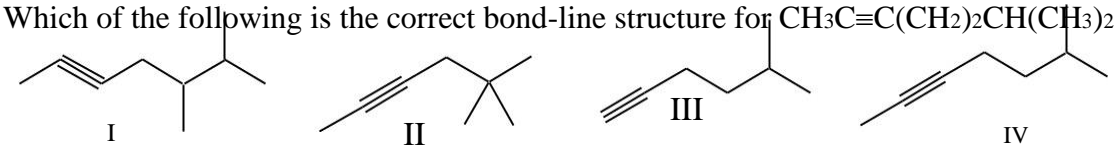

Which of the following is the correct bond-line structure for $CH_3C{\equiv}C(CH_2)_2CH(CH_3)_2$?

A) I
B) II
C) III
D) IV

E) None of these
Ans: D

Topic: Bond Line Structure
Section: 2.2
Difficulty Level: Medium

35.

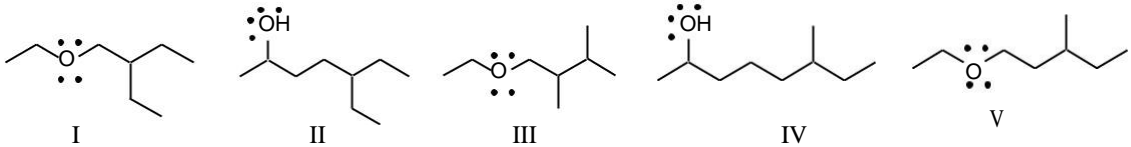

Which of the following is the correct bond-line structure for $CH_3CHOH(CH_2)_2CH(CH_2CH_3)_2$?

A) I B) II C) III D) IV E) V
Ans: B

Topic: Bond Line Structure
Section: 2.2
Difficulty Level: Medium

36. Draw a bond-line structure for $CH_3CH_2O(CH_2)_2CH(CH_3)_2$.
Ans:

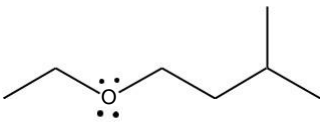

Topic: Bond Line Structure
Section: 2.2
Difficulty Level: Hard

37. Draw a bond-line structure for $(CH_3)_2N(CH_2)_3CH(CH_3)_2$.
Ans:

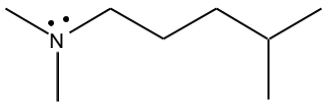

Topic: Bond Line Structure
Section: 2.2
Difficulty Level: Hard

38. Draw a bond-line structure for $CH_3C{\equiv}C(CH_2)_3C(CH_3)_2CH_2OCH_3$.
Ans:

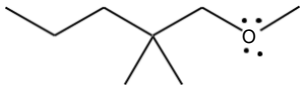

Topic: Bond Line Structure
Section: 2.2
Difficulty Level: Hard

39. Draw a bond-line structure for each constitutional isomer with a molecular formula of C_2H_4O.
Ans:

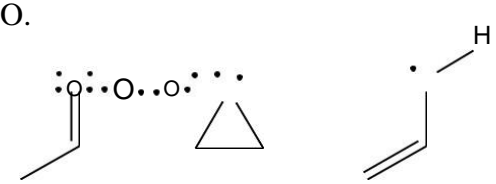

Topic: Bond Line Structure
Section: 2.2
Difficulty Level: Hard

40. Draw a bond-line structure for each constitutional isomer with a molecular formula of C_3H_8O.
Ans:

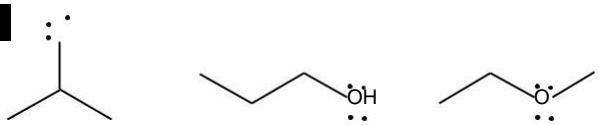

Topic: Bond Line Structure
Section: 2.2
Difficulty Level: Hard

41.

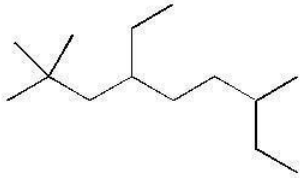

Provide a condensed structure for the following compound.

Ans: $(CH_3)_3CCH_2CH(CH_2CH_3)(CH_2)_2CH(CH_3)CH_2CH_3$

Topic: Bond Line Structure
Section: 2.2
Difficulty Level: Hard

42.

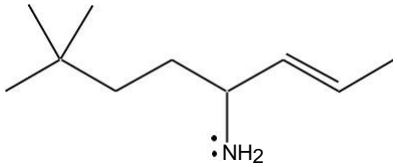

Provide a condensed structure for the following compound.

Ans: $(CH_3)_3C(CH_2)_2CH(NH_2)CH{=}CHCH_3$

Topic: Bond Line Structure
Section: 2.2
Difficulty Level: Hard

43. Draw a bond-line structure for each constitutional isomer with molecular formula $C_4H_{10}O$.
Ans:

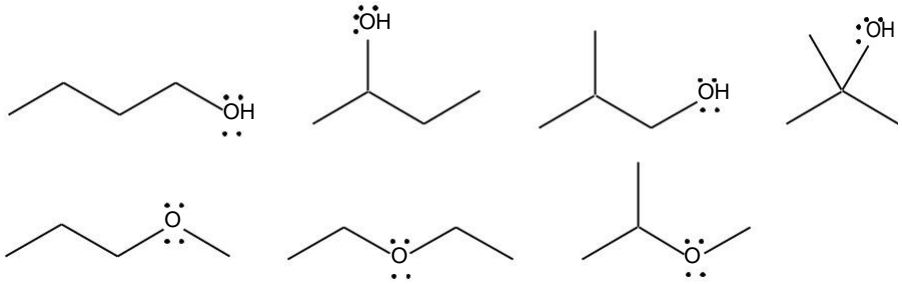

Topic: Bond Line Structure
Section: 2.2
Difficulty Level: Hard

44. Draw a bond-line structure for each constitutional isomer with molecular formula $C_4H_{11}N$.
Ans:

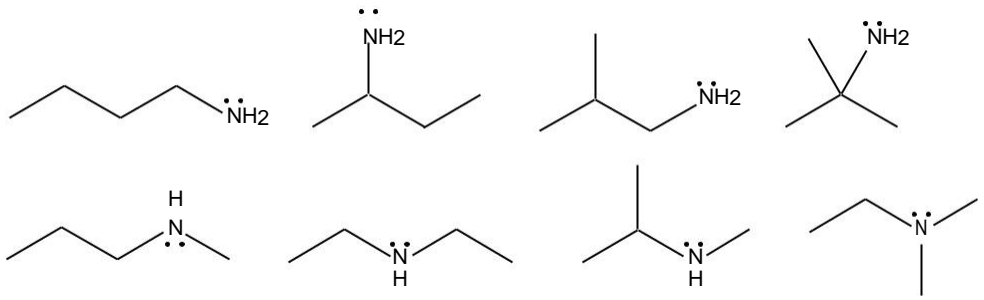

Topic: Bond Line Structure
Section: 2.2
Difficulty Level: Medium

45.

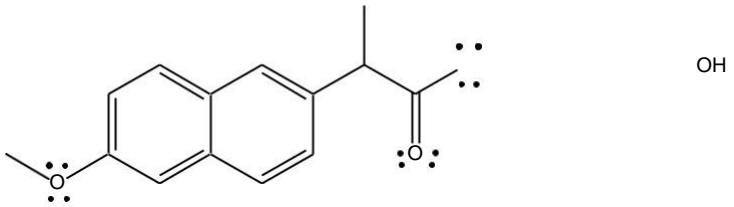

Naproxen, sold under the trade name Aleve, has the following structure. What is the molecular formula for naproxen?

Ans: $C_{14}H_{14}O_3$

Topic: Bond Line Structure
Section: 2.2
Difficulty Level: Hard

46.

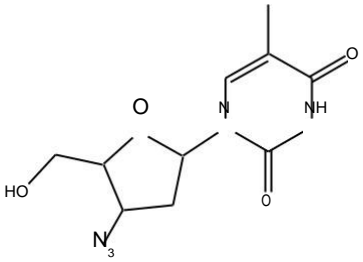

AZT, used in the treatment of AIDS, has the following structure. What is the molecular formula for AZT?

Ans: $C_{10}H_{13}N_5O_4$

Topic: Bond Line Structure
Section: 2.2
Difficulty Level: Hard

47.

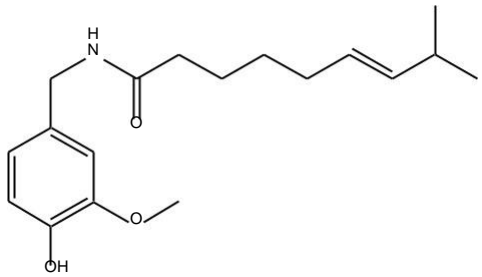

Capsaicin, found in peppers, has the following structure. What is the molecular formula for capsaicin?

Ans: $C_{18}H_{27}NO_3$

Topic: Identifying Functional Groups
Section: 2.3
Difficulty Level: Easy

48.

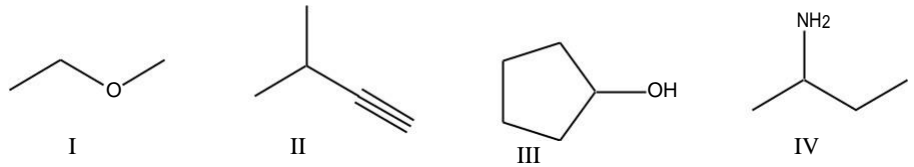

Which of the following compounds contain an alcohol functional group?

A) I
B) II
C) III
D) IV
E) None of these
Ans: C

Topic: Identifying Functional Groups
Section: 2.3
Difficulty Level: Easy

49.

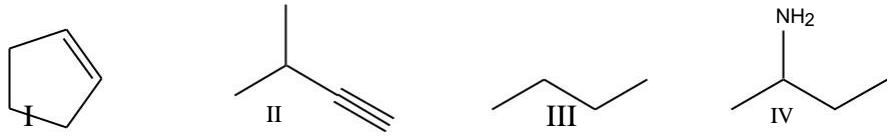

Which of the following compounds contain an alkene functional group?

A) I
B) II
C) III
D) IV
E) None of these
Ans: A

Topic: Identifying Functional Groups
Section: 2.3

Difficulty Level: Easy

50.

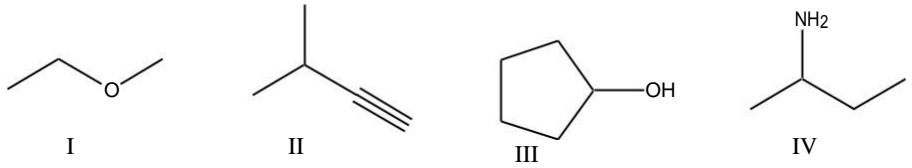

Which of the following compounds contain an amine functional group?

A) I
B) II
C) III
D) IV
E) None of these
Ans: D

Topic: Identifying Functional Groups
Section: 2.3
Difficulty Level: Easy

51.

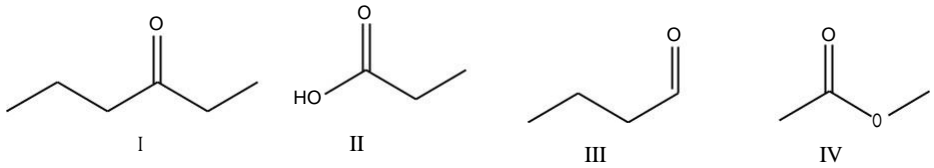

Which of the following compounds contain a ketone functional group?

A) I
B) II
C) III
D) IV
E) All of these
Ans: A

Topic: Identifying Functional Groups
Section: 2.3
Difficulty Level: Easy

52. Which of the following compounds contain an aromatic ring?

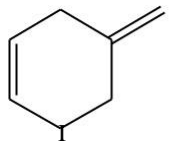
I

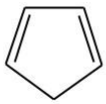
II

III

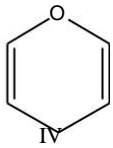

IV

A) I
B) II
C) III
D) IV

E) Both III & IV Ans: C

Topic: Identifying Functional Groups
Section: 2.3
Difficulty Level: Easy

53. Which of the following compounds contain an ester functional group?

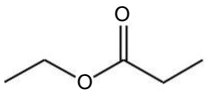

I

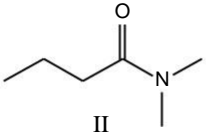

II

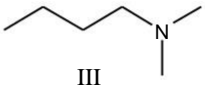

III

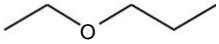

IV

A) I B) II C) III D) IV

E) Both I & IV Ans: A

Topic: Identifying Functional Groups
Section: 2.3
Difficulty Level: Easy

54. Which of the following compounds contain an amide functional group?

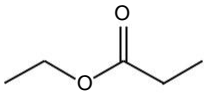

I

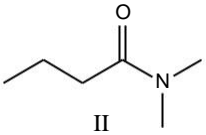

II

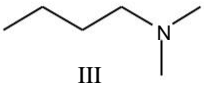

III

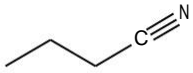

IV

A) I
B) II
C) III
D) IV

E) Both II & III Ans: B

Topic: Identifying Functional Groups
Section: 2.3

Difficulty Level: Medium

55.

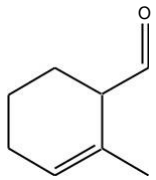

What functional group(s) is (are) present in the following compound?

A) ketone & alkene
B) ketone & alkyne
C) aldehyde & alkene
D) aldehyde & alkyne
E) ester &
alkene Ans: C

Topic: Identifying Functional Groups
Section: 2.3
Difficulty Level: Medium

56.

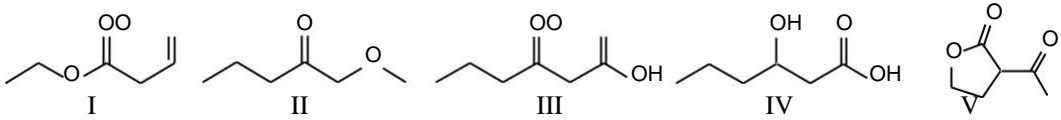

Which of the following compounds have both a ketone and an ester functional group?

A) I
B) II
C) III
D) IV
E) V

Ans: E

Topic: Identifying Functional Groups
Section: 2.3
Difficulty Level: Medium

57.

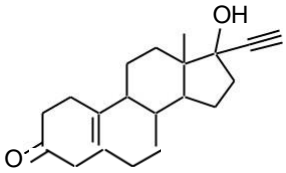

Norethynodrel, a component of the first combined oral contraceptive, has the following structure. Identify the functional groups in Norethynodrel.

Ans:

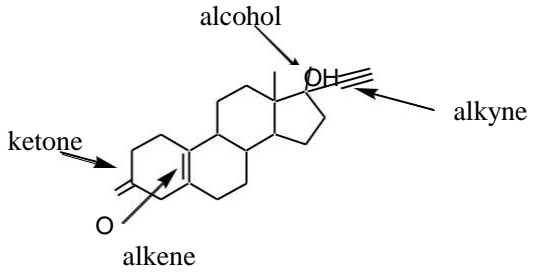

Topic: Identifying Functional Groups
Section: 2.3
Difficulty Level: Medium

58.

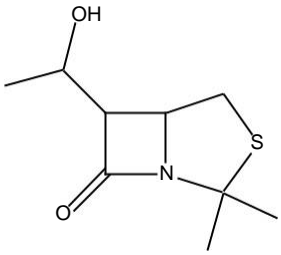

Identify the functional groups in the following compound.

Ans:

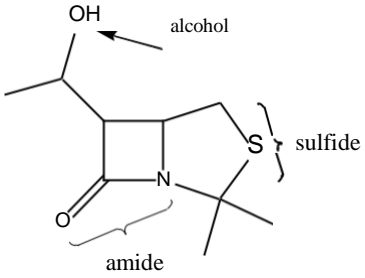

Topic: Identifying Functional Groups
Section: 2.3
Difficulty Level: Hard

59.

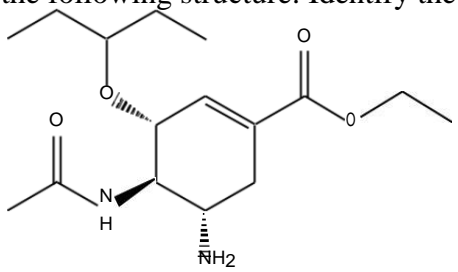

Tamiflu®, is the most effective antiviral drug used to treat avian influenza, has the following structure. Identify the functional groups in Tamiflu®.

Ans:

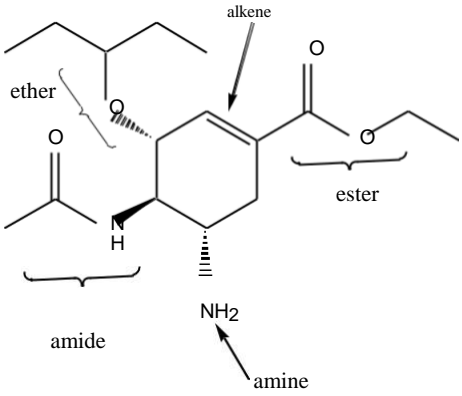

Topic: Identifying Functional Groups
Section: 2.3
Difficulty Level: Hard

60.

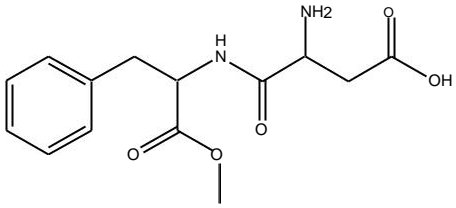

Aspartame, an artificial sweetener used in Equal® and diet beverages, has the following structure. Identify the functional groups in Aspartame.

Ans:

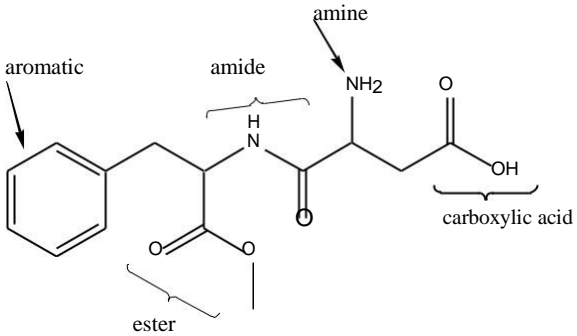

Topic: Identifying Functional Groups
Section: 2.3
Difficulty Level: Hard

61. Draw all the constitutional isomers with a molecular formula of C_3H_6O and label the functional groups in each isomer.
Ans:

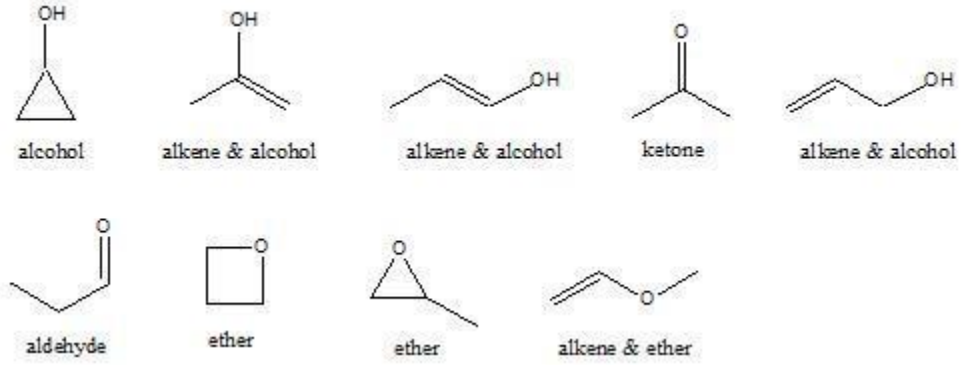

Topic: Identifying Functional Groups
Section: 2.3
Difficulty Level: Hard

62.

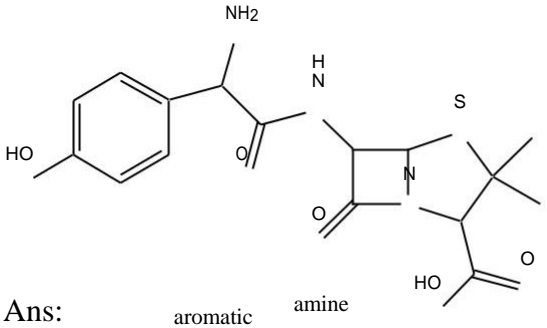

Amoxicillin, an antibiotic, has the following structure. Identify the functional groups in amoxicillin.

Ans:

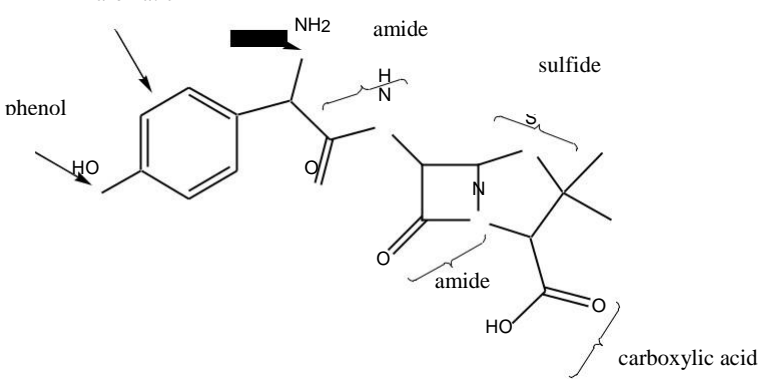

Topic: Identifying Functional Groups
Section: 2.3
Difficulty Level: Hard

63.

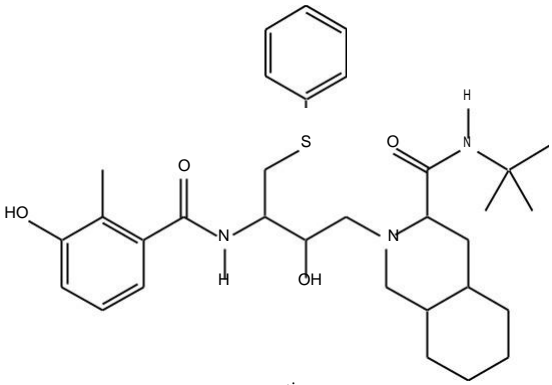

Viracept, used in the treatment of HIV, has the following structure. Identify the functional groups in Viracept.

Ans:

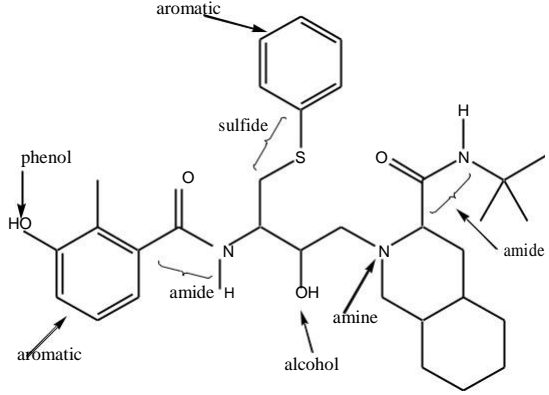

Topic: Carbon Atoms with Formal Charges
Section: 2.4
Difficulty Level: Easy

64.

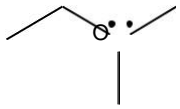

What is the formal charge on the oxygen atom in the following compound?

A) +1
B) +2
C) -1
D) -2
E) 0

Ans: A

Topic: Carbon Atoms with Formal Charges
Section: 2.4
Difficulty Level: Easy

65.

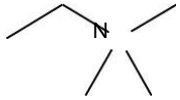

What is the formal charge on the nitrogen atom in the following compound?

A) -1
B) -2
C) +1
D) +2
E) 0
Ans: C

Topic: Carbon Atoms with Formal Charges
Section: 2.4
Difficulty Level: Easy

66.

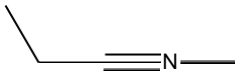

What is the formal charge on the nitrogen atom in the following compound?

A) +1
B) +2
C) -1
D) -2
E) 0
Ans: A

Topic: Carbon Atoms with Formal Charges
Section: 2.4
Difficulty Level: Easy

67.

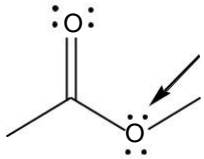

What is the formal charge on the indicated oxygen atom in the following compound?

A) +1
B) +2
C) -1
D) -2
E) 0
Ans: E

Topic: Carbon Atoms with Formal Charges
Section: 2.4
Difficulty Level: Easy

68.

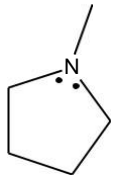

What is the formal charge on the nitrogen atom in the following compound?

A) +1
B) +2
C) -1
D) -2
E) 0
Ans: E

Topic: Carbon Atoms with Formal Charges
Section: 2.4
Difficulty Level: Medium

69.

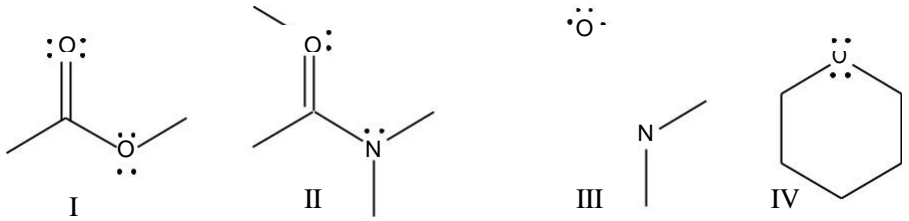

Which of the following compounds have +1 as a formal charge on an oxygen atom?

A) I B) II C) III D) IV
E) Both I & IV Ans: B

Topic: Carbon Atoms with Formal Charges
Section: 2.4
Difficulty Level: Medium

70.

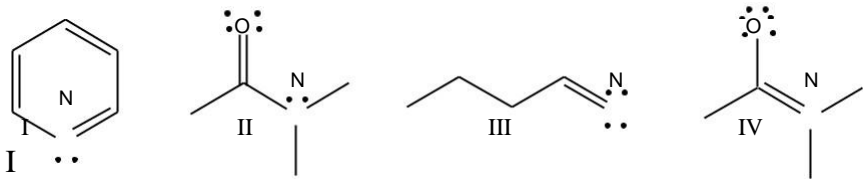

Which of the following compounds have +1 as a formal charge on the nitrogen atom?

A) I
B) II
C) III
D) IV
E) Both I & II
Ans: D

Topic: Carbon Atoms with Formal Charges
Section: 2.4
Difficulty Level: Medium

71.

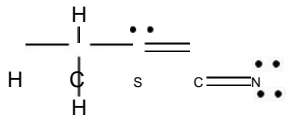

Determine the formal charges on each atom except hydrogen.

Ans:

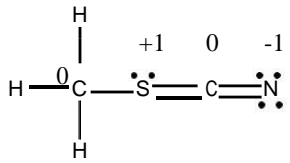

Topic: Carbon Atoms with Formal Charges
Section: 2.4
Difficulty Level: Hard

72. Diazomethane has the molecular formula CH_2N_2. Draw the preferred Lewis structure for diazomethane and assign formal charges to all atoms, if any.

Ans:

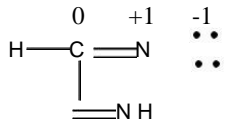

Topic: Carbon Atoms with Formal Charges
Section: 2.4
Difficulty Level: Easy

73.

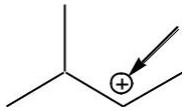

How many hydrogen atoms are connected to the indicated carbon atom?

A) one
B) two
C) three
D) four
E) none
Ans: A

Topic: Carbon Atoms with Formal Charges
Section: 2.4
Difficulty Level: Easy

74.

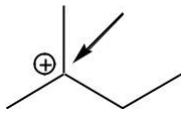

How many hydrogen atoms are connected to the indicated carbon atom?

A) one
B) two
C) three
D) four
E) none
Ans: E

Topic: Carbon Atoms with Formal Charges
Section: 2.4
Difficulty Level: Easy

75.

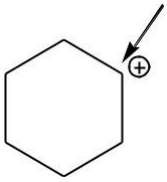

How many hydrogen atoms are connected to the indicated carbon atom?

A) one
B) two
C) three
D) four
E) none
Ans: A

Topic: Carbon Atoms with Formal Charges
Section: 2.4
Difficulty Level: Easy

76.

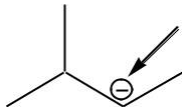

How many hydrogen atoms are connected to the indicated carbon atom?

A) one
B) two
C) three
D) four
E) none
Ans: A

Topic: Carbon Atoms with Formal Charges
Section: 2.4
Difficulty Level: Easy

77.

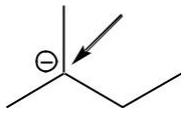

How many hydrogen atoms are connected to the indicated carbon atom?

A) one
B) two
C) three
D) four
E) none
Ans: E

Topic: Carbon Atoms with Formal Charges
Section: 2.4
Difficulty Level: Easy

78.

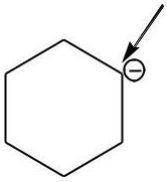

How many hydrogen atoms are connected to the indicated carbon atom?

A) one
B) two
C) three
D) four
E) none
Ans: A

Topic: Carbon Atoms with Formal Charges
Section: 2.4

Difficulty Level: Medium

79.

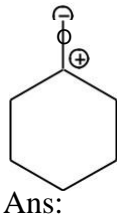

Draw Lewis structure for the following compound.

Ans:

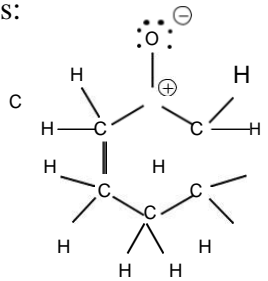

Topic: Identifying lone pairs
Section: 2.5
Difficulty Level: Easy

80.

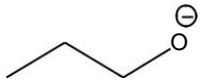

How many lone pairs of electrons are on the oxygen atom?

A) one
B) two
C) three
D) four
E) none
Ans: C

Topic: Identifying lone pairs
Section: 2.5
Difficulty Level: Easy

81.

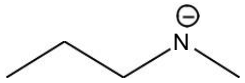

How many lone pairs of electrons are on the nitrogen atom?

A) one
B) two
C) three
D) four
E) none
Ans: B

Topic: Identifying lone pairs
Section: 2.5
Difficulty Level: Easy

82.

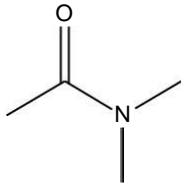

How many lone pairs of electrons are on the oxygen atom?

A) one
B) two
C) three
D) four
E) none
Ans: B

Topic: Identifying lone pairs
Section: 2.5
Difficulty Level: Easy

83.

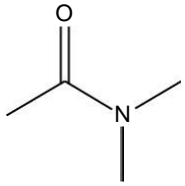

How many lone pairs of electrons are on the nitrogen atom?

A) one
B) two
C) three
D) four
E) none
Ans: A

Topic: Identifying lone pairs
Section: 2.5
Difficulty Level: Easy

84.

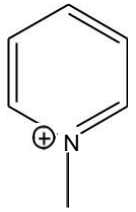

How many lone pairs of electrons are on the nitrogen atom?

A) one
B) two
C) three
D) four
E) none
Ans: E

Topic: Identifying lone pairs
Section: 2.5
Difficulty Level: Easy

85.

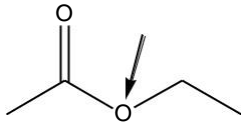

How many lone pairs of electrons are on the indicated oxygen atom?

A) one
B) two
C) three
D) four
E) none
Ans: B

Topic: Identifying lone pairs
Section: 2.5
Difficulty Level: Easy

86.

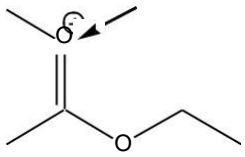

How many lone pairs of electrons are on the indicated oxygen atom?

A) one
B) two
C) three
D) four
E) none
Ans: A

Topic: Identifying lone pairs

Section: 2.5
Difficulty Level: Medium

87.

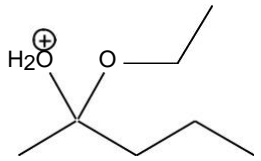

How many total lone pairs of electrons are on both oxygen atoms in the following compound?

A) one
B) two
C) three
D) four
E) none
Ans: C

Topic: Identifying lone pairs
Section: 2.5
Difficulty Level: Medium

88.

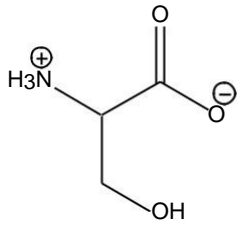

Draw all lone pairs of electrons for the following compound.

Ans:

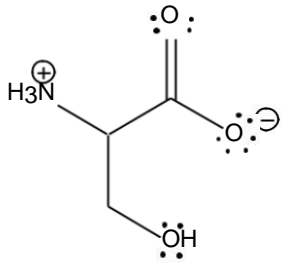

Topic: Identifying lone pairs
Section: 2.5
Difficulty Level: Medium

89.

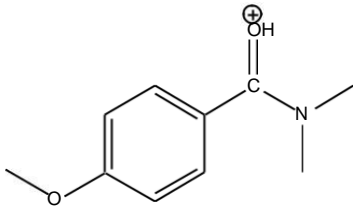

Draw all lone pairs of electrons for the following compound.

Ans:

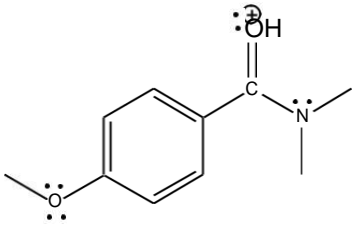

Topic: Three-Dimensional Bond-Line Structures
Section: 2.6
Difficulty Level: Easy

90.

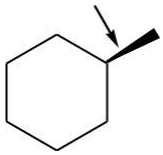

The indicated bond in the following compound is_____ of the paper.

A) in the plane
B) out of the plane
C) behind the plane
D) None of these
Ans: B

Topic: Three-Dimensional Bond-Line Structures
Section: 2.6
Difficulty Level: Easy

91.

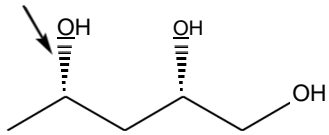

The indicated bond in the following compound is_____ of the paper.

A) in the plane
B) out of the plane
C) behind the plane
D) None of these
Ans: C

Topic: Three-Dimensional Bond-Line Structures
Section: 2.6

Difficulty Level: Easy

92.

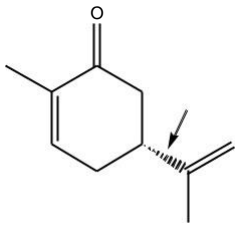

The indicated bond in the following compound is_____ of the paper.

A) in the plane
B) out of the plane
C) behind the plane
D) None of these
Ans: C

Topic: Three-Dimensional Bond-Line Structures
Section: 2.6
Difficulty Level: Easy

93.

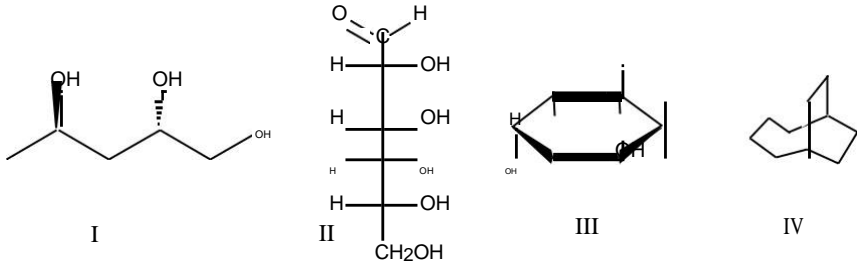

Which of the following is a Fischer projection?

A) I
B) II
C) III
D) IV

E) Both III & IV Ans: B

Topic: Three-Dimensional Bond-Line Structures
Section: 2.6
Difficulty Level: Easy

94.

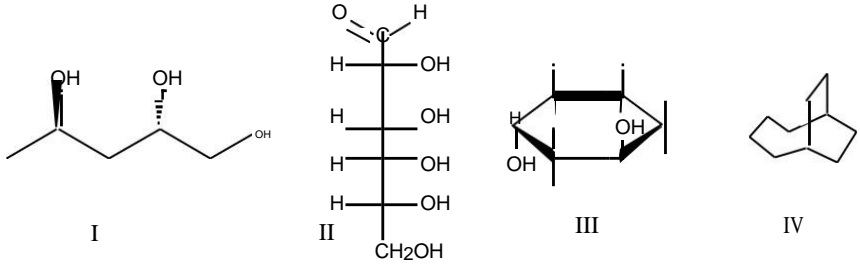

Which of the following is a Haworth projection?

A) I
B) II
C) III
D) IV

E) Both III & IV Ans: C

Topic: Three-Dimensional Bond-Line Structures
Section: 2.6
Difficulty Level: Medium

95.

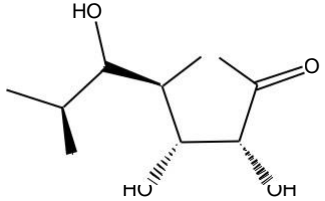

For the following compound label the bonds that are out of the plane and behind the plane of the paper.

Ans:

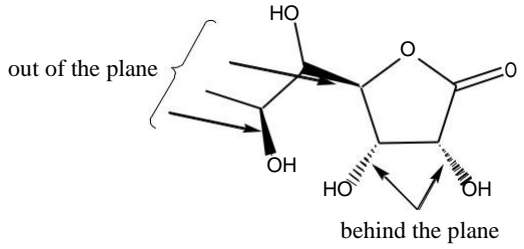

Topic: Introduction to Resonance
Section: 2.7
Difficulty Level: Easy

96.

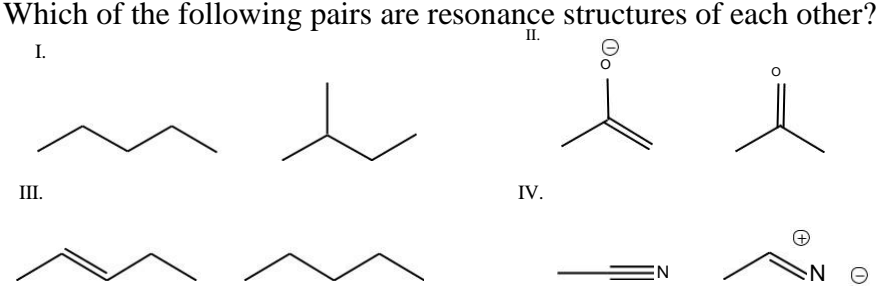

Which of the following pairs are resonance structures of each other?

A) I
B) II
C) III
D) IV
E) None of these
Ans: D

Topic: Introduction to Resonance
Section: 2.7
Difficulty Level: Easy

97.

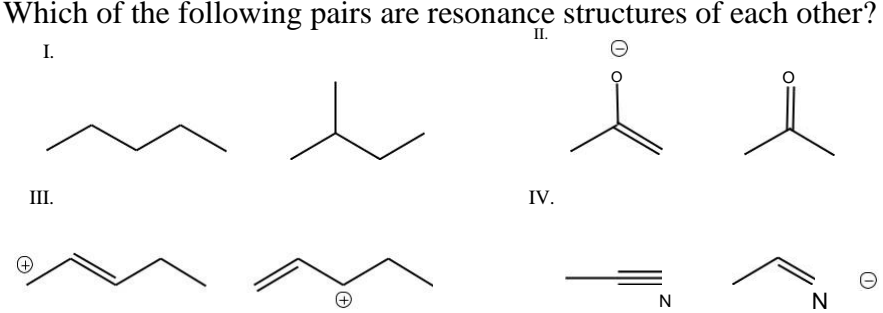

Which of the following pairs are resonance structures of each other?

A) I
B) II
C) III
D) IV
E) None of these
Ans: C

Topic: Introduction to Resonance
Section: 2.7
Difficulty Level: Easy

98. Spreading of positive or negative charge over two or more atoms in a compound is called_____.
A) isomerism
B) delocalization
C) stereoisomerism
D) localization
E) None of these
Ans: B

Topic: Introduction to Resonance
Section: 2.7
Difficulty Level: Easy

99. Delocalization of charge over two or more atoms _____ a molecule.
A) destabilizes
B) delocalizes
C) localizes
D) stabilizes
E) None of these
Ans: D

Topic: Introduction to Resonance
Section: 2.7
Difficulty Level: Medium

100. Resonance structures have _____ connectivity of atoms and _____ distribution of electrons.
A) different, same
B) same, same
C) different, different
D) same, different
E) None of these
Ans: D

Topic: Introduction to Resonance
Section: 2.7
Difficulty Level: Medium

101. What is a resonance hybrid?
Ans: A molecule that can be represented by drawing two or more resonance structures is viewed as resonance hybrid.

Topic: Curved Arrows
Section: 2.8
Difficulty Level: Easy

102.

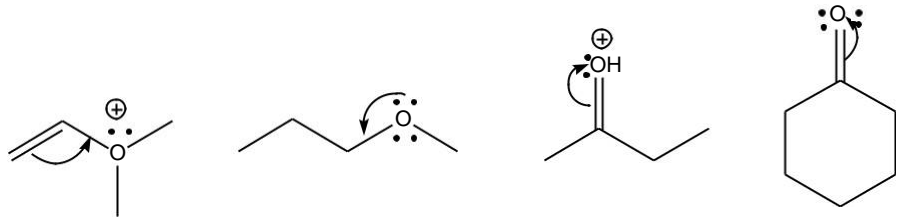

Which of the following violates the rules for curved arrows?

A) I
B) II
C) III
D) IV
E) None of these
Ans: A

Topic: Curved Arrows
Section: 2.8
Difficulty Level: Easy

103.

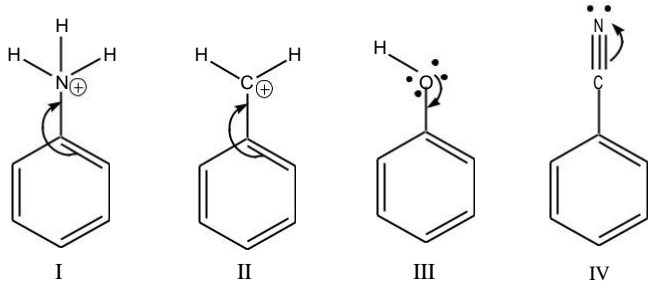

Which of the following violates the rules for curved arrows?

A) I
B) II&IV
C) I&III
D) III & IV
E) None of these
Ans: C

Topic: Curved Arrows
Section: 2.8
Difficulty Level: Easy

104.

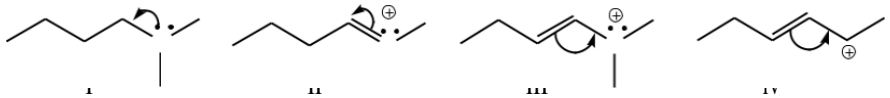

Which of the following violates the rules for curved arrows?

A) I&II
B) III & IV
C) I, II & III
D) II, III & IV
E) All of these
Ans: C

Topic: Curved Arrows
Section: 2.8
Difficulty Level: Medium

105.

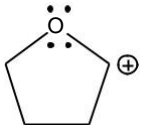

Provide the curved arrow(s) to draw a resonance structure for the following compound.

Ans:

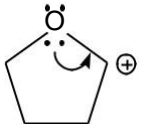

Topic: Curved Arrows
Section: 2.8
Difficulty Level: Medium

106.

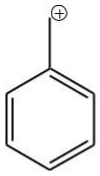

Provide the curved arrow(s) to draw a resonance structure for the following compound.

Ans:

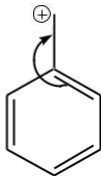

Topic: Curved Arrows
Section: 2.8
Difficulty Level: Hard

107.

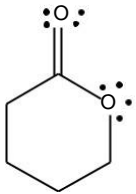

Provide the curved arrow(s) to draw a resonance structure for the following compound.

Ans:

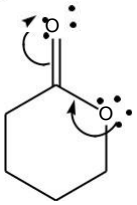

Topic: Curved Arrows
Section: 2.8
Difficulty Level: Hard

108.

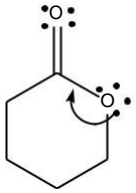

Explain using words as well as structural drawings, if the single curved arrow shown is sufficient to draw the resonance structure.

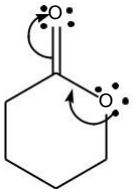

Ans: The single arrow shown will violate the octet rule. Drawing another curved arrow will remove the violation.

Topic: Formal Charges in Resonance Structures
Section: 2.9
Difficulty Level: Easy

109.

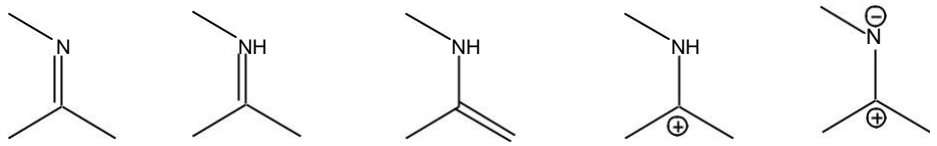

Which of the following is a correct resonance structure for compound A?

A I II III IV

A) I
B) II
C) III
D) IV
E) none of these
Ans: D

Topic: Formal Charges in Resonance Structures
Section: 2.9
Difficulty Level: Easy

110.

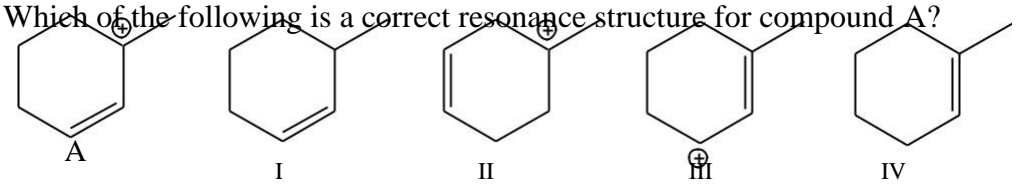

Which of the following is a correct resonance structure for compound A?

A I II III IV

A) I
B) II
C) III
D) IV

E) None of these
Ans: C

Topic: Formal Charges in Resonance Structures
Section: 2.9
Difficulty Level: Medium

111.

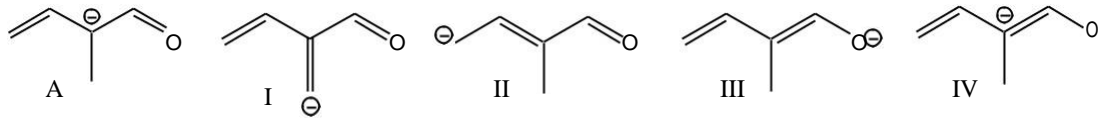

Which of the following is/are correct resonance structure(s) for compound A?

A I II III IV

A) I
B) II & III
C) III & IV
D) I&III
E) I&IV
Ans: B

Topic: Formal Charges in Resonance Structures

Section: 2.9
Difficulty Level: Medium

112.

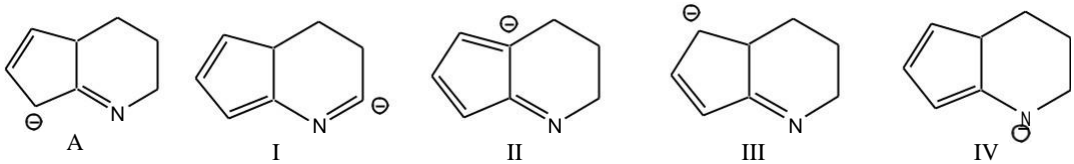

Which of the following is/are correct resonance structure(s) for compound A

A) I&II

B) II & III
C) III & IV
D) I&III
E) I&IV
Ans: C

Topic: Formal Charges in Resonance Structures
Section: 2.9
Difficulty Level: Medium

113.

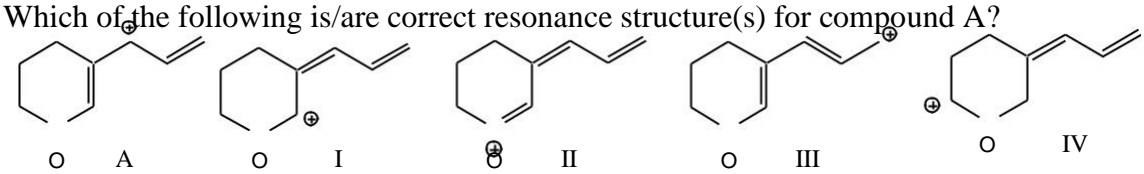

Which of the following is/are correct resonance structure(s) for compound A?

A) I&II
B) II & III
C) III & IV
D) I, II & III
E) I&IV
Ans: D

Topic: Formal Charges in Resonance Structures
Section: 2.9
Difficulty Level: Easy

114.

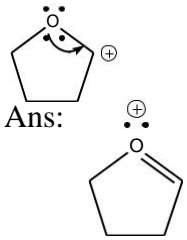

Draw the resonance structure indicated by the curved arrows.

Ans:

Topic: Formal Charges in Resonance Structures
Section: 2.9

Difficulty Level: Easy

115.

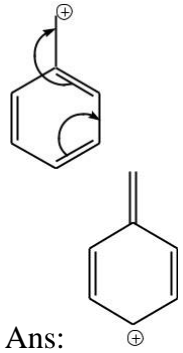

Draw the resonance structure indicated by the curved arrows.

Ans:

Topic: Formal Charges in Resonance Structures
Section: 2.9
Difficulty Level: Medium

116.

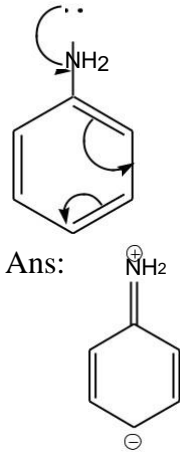

Draw the resonance structure indicated by the curved arrows.

Ans:

Topic: Formal Charges in Resonance Structures
Section: 2.9
Difficulty Level: Medium

117.

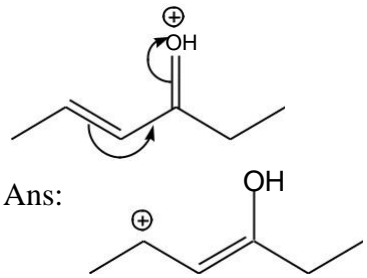

Draw the resonance structure indicated by the curved arrows.

Ans:

Topic: Formal Charges in Resonance Structures

Section: 2.9
Difficulty Level: Medium

118.

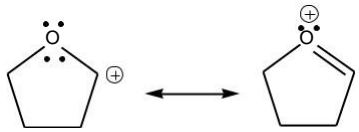

Draw the curved arrow(s) for converting the first resonance structure into the second resonance structure.

Ans:

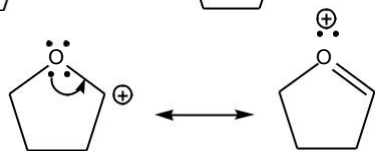

Topic: Formal Charges in Resonance Structures
Section: 2.9
Difficulty Level: Medium

119.

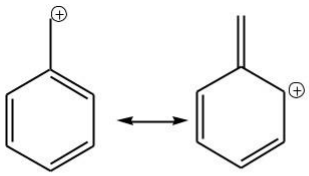

Draw the curved arrow(s) for converting the first resonance structure into the second resonance structure.

Ans:

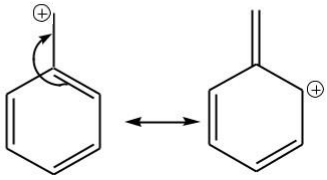

Topic: Formal Charges in Resonance Structures
Section: 2.9
Difficulty Level: Hard

120.

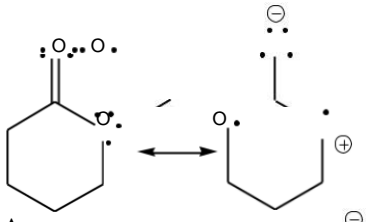

Draw the curved arrow(s) for converting the first resonance structure into the second resonance structure.

Ans:

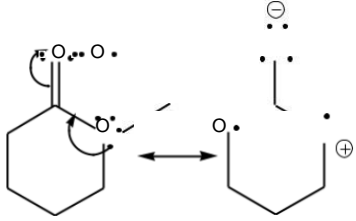

Topic: Formal Charges in Resonance Structures
Section: 2.9
Difficulty Level: Hard

121.

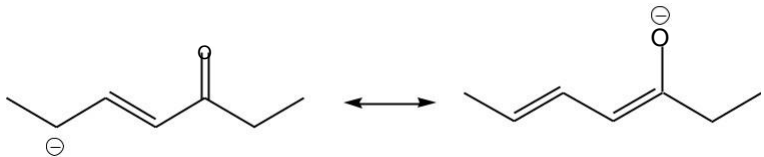

Draw the curved arrow(s) for converting the first resonance structure into the second resonance structure.

Ans:

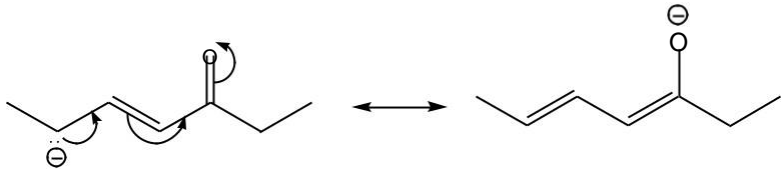

Topic: Formal Charges in Resonance Structures
Section: 2.9
Difficulty Level: Hard

122.

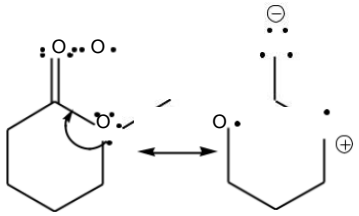

Explain using words as well as structural drawings, if the single curved arrow shown is sufficient for the following resonance structures?

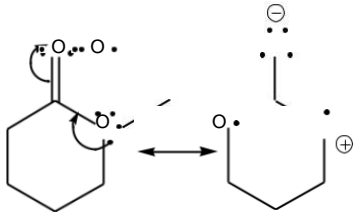

Ans: The single arrow shown will violate the octet rule. Drawing another curved arrow will remove the violation.

Topic: Pattern Recognition
Section: 2.10
Difficulty Level: Easy

123.

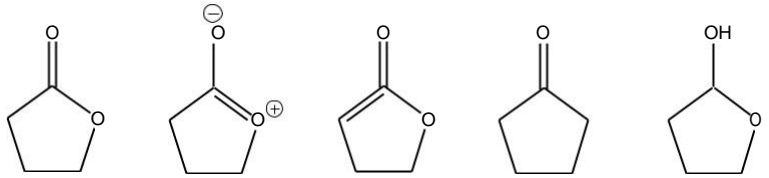

Which of the following is a correct resonance structure for compound A

A I II III IV

A) I
B) II
C) III
D) IV
E) None of these
Ans: A

Topic: Pattern Recognition
Section: 2.10
Difficulty Level: Easy

124.

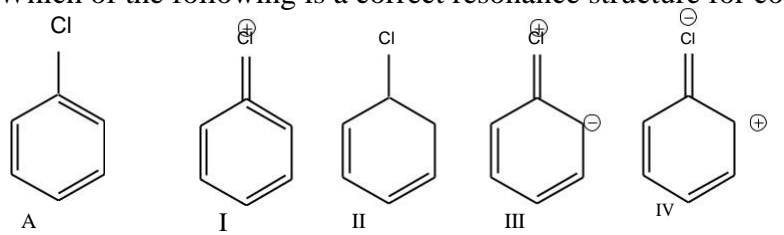

Which of the following is a correct resonance structure for compound A?

A) I
B) II
C) III
D) IV
E) None of these
Ans: C

Topic: Pattern Recognition
Section: 2.10
Difficulty Level: Easy

125.

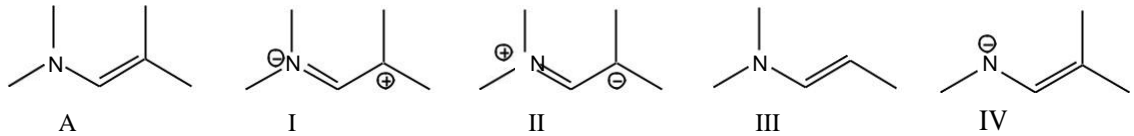

Which of the following is a correct resonance structure for compound A?

A) I
B) II
C) III
D) IV
E) None of these
Ans: B

Topic: Pattern Recognition
Section: 2.10
Difficulty Level: Easy

126.

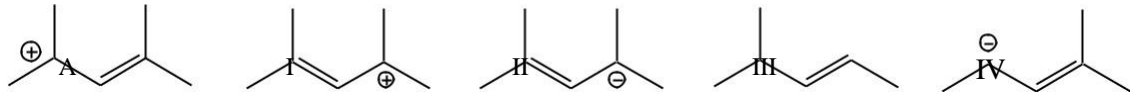

Which of the following is a correct resonance structure for compound A?

A) I
B) II
C) III
D) IV

E) None of these
Ans: A

Topic: Pattern Recognition

Section: 2.10
Difficulty Level: Medium

127.

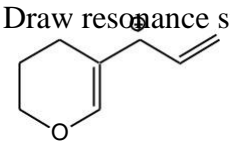

Draw resonance structures for the following compound.

Ans:

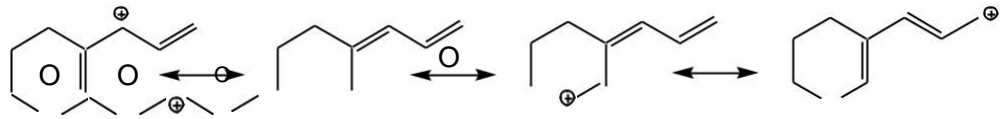

Topic: Pattern Recognition
Section: 2.10
Difficulty Level: Hard

128.

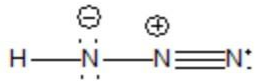

Draw two additional resonance structures for the following compound.

Ans:

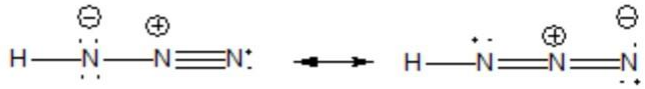

Topic: Pattern Recognition
Section: 2.10
Difficulty Level: Hard

129.

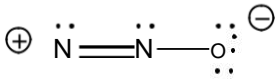

Draw two additional resonance structures for the following compound.

Ans:

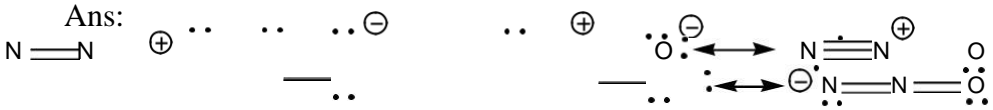

Topic: Pattern Recognition
Section: 2.10
Difficulty Level: Hard

130.

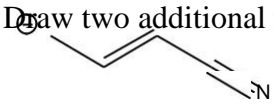

Draw two additional resonance structures for the following compound.

Ans:

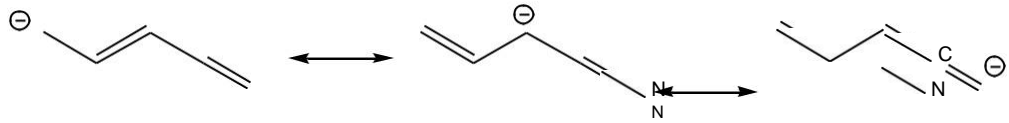

Topic: Assessing Importance
Section: 2.11
Difficulty Level: Easy

131.

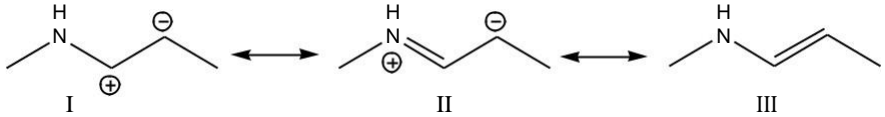

Which of the following is/are the most significant resonance structure(s)?

A) I
B) II
C) III
D) II & III
E) all of these
Ans: C

Topic: Assessing Importance
Section: 2.11
Difficulty Level: Easy

132.

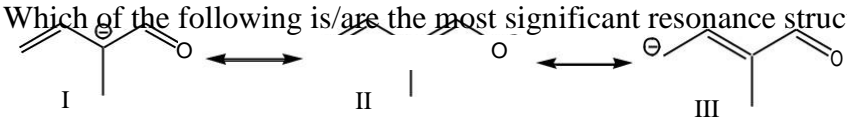

Which of the following is/are the most significant resonance structure(s)?

A) I
B) II
C) III
D) I&II
E) all of these
Ans: B

Topic: Assessing Importance
Section: 2.11
Difficulty Level: Easy

133.

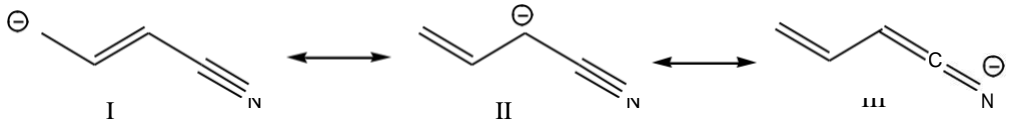

Which of the following is/are the most significant resonance structure(s)?

A) I
B) II
C) III
D) I&II
E) all of these
Ans: C

Topic: Assessing Importance
Section: 2.11
Difficulty Level: Medium

134.

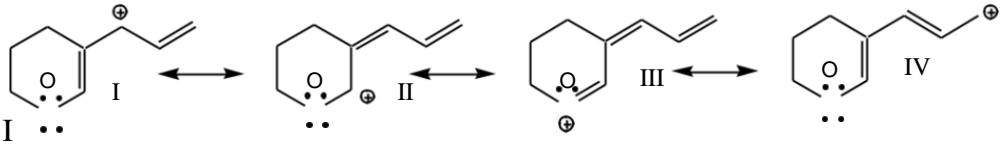

Which of the following is/are the most significant resonance structure(s)?

A) I
B) II
C) III
D) I&II
E) I&IV
Ans: C

Topic: Assessing Importance
Section: 2.11
Difficulty Level: Medium

135.

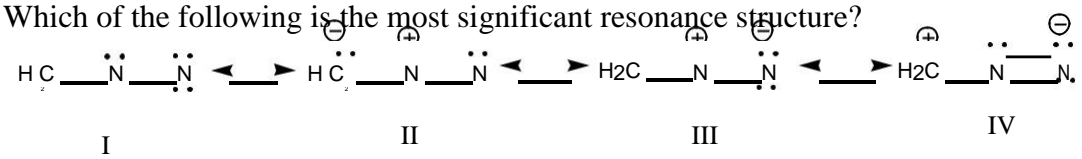

Which of the following is the most significant resonance structure?

A) I
B) II
C) III
D) IV
E) None of these
Ans: C

Topic: Assessing Importance
Section: 2.11
Difficulty Level: Medium

136.

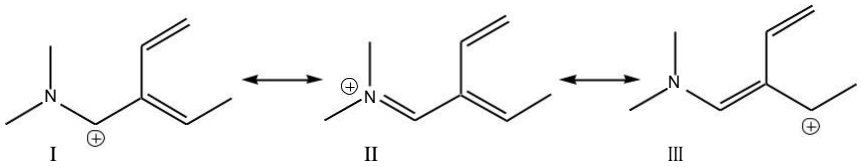

Which of the following is/are the most significant resonance structure(s)?

A) I
B) II
C) III
D) I&III
E) all of these
Ans: B

Topic: Assessing Importance
Section: 2.11
Difficulty Level: Hard

137.

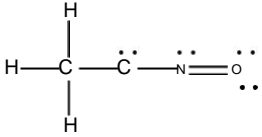

Draw significant resonance structures for the following compound. Which of this is/are most significant resonance structure(s)? Explain why.

Ans:

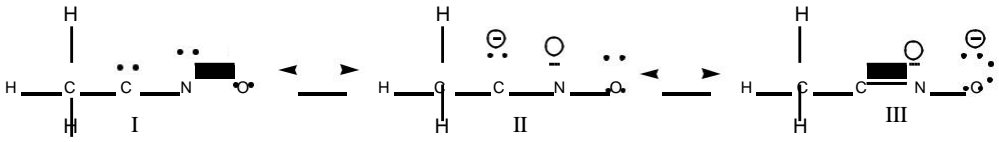

Resonance structure III is most significant, because the more electronegative oxygen atom carries a negative formal charge.

Topic: Assessing Importance
Section: 2.11
Difficulty Level: Hard

138.

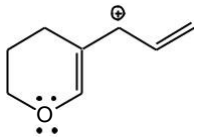

Draw significant resonance structures for the following compound. Which of this is/are most significant resonance structure(s)? Explain why.

Ans:

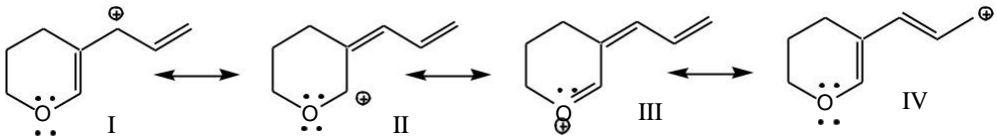

Resonance structure III is most significant, because all atoms have octet of electrons.

Topic: Assessing Importance
Section: 2.11
Difficulty Level: Hard

139.

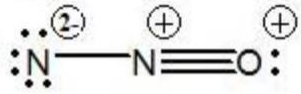

Draw significant resonance structures for the following compound. Which of this is/are most significant resonance structure(s)? Explain why.

Ans:

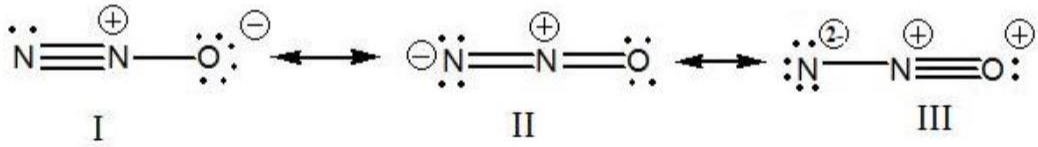

Resonance structure I is most significant, because the more electronegative oxygen atom carries a negative formal charge.

Topic: Assessing Importance
Section: 2.11
Difficulty Level: Easy

140.

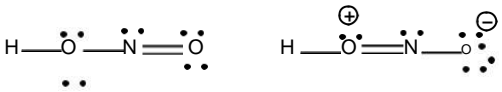

What is the relationship between the following compounds?

A) Constitutional isomers
B) Resonance structures
C) conformers
D) Identical compounds Ans: B

Topic: Assessing Importance
Section: 2.11
Difficulty Level: Easy

141.

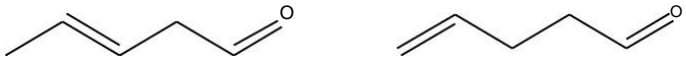

What is the relationship between the following compounds?

A) Constitutional isomers
B) Resonance structures
C) conformers
D) Identical compounds
E) Different compounds Ans: A

Topic: Assessing Importance
Section: 2.11
Difficulty Level: Easy

142.

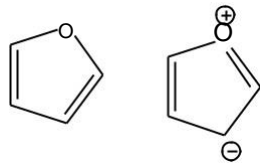

What is the relationship between the following compounds?

A) Constitutional isomers
B) Resonance structures
C) conformers
D) Identical compounds
E) Different compounds Ans: B

Topic: Assessing Importance
Section: 2.11
Difficulty Level: Easy

143.

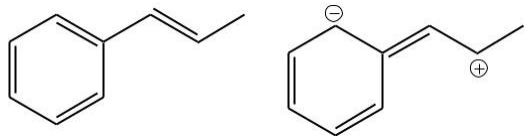

What is the relationship between the following compounds?

A) Constitutional isomers
B) Resonance structures
C) conformers
D) Identical compounds
E) Different compounds Ans: B

Topic: Delocalized and Localized Lone Pairs
Section: 2.12
Difficulty Level: Easy

144.

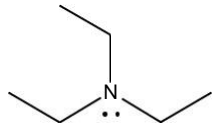

The lone pair on nitrogen in the following compound is _____.

A) localized
B) delocalized
Ans: A

Topic: Delocalized and Localized Lone Pairs
Section: 2.12
Difficulty Level: Easy

145.

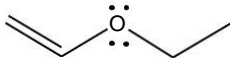

The lone pair on oxygen in the following compound is _____.

A) localized
B) delocalized
Ans: B

Topic: Delocalized and Localized Lone Pairs
Section: 2.12
Difficulty Level: Easy

146.

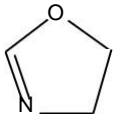

The lone pair on nitrogen in the following compound is _____.

A) localized
B) delocalized
Ans: A

Topic: Delocalized and Localized Lone Pairs
Section: 2.12
Difficulty Level: Easy

147.

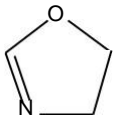

The lone pairs on oxygen in the following compound are _____.

A) both localized
B) both delocalized
C) one localized
D) one delocalized
E) Both C & D Ans: E

Topic: Delocalized and Localized Lone Pairs
Section: 2.12
Difficulty Level: Easy

148.

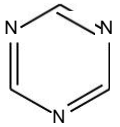

The lone pair on nitrogen in the following compound is _____.

A) localized
B) delocalized
Ans: A

Topic: Delocalized and Localized Lone Pairs
Section: 2.12
Difficulty Level: Medium

149.

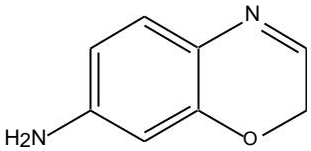

For the following compound identify the lone pairs and indicate if each lone pair is localized or delocalized.

Ans:

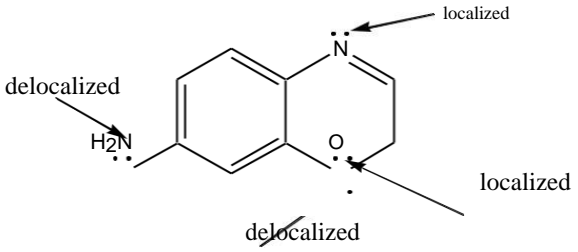

Topic: Delocalized and Localized Lone Pairs
Section: 2.12
Difficulty Level: Medium

150.

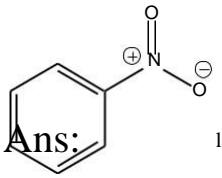

For the following compound identify the lone pairs and indicate if each lone pair is localized or delocalized.

Ans:

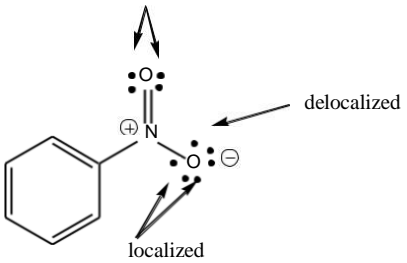

localized

Topic: Delocalized and Localized Lone Pairs
Section: 2.12
Difficulty Level: Medium

151.

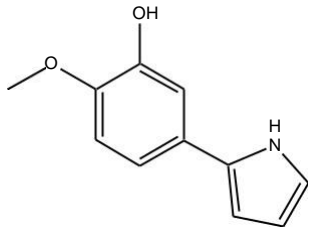

For the following compound identify the lone pairs and indicate if each lone pair is localized or delocalized.

Ans:

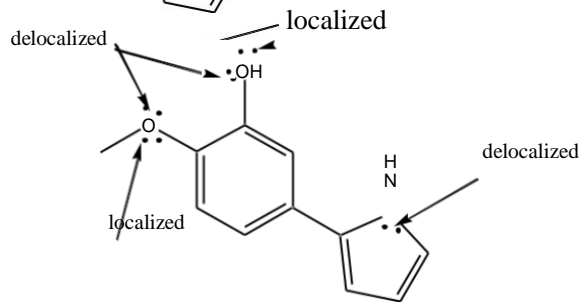

Topic: Delocalized and Localized Lone Pairs
Section: 2.12
Difficulty Level: Hard

152.

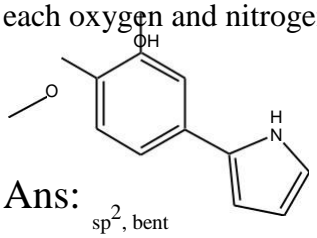

For the following compound what is the hybridization state and molecular geometry at each oxygen and nitrogen atom

Ans:

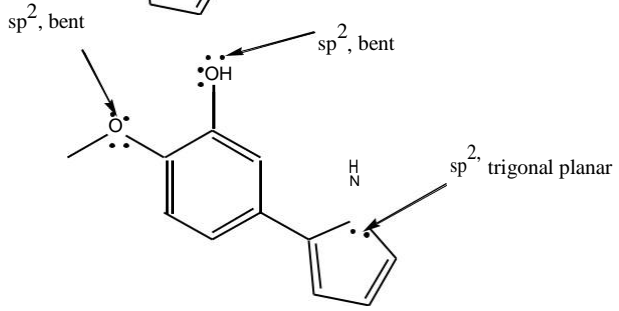

Topic: Delocalized and Localized Lone Pairs
Section: 2.12
Difficulty Level: Hard

153.

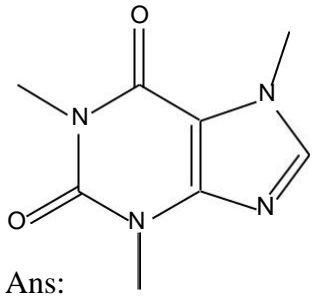

Caffeine has the following structure. What is the hybridization state and molecular geometry at each nitrogen atom in Caffeine?

Ans:

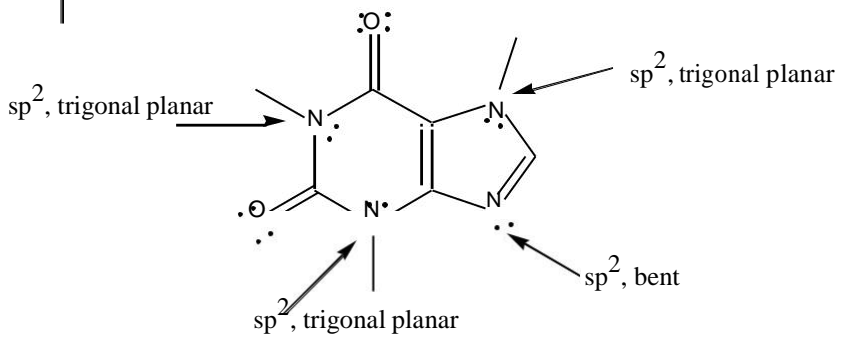

Topic: Delocalized and Localized Lone Pairs
Section: 2.12
Difficulty Level: Hard

154.

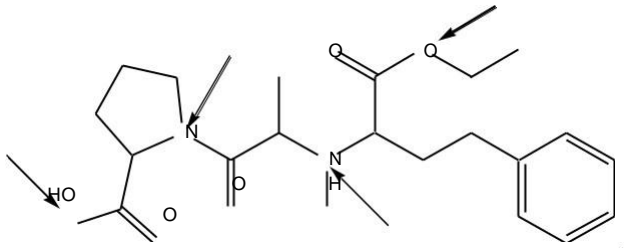

Enalapril, is a drug used in the treatment of heart disease. What is the hybridization state and molecular geometry at the indicated atoms in enalapril?

Ans:

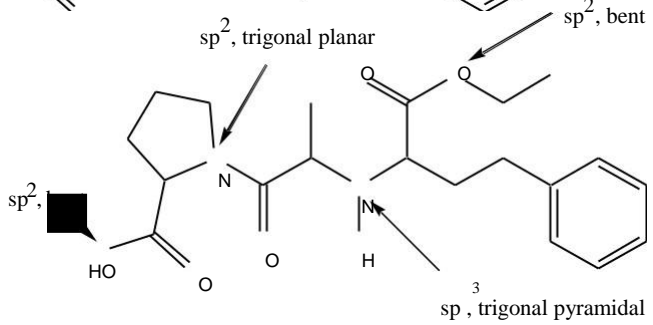